ixamBee GK/GS
876 subscribers
Click to Join Telegram Channel

Phase-XI/2023/Selection Posts and Selection Posts/Ladakh/2023

Roll Number	Selection Post
Candidate Name	Selection Post
Venue Name	iON Digital Zone iDZ 2 Moula Ali
Exam Date	27/06/2023
Exam Time	9:00 AM - 10:00 AM
Subject	Selection Post Matriculation Level

Section : **General Intelligence**

Q.1 In a code language, 'BANYAN' is written as 'EDQBDQ' and 'LAUNCH' is written as 'ODXQFK'. How will 'STRIKER' be written in that language?

Ans
✔ 1. VWULNHU
✘ 2. SCFIRET
✘ 3. ELBURPT
✘ 4. UNDARSA

Question ID : **26433056264**
Status : **Answered**
Chosen Option : **1**

Q.2 Select the option that indicates the correct arrangement of the given words in a logical and meaningful order.
1. Month
2. Day
3. Year
4. Hour
5. Minute

Ans
✘ 1. 3, 4, 2, 1, 5
✔ 2. 3, 1, 2, 4, 5
✘ 3. 3, 1, 2, 5, 4
✘ 4. 3, 2, 1, 4, 5

Question ID : **264330125997**
Status : **Answered**
Chosen Option : **2**

Q.3 Which of the following numbers will replace the question mark (?) in the given series?
54, 46, 34, 26, 14 , ?

Ans
✘ 1. 5
✘ 2. 7
✔ 3. 6
✘ 4. 8

Question ID : **264330142987**
Status : **Answered**
Chosen Option : **3**

Click to Join the Telegram Channel
ixamBee GK/GS
876 subscribers

Q.4 Select the option that represents the letters that, when sequentially placed from left to right in the blanks below, will complete the letter series.

M _ O_ _ N O _ _ N _ P M _ O _

Ans
✔ 1. N P M P M O N P
✘ 2. N P O P M O P O
✘ 3. N P M P M P M N
✘ 4. O P M P M O P M

Question ID : **264330142848**
Status : **Answered**
Chosen Option : **1**

Q.5 Select the option that is related to the third word in the same way as the second word is related to the first word. (The words must be considered as meaningful English words and must NOT be related to each other based on the number of letters/number of consonants/vowels in the word)
Omelette : Egg :: Road : ?

Ans
✘ 1. Ore
✘ 2. Latex
✔ 3. Asphalt
✘ 4. Flax

Question ID : **264330142866**
Status : **Answered**
Chosen Option : **3**

Q.6 'A # B' means 'A is the brother of B'.
'A @ B' means 'A is the daughter of B'.
'A & B' means 'A is the husband of B'.
'A % B' means 'A is the wife of B'.
If L @ M % F # Q & P @ N, then how is F related to P?

Ans
✘ 1. Husband
✘ 2. Brother
✔ 3. Husband's brother
✘ 4. Father

Question ID : **264330142900**
Status : **Answered**
Chosen Option : **3**

Q.7 Select the option that represents the correct order of the given words as they would appear in an English dictionary.

1. Devoted
2. Determine
3. Devastating
4. Diaphragm
5. Diagnose
6. Different

Ans
✘ 1. 2, 3, 1, 4, 6, 5
✘ 2. 2, 1, 5, 4, 6, 3
✔ 3. 2, 3, 1, 5, 4, 6
✘ 4. 2, 3, 1, 5, 6, 4

Question ID : **264330142924**
Status : **Answered**
Chosen Option : **3**

Q.8 Three statements are given followed by four conclusions numbered I, II, III and IV. Assuming the statements to be true, even if they seem to be at variance with commonly known facts, decide which of the conclusions logically follow(s) from the statements.

Statements:
Some parrots are pigs.
Some pigs are poles.
All poles are pets.

Conclusions:
I. Some poles are pigs.
II. Some pets are parrots.
III. All the parrots are pets.
IV. Some pets are pigs.

Ans
✗ 1. Only conclusion III follows
✓ 2. Only conclusions I and IV follow
✗ 3. Only conclusion IV follows
✗ 4. Only conclusions I and II follow

Question ID : **264330142957**
Status : **Answered**
Chosen Option : **2**

Q.9 'A # B' means 'A is the wife of B'.
'A @ B' means 'A is the father of B'.
'A % B' means 'A is the sister of B'.
'A & B' means 'A is the daughter of B'.
If A % G & H # B @ Z % M, then how is H related to M?

Ans
✗ 1. Mother-in-law
✗ 2. Daughter
✗ 3. Son
✓ 4. Mother

Question ID : **26433068265**
Status : **Answered**
Chosen Option : **4**

Q.10 Select the option that represents the letters that, when sequentially placed from left to right in the blanks, will complete the letter series.
R M _ G _ M _ _ R _ T G _ M T _

Ans
✓ 1. T R T G M R G
✗ 2. T R G T G M R
✗ 3. T M T G M T G
✗ 4. T R G T M R G

Question ID : **26433056778**
Status : **Answered**
Chosen Option : **1**

Q.11 Select the option that is related to the fourth term in the same way as the first term is related to the second term and the fifth term is related to the sixth term
16 : 36 :: ? : 50 :: 9 : 22

Ans
✓ 1. 23
✗ 2. 34
✗ 3. 22
✗ 4. 31

Question ID : **26433040808**
Status : **Answered**
Chosen Option : **1**

Q.12 Select the correct mirror image of the given combination when the mirror is placed at 'PQ' as shown below.

hFt7695uYhh9g | (P, Q)

Ans

✗ 1.

✗ 2. 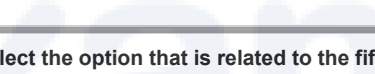

✗ 3. hFt7695uYhh9g

✓ 4. 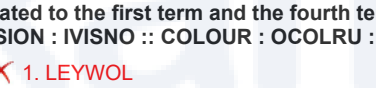

Question ID : **264330143274**
Status : **Answered**
Chosen Option : **4**

Q.13 Select the option that is related to the fifth term in the same way as the second term is related to the first term and the fourth term is related to the third term.
VISION : IVISNO :: COLOUR : OCOLRU :: YELLOW : ?

Ans

✗ 1. LEYWOL

✓ 2. EYLLWO

✗ 3. WOLLEY

✗ 4. EYLOLW

Question ID : **264330142844**
Status : **Answered**
Chosen Option : **2**

Q.14 Select the correct combination of mathematical signs to sequentially replace the * signs and to balance the given equation.
289 * 121 * 154 * 307 * (34 * 3) * 2

Ans

✗ 1. ÷, −, +, −, ×, =

✗ 2. ×, +, −, =, +, ÷

✓ 3. +, −, =, −, ×, ÷

✗ 4. ÷, +, −, ×, +, =

Question ID : **26433057643**
Status : **Not Answered**
Chosen Option : **--**

Q.15 Which letter-cluster will replace the question mark (?) and complete the given series?
CURB, ESPC, ?, IOLE, KMJF

Ans

✓ 1. GQND

✗ 2. HRND

✗ 3. GRND

✗ 4. HQND

Question ID : **264330142914**
Status : **Answered**
Chosen Option : **1**

Q.16 Select the option that is related to the third word in the same way as the second word is related to the first word. (The words must be considered as meaningful English words and must NOT be related to each other based on the number of letters/number of consonants/vowels in the word)

Choreographer : Ballet :: Dramatist : ?

Ans
1. Design
2. Play
3. Composition
4. Movie

Question ID : **264330142864**
Status : **Answered**
Chosen Option : **4**

Q.17

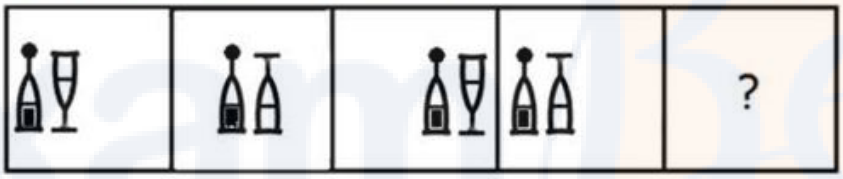

Select the figure that will come next in the following figure series.

Ans

1. 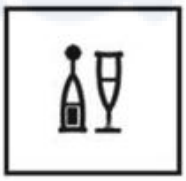

2. 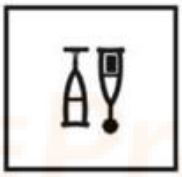

3. 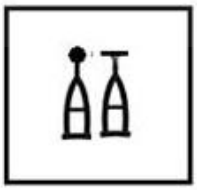

4. 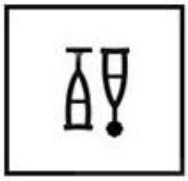

Question ID : **264330143286**
Status : **Answered**
Chosen Option : **1**

Q.18

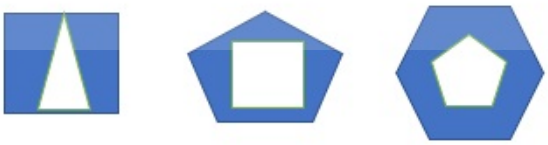

Select the figure that will come next in the following figure series.

Ans

✗ 1. 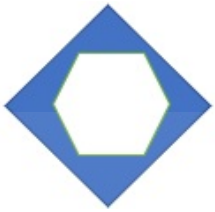

✓ 2. 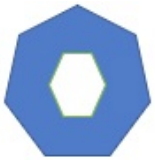

✗ 3. 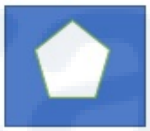

✗ 4. 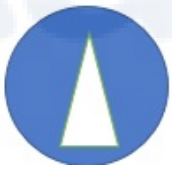

Question ID : **264330143285**
Status : **Answered**
Chosen Option : **2**

Q.19 Select the correct combination of mathematical signs to sequentially replace the * signs and to balance the given equation.
119 * 7 * 63 * 24 * 3 * 8

Ans
✓ 1. ÷, +, –, ×, =
✗ 2. –, +, ÷, ×, =
✗ 3. +, ÷, ×, –, =
✗ 4. +, ÷, –, ×, =

Question ID : **264330142886**
Status : **Answered**
Chosen Option : **1**

Q.20 Select the option that is related to the fifth term in the same way as the second term is related to the first term and the fourth term is related to the third term.
INPUT : STOMH :: OUTPUT : STOSTN :: SOLVE : ?

Ans
✓ 1. DUKNR
✗ 2. TPMXF
✗ 3. DUMPT
✗ 4. PTUKD

Question ID : **264330142841**
Status : **Answered**
Chosen Option : **1**

Q.21 Three statements are given followed by three conclusions numbered I, II and III. Assuming the statements to be true, even if they seem to be at variance with commonly known facts, decide which of the conclusions logically follow(s) from the statements.

Statements:
Some cribs are pants.
No crib is a tap.
All pants are shells.

Conclusions:
I. All shells being cribs is a possibility.
II. At least some taps are not cribs.
III. Some pants are not taps.

Ans
✗ 1. Only conclusions I and III follow
✗ 2. Only conclusions II and III follow
✗ 3. Only conclusion I follows
✓ 4. All conclusions I, II and III follow

Question ID : **264330142954**
Status : **Answered**
Chosen Option : **2**

Q.22 Select the option that indicates the correct arrangement of the given words in the order in which they appear in an English dictionary.
1. Bunion
2. Bureau
3. Bundle
4. Bunting
5. Bungle

Ans
✗ 1. 4, 5, 1, 3, 2
✗ 2. 4, 5, 3, 1, 2
✗ 3. 5, 3, 4, 2, 1
✓ 4. 3, 5, 1, 4, 2

Question ID : **264330126643**
Status : **Answered**
Chosen Option : **4**

Q.23 Three statements are given, followed by three conclusions numbered I, II and III. Assuming the statements to be true, even if they seem to be at variance with commonly known facts, decide which of the conclusions logically follow(s) from the statements.

Statements:
All computers are footballs.
Some footballs are round.
Some round are stools.

Conclusions:
I. Some footballs are computers.
II. Some round are footballs.
III. Some stools are round.

Ans
✓ 1. All the conclusions follow
✗ 2. Only conclusions II and III follow
✗ 3. Only conclusions I and II follow
✗ 4. Only conclusions I and III follow

Question ID : **26433092649**
Status : **Answered**
Chosen Option : **1**

Q.24 Three statements are followed by three conclusions numbered I, II and III. You have to consider these statements to be true, even if they seem to be at variance with commonly known facts. Decide which of the given conclusions logically follow(s) from the given statements.

Statements:
Most suits are trousers.
Some shirts are ties.
All suitcases are watches.

Conclusions:
(I) All trousers are suits.
(II) Some shirts are suitcases.
(III) Some shirts are not watches.

Ans
✗ 1. Either conclusion I or conclusion III follows
✓ 2. None of the conclusions follow
✗ 3. Only conclusion II follows
✗ 4. Only conclusion I follows

Question ID : **264330142978**
Status : **Answered**
Chosen Option : **1**

Q.25 Select the combination of letters that when sequentially placed in the blanks of the given series, will complete the series.
G_BAGS_BGSBC_SB_

Ans
✗ 1. DGSB
✗ 2. SCBD
✗ 3. BDSC
✓ 4. SBGD

Question ID : **26433057816**
Status : **Answered**
Chosen Option : **4**

Section : **General Awareness**

Q.1 Which water-soluble vitamin found in various foods, including liver, milk, eggs and fish, helps to keep your body's blood and nerve cells healthy?

Ans
✗ 1. Vitamin C
✓ 2. Vitamin B12
✗ 3. Vitamin E
✗ 4. Vitamin A

Question ID : **264330142714**
Status : **Answered**
Chosen Option : **4**

Q.2 According to the Census of India 2011, which of the following groups of union territories has the highest literacy rate?

Ans
✗ 1. Chandigarh and Andaman & Nicobar
✗ 2. Delhi and Chandigarh
✗ 3. Delhi and Lakshadweep
✓ 4. Lakshadweep and Daman & Diu

Question ID : **264330142800**
Status : **Answered**
Chosen Option : **2**

Q.3 **Which of the following classical dance forms is related to the worship of Lord Jagannath?**

Ans
✔ 1. Odissi
✘ 2. Kathak
✘ 3. Sattriya
✘ 4. Bharatanatyam

Question ID : **264330141227**
Status : **Answered**
Chosen Option : **1**

Q.4 **Who among the following personalities has received both Grammy and Oscar awards?**

Ans
✘ 1. Jawed Akhtar
✘ 2. Jagjit Singh
✔ 3. Gulzar
✘ 4. Amitabh Bhattacharya

Question ID : **264330141387**
Status : **Answered**
Chosen Option : **4**

Q.5 **Who among the following launched the Virtual Smart Grid Knowledge Centre and Innovation Park in March 2022?**

Ans
✘ 1. Giriraj Singh
✘ 2. Kiren Rijiju
✘ 3. Hardeep Singh Puri
✔ 4. Raj Kumar Singh

Question ID : **26433061837**
Status : **Answered**
Chosen Option : **3**

Q.6 **Who was the first Sultan of the Delhi Sultanate to start military expeditions into southern India?**

Ans
✘ 1. Ghiyasuddin Balban
✔ 2. Alauddin Khalji
✘ 3. Muhammad Tughluq
✘ 4. Shamsuddin Iltutmish

Question ID : **26433089872**
Status : **Answered**
Chosen Option : **2**

Q.7 **Which of the following harvest festivals is celebrated in Karnataka in the months of November-December?**

Ans
✘ 1. Hampi
✘ 2. Dasara
✔ 3. Huthri
✘ 4. Kambala

Question ID : **264330141230**
Status : **Answered**
Chosen Option : **2**

Q.8 **Padma Awardee Sudha Singh is a sports person in which of the following fields?**

Ans
✔ 1. Athletics
✘ 2. Shooting
✘ 3. Swimming
✘ 4. Table Tennis

Question ID : **264330142688**
Status : **Answered**
Chosen Option : **1**

Q.9 **Who among the following national leaders was called 'Grand Old Man of India' in British India?**

Ans
✘ 1. Gopal Krishna Gokhale
✔ 2. Dadabhai Naoroji
✘ 3. Prithvis Chandra Ray
✘ 4. Mahadev Govind Ranade

Question ID : **26433065564**
Status : **Answered**
Chosen Option : **2**

Q.10 **Who became only the third Indian to win a singles tennis match at Olympics in July 2021?**

Ans
✘ 1. Ramkumar Ramanathan
✔ 2. Sumit Nagal
✘ 3. Mukund Sasikumar
✘ 4. Prajnesh Gunneswaran

Question ID : **264330142687**
Status : **Answered**
Chosen Option : **4**

Q.11 **India was named 'Bharat' after the name of the Bharat clan. In which of the following Vedas is this clan first mentioned?**

Ans
✘ 1. Atharvaveda
✘ 2. Yajurveda
✘ 3. Samaveda
✔ 4. Rigveda

Question ID : **264330142801**
Status : **Answered**
Chosen Option : **4**

Q.12 **The Hoysaleshvara temple was built with which of the following stones by a Hoysala king in 1150?**

Ans
✔ 1. Dark Schist Stone
✘ 2. White Marble
✘ 3. Sandstone
✘ 4. Grey Basalt

Question ID : **26433090743**
Status : **Answered**
Chosen Option : **1**

Q.13 Which potassium salt is a mineral supplement used to treat or prevent low levels of potassium in the blood?

Ans
✔ 1. Potassium chloride
✘ 2. Potassium iodide
✘ 3. Potassium citrate
✘ 4. Potassium nitrate

Question ID : **26433055754**
Status : **Answered**
Chosen Option : **2**

Q.14 What is the rank of India in the production of rice globally? (As of year 2020)

Ans
✘ 1. Third
✔ 2. Second
✘ 3. Fourth
✘ 4. First

Question ID : **26433086895**
Status : **Answered**
Chosen Option : **4**

Q.15 Which of the following autobiographies was written by the Indian film actor Balraj Sahni?

Ans
✘ 1. The Act of Life
✘ 2. Main Ek Harfanmaula
✔ 3. Meri Filmi Aatmakatha
✘ 4. I Am Not an Island

Question ID : **264330141402**
Status : **Not Answered**
Chosen Option : **--**

Q.16 Which are the only major rivers of south India that flow into the Arabian sea?

Ans
✘ 1. The Chambal and the Kosi
✘ 2. The Mahanadi and the Brahmaputra
✘ 3. The Krishna and the Cauvery
✔ 4. The Narmada and the Tapti

Question ID : **26433081918**
Status : **Answered**
Chosen Option : **4**

Q.17 What is the basic requirement for an ecosystem to function and sustain?

Ans
✔ 1. Input of solar energy
✘ 2. Soil structure
✘ 3. Organisms
✘ 4. Micro-organisms

Question ID : **26433064762**
Status : **Answered**
Chosen Option : **1**

Q.18 In which of the following years was the first edition of the Thomas Cup, an international men's team championship in badminton organised?

Ans
✔ 1. 1949
✘ 2. 1952
✘ 3. 1955
✘ 4. 1961

Question ID : **26433059364**
Status : **Not Answered**
Chosen Option : **--**

Q.19 Rani Gaidinliu is associated with which of the following movements?

Ans
✔ 1. Heraka
✘ 2. Meira Paibi
✘ 3. Nupi Lan
✘ 4. Nisha Bandh

Question ID : **26433099173**
Status : **Not Attempted and Marked For Review**
Chosen Option : **--**

Q.20 In January 2022, The Union Cabinet, chaired by Prime Minister Narendra Modi, approved the extension of the tenure of the National Commission for Safai Karamcharis (NCSK) for _____ years beyond 31 March 2022.

Ans
✘ 1. five
✘ 2. four
✔ 3. three
✘ 4. two

Question ID : **26433081806**
Status : **Not Attempted and Marked For Review**
Chosen Option : **--**

Q.21 To which state of India did Fathima Beevi, the first woman Supreme Court Judge of India, belong?

Ans
✔ 1. Kerala
✘ 2. Andhra Pradesh
✘ 3. Tamil Nadu
✘ 4. Karnataka

Question ID : **264330113427**
Status : **Answered**
Chosen Option : **3**

Q.22 Ratikant Mohapatra, an awardee of 'Sangeet Natak Akademi Award', is known for which of the following classical dances of India?

Ans
✔ 1. Odissi
✘ 2. Manipuri
✘ 3. Kathak
✘ 4. Kathakali

Question ID : **26433097103**
Status : **Answered**
Chosen Option : **3**

Q.23 As per the 2011 census of India, the male literacy rate in India is _____.

Ans
1. 88.61%
2. 70.55%
3. 64.72%
4. 82.14%

Question ID : **26433089251**
Status : **Answered**
Chosen Option : **4**

Q.24 Which of the following Articles of the Constitution of India defines that the Fundamental Duties are only meant for the Indian Citizens and not for foreigners?

Ans
1. Article 46 B
2. Article 51 A
3. Article 67 A
4. Article 81 C

Question ID : **26433086790**
Status : **Answered**
Chosen Option : **2**

Q.25 Name the instrument that is used by meteorologist to measure the solar radiation from the region of the hemisphere of incidence on a flat surface?

Ans
1. Hygrometer
2. Barometer
3. Pyranometer
4. Anemometer

Question ID : **264330142718**
Status : **Answered**
Chosen Option : **3**

Section : **Quantitative Aptitude**

Q.1 In a circular race along a track of length 3600 m, X and Y run at speeds of 27 km/h and 45 km/h, respectively. Suppose they start at the same time and in the same direction, when will they meet again at the starting point?

Ans
1. 1440 sec
2. 720 sec
3. 2200 sec
4. 1200 sec

Question ID : **26433083092**
Status : **Not Answered**
Chosen Option : **--**

Q.2 Aravind deposited ₹18,500 for 5 years at simple interest. After 5 years, he received ₹4,625 as interest. The annual rate of interest was:

Ans
1. 6%
2. 6.5%
3. 5%
4. 7%

Question ID : **264330142260**
Status : **Answered**
Chosen Option : **3**

Q.3 A grocer sells pulses at a profit of 13% and uses weights which are 24% less than the market weight. The percentage of profit (correct to 2 decimal places) earned by him will be:

Ans
1. 45.56%
2. 37.75%
3. 48.68%
4. 42.35%

Question ID : **26433081473**
Status : **Answered**
Chosen Option : **3**

Q.4 Which of the following numbers is NOT divisible by 72?

Ans
1. 359784
2. 426816
3. 486280
4. 754344

Question ID : **264330142676**
Status : **Not Attempted and Marked For Review**
Chosen Option : **--**

Q.5 The third proportional of 16 and 24 will be _____.

Ans
1. 40
2. 30
3. 36
4. 32

Question ID : **264330142532**
Status : **Answered**
Chosen Option : **3**

Q.6 Class A has 20 students scoring average marks of 75, and class B has 30 students scoring average marks of 60. What is the average of both the classes together?

Ans
1. 64
2. 66
3. 68
4. 62

Question ID : **264330103604**
Status : **Answered**
Chosen Option : **2**

Q.7 A number is first increased by 5% and then it is further increased by 20%. The original number is increased by:

Ans
✗ 1. 16%
✗ 2. 30%
✗ 3. 18%
✓ 4. 26%

Question ID : **264330142551**
Status : **Answered**
Chosen Option : **4**

Q.8 Marked price of a TV is listed at ₹24,500. If it's selling price is ₹20,090, then what is the discount percentage?

Ans
✗ 1. 22%
✓ 2. 18%
✗ 3. 20%
✗ 4. 15%

Question ID : **264330102755**
Status : **Answered**
Chosen Option : **2**

Q.9 A, B and C can separately complete a work in 20, 25 and 30 days, respectively. If A works on the first day alone, B on second day alone and C on the third day alone, and this sequence goes on further, in how many days will the entire work be finished?

Ans
✗ 1. $25\frac{4}{15}$
✗ 2. $24\frac{1}{75}$
✗ 3. $25\frac{1}{75}$
✓ 4. $24\frac{4}{15}$

Question ID : **26433075571**
Status : **Answered**
Chosen Option : **4**

Q.10 The mean weight of 32 students in a school is 50 kg. If the weight of the teacher be included, the mean rises by 500 grams. Find the weight of the teacher.

Ans
✗ 1. 63.5 kg
✓ 2. 66.5 kg
✗ 3. 65.5 kg
✗ 4. 64.5 kg

Question ID : **26433058655**
Status : **Answered**
Chosen Option : **1**

Q.11 The internal and external diameters of a hollow hemispherical bowl are 6 cm and 10 cm, respectively. If it is melted and recast into a solid cylinder of diameter 14 cm, what is the height of the cylinder in cm?

Ans
1. 1.1
2. 1.22
3. 1.33
4. 1

Question ID : **26433041645**
Status : **Not Answered**
Chosen Option : **--**

Q.12 Food is available for 27 days for 35 students in a hostel. For how many days will this food be sufficient for 45 students?

Ans
1. 25
2. 22
3. 23
4. 21

Question ID : **26433061084**
Status : **Answered**
Chosen Option : **4**

Q.13 If the cost price is 66% of the selling price, then what is the profit percentage (correct to 2 decimal places)?

Ans
1. 51.52%
2. 50.52%
3. 60.25%
4. 55.62%

Question ID : **264330142239**
Status : **Answered**
Chosen Option : **1**

Q.14 Venkat spends 65% of his income and is able to save ₹1,100 per month. His monthly expenses (correct up to two decimals) are:

Ans
1. ₹2,024.85
2. ₹2,042.85
3. ₹2,402.85
4. ₹2,240.85

Question ID : **26433076372**
Status : **Answered**
Chosen Option : **2**

Q.15 The simple interest earned on ₹7,000 in 2 years at the rate of R% per annum equals to the simple interest earned on ₹5,000 at the rate of 5% per annum in 14 years. The value of R (in percentage) is:

Ans
1. 28%
2. 15%
3. 25%
4. 20%

Question ID : **264330102358**
Status : **Answered**
Chosen Option : **3**

Q.16 Somesh is a shopkeeper who gives two successive discounts on an umbrella marked ₹560. The first discount given is 17%. If the customer Mahesh pays ₹420 for the umbrella, then find the second discount given (correct to two places of decimals).

Ans
1. 4.69%
2. 9.64%
3. 6.49%
4. 6.94%

Question ID : **264330130089**
Status : **Not Answered**
Chosen Option : **--**

Q.17 The sum of two numbers 10373 + 24871 is divisible by:

Ans
1. 7
2. 8
3. 6
4. 13

Question ID : **264330142548**
Status : **Answered**
Chosen Option : **3**

Q.18 The students in three batches of a dance class are in ratio 2 : 3 : 5. If 20 students increase in each batch the ratio changes to 4 : 5 : 7. Find the total number of students in the three batches before the increase.

Ans
1. 120
2. 100
3. 150
4. 80

Question ID : **264330142664**
Status : **Answered**
Chosen Option : **2**

Q.19 If the cost price is 94% of the selling price, then find the profit percentage.

Ans
1. 6.5%
2. 4.6%
3. 6.4%
4. 5.6%

Question ID : **26433076175**
Status : **Answered**
Chosen Option : **3**

Q.20 Find the length of a diagonal of a cuboid whose dimensions are 12 m, 10 m and 8 m. (up to one decimal point)

Ans
1. 18m
2. 16.5m
3. 17m
4. 17.54m

Question ID : **26433075511**
Status : **Answered**
Chosen Option : **2**

Q.21 If 20% of a number is subtracted from a second number and the second number decreases to its 70%, then what is the ratio of the first number to the second number?

Ans
1. 3:2
2. 4:3
3. 2:3
4. 3:4

Question ID : **26433075650**
Status : **Not Answered**
Chosen Option : **--**

Q.22 If $C = \frac{2}{3}$ of D and $D = \frac{3}{8}$ of E, then find the ratio of C : E.

Ans
1. 4:1
2. 1:4
3. 3:4
4. 1:3

Question ID : **264330142554**
Status : **Answered**
Chosen Option : **2**

Q.23 A person covers 48 km at the speed of 8 km/h, 36 km at the speed of 18 km/h and 16 km at the speed of 8 km/h. What is his average speed in covering the whole distance?

Ans
1. 9 km/h
2. 11 km/h
3. 10.5 km/h
4. 10 km/h

Question ID : **264330142262**
Status : **Not Answered**
Chosen Option : **--**

Q.24 An item is bought on a condition that three equal instalments of ₹3,993 are to be paid at a rate of 10% compound interest, compounded annually. The cost of the item is:

Ans
1. ₹10,000
2. ₹9,050
3. ₹9,590
4. ₹9,930 ✔

Question ID : **264330103731**
Status : **Not Answered**
Chosen Option : **--**

Q.25 In Class I, there are 12 students of average age 20 years and in Class II, there are 16 students of average age 23 years. What will be the approximate average age for all the students of these two classes?

Ans
1. 20.7 years
2. 1.53 years
3. 21.7 years ✔
4. 43 years

Question ID : **26433073121**
Status : **Answered**
Chosen Option : **1**

Section : **English Language**

Q.1 Select the most appropriate meaning of the given idiom.

He brought his servant to book for breaking the beautiful showpiece.

Ans
1. Scolded his servant ✔
2. Relieved his servant
3. Rewarded his servant
4. Sent his servant away

Question ID : **264330122973**
Status : **Not Answered**
Chosen Option : **--**

Q.2 Select the most appropriate meaning of the given idiom.

Easier said than done

Ans
1. Not as easy as it appears to be ✔
2. Not as moderate as it appears to be
3. Not as restricted as it appears to be
4. Not as difficult as it appears to be

Question ID : **26433061014**
Status : **Answered**
Chosen Option : **1**

Q.3 **Select the correct spelling of the underlined word from the options.**

She is the most <u>underated</u> cricketer in the country.

Ans
✗ 1. underateed
✗ 2. underatted
✗ 3. undderated
✓ 4. underrated

Question ID : **26433088782**
Status : **Answered**
Chosen Option : **2**

Q.4 **Select the option that can be used as a one-word substitute for the underlined group of words in the given sentence.**

Adversity always presents opportunities for <u>the examination of one's own conscious thoughts and feelings</u>.

Ans
✓ 1. introspection
✗ 2. judgement
✗ 3. evaluation
✗ 4. cognition

Question ID : **26433073850**
Status : **Answered**
Chosen Option : **1**

Q.5 **Select the most appropriate synonym of the underlined word in the following sentence.**

Biosphere reserves are 'learning places for <u>sustainable</u> development'.

Ans
✗ 1. brief
✓ 2. maintainable
✗ 3. temporary
✗ 4. unsuitable

Question ID : **26433059798**
Status : **Answered**
Chosen Option : **2**

Q.6 **Select the option that expresses the given sentence in indirect speech.**
Aravind said, "My teacher is correcting the answer sheets."

Ans
✗ 1. Aravind said his teacher was be corrected the answer sheets.
✗ 2. Aravind said that his teacher is being correcting the answer sheets.
✓ 3. Aravind said that his teacher was correcting the answer sheets.
✗ 4. Aravind said that teacher is corrected the answer sheets.

Question ID : **264330135982**
Status : **Answered**
Chosen Option : **3**

Q.7 Select the option that can be used as a one-word substitute for the given group of words.

The wide variety of shared and different personal and group characteristics among human beings

Ans
✔ 1. Diversity
✘ 2. Viscosity
✘ 3. Community
✘ 4. Intensity

Question ID : **26433060300**
Status : **Answered**
Chosen Option : **3**

Q.8 Select the most appropriate meaning of the given idiom.

To show a clean pair of heels

Ans
✘ 1. To clean shoes fast
✘ 2. Show clean shoes
✘ 3. Show clean feet
✔ 4. To run fast

Question ID : **26433098328**
Status : **Answered**
Chosen Option : **4**

Q.9 Fill in the blank with the most appropriate word that can be used here based on the given context.

We as human beings usually tend to forget that life itself is an accumulated process of _____.

Ans
✔ 1. learning
✘ 2. recalling
✘ 3. remembering
✘ 4. testing

Question ID : **26433059829**
Status : **Answered**
Chosen Option : **1**

Q.10 Parts of the following sentence have been underlined and given as options. Select the option that contains a spelling error.

In the <u>unscientific</u> age or community, there are official <u>repositories</u> of wisdom, such as <u>Egyptian</u> <u>preists</u> and Tibetan Lamas.

Ans
✘ 1. repositories
✘ 2. Egyptian
✘ 3. unscientific
✔ 4. preists

Question ID : **26433088434**
Status : **Answered**
Chosen Option : **1**

Q.11 Select the idiom that gives the most appropriate meaning of the underlined phrase in the following sentence.

'Honesty is the best policy' does not remain valid in the present times of corruption and greed.

Ans
1. Go through thick and thin
2. Put up
3. Keep pace with
4. Hold good

Question ID : **26433086436**
Status : **Answered**
Chosen Option : **1**

Q.12 Select the most appropriate option to fill in the blank.
You must _____ what you cannot cure.

Ans
1. embracing
2. endure
3. state
4. take

Question ID : **26433060056**
Status : **Answered**
Chosen Option : **2**

Q.13 Identify the most appropriate ANTONYM of the underlined word in the given sentence.

Precious stones are expensive because they are not common.

Ans
1. Abundant
2. Rare
3. Natural
4. Extinct

Question ID : **26433060801**
Status : **Answered**
Chosen Option : **2**

Q.14 Choose the correct spelling of the underlined word in the given sentence.

We are going on a hiking expidition.

Ans
1. expedition
2. expedetion
3. exhipidition
4. ixpedition

Question ID : **26433084611**
Status : **Answered**
Chosen Option : **1**

Q.15 Select the option that expresses the given sentence in active voice.
The manager was being scolded by Rushikesh.

Ans
✔ 1. Rushikesh was scolding the manager.
✘ 2. Rushikesh scolded the manager.
✘ 3. Rushikesh has been scolding the manager.
✘ 4. Rushikesh will be scolding the manager.

Question ID : **264330134203**
Status : **Answered**
Chosen Option : **1**

Comprehension:

In the following passage, some words have been deleted. Read the passage carefully and select the most appropriate option to fill in each blank.

Power foods are foods that provide (1) _____ levels of nutrients like fibre, potassium and minerals. With people becoming increasingly health conscious today, a lot of fitness trainers encourage their clients to include these foods in their daily diet to (2) _____ muscle development. There are various ways of incorporating power foods in your daily diet. Of course, the key to enjoying power foods is proper preparation of these foods, the (3) _____ of season-fresh foods and identifying your choice of flavour among power foods.
Some of the recommended power food combinations are those that are prepared in our kitchens on a regular basis. Take for instance, the combination of chickpeas and onions. This combination is a powerful source of iron which is required by the body to transport oxygen to its various parts. Iron (4) _____ can lead to anaemia, fatigue, brain fog and tiredness. A study by the Journal of Agricultural and Food Chemistry says that sulphur compounds in onion and garlic help in the absorption of iron and zinc from chickpeas. The combination is a hit with teenagers who need to be (5) _____ about getting iron in their diet. A quick way to prepare this power food is to make a chickpea salad with chopped onions, chaat masala and cilantro.

SubQuestion No : 16

Q.16 Select the most appropriate option to fill in blank number 1.

Ans
✘ 1. thriving
✔ 2. rich
✘ 3. flourishing
✘ 4. prosperous

Question ID : **26433072017**
Status : **Answered**
Chosen Option : **2**

Comprehension:

In the following passage, some words have been deleted. Read the passage carefully and select the most appropriate option to fill in each blank.

Power foods are foods that provide (1) _____ levels of nutrients like fibre, potassium and minerals. With people becoming increasingly health conscious today, a lot of fitness trainers encourage their clients to include these foods in their daily diet to (2) _____ muscle development. There are various ways of incorporating power foods in your daily diet. Of course, the key to enjoying power foods is proper preparation of these foods, the (3) _____ of season-fresh foods and identifying your choice of flavour among power foods.
Some of the recommended power food combinations are those that are prepared in our kitchens on a regular basis. Take for instance, the combination of chickpeas and onions. This combination is a powerful source of iron which is required by the body to transport oxygen to its various parts. Iron (4) _____ can lead to anaemia, fatigue, brain fog and tiredness. A study by the Journal of Agricultural and Food Chemistry says that sulphur compounds in onion and garlic help in the absorption of iron and zinc from chickpeas. The combination is a hit with teenagers who need to be (5) _____ about getting iron in their diet. A quick way to prepare this power food is to make a chickpea salad with chopped onions, chaat masala and cilantro.

SubQuestion No : 17

Q.17 Select the most appropriate option to fill in blank number 2.

Ans
✗ 1. spike
✗ 2. magnify
✗ 3. intensify
✓ 4. increase

Question ID : **26433072018**
Status : **Answered**
Chosen Option : **4**

Comprehension:

In the following passage, some words have been deleted. Read the passage carefully and select the most appropriate option to fill in each blank.

Power foods are foods that provide (1) _____ levels of nutrients like fibre, potassium and minerals. With people becoming increasingly health conscious today, a lot of fitness trainers encourage their clients to include these foods in their daily diet to (2) _____ muscle development. There are various ways of incorporating power foods in your daily diet. Of course, the key to enjoying power foods is proper preparation of these foods, the (3) _____ of season-fresh foods and identifying your choice of flavour among power foods.
Some of the recommended power food combinations are those that are prepared in our kitchens on a regular basis. Take for instance, the combination of chickpeas and onions. This combination is a powerful source of iron which is required by the body to transport oxygen to its various parts. Iron (4) _____ can lead to anaemia, fatigue, brain fog and tiredness. A study by the Journal of Agricultural and Food Chemistry says that sulphur compounds in onion and garlic help in the absorption of iron and zinc from chickpeas. The combination is a hit with teenagers who need to be (5) _____ about getting iron in their diet. A quick way to prepare this power food is to make a chickpea salad with chopped onions, chaat masala and cilantro.

SubQuestion No : 18

Q.18 Select the most appropriate option to fill in blank number 3.

Ans
✗ 1. wield
✗ 2. apply
✗ 3. handle
✓ 4. use

Question ID : **26433072019**
Status : **Answered**
Chosen Option : **1**

Comprehension:

In the following passage, some words have been deleted. Read the passage carefully and select the most appropriate option to fill in each blank.

Power foods are foods that provide (1) _____ levels of nutrients like fibre, potassium and minerals. With people becoming increasingly health conscious today, a lot of fitness trainers encourage their clients to include these foods in their daily diet to (2) _____ muscle development. There are various ways of incorporating power foods in your daily diet. Of course, the key to enjoying power foods is proper preparation of these foods, the (3) _____ of season-fresh foods and identifying your choice of flavour among power foods.
Some of the recommended power food combinations are those that are prepared in our kitchens on a regular basis. Take for instance, the combination of chickpeas and onions. This combination is a powerful source of iron which is required by the body to transport oxygen to its various parts. Iron (4) _____ can lead to anaemia, fatigue, brain fog and tiredness. A study by the Journal of Agricultural and Food Chemistry says that sulphur compounds in onion and garlic help in the absorption of iron and zinc from chickpeas. The combination is a hit with teenagers who need to be (5) _____ about getting iron in their diet. A quick way to prepare this power food is to make a chickpea salad with chopped onions, chaat masala and cilantro.

SubQuestion No : 19

Q.19 Select the most appropriate option to fill in blank number 4.

Ans
✔ 1. deficiency
✘ 2. inadequacy
✘ 3. lack
✘ 4. drought

Question ID : **26433072020**
Status : **Answered**
Chosen Option : **1**

Comprehension:

In the following passage, some words have been deleted. Read the passage carefully and select the most appropriate option to fill in each blank.

Power foods are foods that provide (1) _____ levels of nutrients like fibre, potassium and minerals. With people becoming increasingly health conscious today, a lot of fitness trainers encourage their clients to include these foods in their daily diet to (2) _____ muscle development. There are various ways of incorporating power foods in your daily diet. Of course, the key to enjoying power foods is proper preparation of these foods, the (3) _____ of season-fresh foods and identifying your choice of flavour among power foods.
Some of the recommended power food combinations are those that are prepared in our kitchens on a regular basis. Take for instance, the combination of chickpeas and onions. This combination is a powerful source of iron which is required by the body to transport oxygen to its various parts. Iron (4) _____ can lead to anaemia, fatigue, brain fog and tiredness. A study by the Journal of Agricultural and Food Chemistry says that sulphur compounds in onion and garlic help in the absorption of iron and zinc from chickpeas. The combination is a hit with teenagers who need to be (5) _____ about getting iron in their diet. A quick way to prepare this power food is to make a chickpea salad with chopped onions, chaat masala and cilantro.

SubQuestion No : 20

Q.20 Select the most appropriate option to fill in blank number 5.

Ans
✘ 1. vibrant
✔ 2. diligent
✘ 3. swamped
✘ 4. immersed

Question ID : **26433072021**
Status : **Answered**
Chosen Option : **1**

Comprehension:

Read the given passage and answer the questions that follow.

"For me, trees have always been the most penetrating preachers. I revere them when they live in tribes and families, in forests and groves. And even more I revere them when they stand alone. They are like lonely persons. Not like hermits who have stolen away out of some weakness, but like great, solitary men, like Beethoven and Nietzsche. In their highest boughs the world rustles, their roots rest in infinity; but they do not lose themselves there, they struggle with all the force of their lives for one thing only: to fulfil themselves according to their own laws, to build up their own form, to represent themselves. Nothing is holier, nothing is more exemplary than a beautiful, strong tree. When a tree is cut down and reveals its naked death-wound to the sun, one can read its whole history in the luminous, inscribed disk of its trunk: in the rings of its years, its scars, all the struggle, all the suffering, all the sickness, all the happiness and prosperity stand truly written, the narrow years and the luxurious years, the attacks withstood, the storms endured. And every young farm-boy knows that the hardest and noblest wood has the narrowest rings, that high on the mountains and in continuing danger the most indestructible, the strongest, the ideal trees grow."

SubQuestion No : 21

Q.21 Where can one read the complete history of a tree?

Ans

✗ 1. On its leaves in sunny days

✗ 2. On its branches when it is full-grown

✗ 3. On its skin when it is counted

✓ 4. On its trunk when it is cut down

Question ID : **26433076129**
Status : **Answered**
Chosen Option : **1**

Comprehension:

Read the given passage and answer the questions that follow.

"For me, trees have always been the most penetrating preachers. I revere them when they live in tribes and families, in forests and groves. And even more I revere them when they stand alone. They are like lonely persons. Not like hermits who have stolen away out of some weakness, but like great, solitary men, like Beethoven and Nietzsche. In their highest boughs the world rustles, their roots rest in infinity; but they do not lose themselves there, they struggle with all the force of their lives for one thing only: to fulfil themselves according to their own laws, to build up their own form, to represent themselves. Nothing is holier, nothing is more exemplary than a beautiful, strong tree. When a tree is cut down and reveals its naked death-wound to the sun, one can read its whole history in the luminous, inscribed disk of its trunk: in the rings of its years, its scars, all the struggle, all the suffering, all the sickness, all the happiness and prosperity stand truly written, the narrow years and the luxurious years, the attacks withstood, the storms endured. And every young farm-boy knows that the hardest and noblest wood has the narrowest rings, that high on the mountains and in continuing danger the most indestructible, the strongest, the ideal trees grow."

SubQuestion No : 22

Q.22 Where does the world rustle, according to the given passage?

Ans

✗ 1. Around the trunk of trees

✗ 2. Over the forest in the sunny days

✓ 3. In the highest boughs of trees

✗ 4. In the deepest roots of trees

Question ID : **26433076128**
Status : **Not Answered**
Chosen Option : **--**

Comprehension:

Read the given passage and answer the questions that follow.

"For me, trees have always been the most penetrating preachers. I revere them when they live in tribes and families, in forests and groves. And even more I revere them when they stand alone. They are like lonely persons. Not like hermits who have stolen away out of some weakness, but like great, solitary men, like Beethoven and Nietzsche. In their highest boughs the world rustles, their roots rest in infinity; but they do not lose themselves there, they struggle with all the force of their lives for one thing only: to fulfil themselves according to their own laws, to build up their own form, to represent themselves. Nothing is holier, nothing is more exemplary than a beautiful, strong tree. When a tree is cut down and reveals its naked death-wound to the sun, one can read its whole history in the luminous, inscribed disk of its trunk: in the rings of its years, its scars, all the struggle, all the suffering, all the sickness, all the happiness and prosperity stand truly written, the narrow years and the luxurious years, the attacks withstood, the storms endured. And every young farm-boy knows that the hardest and noblest wood has the narrowest rings, that high on the mountains and in continuing danger the most indestructible, the strongest, the ideal trees grow."

SubQuestion No : 23

Q.23 Select the most suitable word given in the passage that means 'very good and perfect'.

Ans

✗ 1. Holier

✗ 2. Penetrating

✗ 3. Luminous

✓ 4. Exemplary

Question ID : **26433076130**
Status : **Not Answered**
Chosen Option : **--**

Comprehension:

Read the given passage and answer the questions that follow.

"For me, trees have always been the most penetrating preachers. I revere them when they live in tribes and families, in forests and groves. And even more I revere them when they stand alone. They are like lonely persons. Not like hermits who have stolen away out of some weakness, but like great, solitary men, like Beethoven and Nietzsche. In their highest boughs the world rustles, their roots rest in infinity; but they do not lose themselves there, they struggle with all the force of their lives for one thing only: to fulfil themselves according to their own laws, to build up their own form, to represent themselves. Nothing is holier, nothing is more exemplary than a beautiful, strong tree. When a tree is cut down and reveals its naked death-wound to the sun, one can read its whole history in the luminous, inscribed disk of its trunk: in the rings of its years, its scars, all the struggle, all the suffering, all the sickness, all the happiness and prosperity stand truly written, the narrow years and the luxurious years, the attacks withstood, the storms endured. And every young farm-boy knows that the hardest and noblest wood has the narrowest rings, that high on the mountains and in continuing danger the most indestructible, the strongest, the ideal trees grow."

SubQuestion No : 24

Q.24 Which of the following labels is most appropriate for the author of the given passage?

Ans

✗ 1. Arrogant theorist

✗ 2. Nostalgic dreamer

✓ 3. Environment enthusiast

✗ 4. Social activist

Question ID : **26433076132**
Status : **Not Answered**
Chosen Option : **--**

Comprehension:

Read the given passage and answer the questions that follow.

"For me, trees have always been the most penetrating preachers. I revere them when they live in tribes and families, in forests and groves. And even more I revere them when they stand alone. They are like lonely persons. Not like hermits who have stolen away out of some weakness, but like great, solitary men, like Beethoven and Nietzsche. In their highest boughs the world rustles, their roots rest in infinity; but they do not lose themselves there, they struggle with all the force of their lives for one thing only: to fulfil themselves according to their own laws, to build up their own form, to represent themselves. Nothing is holier, nothing is more exemplary than a beautiful, strong tree. When a tree is cut down and reveals its naked death-wound to the sun, one can read its whole history in the luminous, inscribed disk of its trunk: in the rings of its years, its scars, all the struggle, all the suffering, all the sickness, all the happiness and prosperity stand truly written, the narrow years and the luxurious years, the attacks withstood, the storms endured. And every young farm-boy knows that the hardest and noblest wood has the narrowest rings, that high on the mountains and in continuing danger the most indestructible, the strongest, the ideal trees grow."

SubQuestion No : 25

Q.25 What is the tone of the speaker?

Ans

✔ 1. Emotional

✘ 2. Apathetic

✘ 3. Vituperative

✘ 4. Sarcastic

Question ID : **26433076131**
Status : **Not Answered**
Chosen Option : **--**

Phase-XI/2023/Selection Posts and Selection Posts/Ladakh/2023

Roll Number	Selection Post
Candidate Name	Selection Post
Venue Name	iON Digital Zone iDZ 2 Mathura Road
Exam Date	27/06/2023
Exam Time	11:45 AM - 12:45 PM
Subject	Selection Post Matriculation Level

Section : **General Intelligence**

Q.1 Select the correct combination of mathematical signs to sequentially replace the * signs and to balance the given equation.
62*14*7*18*26

Ans
✗ 1. +,×, =,−
✗ 2. −,+, =,×
✓ 3. =,÷,×,+
✗ 4. =,×,+,−

Question ID : **264330142883**
Status : **Answered**
Chosen Option : **3**

Q.2

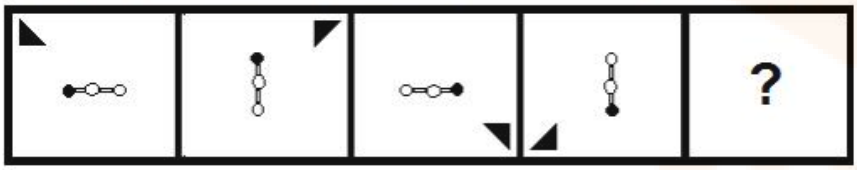

Select the figure that will come next in the following figure series.

Ans
✓ 1.
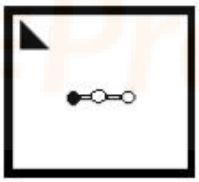
✗ 2.
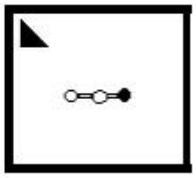
✗ 3.
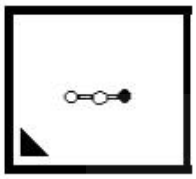
✗ 4.
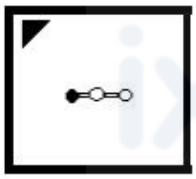

Question ID : **264330143293**
Status : **Answered**
Chosen Option : **1**

Q.3

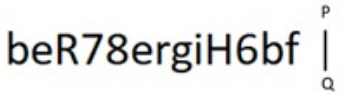

Select the correct mirror image of the given combination when the mirror is placed at 'PQ' as shown below.

Ans

✔ 1. 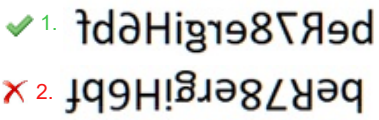

✘ 2.

✘ 3. beR78ergiH6bf

✘ 4. 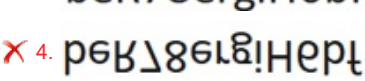

Question ID : **264330143275**
Status : **Answered**
Chosen Option : **1**

Q.4 Select the option that represents the letters that, when sequentially placed from left to right in the blanks below, will complete the letter series.

_G _J Y _ U _ _G _ _Y G U _

Ans

✔ 1. Y U G J Y U J J

✘ 2. Y U G J Y U Y J

✘ 3. Y U G G Y U J J

✘ 4. Y U G J Y U J U

Question ID : **264330142853**
Status : **Answered**
Chosen Option : **1**

Q.5 Three statements are given followed by three conclusions numbered I, II and III. Assuming the statements to be true, even if they seem to be at variance with commonly known facts, decide which of the conclusions logically follow(s) from the statements.

Statements:
All tanks are plates.
All cots are plates.
Some oats are cots.

Conclusions:
I. Some tanks are cots.
II. Some plates are tanks.
III. Some plates are oats.

Ans

✘ 1. Either conclusion I or II follows

✘ 2. Only conclusion II follows

✘ 3. Only conclusion I follows

✔ 4. Both conclusions II and III follow

Question ID : **264330142958**
Status : **Answered**
Chosen Option : **4**

Q.6 'A # B' means 'A is the brother of B'.
'A @ B' means 'A is the daughter of B'.
'A & B' means 'A is the husband of B'.
'A % B' means 'A is the wife of B'.
If W % D # G @ B & M @ I, then how is D related to M?

Ans
✔ 1. Son
✘ 2. Father's father
✘ 3. Father
✘ 4. Grandson

Question ID : **264330142903**
Status : **Answered**
Chosen Option : **1**

Q.7 Select the correct combination of mathematical signs to sequentially replace the * signs and to balance the given equation.
165 * 33 * 26 * 17 * 2 * 19 * 16

Ans
✔ 1. ÷, +, −, ×, +, =
✘ 2. ÷, −, +, −, ×, =
✘ 3. ×, +, −, =, +, ÷
✘ 4. ÷, +, =, +, −, ×

Question ID : **26433057642**
Status : **Answered**
Chosen Option : **1**

Q.8 Select the option that indicates the correct arrangement of the given words in a logical and meaningful order.
1. Seedling
2. Sapling
3. Tree
4. Seed
5. Forest

Ans
✔ 1. 4, 1, 2, 3, 5
✘ 2. 2, 4, 3, 5, 1
✘ 3. 1, 3, 4, 2, 5
✘ 4. 3, 1, 5, 4, 2

Question ID : **264330125995**
Status : **Answered**
Chosen Option : **1**

Q.9

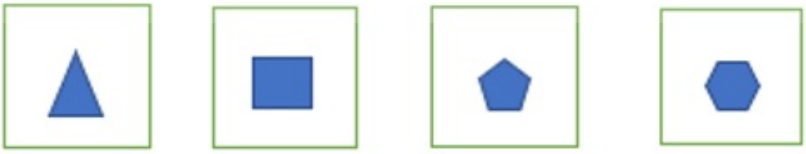

Select the figure that will come next in the following figure series.

Ans

✔ 1. 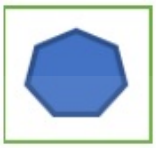

✘ 2. 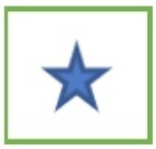

✘ 3. 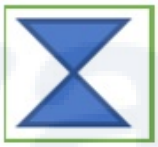

✘ 4. 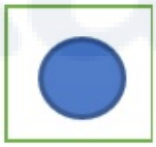

Question ID : **264330143284**
Status : **Answered**
Chosen Option : **1**

Q.10 Three statements are given followed by three conclusions numbered I, II and III. Assuming the statements to be true, even if they seem to be at variance with commonly known facts, decide which of the conclusions logically follow(s) from the statements.

Statements:
No mug is a bucket.
All mugs are cups.
Some cups are spoons.

Conclusions:
I. Some spoons are buckets.
II. Some mugs are spoons.
III. Some cups are not buckets.

Ans
✘ 1. Only conclusions II and III follow
✘ 2. Only conclusions I and II follow
✘ 3. All conclusions follow
✔ 4. Only conclusion III follows

Question ID : **26433091717**
Status : **Answered**
Chosen Option : **4**

Q.11 Select the option that indicates the correct arrangement of the given words in the order in which they appear in an English dictionary.
1. Memoir
2. Menial
3. Melamine
4. Melancholy
5. Memory

Ans
✗ 1. 4, 5, 1, 2, 3
✗ 2. 4, 3, 2, 1, 5
✓ 3. 3, 4, 1, 5, 2
✗ 4. 5, 3, 1, 4, 2

Question ID : **264330126645**
Status : **Answered**
Chosen Option : **3**

Q.12 'A + B' means 'A is the brother of B'.
'A – B' means 'A is the mother of B'.
'A × B' means 'A is the father of B'.
'A ÷ B' means 'A is the sister of B'.
If C × M ÷ S × K – T + Q, then which of the following statements is NOT correct?

Ans
✓ 1. M is T's father's sister.
✗ 2. C is K's father's father.
✗ 3. K is the mother of Q.
✗ 4. S is Q's mother's father.

Question ID : **26433095002**
Status : **Answered**
Chosen Option : **1**

Q.13 Select the option that is related to the fifth letter-cluster in the same way as the second letter-cluster is related to the first letter-cluster and the fourth letter-cluster is related to the third letter-cluster.

RED : GHU :: BLUE : HXOE :: PINK : ?

Ans
✓ 1. NQLS
✗ 2. PLOK
✗ 3. MNHO
✗ 4. JHGF

Question ID : **264330142858**
Status : **Answered**
Chosen Option : **1**

Q.14 Three statements are given, followed by three conclusions numbered I, II and III. Assuming the statements to be true, even if they seem to be at variance with commonly known facts, decide which of the conclusions logically follow(s) from the statements.

Statements:
All schools are colleges.
All colleges are houses.
All houses are roads.

Conclusions:
I. All schools are roads.
II. All schools are houses.
III. All colleges are roads.

Ans
✗ 1. Only conclusions I and III follow.
✗ 2. Only conclusions II and III follow.
✗ 3. Only conclusions I and II follow.
✓ 4. All conclusions follow.

Question ID : **26433095997**
Status : **Answered**
Chosen Option : **4**

Q.15 Select the option that represents the letters that, when sequentially placed from left to right in the blanks below, will complete the letter series.

Q _ C _ Q S _B _ S _ _Q S _ _

Ans
✗ 1. C B C Q C B B C
✓ 2. S B C Q C B C B
✗ 3. S B C B C B Q C
✗ 4. B B C B C B Q C

Question ID : **264330142851**
Status : **Answered**
Chosen Option : **2**

Q.16 Select the option that is related to the third word in the same way as the second word is related to the first word. (The words must be considered as meaningful English words and must NOT be related to each other based on the number of letters/number of consonants/vowels in the word)
Oology : Eggs :: Palaeontology : ?

Ans
✗ 1. Soil
✓ 2. Fossils
✗ 3. Man
✗ 4. Writings

Question ID : **264330142869**
Status : **Not Attempted and Marked For Review**
Chosen Option : **--**

Q.17 Select the option that represents the correct order of the given words as they would appear in an English dictionary.

1. MUSLIN
2. MOUSSE
3. MOUTH
4. MOW
5. MOVE
6. MUCK

Ans
✗ 1. 2,4,3,5,6,1
✗ 2. 5,3,4,2,1,6
✓ 3. 2,3,5,4,6,1
✗ 4. 1,2,3,4,5,6

Question ID : **264330142855**
Status : **Answered**
Chosen Option : **3**

Q.18 Three statements are followed by three conclusions numbered I, II and III. You have to consider these statements to be true, even if they seem to be at variance with commonly known facts. Decide which of the given conclusions logically follow(s) from the given statements.

Statements:
No pigeon is a dove.
Some doves are sparrows.
All sparrows are birds.

Conclusions:
(I) Some sparrows are not pigeons.
(II) Some sparrows are doves.
(III) Some birds are doves.

Ans
✗ 1. Only conclusion I follows
✗ 2. Only conclusion II follows
✗ 3. Either conclusion I or conclusion III follows
✓ 4. All the conclusions I, II and III follow

Question ID : **264330142980**
Status : **Answered**
Chosen Option : **4**

Q.19 Which letter cluster will replace the question mark (?) to complete the given series?
SPIN, RQJM, ?, PSLK, OTMJ

Ans
✓ 1. QRKL
✗ 2. QRLK
✗ 3. RQLK
✗ 4. QPKL

Question ID : **26433056234**
Status : **Answered**
Chosen Option : **1**

Q.20 Which of the following numbers will replace the questionmark (?) in the given number series?
25, 115, 214, 322, ?, 565, 700

Ans
✓ 1. 439
✗ 2. 427
✗ 3. 448
✗ 4. 432

Question ID : **264330142881**
Status : **Answered**
Chosen Option : **1**

Q.21 Select the option that is related to the third term in the same way as the second term is related to the first term and the sixth term is related to the fifth term.
MISSION : NOSSIIM :: PHOENIX : ? :: ORGANIC: CIGANRO

Ans
1. XHOENIP
2. XIOENHP
3. PHEONIX
4. PHOEXIN

Question ID : **264330142837**
Status : **Answered**
Chosen Option : **2**

Q.22 Select the option that represents the letters that, when sequentially placed from left to right in the blanks below, will complete the letter series.
L _ H _ _ L K H C _ _ K H _ _ L _ H C W

Ans
1. K C W W L C W K
2. W C L K L W K L
3. K K C W L K C W
4. L C W K K W C L

Question ID : **26433068991**
Status : **Answered**
Chosen Option : **1**

Q.23 Select the option that is related to the fourth term in the same way as the first term is related to the second term and the fifth term is related to the sixth term
8 : 508 :: ? : 2193 :: 2 : 4

Ans
1. 15
2. 13
3. 19
4. 17

Question ID : **26433040811**
Status : **Answered**
Chosen Option : **2**

Q.24 Select the option that is related to the fifth term in the same way as the second term is related to the first term and the fourth term is related to the third term.
EARLY :YLRAE :: IMAGE : EGAMI :: LASER : ?

Ans
1. RASEL
2. RESAL
3. ERSLA
4. EASRL

Question ID : **264330142833**
Status : **Answered**
Chosen Option : **2**

Q.25 'A # B' means 'A is the daughter of B'.
'A % B' means 'A is the husband of B'.
'A & B' means 'A is the brother of B'.
'A @ B' means 'A is the sister of B'.
If S # P % Q @ T & V % X , then how is S related to X?

Ans
✔ 1. Husband's sister's daughter
✘ 2. Brother
✘ 3. Sister
✘ 4. Husband's brother's daughter

Question ID : **26433091637**
Status : **Answered**
Chosen Option : **1**

Section : **General Awareness**

Q.1 In which of the following sports is the technique clean and jerk used?

Ans
✘ 1. Wrestling
✘ 2. Hammer throw
✘ 3. Body building
✔ 4. Weightlifting

Question ID : **264330142823**
Status : **Answered**
Chosen Option : **4**

Q.2 Which compound is used to remove the skins from tomatoes, potatoes and other fruits and vegetables for canning and as an ingredient in food preservatives that helps prevent mold and bacteria from growing in food?

Ans
✔ 1. Sodium hydroxide
✘ 2. Magnesium bisulphite
✘ 3. Aluminium phosphide
✘ 4. Sodium bicarbonate

Question ID : **264330142708**
Status : **Not Answered**
Chosen Option : **--**

Q.3 How is the molecular weight of fatty acid determined?

Ans
✘ 1. Iodine value
✘ 2. Acid value
✘ 3. Peroxide value
✔ 4. Saponification value

Question ID : **26433064452**
Status : **Not Answered**
Chosen Option : **--**

Q.4 If four resistors of 3 Ω, 4 Ω, 5 Ω and 6 Ω are connected in series, what will be the combined resistance of the four resistors?

Ans
1. 3 Ω
2. 9 Ω
3. 18 Ω
4. 10 Ω

Question ID : **26433053976**
Status : **Answered**
Chosen Option : **3**

Q.5 Which of the following instruments is performed by Nandini and Ragini Shankar?

Ans
1. Veena
2. Sitar
3. Violin
4. Mridangam

Question ID : **264330141393**
Status : **Not Answered**
Chosen Option : **--**

Q.6 What was the theme of Independence Day in the year 2015 in India?

Ans
1. Ye India ka Time Hai
2. Towards True Freedom
3. Yad Karo Kurbani
4. One Country, One People

Question ID : **264330141331**
Status : **Not Answered**
Chosen Option : **--**

Q.7 What was the style of architecture used in Laxmi Vilas Palace of Vadodara, Gujarat?

Ans
1. Indo-Islamic
2. Hindu Temple
3. Indo-Saracenic
4. Mughal

Question ID : **26433090746**
Status : **Answered**
Chosen Option : **3**

Q.8 Which of the following is the highest peak of South India?

Ans
1. Doda Betta
2. Mahendragiri
3. Anai Mudi
4. Makurti

Question ID : **26433097121**
Status : **Answered**
Chosen Option : **1**

Q.9 In which of the following years, did the Nawab of Awadh accept the Subsidiary Alliance, introduced by Lord Wellesley, Governor General of British India?

Ans
✔ 1. 1801
✘ 2. 1806
✘ 3. 1796
✘ 4. 1809

Question ID : **26433065544**
Status : **Answered**
Chosen Option : **1**

Q.10 Kamalini and Nalini Asthana, the dancer duo have been conferred with the Padma Shri in 2022. They are renowned for which of the following dance forms?

Ans
✘ 1. Kuchipudi
✘ 2. Manipuri
✘ 3. Bharatnatyam
✔ 4. Kathak

Question ID : **26433099196**
Status : **Not Answered**
Chosen Option : **--**

Q.11 Which of the following is considered as small earthquakes in underground caves and mines which are caused by the seismic waves produced by the eruption of rock on the surface?

Ans
✘ 1. Explosion earthquake
✔ 2. Collapse earthquake
✘ 3. Reservoir induced earthquakes
✘ 4. Volcanic earthquake

Question ID : **264330142721**
Status : **Answered**
Chosen Option : **2**

Q.12 Which of the following classical dance forms begins with a drum playing performance called 'Kelikottu'?

Ans
✘ 1. Bharatanatyam
✘ 2. Odissi
✘ 3. Kuchipudi
✔ 4. Kathakali

Question ID : **264330141322**
Status : **Not Answered**
Chosen Option : **--**

Q.13 Mariyappan Thangavelu and Sharad Kumar won Silver and Bronze in which sport at the Tokyo Paralympics?

Ans
✔ 1. High Jump
✘ 2. Shot Put
✘ 3. Weightlifting
✘ 4. Shooting

Question ID : **264330142685**
Status : **Not Answered**
Chosen Option : **--**

Q.14 **Which of the following Articles of the Constitution of India states that no religious instructions shall be provided in any education institution wholly maintained out of state funds?**

Ans
✗ 1. Article 40
✗ 2. Article 68
✗ 3. Article 54
✓ 4. Article 28

Question ID : **26433086813**
Status : **Answered**
Chosen Option : **4**

Q.15 **Who was appointed as the Chief Economic Advisor of the Government of India in January 2022?**

Ans
✗ 1. M Jagdish Kumar
✗ 2. Sanjeev Sanyal
✓ 3. V Anantha Nageswaran
✗ 4. Madhavi Puri

Question ID : **26433072895**
Status : **Answered**
Chosen Option : **1**

Q.16 **When were the general elections to the Legislative Assembly of the National Capital Territory held for the first time?**

Ans
✗ 1. 1990
✓ 2. 1993
✗ 3. 1992
✗ 4. 1991

Question ID : **264330113421**
Status : **Not Answered**
Chosen Option : **--**

Q.17 **In 1921–22, farmers of the Malabar seacoast of Kerala undertook a great uprising, which is known as the _____.**

Ans
✗ 1. Munda uprising
✓ 2. Moplah uprising
✗ 3. Santhal uprising
✗ 4. Kol uprising

Question ID : **264330106577**
Status : **Answered**
Chosen Option : **2**

Q.18 **Which of the following indicators presents a picture of occupational structure and unemployment in India?**

Ans
✗ 1. Literacy rate
✗ 2. Per capita income
✗ 3. Sex ratio
✓ 4. Work participation rate

Question ID : **264330109516**
Status : **Answered**
Chosen Option : **2**

Q.19 Karmayogi Bharat owns and operates the digital assets and platforms for the online training of _____.

Ans
✔ 1. civil servants
✘ 2. defence personnel
✘ 3. social activists
✘ 4. academicians

Question ID : **26433079548**
Status : **Not Answered**
Chosen Option : **--**

Q.20 Who is the author of the novel 'A Suitable Boy' which is one of the longest novel?

Ans
✘ 1. Salman Rushdie
✘ 2. R K Narayan
✔ 3. Vikram Seth
✘ 4. Rohinton Mistry

Question ID : **264330141390**
Status : **Not Answered**
Chosen Option : **--**

Q.21 Who is given the credit for starting the Gupta era?

Ans
✘ 1. Samudragupta
✘ 2. Chandragupta II
✘ 3. Kumaragupta
✔ 4. Chandragupta I

Question ID : **264330108996**
Status : **Answered**
Chosen Option : **3**

Q.22 Rohan Bopanna and Ramkumar Ramanathan got a direct entry into the doubles main draw of the fourth edition of which of the following tennis tournaments that began in January 2022?

Ans
✘ 1. Qatar ExxonMobil Open
✘ 2. Dubai Duty Free Tennis Championships
✘ 3. BNP Paribas Open
✔ 4. Tata Open Maharashtra

Question ID : **264330142690**
Status : **Not Answered**
Chosen Option : **--**

Q.23 What does the "Green Revolution" refers to in Indian Agriculture?

Ans
✘ 1. Increase in Agro based industries
✘ 2. Increase in forest cover
✘ 3. Increase in land under grassland
✔ 4. Spectacular increase in production of food grains

Question ID : **26433089203**
Status : **Answered**
Chosen Option : **4**

Q.24 Who is a marginal worker as per the standard census definition in India?

Ans
1. A person who works for less than 100 days in a year
2. A person who works for less than 200 days in a year
3. A person who works for less than 183 days in a year
4. A person who works for less than 150 days in a year

Question ID : **264330109872**
Status : **Not Answered**
Chosen Option : **--**

Q.25 Buland Darwaza at Fatehpur Sikri is a gateway to which of the following mosques?

Ans
1. Moti Masjid
2. Jama Masjid
3. Adhai Din Ka Jhonpra
4. Jamali Kamali

Question ID : **26433081946**
Status : **Answered**
Chosen Option : **1**

Section : **Quantitative Aptitude**

Q.1 P borrows ₹5,00,000 from the bank which charges 18% simple interest per annum at the start of the year. He pays 11 equal monthly instalments of ₹40,000 and his bike at the end of the year to pay the amount. What is the value of the bike given?

Ans
1. 1,50,000
2. 1,75,000
3. 1,25,000
4. 1,10,000

Question ID : **264330112104**
Status : **Not Attempted and Marked For Review**
Chosen Option : **--**

Q.2 Find the fourth proportion to the numbers 20, 32 and 36.

Ans
1. 52
2. 48
3. 49.4
4. 57.6

Question ID : **264330142533**
Status : **Answered**
Chosen Option : **4**

Q.3 The mean proportional between $(3+\sqrt{5})$ and $(15-\sqrt{125})$ is _____.

Ans
1. $3\sqrt{5}$
2. $5\sqrt{2}$
3. $9\sqrt{5}$
4. $2\sqrt{5}$ ✔

Question ID : **26433091917**
Status : **Answered**
Chosen Option : **4**

Q.4 **If 45 men can build a wall of 360 m length in 18 days, how many men will take 15 days to build a similar type of wall of length 180 m?**

Ans
1. 29 men
2. 27 men ✔
3. 21 men
4. 25 men

Question ID : **26433065005**
Status : **Answered**
Chosen Option : **2**

Q.5 The curved surface area of a hemisphere is 693 cm^2. Its radius will be _____.
(Take $\pi = \frac{22}{7}$.)

Ans
1. 10.5 CM ✔
2. 9 cm
3. 10 CM
4. 9.5 cm

Question ID : **264330142761**
Status : **Answered**
Chosen Option : **1**

Q.6 **What is the remainder when 4^{999} is divided by 7?**

Ans
1. 2
2. 4
3. 1 ✔
4. 3

Question ID : **264330126163**
Status : **Answered**
Chosen Option : **3**

Q.7 A merchant bought two qualities of rice at the rate of Rs.120/kg and Rs.220/kg. In 72 kg of the second quality rice, how much rice (in kg) of the first quality should be mixed so that the resulting mixture may be sold at the rate of Rs.280/kg to earn a profit of 40%?

Ans
1. 20
2. 22
3. 15
4. 18

Question ID : **26433063197**
Status : **Answered**
Chosen Option : **4**

Q.8 Sanjib's salary was initially reduced by 50% and then boosted by 50%. What percentage of his salary does he lose?

Ans
1. 0%
2. 15%
3. 25%
4. 10%

Question ID : **264330142582**
Status : **Answered**
Chosen Option : **3**

Q.9 If the salary of Reeta is 25% more than the salary of Geeta, then the salary of Geeta is how much percentage less than the salary of Reeta?

Ans
1. 20%
2. 15%
3. 25%
4. 30%

Question ID : **26433075648**
Status : **Answered**
Chosen Option : **1**

Q.10 A shopkeeper gives a 25% discount on the marked price of an item. If the selling price of the item is ₹150, then its marked price is:

Ans
1. ₹300
2. ₹500
3. ₹200
4. ₹100

Question ID : **26433058968**
Status : **Answered**
Chosen Option : **3**

Q.11 A bus travels at 70 km/h. How much distance will it travel in 36 minutes?

Ans
1. 45 km
2. 40 km
3. 39 km
4. 42 km

Question ID : **264330142245**
Status : **Answered**
Chosen Option : **4**

Q.12 A is the average of 10 given numbers. B is the average after 2 of the numbers were replaced by 3 other different numbers. The average of the removed numbers is 48 and the average of the newly included numbers is 56. If A + B = 438, then the value of A − B is:

Ans
1. 21
2. 14
3. 12
4. 26

Question ID : **264330103692**
Status : **Answered**
Chosen Option : **2**

Q.13 A shopkeeper is purchasing goods from a wholesaler. The wholesaler is selling 1265 units of goods to the shopkeeper after gaining the sale price of 165 units of goods. What is the gain percentage of the wholesaler?

Ans
1. 15%
2. 20%
3. 25%
4. 18%

Question ID : **26433082503**
Status : **Answered**
Chosen Option : **1**

Q.14 The simple interest on a sum of ₹8,000 for 2 years is ₹720. What is rate of interest per annum?

Ans
1. 5.5%
2. 5%
3. 6%
4. 4.5%

Question ID : **264330142276**
Status : **Answered**
Chosen Option : **4**

Q.15 In a division problem, the divisor is 12 times the quotient and 9 times the remainder. If the remainder is 96, then find the dividend.

Ans
1. 62304
2. 62404
3. 62205
4. 62208

Question ID : **264330142235**
Status : **Answered**
Chosen Option : **1**

Q.16 While playing cards, a man loses 75% of his money in the first round, 75% of the remaining in the second round, and 75% of the remaining in the third round. If he is left with Rs.100, how much money does he have initially?

Ans
✔ 1. Rs.6,400
✘ 2. Rs.2,400
✘ 3. Rs.1,600
✘ 4. Rs.3,200

Question ID : **26433073107**
Status : **Answered**
Chosen Option : **1**

Q.17 The mean proportional of 11 and 44 is:

Ans
✔ 1. 22
✘ 2. 27.5
✘ 3. 25
✘ 4. 33

Question ID : **264330103330**
Status : **Answered**
Chosen Option : **1**

Q.18 A store declares a discount scheme as "Buy 1 shampoo bottle and get 60% off on another shampoo of same quality, size and of the same price." What is the profit percentage of the store, if each shampoo bottle has the cost price 60% below the marked price?

Ans
✘ 1. 60%
✘ 2. 64%
✔ 3. 75%
✘ 4. 54%

Question ID : **26433063212**
Status : **Answered**
Chosen Option : **3**

Q.19 A shopkeeper sells pens for ₹12 each, notebooks for ₹25 each and notebook covers for ₹8 each. What is the average price per item (in ₹) if he sells 5 pens, 8 notebooks and 16 notebook covers (rounded off to two decimal places)?

Ans
✔ 1. 13.38
✘ 2. 18.13
✘ 3. 13.83
✘ 4. 18.31

Question ID : **26433085425**
Status : **Answered**
Chosen Option : **1**

Q.20 A and B can do a piece of work in 16 days and 12 days, respectively. Both work for 4 days and then A goes away. Find how long will B take to complete the remaining work.

Ans
✘ 1. 8 days
✘ 2. 7 days
✘ 3. 6 days
✔ 4. 5 days

Question ID : **26433075507**
Status : **Answered**
Chosen Option : **4**

Q.21 By selling 20 items, a shopkeeper gains the selling price of 5 items. His gain percentage is:

Ans

✗ 1. $16\frac{2}{3}\%$

✗ 2. 25%

✓ 3. $33\frac{1}{3}\%$

✗ 4. 30%

Question ID : **26433087357**
Status : **Answered**
Chosen Option : **3**

Q.22 A bus is running at a speed of 60 km/h to cover a distance in 50 min. To reduce the time of the journey to 20 min, at what speed (in km/h) should the bus run?

Ans

✗ 1. 120

✗ 2. 90

✗ 3. 140

✓ 4. 150

Question ID : **264330142525**
Status : **Answered**
Chosen Option : **4**

Q.23 In a parallelogram, one of the parallel sides is 16 cm and the other side is 12 cm. If the perpendicular distance between the two parallel sides of dimension 16 cm is 24 cm, then the perpendicular distance between its other two parallel sides is :

Ans

✗ 1. 16 cm

✗ 2. 12 cm

✓ 3. 32 cm

✗ 4. 24 cm

Question ID : **26433081736**
Status : **Not Attempted and Marked For Review**
Chosen Option : **--**

Q.24 A certain sum, at a certain rate of simple interest, amounts to ₹2,225 in 4 years and to ₹2,606 in 8 years. Find the sum (in ₹).

Ans

✗ 1. 1,344

✗ 2. 1,240

✗ 3. 1,143

✓ 4. 1,844

Question ID : **264330102356**
Status : **Answered**
Chosen Option : **4**

Q.25 A TV manufacturer sells an item to a wholesale dealer at a profit of 8%. The wholesaler sells the same to a retailer at a profit of 10%. The retailer in turn sells it to a customer for ₹11,050 thereby earning a profit of 15%. The cost price of the manufacturer is: (Consider integral part only)

Ans
1. ₹8,000
2. ₹8,088
3. ₹7,088
4. ₹8,888

Question ID : **26433081022**
Status : **Answered**
Chosen Option : **2**

Section : **English Language**

Q.1 Select the most appropriate option to fill in the blank.

The streets are empty today as _____ a holiday.

Ans
1. was
2. its
3. it's
4. is

Question ID : **26433060079**
Status : **Answered**
Chosen Option : **3**

Q.2 Select the option that expresses the given sentence in active voice.
Paddy is grown by the farmers of this village.

Ans
1. The farmers of this village grew paddy.
2. The farmers of this village have grown paddy.
3. The farmers of this village grow paddy.
4. The farmers of this village had grown paddy

Question ID : **264330135919**
Status : **Answered**
Chosen Option : **3**

Q.3 Select the most appropriate ANTONYM to replace the italicised word.

There is a/an *abundance* of fertile soil and magnificent grazing land.

Ans
1. dearth
2. plenitude
3. adequacy
4. plethora

Question ID : **26433059647**
Status : **Answered**
Chosen Option : **1**

Q.4 **Choose the correct spelling of the underlined word in the given sentence.**

The world is governed by several elemenyts.

Ans
✗ 1. elyments
✓ 2. elements
✗ 3. aliments
✗ 4. eliments

Question ID : **26433084612**
Status : **Answered**
Chosen Option : **2**

Q.5 **Identify the sentence that contains no spelling errors.**

Ans
✗ 1. An Ethical Hacker identifies software vulanerabilities so that business owners may adress them before a baleful hacker uncovers them.
✗ 2. An Ethickal Hacker identifies software vulnerabilities so that bussiness owners may address them before a baleful hacker uncovers them.
✓ 3. An Ethical Hacker identifies software vulnerabilities so that business owners may address them before a baleful hacker uncovers them.
✗ 4. An Ethickal Hacker identifies software vulanerabilities so that business owners may adress them before a baleful hacker uncovers them.

Question ID : **26433088542**
Status : **Answered**
Chosen Option : **3**

Q.6 **Choose the option which means the same as the underlined segment.**

His deep study of the case uncovered more problems .

Ans
✓ 1. opened a Pandora's box
✗ 2. opened the fire on
✗ 3. opened conversation
✗ 4. opened a season on

Question ID : **264330120537**
Status : **Answered**
Chosen Option : **1**

Q.7 **Select the option that can be used as a one-word substitute for the underlined group of words in the given sentence.**

He was severe in his manner, due to his rigidly puritanical outlook.

Ans
✓ 1. austere
✗ 2. faithful
✗ 3. precise
✗ 4. authentic

Question ID : **26433073849**
Status : **Answered**
Chosen Option : **1**

Q.8 Identify the INCORRECTLY spelt word from the options given.

Ans
✔ 1. Bangel
✘ 2. Angle
✘ 3. Angel
✘ 4. Bagel

Question ID : **26433088463**
Status : **Answered**
Chosen Option : **1**

Q.9 Select the most appropriate ANTONYM of the word 'Unworthy' from the given sentence.
Unethical behaviour like saying mean or nasty things is intolerable to a noble person

Ans
✘ 1. Intolerable
✔ 2. Noble
✘ 3. Nasty
✘ 4. Unethical

Question ID : **264330143251**
Status : **Answered**
Chosen Option : **2**

Q.10 Select the most appropriate option to fill in the blank.

Although the jury system is fundamentally _____, no one has ever come up with a better one.

Ans
✘ 1. sorted
✘ 2. appealing
✘ 3. flawless
✔ 4. flawed

Question ID : **26433060986**
Status : **Answered**
Chosen Option : **4**

Q.11 Identify the idiom that best expresses the meaning of the underlined group of words.

He is <u>in a very bad situation</u> after being caught with drugs at school.

Ans
✘ 1. Last resort
✔ 2. In dire straits
✘ 3. Square an account
✘ 4. At cross purposes

Question ID : **264330121051**
Status : **Answered**
Chosen Option : **2**

Q.12 Select the option that can be used as a one-word substitute for the given group of words.

A floating container anchored to the sea bottom, so used for directing ships and warning them of possible danger

Ans
✔ 1. Buoy
✘ 2. Deck
✘ 3. Cabin
✘ 4. Channel

Question ID : **26433060301**
Status : **Answered**
Chosen Option : **1**

Q.13 Select the most appropriate meaning of the underlined idiom/phrase in the given sentence.

Henry said he would help with the rent, but he <u>left me in the lurch</u>.

Ans
✘ 1. To comfort someone
✔ 2. To desert someone
✘ 3. To impersonate someone
✘ 4. To blame someone

Question ID : **26433088224**
Status : **Answered**
Chosen Option : **2**

Q.14 Select the idiom that gives the most appropriate meaning of the underlined phrase in the following sentence.

My neighbour <u>has decided</u> to join the air force.

Ans
✔ 1. Made up his mind
✘ 2. Made a clean sweep
✘ 3. Made a fuss
✘ 4. Made his own way

Question ID : **26433086438**
Status : **Answered**
Chosen Option : **1**

Q.15 Select the correct direct narration of the given sentence.
Prem said that he had been listening to music for an hour.

Ans
✔ 1. Prem said, “I have been listening to music for an hour.”
✘ 2. Prem said, “He has listening to music for an hour.”
✘ 3. Prem said, “He has be listened to music for an hour.”
✘ 4. Prem said, “I had listened to music for an hour.”

Question ID : **264330132787**
Status : **Marked For Review**
Chosen Option : **1**

Comprehension:

In the following passage, some words have been deleted. Read the passage carefully and select the most appropriate option to fill in each blank.
All drivers are affected by road rage, whether they are directly or indirectly (1)_____. Individual coping qualities (2)_____ the behaviour of stressful drivers. Instead of being enraged over circumstances beyond their control, drivers (3)_____ learn to be patient. On the road, we must be (4)_____ to control our own emotions. Road raged drivers are also more likely to (5)_____ more traffic offences.

SubQuestion No : 16

Q.16 Select the most appropriate option to fill in blank number 1.

Ans

✗ 1. involves

✗ 2. involving

✗ 3. involve

✓ 4. involved

Question ID : **26433096335**
Status : **Answered**
Chosen Option : **4**

Comprehension:

In the following passage, some words have been deleted. Read the passage carefully and select the most appropriate option to fill in each blank.
All drivers are affected by road rage, whether they are directly or indirectly (1)_____. Individual coping qualities (2)_____ the behaviour of stressful drivers. Instead of being enraged over circumstances beyond their control, drivers (3)_____ learn to be patient. On the road, we must be (4)_____ to control our own emotions. Road raged drivers are also more likely to (5)_____ more traffic offences.

SubQuestion No : 17

Q.17 Select the most appropriate option to fill in blank number 2.

Ans

✓ 1. influence

✗ 2. increase

✗ 3. apply

✗ 4. multiply

Question ID : **26433096336**
Status : **Answered**
Chosen Option : **1**

Comprehension:

In the following passage, some words have been deleted. Read the passage carefully and select the most appropriate option to fill in each blank.
All drivers are affected by road rage, whether they are directly or indirectly (1)_____. Individual coping qualities (2)_____ the behaviour of stressful drivers. Instead of being enraged over circumstances beyond their control, drivers (3)_____ learn to be patient. On the road, we must be (4)_____ to control our own emotions. Road raged drivers are also more likely to (5)_____ more traffic offences.

SubQuestion No : 18

Q.18 Select the most appropriate option to fill in blank number 3.

Ans

✓ 1. must

✗ 2. ought

✗ 3. can

✗ 4. to

Question ID : **26433096337**
Status : **Answered**
Chosen Option : **1**

Comprehension:

In the following passage, some words have been deleted. Read the passage carefully and select the most appropriate option to fill in each blank.
All drivers are affected by road rage, whether they are directly or indirectly (1)_____. Individual coping qualities (2)_____ the behaviour of stressful drivers. Instead of being enraged over circumstances beyond their control, drivers (3)_____ learn to be patient. On the road, we must be (4)_____ to control our own emotions. Road raged drivers are also more likely to (5)_____ more traffic offences.

SubQuestion No : 19

Q.19 Select the most appropriate option to fill in blank number 4.

Ans
✔ 1. able
✘ 2. consistent
✘ 3. oblige
✘ 4. brave

Question ID : **26433096338**
Status : **Answered**
Chosen Option : **1**

Comprehension:

In the following passage, some words have been deleted. Read the passage carefully and select the most appropriate option to fill in each blank.
All drivers are affected by road rage, whether they are directly or indirectly (1)_____. Individual coping qualities (2)_____ the behaviour of stressful drivers. Instead of being enraged over circumstances beyond their control, drivers (3)_____ learn to be patient. On the road, we must be (4)_____ to control our own emotions. Road raged drivers are also more likely to (5)_____ more traffic offences.

SubQuestion No : 20

Q.20 Select the most appropriate option to fill in blank number 5.

Ans
✔ 1. incur
✘ 2. proceed
✘ 3. reflect
✘ 4. drag

Question ID : **26433096339**
Status : **Answered**
Chosen Option : **1**

Comprehension:

Read the given passage and answer the question that follows.

A sparrow is a small bird which is found throughout the world. There are many different species of sparrows. Sparrows are only about four to six inches in length. Many people appreciate their beautiful song. Sparrows prefer to build their nests in low places, usually on the ground, clumps of grass, low trees and low bushes. In cities they build their nests in building nooks or holes. They rarely build their nests in high places. They build their nests out of twigs, grasses and plant fibres. Their nests are usually small and well-built structures. Female sparrows lay four to six eggs at a time. The eggs are white with reddish brown spots. They hatch between eleven to fourteen days. Both the male and female parents care for the young. Insects are fed to the young after hatching. The large feet of the sparrows are used for scratching seeds. Adult sparrows mainly eat seeds. Sparrows can be found almost everywhere, where there are humans. Many people throughout the world enjoy these delightful birds.
The sparrows are some of the few birds that engage in dust bathing. Sparrows first scratch a hole in the ground with their feet, then lie in it and fling dirt or sand over their bodies with flicks of their wings. They also bathe in water, or in dry or melting snow. Water bathing is similar to dust bathing, with the sparrow standing in shallow water and flicking water over its back with its wings, also ducking its head under the water. Both activities are social, with up to a hundred birds participating at once, and is followed by preening and sometimes group singing.

SubQuestion No : 21

Q.21 What is the structure of the passage?

Ans
- ✗ 1. Compare and Contrast
- ✗ 2. Cause and Effect
- ✓ 3. Process Writing
- ✗ 4. Problems and Solution

Question ID : **26433072780**
Status : **Answered**
Chosen Option : **3**

Comprehension:

Read the given passage and answer the question that follows.

A sparrow is a small bird which is found throughout the world. There are many different species of sparrows. Sparrows are only about four to six inches in length. Many people appreciate their beautiful song. Sparrows prefer to build their nests in low places, usually on the ground, clumps of grass, low trees and low bushes. In cities they build their nests in building nooks or holes. They rarely build their nests in high places. They build their nests out of twigs, grasses and plant fibres. Their nests are usually small and well-built structures. Female sparrows lay four to six eggs at a time. The eggs are white with reddish brown spots. They hatch between eleven to fourteen days. Both the male and female parents care for the young. Insects are fed to the young after hatching. The large feet of the sparrows are used for scratching seeds. Adult sparrows mainly eat seeds. Sparrows can be found almost everywhere, where there are humans. Many people throughout the world enjoy these delightful birds.
The sparrows are some of the few birds that engage in dust bathing. Sparrows first scratch a hole in the ground with their feet, then lie in it and fling dirt or sand over their bodies with flicks of their wings. They also bathe in water, or in dry or melting snow. Water bathing is similar to dust bathing, with the sparrow standing in shallow water and flicking water over its back with its wings, also ducking its head under the water. Both activities are social, with up to a hundred birds participating at once, and is followed by preening and sometimes group singing.

SubQuestion No : 22

Q.22 What is the central theme of the passage?

Ans
- ✗ 1. About the food eaten by sparrows
- ✓ 2. About the lifestyle of sparrows
- ✗ 3. About the nest-building style of sparrows
- ✗ 4. About the bathing style of sparrows

Question ID : **26433072781**
Status : **Answered**
Chosen Option : **2**

Comprehension:

Read the given passage and answer the question that follows.

A sparrow is a small bird which is found throughout the world. There are many different species of sparrows. Sparrows are only about four to six inches in length. Many people appreciate their beautiful song. Sparrows prefer to build their nests in low places, usually on the ground, clumps of grass, low trees and low bushes. In cities they build their nests in building nooks or holes. They rarely build their nests in high places. They build their nests out of twigs, grasses and plant fibres. Their nests are usually small and well-built structures. Female sparrows lay four to six eggs at a time. The eggs are white with reddish brown spots. They hatch between eleven to fourteen days. Both the male and female parents care for the young. Insects are fed to the young after hatching. The large feet of the sparrows are used for scratching seeds. Adult sparrows mainly eat seeds. Sparrows can be found almost everywhere, where there are humans. Many people throughout the world enjoy these delightful birds.
The sparrows are some of the few birds that engage in dust bathing. Sparrows first scratch a hole in the ground with their feet, then lie in it and fling dirt or sand over their bodies with flicks of their wings. They also bathe in water, or in dry or melting snow. Water bathing is similar to dust bathing, with the sparrow standing in shallow water and flicking water over its back with its wings, also ducking its head under the water. Both activities are social, with up to a hundred birds participating at once, and is followed by preening and sometimes group singing.

SubQuestion No : 23

Q.23 How can one describe sparrows?

Ans
- ✗ 1. Sparrows are loving
- ✗ 2. Sparrows are good parents
- ✓ 3. Sparrows are found everywhere
- ✗ 4. Sparrows are good

Question ID : **26433072782**
Status : **Answered**
Chosen Option : **3**

Comprehension:

Read the given passage and answer the question that follows.

A sparrow is a small bird which is found throughout the world. There are many different species of sparrows. Sparrows are only about four to six inches in length. Many people appreciate their beautiful song. Sparrows prefer to build their nests in low places, usually on the ground, clumps of grass, low trees and low bushes. In cities they build their nests in building nooks or holes. They rarely build their nests in high places. They build their nests out of twigs, grasses and plant fibres. Their nests are usually small and well-built structures. Female sparrows lay four to six eggs at a time. The eggs are white with reddish brown spots. They hatch between eleven to fourteen days. Both the male and female parents care for the young. Insects are fed to the young after hatching. The large feet of the sparrows are used for scratching seeds. Adult sparrows mainly eat seeds. Sparrows can be found almost everywhere, where there are humans. Many people throughout the world enjoy these delightful birds.
The sparrows are some of the few birds that engage in dust bathing. Sparrows first scratch a hole in the ground with their feet, then lie in it and fling dirt or sand over their bodies with flicks of their wings. They also bathe in water, or in dry or melting snow. Water bathing is similar to dust bathing, with the sparrow standing in shallow water and flicking water over its back with its wings, also ducking its head under the water. Both activities are social, with up to a hundred birds participating at once, and is followed by preening and sometimes group singing.

SubQuestion No : 24

Q.24 What is the tone of the passage?

Ans
- ✗ 1. Biased
- ✗ 2. Speculative
- ✓ 3. Descriptive
- ✗ 4. Apologetic

Question ID : **26433072783**
Status : **Answered**
Chosen Option : **3**

Comprehension:

Read the given passage and answer the question that follows.

A sparrow is a small bird which is found throughout the world. There are many different species of sparrows. Sparrows are only about four to six inches in length. Many people appreciate their beautiful song. Sparrows prefer to build their nests in low places, usually on the ground, clumps of grass, low trees and low bushes. In cities they build their nests in building nooks or holes. They rarely build their nests in high places. They build their nests out of twigs, grasses and plant fibres. Their nests are usually small and well-built structures. Female sparrows lay four to six eggs at a time. The eggs are white with reddish brown spots. They hatch between eleven to fourteen days. Both the male and female parents care for the young. Insects are fed to the young after hatching. The large feet of the sparrows are used for scratching seeds. Adult sparrows mainly eat seeds. Sparrows can be found almost everywhere, where there are humans. Many people throughout the world enjoy these delightful birds.
The sparrows are some of the few birds that engage in dust bathing. Sparrows first scratch a hole in the ground with their feet, then lie in it and fling dirt or sand over their bodies with flicks of their wings. They also bathe in water, or in dry or melting snow. Water bathing is similar to dust bathing, with the sparrow standing in shallow water and flicking water over its back with its wings, also ducking its head under the water. Both activities are social, with up to a hundred birds participating at once, and is followed by preening and sometimes group singing.

SubQuestion No : 25

Q.25 Select the most appropriate ANTONYM of the given word.

Everywhere

Ans
✗ 1. Little
✗ 2. Somewhere
✗ 3. Rare
✓ 4. Nowhere

Question ID : **26433072779**
Status : **Answered**
Chosen Option : **4**

Phase-XI/2023/Selection Posts and Selection Posts/Ladakh/2023

Roll Number	Selection Post
Candidate Name	Selection Post
Venue Name	Sarthak Educational Trust
Exam Date	27/06/2023
Exam Time	2:30 PM - 3:30 PM
Subject	Selection Post Higher Secondary Level

Section : **General Intelligence**

Q.1 Select the combination of letters that when sequentially placed in the blanks of the given series will complete the series.
ABZ, BCY, CDX, DEW, _ _ _

Ans
✔ 1. EFV
✘ 2. EGH
✘ 3. EGV
✘ 4. EFG

Question ID : **26433078819**
Status : **Answered**
Chosen Option : **1**

Q.2

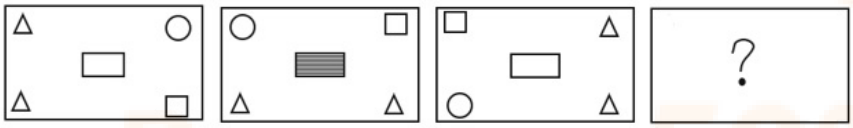

Select the figure from among the given options that can replace the question mark (?) in the following series.

Ans
✘ 1.
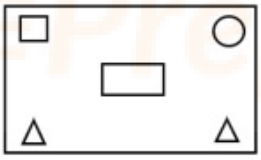
✔ 2.
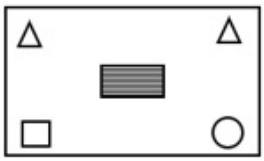
✘ 3.
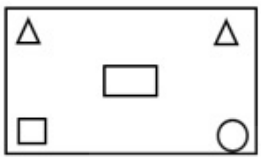
✘ 4.
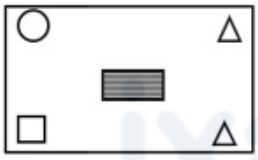

Question ID : **264330142413**
Status : **Not Attempted and Marked For Review**
Chosen Option : **--**

Q.3 In this question, three statements are given, followed by two conclusions numbered I and II. Assuming the statements to be true, even if they seem to be at variance with commonly known facts, decide which of the conclusions logically follows/follow from the statements.
Statements:
I. All planets are asteroids.
II. All orbits are asteroids.
III. No star is an asteroid.
Conclusions:
I. No planet is a star.
II. No star is an orbit.

Ans
1. Only conclusion I follows
2. Neither conclusion I nor II follows
3. Only conclusion II follows
4. Both conclusions I and II follow

Question ID : **264330104060**
Status : **Answered**
Chosen Option : **4**

Q.4 'B + D' means 'B is the father-in-law of D'.
'B & D' means 'B is the brother of D'.
'B # D' means 'B is the wife of D'.
'B $ D' means 'B is the son of D'.
'B @ D' means 'B is the mother of D'.
If O is the only child of his parents, then which of the given options is true in reference to the following expression?
M # L & N @ O $ P + R

Ans
1. R is the wife of O.
2. L and P are siblings.
3. N has only one son and one daughter
4. N is the mother of R.

Question ID : **264330142504**
Status : **Not Attempted and Marked For Review**
Chosen Option : **--**

Q.5 Select the correct combination of mathematical signs to sequentially replace the * signs and balance the given equation.

15 * 5 * 16 * 15 * 2 * 61

Ans
1. ÷, ×, +, ÷, =
2. ÷, ×, +, −, =
3. −, ×, +, ÷, =
4. ÷, ×, −, ÷, =

Question ID : **26433097196**
Status : **Answered**
Chosen Option : **2**

Q.6 Select the option that is related to the fifth letter cluster in the same way as the second letter cluster is related to the first letter cluster and the fourth letter cluster is related to the third letter cluster.
THEME : VFEOC: : WORLD : YMRNB : : OTHER : ?

Ans
1. PSHHP
2. PRGHP
3. QRHGP
4. QSHGQ

Question ID : **26433068312**
Status : **Answered**
Chosen Option : **3**

Q.7 If,
'C % D' means 'C is the brother of D',
'C & D' means 'C is the mother of D',
'C × D' means 'C is the husband of D',
'C # D' means 'C is the sister of D',
'C $ D' means 'C is the son of D',
'C @ D' means 'C is the father of D',
then how is P related to U in the following expression?
P # Q % R & D $ T @ U

Ans
✗ 1. Grand daughter
✓ 2. Mother's sister
✗ 3. Sister
✗ 4. Mother-in-law

Question ID : **264330142506**
Status : **Answered**
Chosen Option : **2**

Q.8 In a certain code language, 'PLANT' is written as 'QMAMS' and 'TREES' is written as 'USEDR'. How will 'SHRUB' be written in that language?

Ans
✗ 1. TIRTB
✗ 2. TIRAT
✓ 3. TIRTA
✗ 4. TIRTV

Question ID : **26433068637**
Status : **Answered**
Chosen Option : **3**

Q.9

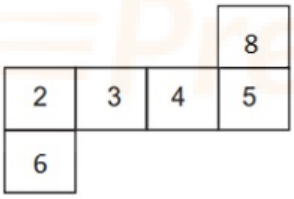

If the given sheet is folded to form a cube, which of the given figures is NOT possible?

Ans
✓ 1. 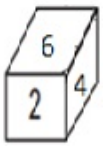

✗ 2. 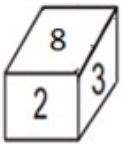

✗ 3. 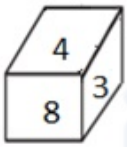

✗ 4. 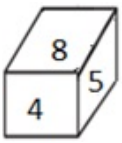

Question ID : **264330142440**
Status : **Answered**
Chosen Option : **1**

Q.10 In a certain code language, 'FICTION' is coded as 'C70' and 'DUSTILY' is coded as 'A106'. How will 'ENDGAME' be coded in that language?

Ans
✔ 1. B44
✘ 2. B32
✘ 3. Y78
✘ 4. U63

Question ID : **264330118646**
Status : **Not Attempted and Marked For Review**
Chosen Option : **--**

Q.11 Select the option that is related to the fifth letter-cluster in the same way as the second letter-cluster is related to the first letter-cluster and the fourth letter-cluster is related to the third letter-cluster.
ADMIRE: BCOGUB :: THANKS : UGCLNP :: RESULT : ?

Ans
✘ 1. SDUROQ
✘ 2. SDURPQ
✔ 3. SDUSOQ
✘ 4. SDTROQ

Question ID : **26433057261**
Status : **Answered**
Chosen Option : **1**

Q.12 Which of the following numbers will replace the question mark (?) in the given series?
9, 45, 180, ?, 1080, 1080

Ans
✔ 1. 540
✘ 2. 520
✘ 3. 360
✘ 4. 480

Question ID : **264330142408**
Status : **Not Attempted and Marked For Review**
Chosen Option : **--**

Q.13 Select the option that represents the correct order of the given words as they would appear in an English dictionary.
1. Patent
2. Paternalism
3. Patchwork
4. Paternity
5. Paternal

Ans
✘ 1. 4, 1, 5, 2, 3
✘ 2. 2, 4, 5, 1, 3
✘ 3. 3, 5, 1, 4, 2
✔ 4. 3, 1, 5, 2, 4

Question ID : **26433057886**
Status : **Answered**
Chosen Option : **4**

Q.14 **Select the option that is related to the fifth letter-cluster in the same way as the second letter-cluster is related to the first letter-cluster and the fourth letter-cluster is related to the third letter-cluster.**
CART : UTDG :: DREW : XGUH :: ENDS : ?

Ans
1. TGRJ
2. TFQI
3. TGQI
4. TFQJ

Question ID : **26433056190**
Status : **Answered**
Chosen Option : **2**

Q.15

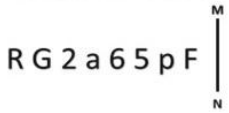

Select the correct mirror image of the given combination when the mirror is placed at MN as shown.

Ans
1. 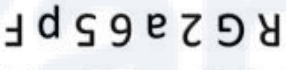
2. 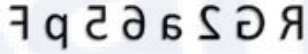
3. Fp56a2GR
4. 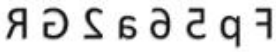

Question ID : **264330142419**
Status : **Answered**
Chosen Option : **2**

Q.16 **'P % Q' means 'P is the brother of Q'**
'P + Q' means 'P is the daughter of Q'.
'P = Q' means 'P is the son of Q'.
'P # Q' means 'P is the wife of Q'.
If L % M + N # R = S, how is L related to S?

Ans
1. Son's son
2. Son
3. Brother
4. Daughter's son

Question ID : **264330122205**
Status : **Answered**
Chosen Option : **1**

Q.17 **Arrange the following words in a logical and meaningful order.**
1.Tree
2.Sprout
3.Sapling
4.Seed
5.Seedling

Ans
1. 2, 4, 3, 5, 1
2. 2, 4, 5, 3, 1
3. 4, 5, 2, 3, 1
4. 4, 2, 5, 3, 1

Question ID : **26433091417**
Status : **Answered**
Chosen Option : **3**

Q.18 Select the option that is related to the third word in the same way as the second word is related to the first word. (The words must be considered as meaningful English words and must NOT be related to each other based on the number of letters/number of consonants/vowels in the word)
Time : Second :: Mass : ?

Ans
1. Measurement
2. Kilogram
3. Scale
4. Commodity

Question ID : **264330142463**
Status : **Answered**
Chosen Option : **1**

Q.19 Select the combination of letters that when sequentially placed from left to right in the blanks of the given series will complete the letter series.
P Q _ _ T _ _ R S T P _ R _ T _ Q _ S T

Ans
1. S R P Q Q S R P
2. S R P Q Q S P R
3. R S P Q Q S P R
4. R S P Q S Q R P

Question ID : **264330142488**
Status : **Answered**
Chosen Option : **3**

Q.20 In a certain code language, 'COIN' is written as '615928' and 'MINT' is written as '2692840'.How will 'HERO' be written in that language?

Ans
1. 81018
2. 8101830
3. 1653615
4. 16536

Question ID : **264330142448**
Status : **Answered**
Chosen Option : **3**

Q.21 In a certain code language, 'CACTUS' is written as 'ACTCSU' and 'DESERT' is written as 'EDESTR'. How will 'SAFARI' be written in that language?

Ans
1. ASAFRI
2. ARAIFS
3. AARFIS
4. ASAFIR

Question ID : **264330103791**
Status : **Answered**
Chosen Option : **4**

Q.22 Which of the following numbers will replace the question mark (?) in the given series?
136, 204, 306, ?, 688.5

Ans
✔ 1. 459
✘ 2. 419
✘ 3. 446
✘ 4. 476

Question ID : **264330142409**
Status : **Not Attempted and Marked For Review**
Chosen Option : **--**

Q.23 Read the given statements and conclusions carefully. Assuming that the information given in the statements is true, even if it appears to be at variance with commonly known facts, decide which of the given conclusions logically follow(s) from the statements.

Statements:
Some gems are stones.
Some gems are rocks.
All rocks are diamonds.

Conclusions:
I. Some diamonds are rocks.
II. Some stones are rocks.
III. Some gems are diamonds.

Ans
✘ 1. Only conclusion I follows
✔ 2. Only conclusions I and III follow
✘ 3. Only conclusions I and II follow
✘ 4. Only conclusions II and III follow

Question ID : **264330142509**
Status : **Answered**
Chosen Option : **2**

Q.24 Select the correct option that indicates the arrangement of the given words in the order in which they appear in an English dictionary.
1. Lenient
2. Lessons
3. Liberalization
4. Literal
5. License

Ans
✘ 1. 5,2,3,4,1
✘ 2. 2,1,3,5,4
✔ 3. 1,2,3,5,4
✘ 4. 4,1,3,2,5

Question ID : **26433057963**
Status : **Answered**
Chosen Option : **3**

Q.25 In a certain code language, 'INDIA' is written as 'KPFKC' and 'CHINA' is written as 'EJKPC'. How will 'JAPAN' be written in that language?

Ans
✘ 1. LCRQP
✘ 2. LCREP
✘ 3. LCRCO
✔ 4. LCRCP

Question ID : **26433068638**
Status : **Answered**
Chosen Option : **4**

Q.1 How many Directive Principles of the original list in the Indian Constitution were amended by the 44th Amendment Act of 1978?

Ans
✗ 1. Three
✓ 2. One
✗ 3. Two
✗ 4. Four

Question ID : **264330113404**
Status : **Not Answered**
Chosen Option : **--**

Q.2 Jyoti Prasad Agarwala was a music composer popularly called 'Rupkonwar' in the state of _____.

Ans
✗ 1. Madhya Pradesh
✗ 2. Rajasthan
✗ 3. Gujarat
✓ 4. Assam

Question ID : **264330141603**
Status : **Not Answered**
Chosen Option : **--**

Q.3 What is the aim of the Annapurna Yojana of the Government of India?

Ans
✗ 1. To provide food grains to children
✗ 2. To provide food grains to women
✗ 3. To provide food to all
✓ 4. To provide food grains to senior citizens

Question ID : **264330110662**
Status : **Answered**
Chosen Option : **2**

Q.4 Which of the following architects designed the Gateway of India?

Ans
✗ 1. Herbert Baker
✓ 2. George Wittet
✗ 3. Henry Irwin
✗ 4. Lauri Baker

Question ID : **264330130885**
Status : **Not Answered**
Chosen Option : **--**

Q.5 Which of the following texts lays down minute details of the administrative and military organization during the Mauryan empire?

Ans
✗ 1. Brihat Samhita
✗ 2. Nitisara
✗ 3. Shulba Sutra
✓ 4. Arthashastra

Question ID : **264330111367**
Status : **Answered**
Chosen Option : **4**

Q.6 The Bahmani kingdom was founded by Alauddin Bahman Shah in _____.

Ans
1. 1345
2. 1346
3. 1347
4. 1336

Question ID : **26433081943**
Status : **Not Answered**
Chosen Option : **--**

Q.7 Which of the following Articles of the Constitution of India provides that there shall be a Legislative Assembly for the National Capital Territory of Delhi?

Ans
1. Article 231AA
2. Article 239AA
3. Article 233AA
4. Article 237AA

Question ID : **264330113422**
Status : **Not Answered**
Chosen Option : **--**

Q.8 Raja and Radha Reddy received the Sangeet Natak Akademi Award for their contribution to _____ dance.

Ans
1. Sattriya
2. Kathak
3. Kathakali
4. Kuchipudi

Question ID : **264330110266**
Status : **Not Answered**
Chosen Option : **--**

Q.9 Kumudini Lakhia is an exponent of which Indian classical dance form?

Ans
1. Kathak
2. Kuchipudi
3. Odissi
4. Sattriya

Question ID : **264330141651**
Status : **Not Answered**
Chosen Option : **--**

Q.10 Who among the following returned his/her medal of Kaisar-i-Hind in 1920?

Ans
1. S Subramania Iyer
2. Sarojini Naidu
3. Rabindranath Tagore
4. Mahatma Gandhi

Question ID : **26433071416**
Status : **Answered**
Chosen Option : **4**

Q.11 What is another name for Bardoli Chheerha?

Ans
✗ 1. Mango shower
✓ 2. Nor Westers
✗ 3. Blossom shower
✗ 4. Loo

Question ID : **264330141932**
Status : **Not Answered**
Chosen Option : **--**

Q.12 'Moonwalk', a memoir is written by which famous music personality?

Ans
✓ 1. Michael Jackson
✗ 2. Stevie Wonder
✗ 3. Bob Dylan
✗ 4. Kurt Cobain

Question ID : **26433064621**
Status : **Answered**
Chosen Option : **1**

Q.13 Plants which are grown under shade are known as:

Ans
✗ 1. Monocots
✗ 2. Helophytes
✗ 3. psamophytes
✓ 4. Sciophytes

Question ID : **26433066642**
Status : **Not Answered**
Chosen Option : **--**

Q.14 Which of the following states won the Vijay Hazare Trophy 2021 in December at Jaipur?

Ans
✗ 1. Haryana
✗ 2. Tamil Nadu
✓ 3. Himachal Pradesh
✗ 4. Punjab

Question ID : **26433090652**
Status : **Answered**
Chosen Option : **2**

Q.15 The Taxation Laws (Amendment) Act, 2021, amends the Income Tax Act of _____.

Ans
✓ 1. 1961
✗ 2. 1974
✗ 3. 1995
✗ 4. 1988

Question ID : **26433090630**
Status : **Not Answered**
Chosen Option : **--**

Q.16 The average male literacy rate in India as per the 2011 census was _____.

Ans
1. 65.21%
2. 70.2%
3. 95.6%
4. 82.14%

Question ID : **264330109511**
Status : **Answered**
Chosen Option : **4**

Q.17 On which day of the Hindu calendar is the festival of Holi celebrated?

Ans
1. Chaitra Poornima
2. Chaitra Saptami
3. Falgun Poornima
4. Falgun Amawasya

Question ID : **264330141649**
Status : **Not Answered**
Chosen Option : **--**

Q.18 Match the columns.

Phylum	Animal
i. Protozoa	a. Roundworm
ii. Nematoda	b. Amoeba
iii. Arthropoda	c. Star fish
iv. Echinodermata	d. Cockroach

Ans
1. i - a, ii - b, iii - d, iv - c
2. i - a, ii - b, iii - c, iv - d
3. i - b, ii - a, iii - d, iv - c
4. i - b, ii - a, iii - c, iv - d

Question ID : **26433054031**
Status : **Not Answered**
Chosen Option : **--**

Q.19 In December 2022, who among the following became the first woman President of the Indian Olympic Association?

Ans
1. Saina Nehwal
2. Kunjarani Devi
3. Mary Kom
4. PT Usha

Question ID : **264330132595**
Status : **Answered**
Chosen Option : **3**

Q.20 In India, during a meeting of the Legislative Assembly or Council, if there is no quorum, it shall be the duty of the _____ to adjourn the House or suspend the meeting.

Ans
1. Chairman/Governor
2. Speaker/Chairman
3. Governor/Chief Minister
4. Speaker/Chief Minister

Question ID : **264330110133**
Status : **Answered**
Chosen Option : **2**

Q.21 In which of the following years did the Indian team win the ODI cricket world cup?

Ans
1. 2015
2. 2007
3. 2011
4. 2019

Question ID : **264330103808**
Status : **Answered**
Chosen Option : **4**

Q.22 Select the natural port of India from the following.

Ans
1. Mumbai Port
2. Chennai Port
3. Deendayal Port
4. Kolkata Port

Question ID : **26433082184**
Status : **Answered**
Chosen Option : **4**

Q.23 What is the ratio by mass of hydrogen and oxygen in water?

Ans
1. 1 : 8
2. 1 : 4
3. 2 : 5
4. 2 : 3

Question ID : **26433055756**
Status : **Not Answered**
Chosen Option : **--**

Q.24 Who among the following sportspersons has been awarded the Major Dhyan Chand Khel Ratna Award 2022?

Ans
1. Shri Raj Singh
2. Shri Bimal Prafulla Ghosh
3. Shri Sharath Kamal Achanta
4. Shri Dinesh Jawahar Lad

Question ID : **264330130855**
Status : **Not Answered**
Chosen Option : **--**

Q.25 **Which of the following characteristics is INCORRECT about the tropical evergreen forests of India?**

Ans
- ✗ 1. These forests are well-stratified.
- ✗ 2. In these forests, trees reach great heights of up to 60 m or above.
- ✗ 3. They are found in warm and humid areas.
- ✓ 4. These forests receive annual precipitation of below 150 cm.

Question ID : **264330142266**
Status : **Answered**
Chosen Option : **4**

Section : **Quantitative Aptitude**

Q.1

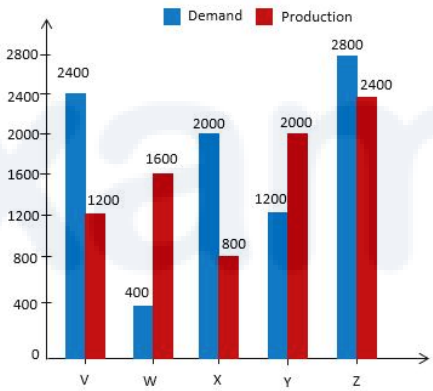

The following chart represents the demand and production of five companies V, W, X, Y and Z.

If K% of the production of company W equals the production of company Z, then K equals:

Ans
- ✗ 1. 155
- ✗ 2. 45
- ✓ 3. 150
- ✗ 4. 40

Question ID : **26433075524**
Status : **Not Answered**
Chosen Option : **--**

Q.2

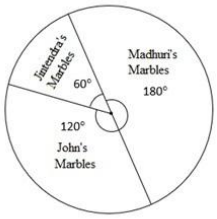

Study the given pie-chart and answer the question that follows.

If the pie-chart shows the distribution of 36 marbles among 3 persons, then the number of marbles Madhuri has is:

Ans
- ✗ 1. 8
- ✗ 2. 12
- ✗ 3. 16
- ✓ 4. 18

Question ID : **264330141224**
Status : **Answered**
Chosen Option : **4**

Q.3 Abhay can do a work in 22 days. Nidhi is 28% more efficient than Abhay. The number of days Nidhi will take to do the same piece of work is:

Ans

✔ 1. $17\frac{3}{16}$

✘ 2. $16\frac{3}{17}$

✘ 3. $17\frac{1}{16}$

✘ 4. $16\frac{1}{17}$

Question ID : **26433081478**
Status : **Answered**
Chosen Option : **1**

Q.4 A varies directly with B. When A = 52, B = 91. Find the value of A when B = 126.

Ans

✘ 1. 76

✘ 2. 84

✔ 3. 72

✘ 4. 70

Question ID : **264330103275**
Status : **Not Attempted and Marked For Review**
Chosen Option : **--**

Q.5 What is the selling price of a calculator if a shopkeeper allows two successive discounts of 7% each on its marked price of Rs.500?

Ans

✘ 1. Rs.430.25

✘ 2. Rs.440.85

✘ 3. Rs.435.00

✔ 4. Rs.432.45

Question ID : **26433073085**
Status : **Answered**
Chosen Option : **4**

Q.6 The average score in a test for 50 students is 44. Out of the total students, 40% of the students are girls and the rest are boys. The average score of boys is 20% less than that of girls. What is the average score of girls?

Ans

✔ 1. 50

✘ 2. 54

✘ 3. 48

✘ 4. 52

Question ID : **264330104156**
Status : **Answered**
Chosen Option : **1**

Q.7 Mohan divides 18935 by a certain number. If the quotient and the remainder he gets are 102 and 65, respectively, then the divisor is:

Ans
✗ 1. 155
✗ 2. 165
✗ 3. 175
✓ 4. 185

Question ID : **26433090295**
Status : **Not Answered**
Chosen Option : **--**

Q.8 If 4 tan A = 3, then $\cos^2 A - \sin^2 A$ equals:

Ans
✗ 1. $\frac{1}{5}$
✓ 2. $\frac{7}{25}$
✗ 3. $\frac{9}{25}$
✗ 4. $\frac{3}{5}$

Question ID : **264330141580**
Status : **Answered**
Chosen Option : **2**

Q.9 Mohan purchases a table at an MRP of ₹800, at a discount of 10%. If he sells it at ₹900, then the profit percentage is:

Ans
✗ 1. 20% profit
✓ 2. 25% profit
✗ 3. 15% profit
✗ 4. 30% profit

Question ID : **26433099598**
Status : **Answered**
Chosen Option : **2**

Q.10 What would be the simple interest on principle amount of ₹2 lakh for 3 years at a rate of 8% per annum?

Ans
✗ 1. ₹32,000
✓ 2. ₹48,000
✗ 3. ₹40,000
✗ 4. ₹36,000

Question ID : **26433074291**
Status : **Answered**
Chosen Option : **2**

Q.11 Simplify 52 × 52 - 48 × 48.

Ans
1. 386
2. 400 ✔
3. 424
4. 326

Question ID : **264330141411**
Status : **Answered**
Chosen Option : **2**

Q.12 A sum of Rs.84,000 is deposited in a bank on simple interest at the rate of 15% for the period of 3 years. How much Simple Interest (in Rs.) will be received?

Ans
1. Rs.37,800 ✔
2. Rs.38,700
3. Rs.37,200
4. Rs.39,800

Question ID : **26433075070**
Status : **Answered**
Chosen Option : **1**

Q.13 If 36 litres of 20% milk solution is mixed with 48 litres of 10% milk solution, then what will be the percentage concentration of milk in the final solution?

Ans
1. 14.28% ✔
2. 15.48%
3. 12.38%
4. 13.36%

Question ID : **264330126558**
Status : **Answered**
Chosen Option : **1**

Q.14 A silver puja thali set marked at ₹10,000 is sold with two successive discounts of 10% and 5%. An additional 5% discount is offered if the payment is made in cash mode. Find the selling price of the article on cash payment.

Ans
1. ₹8,212.50
2. ₹8,122.50 ✔
3. ₹8,100.50
4. ₹8,200.50

Question ID : **264330103407**
Status : **Answered**
Chosen Option : **2**

Q.15 The distance between two places is 1200 km. To cover this distance, a person X takes 5 hours lesser than another person Y, whose average speed is 40 km/h lesser than that of X. The time taken by Y to complete the travel is:

Ans
1. 16 hours
2. 14 hours
3. 18 hours
4. 15 hours ✔

Question ID : **26433061315**
Status : **Not Answered**
Chosen Option : **--**

Q.16 A sells an article to B at a gain of 16%, B sells it to C at a loss of 15%, and C sells it to D at a gain of 20%. If the difference between the profits earned by C and A is ₹248, then the loss (in ₹) incurred by B is:

Ans
1. 1250
2. 1075
3. 1160 ✔
4. 1025

Question ID : **264330104178**
Status : **Not Attempted and Marked For Review**
Chosen Option : **--**

Q.17 Melting a hemisphere of radius 7 cm, four small identical spheres are made. What is the radius of these spheres?

Ans
1. 3 cm
2. 3.5 cm ✔
3. 4 cm
4. 4.5 cm

Question ID : **26433081740**
Status : **Not Answered**
Chosen Option : **--**

Q.18

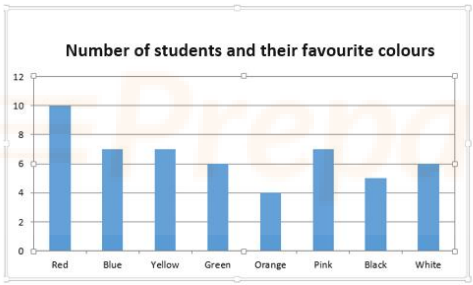

The given bar graph reflects the data on the favourite colours of several students in a class. Suppose the students are divided into two groups, A and B, with those in Group A choosing one of Red, Green, Orange or Pink as the favourite colour and those in Group B choosing any of the other four colours as the favourite. How many more students were there in Group A than in Group B as per the bar graph?

Ans
1. 2 ✔
2. 0
3. 1
4. 3

Question ID : **26433076126**
Status : **Not Answered**
Chosen Option : **--**

Q.19 Which of the following is NOT divisible by 4?

Ans
1. 67547172
2. 56783294 ✔
3. 73568916
4. 80936292

Question ID : **264330122063**
Status : **Answered**
Chosen Option : **2**

Q.20 Let A,B,C be the mid-points of sides XY,YZ and XZ, respectively of ΔXYZ. If the area of ΔXYZ is 8464 "cm^2", then find the area (in "cm^2") of ΔABC.

Ans
✔ 1. 2116
✘ 2. 1812
✘ 3. 1516
✘ 4. 3112

Question ID : **264330126537**
Status : **Not Attempted and Marked For Review**
Chosen Option : **--**

Q.21 A goods train, travelling at constant speed, crossed two persons walking in the same direction (as that of the train) in 11.6 seconds and 11.8 seconds, respectively. The first person was walking at 5.85 km/h, while the second was walking at 6.3 km/h. What was the speed of the train (in km/h)?

Ans
✘ 1. 32.5
✘ 2. 32.6
✔ 3. 32.4
✘ 4. 32.2

Question ID : **264330103282**
Status : **Not Answered**
Chosen Option : **--**

Q.22 If the numerator of a fraction is increased by 12% and its denominator is reduced by 8%, it gives a new fraction $\frac{16}{17}$. What is the original fraction?

Ans
✔ 1. $\frac{92}{119}$
✘ 2. $\frac{23}{28}$
✘ 3. $\frac{28}{23}$
✘ 4. $\frac{119}{92}$

Question ID : **26433080300**
Status : **Not Attempted and Marked For Review**
Chosen Option : **--**

Q.23 A, B and C can do a piece of work in 20 days, 30 days and 60 days, respectively, working alone. How soon can the work be done if A is assisted by B and C each on every alternate day?

Ans
✘ 1. $\frac{40}{3}$ days
✘ 2. $\frac{28}{3}$ days
✘ 3. $\frac{37}{4}$ days
✔ 4. $\frac{53}{4}$ days

Question ID : **26433076111**
Status : **Not Attempted and Marked For Review**
Chosen Option : **--**

Q.24 In ΔABC, P and Q are the middle points of the sides AB and AC, respectively. R is a point on the segment PQ such that PR : RQ = 1 : 4. If PR = 5 cm, then BC = ?

Ans
1. 46 cm
2. 50 cm
3. 48 cm
4. 44 cm

Question ID : **264330141578**
Status : **Not Answered**
Chosen Option : **--**

Q.25 The ratio of Rahul's age and his son Aman's age is 9 : 1 and the product of their ages is 144. What will be the sum of their ages after four years?

Ans
1. 40
2. 44
3. 48
4. 46

Question ID : **264330124002**
Status : **Not Attempted and Marked For Review**
Chosen Option : **--**

Section : **English Language**

Q.1 The following sentence has been split into four segments. Identify the segment that contains a grammatical error.
We must / take care / of one other / in times of crisis.

Ans
1. take care
2. in times of crisis
3. We must
4. of one other

Question ID : **264330142378**
Status : **Not Attempted and Marked For Review**
Chosen Option : **--**

Q.2 Select the option that expresses the given sentence in direct speech.
Bibiya asked the doctor if she could get the discharge in the morning.

Ans
1. Bibiya asked the doctor, "Can I get the discharge in the morning?"
2. Bibiya asked the doctor, "How can I get the discharge in the morning?"
3. Bibiya asked the doctor, "Could I have got the discharge in the morning?"
4. Bibiya asked the doctor, "If I can get the discharge in the morning?"

Question ID : **264330136455**
Status : **Answered**
Chosen Option : **1**

Q.3 **Select the option that will improve the underlined part of the given sentence.**
It is wrong to make accusations without will have any proof.

Ans
✗ 1. without has any proof
✗ 2. without being have any proof
✗ 3. without to be have any proof
✓ 4. without having any proof

Question ID : **264330142374**
Status : **Answered**
Chosen Option : **4**

Q.4 **Select the option that can be used as a one-word substitute for the given group of words.**

Social organisation where males are heads of families

Ans
✗ 1. Matriarchy
✓ 2. Patriarchy
✗ 3. Polygamy
✗ 4. Hierarchy

Question ID : **26433073907**
Status : **Answered**
Chosen Option : **2**

Q.5 **Select the option that expresses the given sentence in passive voice.**

He ordered the police to pursue the robber and his gang.

Ans
✓ 1. The police were ordered to pursue the robber and his gang.
✗ 2. Order the police to pursue the robber gang.
✗ 3. Pursue the robber and gang were the orders by police.
✗ 4. The robber and gang were pursued.

Question ID : **26433093197**
Status : **Answered**
Chosen Option : **1**

Q.6 **Select the most appropriate synonym of the given word.**
Instant

Ans
✓ 1. Immediate
✗ 2. Precise
✗ 3. Anticipated
✗ 4. Gradual

Question ID : **26433063114**
Status : **Answered**
Chosen Option : **1**

Q.7 **Select the most appropriate ANTONYM of the underlined word.**
The old man was not only <u>infirm</u> but also blind and was unable to move around by himself.

Ans
✔ 1. Robust
✘ 2. Diffident
✘ 3. Anaemic
✘ 4. Hospitable

Question ID : **26433073370**
Status : **Answered**
Chosen Option : **1**

Q.8 **Select the most appropriate meaning of the given idiom.**

I don't buy it

Ans
✘ 1. Purchasing should be controlled
✘ 2. Only good decisions can be agreed on
✔ 3. I am not convinced
✘ 4. I do not like to buy

Question ID : **26433089005**
Status : **Answered**
Chosen Option : **3**

Q.9 **Select the most appropriate option to fill in the blank.**
Plastic pollution is _____ the oceans' ecosystem, but humanity doesn't take serious action against it.

Ans
✘ 1. deciding
✘ 2. aiming
✘ 3. making
✔ 4. affecting

Question ID : **26433097028**
Status : **Answered**
Chosen Option : **4**

Q.10 **Select the most appropriate antonym of the given word.**

Keen

Ans
✔ 1. Insensitive
✘ 2. Accurate
✘ 3. Perceptive
✘ 4. Subtle

Question ID : **26433060978**
Status : **Answered**
Chosen Option : **1**

Q.11 Parts of the following sentence have been underlined and given as options. Select the option that contains a spelling error.

How simple for the English businesman to word a cable that would be intelligible to Italian, Turkish and Chinese firms? If statesmen could discuss directly and accurately the problems.

Ans
1. statesmen
2. intelligible
3. businesman
4. firms

Question ID : **26433088430**
Status : **Answered**
Chosen Option : **3**

Q.12 Select the most appropriate ANTONYM of the given word from the following sentence.
Artificial
My uncle, who is a native of Australia, is a logical thinker and says that natural and unnatural stones both look beautiful in gold jewellery.

Ans
1. Unnatural
2. Native
3. Natural
4. Logical

Question ID : **26433072812**
Status : **Answered**
Chosen Option : **3**

Q.13 Select the most appropriate option to fill in the blank.
Every cloud has a _____ lining.

Ans
1. diffused
2. silver
3. blue
4. grey

Question ID : **26433098873**
Status : **Answered**
Chosen Option : **2**

Q.14 Parts of the following sentence have been underlined and given as options. Select the option that contains a spelling error.

It remains for us to apply the tools of selection, rejection or compresion in order to understand.

Ans
1. compresion
2. rejection
3. selection
4. understand

Question ID : **26433088427**
Status : **Answered**
Chosen Option : **1**

Q.15 Select the option that expresses the given sentence in direct speech.
Liam asked if we could proceed with the award ceremony.

Ans
✔ 1. Liam said, "Can we proceed with the award ceremony?"
✘ 2. Liam said, "Will we proceed with the award ceremony?"
✘ 3. Liam said, "Should we proceed with the award ceremony?"
✘ 4. Liam said, "Could we please proceed with the award ceremony?"

Question ID : **264330133423**
Status : **Answered**
Chosen Option : **1**

Comprehension:

In the following passage, some words have been deleted. Read the passage carefully and select the most appropriate option to fill in each blank.
Bottled water demonstrates how much humans (1)_____ nature, reflecting the tremendous value they place on it. On the other hand, bottled water indicates (2)_____ for nature's complexities, displaying the irony that may lead to the mutual annihilation of humanity and the (3)_____. The finest example is the (4)_____ of bottled water, which is the commercialisation of natural resources. Holding bottled water, it is clear to see a gorgeous image of a lake and a small (5)_____ of blue and green plastic around its neck.

SubQuestion No : 16

Q.16 Select the most appropriate option to fill in blank number 1.

Ans
✔ 1. commodify
✘ 2. satisfy
✘ 3. glorify
✘ 4. beautify

Question ID : **26433099006**
Status : **Answered**
Chosen Option : **3**

Comprehension:

In the following passage, some words have been deleted. Read the passage carefully and select the most appropriate option to fill in each blank.
Bottled water demonstrates how much humans (1)_____ nature, reflecting the tremendous value they place on it. On the other hand, bottled water indicates (2)_____ for nature's complexities, displaying the irony that may lead to the mutual annihilation of humanity and the (3)_____. The finest example is the (4)_____ of bottled water, which is the commercialisation of natural resources. Holding bottled water, it is clear to see a gorgeous image of a lake and a small (5)_____ of blue and green plastic around its neck.

SubQuestion No : 17

Q.17 Select the most appropriate option to fill in blank number 2.

Ans
✘ 1. admiration
✔ 2. contempt
✘ 3. acceptance
✘ 4. affectation

Question ID : **26433099007**
Status : **Answered**
Chosen Option : **1**

Comprehension:

In the following passage, some words have been deleted. Read the passage carefully and select the most appropriate option to fill in each blank.
Bottled water demonstrates how much humans (1)_____ nature, reflecting the tremendous value they place on it. On the other hand, bottled water indicates (2)_____ for nature's complexities, displaying the irony that may lead to the mutual annihilation of humanity and the (3)_____. The finest example is the (4)_____ of bottled water, which is the commercialisation of natural resources. Holding bottled water, it is clear to see a gorgeous image of a lake and a small (5)_____ of blue and green plastic around its neck.

SubQuestion No : 18

Q.18 Select the most appropriate option to fill in blank number 3.

Ans
✗ 1. collections
✗ 2. humans
✗ 3. trash
✓ 4. environment

Question ID : **26433099008**
Status : **Answered**
Chosen Option : **4**

Comprehension:

In the following passage, some words have been deleted. Read the passage carefully and select the most appropriate option to fill in each blank.
Bottled water demonstrates how much humans (1)_____ nature, reflecting the tremendous value they place on it. On the other hand, bottled water indicates (2)_____ for nature's complexities, displaying the irony that may lead to the mutual annihilation of humanity and the (3)_____. The finest example is the (4)_____ of bottled water, which is the commercialisation of natural resources. Holding bottled water, it is clear to see a gorgeous image of a lake and a small (5)_____ of blue and green plastic around its neck.

SubQuestion No : 19

Q.19 Select the most appropriate option to fill in the blank number 4.

Ans
✗ 1. corruption
✗ 2. recycling
✗ 3. recollecting
✓ 4. sale

Question ID : **26433099009**
Status : **Answered**
Chosen Option : **2**

Comprehension:

In the following passage, some words have been deleted. Read the passage carefully and select the most appropriate option to fill in each blank.
Bottled water demonstrates how much humans (1)_____ nature, reflecting the tremendous value they place on it. On the other hand, bottled water indicates (2)_____ for nature's complexities, displaying the irony that may lead to the mutual annihilation of humanity and the (3)_____. The finest example is the (4)_____ of bottled water, which is the commercialisation of natural resources. Holding bottled water, it is clear to see a gorgeous image of a lake and a small (5)_____ of blue and green plastic around its neck.

SubQuestion No : 20

Q.20 Select the most appropriate option to fill in blank number 5.

Ans
✗ 1. beam
✗ 2. bunch
✗ 3. group
✓ 4. piece

Question ID : **26433099010**
Status : **Answered**
Chosen Option : **4**

Comprehension:

Read the given passage and answer the questions that follow.
Virtual learning refers to an environment where students study a digital-based curriculum taught by instructors that lecture online via video or audio. This instruction can take place either in a self-paced (asynchronous) environment or in a real-time (synchronous) environment. There are many reasons why people choose virtual learning over instruction in a traditional classroom. For example, the flexibility of virtual learning makes it an appropriate choice for full-time workers who would like to continue their education or cannot attend in-person classes.
The virtual learning environment is also a good choice for people who enjoy self-learning. Some virtual learning options have classes to attend at scheduled times, while others allow you to learn at your own pace. With this self-paced option, you have a lot of autonomy with the intensity and overall cadence of your learning while still enjoying the benefits of guided lessons.
Virtual learning gives students access to coursework from anywhere, at any time, making learning super convenient. Asynchronous classes also give an immense amount of flexibility for lectures and studying. Even with the flexibility of the course, online courses are associated with higher retention rates and graduation rates. A study conducted by Arizona State University found that students taking virtual classes benefit from increased access and cost savings of as much as 50 percent.

SubQuestion No : 21

Q.21 What is the most appropriate ANTONYM of the word 'autonomy' from the passage?

Ans
✔ 1. Dependence
✘ 2. Preference
✘ 3. Liberty
✘ 4. Availability

Question ID : **264330121017**
Status : **Answered**
Chosen Option : **3**

Comprehension:

Read the given passage and answer the questions that follow.
Virtual learning refers to an environment where students study a digital-based curriculum taught by instructors that lecture online via video or audio. This instruction can take place either in a self-paced (asynchronous) environment or in a real-time (synchronous) environment. There are many reasons why people choose virtual learning over instruction in a traditional classroom. For example, the flexibility of virtual learning makes it an appropriate choice for full-time workers who would like to continue their education or cannot attend in-person classes.
The virtual learning environment is also a good choice for people who enjoy self-learning. Some virtual learning options have classes to attend at scheduled times, while others allow you to learn at your own pace. With this self-paced option, you have a lot of autonomy with the intensity and overall cadence of your learning while still enjoying the benefits of guided lessons.
Virtual learning gives students access to coursework from anywhere, at any time, making learning super convenient. Asynchronous classes also give an immense amount of flexibility for lectures and studying. Even with the flexibility of the course, online courses are associated with higher retention rates and graduation rates. A study conducted by Arizona State University found that students taking virtual classes benefit from increased access and cost savings of as much as 50 percent.

SubQuestion No : 22

Q.22 What is the most appropriate ANTONYM of the word 'retention' from the passage?

Ans
✘ 1. Perception
✘ 2. Preventive
✘ 3. Retaining
✔ 4. Relinquishment

Question ID : **264330121019**
Status : **Answered**
Chosen Option : **2**

Comprehension:

Read the given passage and answer the questions that follow.
Virtual learning refers to an environment where students study a digital-based curriculum taught by instructors that lecture online via video or audio. This instruction can take place either in a self-paced (asynchronous) environment or in a real-time (synchronous) environment. There are many reasons why people choose virtual learning over instruction in a traditional classroom. For example, the flexibility of virtual learning makes it an appropriate choice for full-time workers who would like to continue their education or cannot attend in-person classes.
The virtual learning environment is also a good choice for people who enjoy self-learning. Some virtual learning options have classes to attend at scheduled times, while others allow you to learn at your own pace. With this self-paced option, you have a lot of autonomy with the intensity and overall cadence of your learning while still enjoying the benefits of guided lessons.
Virtual learning gives students access to coursework from anywhere, at any time, making learning super convenient. Asynchronous classes also give an immense amount of flexibility for lectures and studying. Even with the flexibility of the course, online courses are associated with higher retention rates and graduation rates. A study conducted by Arizona State University found that students taking virtual classes benefit from increased access and cost savings of as much as 50 percent.

SubQuestion No : 23

Q.23 Which of the following options represent the structure of the passage?

Ans
✗ 1. Compare and Contrast
✗ 2. Chronological
✓ 3. Descriptive
✗ 4. Spatial

Question ID : **264330121018**
Status : **Answered**
Chosen Option : **2**

Comprehension:

Read the given passage and answer the questions that follow.
Virtual learning refers to an environment where students study a digital-based curriculum taught by instructors that lecture online via video or audio. This instruction can take place either in a self-paced (asynchronous) environment or in a real-time (synchronous) environment. There are many reasons why people choose virtual learning over instruction in a traditional classroom. For example, the flexibility of virtual learning makes it an appropriate choice for full-time workers who would like to continue their education or cannot attend in-person classes.
The virtual learning environment is also a good choice for people who enjoy self-learning. Some virtual learning options have classes to attend at scheduled times, while others allow you to learn at your own pace. With this self-paced option, you have a lot of autonomy with the intensity and overall cadence of your learning while still enjoying the benefits of guided lessons.
Virtual learning gives students access to coursework from anywhere, at any time, making learning super convenient. Asynchronous classes also give an immense amount of flexibility for lectures and studying. Even with the flexibility of the course, online courses are associated with higher retention rates and graduation rates. A study conducted by Arizona State University found that students taking virtual classes benefit from increased access and cost savings of as much as 50 percent.

SubQuestion No : 24

Q.24 Which of the following most accurately states the central idea of the passage?

Ans
✗ 1. Self-paced learning
✗ 2. Flexible learning environment
✗ 3. Guided learning environment
✓ 4. Virtual learning and its advantages

Question ID : **264330121015**
Status : **Answered**
Chosen Option : **4**

Comprehension:

Read the given passage and answer the questions that follow.
Virtual learning refers to an environment where students study a digital-based curriculum taught by instructors that lecture online via video or audio. This instruction can take place either in a self-paced (asynchronous) environment or in a real-time (synchronous) environment. There are many reasons why people choose virtual learning over instruction in a traditional classroom. For example, the flexibility of virtual learning makes it an appropriate choice for full-time workers who would like to continue their education or cannot attend in-person classes.
The virtual learning environment is also a good choice for people who enjoy self-learning. Some virtual learning options have classes to attend at scheduled times, while others allow you to learn at your own pace. With this self-paced option, you have a lot of autonomy with the intensity and overall cadence of your learning while still enjoying the benefits of guided lessons.
Virtual learning gives students access to coursework from anywhere, at any time, making learning super convenient. Asynchronous classes also give an immense amount of flexibility for lectures and studying. Even with the flexibility of the course, online courses are associated with higher retention rates and graduation rates. A study conducted by Arizona State University found that students taking virtual classes benefit from increased access and cost savings of as much as 50 percent.

SubQuestion No : 25

Q.25 Which of the following is the best description of the tone of the passage?

Ans
✗ 1. Biased
✓ 2. Technical
✗ 3. Cynical
✗ 4. Dogmatic

Question ID : **264330121016**
Status : **Answered**
Chosen Option : **4**

Prepare 50% Faster
ixamBee

Phase-XI/2023/Selection Posts and Selection Posts/Ladakh/2023

Roll Number	Selection Post
Candidate Name	Selection Post
Venue Name	iON Digital Zone iDZ 2 Sector 62
Exam Date	27/06/2023
Exam Time	5:15 PM - 6:15 PM
Subject	Selection Post Graduate Level

Section : **General Intelligence**

Q.1 Select the option that represents the letters that, when placed from left to right in the blanks below, will complete the letter-series.
N_M_N_ _MANNA_A_

Ans
✔ 1. AANAMN
✘ 2. ANNMMA
✘ 3. ANAMAA
✘ 4. ANNANM

Question ID : **26433080454**
Status : **Answered**
Chosen Option : **1**

Q.2 Select the option that is related to the fifth term in the same way as the second term is related to the first term and the fourth term is related to the third term.
YEN10 : CWN50 :: USD8 : GIX32 :: GDP12 : ?

Ans
✘ 1. UWL72
✔ 2. UXL72
✘ 3. UXJ72
✘ 4. TXL72

Question ID : **26433067398**
Status : **Not Answered**
Chosen Option : **--**

Q.3 In a certain code language, 'DEFECT' is written as '2747118', 'DEVICE' is written as '27201117', how will 'DOMAIN' be written in that language?

Ans
✔ 1. 2171131112
✘ 2. 217113119
✘ 3. 417111912
✘ 4. 217111912

Question ID : **264330143379**
Status : **Not Answered**
Chosen Option : **--**

Q.4

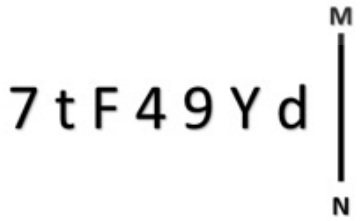

Select the correct mirror image of the given combination when the mirror is placed at MN as shown.

Ans

✗ 1. 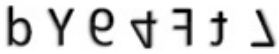

✗ 2. 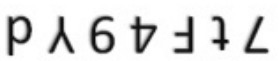

✗ 3. 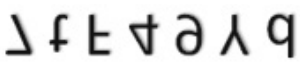

✓ 4. 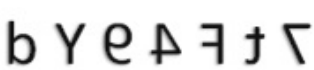

Question ID : **264330143447**
Status : **Answered**
Chosen Option : **4**

Q.5 **In this question, three statements are given, followed by two conclusions numbered I and II. Assuming the statements to be true, even if they seem to be at variance with commonly known facts, decide which of the conclusions logically follows/follow from the statements.**

Statements:
Some pears are mangoes.
All mangoes are grapes.
All pears are fruits.

Conclusions:
I. Some pears are grapes.
II. Some mangoes are fruits.

Ans

✗ 1. Only conclusion I follows.

✓ 2. Both conclusions I and II follow.

✗ 3. Only conclusion II follows.

✗ 4. Neither conclusion I nor II follows.

Question ID : **264330143348**
Status : **Answered**
Chosen Option : **2**

Q.6 **Select the option that is related to the third word in the same way as the second word is related to the first word. (The words must be considered as meaningful English words and must not be related to each other based on the number of letters/number of consonants/vowels in the word)**
Waive : Impose :: Spurious : ?

Ans

✗ 1. Counterfeit

✗ 2. Abjure

✓ 3. Original

✗ 4. Sporadic

Question ID : **264330143383**
Status : **Answered**
Chosen Option : **3**

Q.7

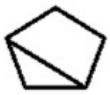

Select the option figure which is embedded in the given figure as its part (rotation is NOT allowed).

Ans

✗ 1.

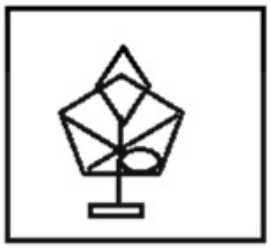

✓ 2.

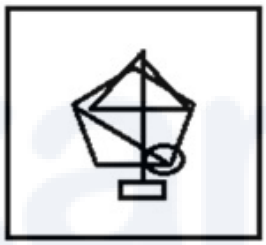

✗ 3.

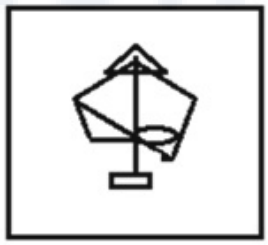

✗ 4.

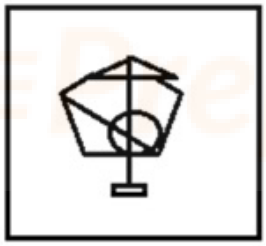

Question ID : **26433078908**
Status : **Answered**
Chosen Option : **2**

Q.8 **In a certain code language, 'CAST' is written as '311920', and 'FEED' is written as '6554'.How will 'GLAD' be written in that language?**

Ans

✗ 1. 71218

✗ 2. 71514

✗ 3. 71314

✓ 4. 71214

Question ID : **26433069563**
Status : **Answered**
Chosen Option : **4**

Q.9 Select the option that is related to the third letter-cluster in the same way as the second letter-cluster is related to the first letter-cluster.
NOTICE :ONUHDD :: DULCET : ?

Ans
✔ 1. ETMBFS
✘ 2. CVKDDU
✘ 3. QSYPRT
✘ 4. WFOYUH

Question ID : **26433068805**
Status : **Answered**
Chosen Option : **1**

Q.10 Select the option that is related to the third word in the same way as the second word is related to the first word.
(The words must be considered as meaningful English words and must not be related to each other based on the number of letters/number of consonants/vowels in the word)
Amateur : Beginner : : Dangerous : ?

Ans
✔ 1. Precarious
✘ 2. Enduring
✘ 3. Peculiar
✘ 4. Tolerant

Question ID : **26433068412**
Status : **Answered**
Chosen Option : **1**

Q.11 Select the correct option that indicates the arrangement of the following words in a logical and meaningful order.
1. Finger
2. Elbow
3. Wrist
4. Nail
5. Palm

Ans
✘ 1. 4, 5, 1, 3, 2
✔ 2. 4, 1, 5, 3, 2
✘ 3. 4, 1, 5, 2, 3
✘ 4. 4, 1, 3, 5, 2

Question ID : **264330129558**
Status : **Answered**
Chosen Option : **2**

Q.12 'Q+R' means 'Q is the father of R'
'Q–R' means 'Q is the wife of R'
'Q×R' means 'Q is the brother of R'
'Q÷R' means 'Q is the daughter of R'
If 'S÷ Q+ M × P − K', then how is Q related to K?

Ans
✔ 1. Father-in-law
✘ 2. Son-in-law
✘ 3. Son
✘ 4. Father

Question ID : **264330143371**
Status : **Answered**
Chosen Option : **1**

Q.13

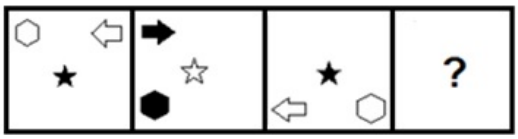

Select the figure that will replace the question mark (?) in the following figure series.

Ans

✗ 1. 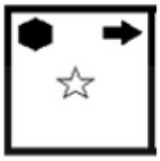

✗ 2. 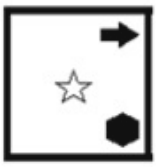

✓ 3. 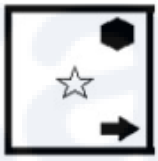

✗ 4. 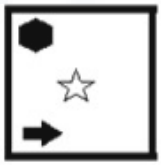

Question ID : **26433057009**
Status : **Answered**
Chosen Option : **3**

Q.14 Which of the following numbers will replace the question mark (?) in the given series?
23, 25, 28, 33, ?, 51, 64

Ans
✗ 1. 39
✓ 2. 40
✗ 3. 41
✗ 4. 38

Question ID : **26433056429**
Status : **Answered**
Chosen Option : **3**

Q.15

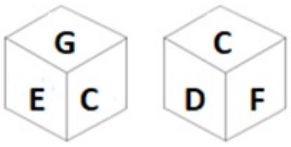

Two different positions of the same dice are shown, having letters B, C, D, E, F and G written on its faces are shown.

Which letter is on the face opposite to the face having E on it?

Ans
1. G
2. D
3. F
4. B

Question ID : **264330143438**
Status : **Answered**
Chosen Option : **3**

Q.16 In a certain code language, 'MANAGE' is written as 'LYMYFC' and 'CREATE' is written as 'BQCYSC'. How will 'BUILD' be written in that language?

Ans
1. CKGSA
2. ASGKC
3. AKSCG
4. GAKSC

Question ID : **264330143358**
Status : **Answered**
Chosen Option : **2**

Q.17 Select the correct combination of mathematical signs to replace the * signs and balance the given equation.

8 * 2 * 1 * 12 * 18 * 33

Ans
1. ÷, −, −, +, =
2. ×, −, +, +, =
3. ÷, −, +, +, =
4. ÷, −, ×, +, =

Question ID : **26433097206**
Status : **Answered**
Chosen Option : **3**

Q.18 In this question, three statements are given, followed by two conclusions numbered I and II. Assuming the statements to be true, even if they seem to be at variance with commonly known facts, decide which of the conclusions logically follows/follow from the statements.

Statements:
I. Some gates are ways.
II. All ways are routes.
III. No route is a door.

Conclusions:
I. No door is a way.
II. Some gates are routes.

Ans
✗ 1. Neither conclusion I nor II follows
✗ 2. Only conclusion I follows
✓ 3. Both conclusions I and II follow
✗ 4. Only conclusion II follows

Question ID : **264330104070**
Status : **Answered**
Chosen Option : **3**

Q.19 In a certain code language, 'LASER' is written as '80' and 'WHITE' is written as '70'. How will 'GLOVES' be written in that language?

Ans
✗ 1. 92
✗ 2. 88
✓ 3. 82
✗ 4. 78

Question ID : **26433069611**
Status : **Answered**
Chosen Option : **3**

Q.20 Which of the following numbers will replace the question mark (?) in the given series?
0.04, 0.12, 0.42, 1.68, 2.08, 10.4, ?

Ans
✗ 1. 12.3
✗ 2. 12.9
✗ 3. 11.8
✓ 4. 10.9

Question ID : **264330143335**
Status : **Answered**
Chosen Option : **4**

Q.21 Select the option that represents the correct order of the given words as they would appear in an English dictionary?
1. Enthusiasm
2. Enrollment
3. Enterprise
4. Ensure
5. Entangled
6. Entail

Ans
✗ 1. 2, 4, 6, 5, 1, 3
✓ 2. 2, 4, 6, 5, 3, 1
✗ 3. 4, 2, 6, 5, 3, 1
✗ 4. 2, 4, 5, 6, 3, 1

Question ID : **264330117382**
Status : **Answered**
Chosen Option : **2**

Q.22 In a certain code language, STATION is written as URCRKMP and BRING is written as DPKLI. How will TOYS be written in that language?

Ans
1. UNBP
2. BPNU
3. QMAV
4. VMAQ ✔

Question ID : **264330120697**
Status : **Answered**
Chosen Option : **4**

Q.23 Select the option that represents the correct order of the given words as they would appear in an English dictionary?
1. Emergency
2. Electrician
3. Embassy
4. Elegance
5. Embargo
6. Element

Ans
1. 4, 2, 6, 5, 3, 1
2. 2, 4, 5, 6, 3, 1
3. 2, 4, 6, 5, 3, 1 ✔
4. 2, 4, 6, 5, 1, 3

Question ID : **264330117381**
Status : **Answered**
Chosen Option : **3**

Q.24 In a code language, 'MISSION' is written as 'N64O' and 'TEASE' is written as 'U56F'. How will 'NASTY' be written in that language?

Ans
1. Z41O
2. O14Z
3. Z14O
4. O41Z ✔

Question ID : **264330120822**
Status : **Answered**
Chosen Option : **4**

Q.25 तस्वीर में दिख रहे एक व्यक्ति की ओर इंगित करते हुए प्रीति ने कहा, "वह मेरे पति के ससुर, गोपाल की इकलौती पुत्री का पुत्र है।" तस्वीर में दिख रहा व्यक्ति प्रीति से किस प्रकार संबंधित है?

Ans
1. पुत्र ✔
2. पिता
3. भाई
4. चाचा

Question ID : **26433068449**
Status : **Answered**
Chosen Option : **1**

Section : **General Awareness**

Q.1 Who among the following was regarded as the Father of Modern Dance, in India?

Ans
1. Pankaj Charan Das
2. Uday Shankar
3. Kunchu Kurup
4. Raja Reddy

Question ID : **26433074078**
Status : **Not Answered**
Chosen Option : **--**

Q.2 Which of the following religious festivals is known as Peerla Panduga in Telangana?

Ans
1. Muharram
2. Christmas
3. Eid-ul-Fitr
4. Navroz

Question ID : **26433064676**
Status : **Answered**
Chosen Option : **4**

Q.3 For contribution to which dance was Tanjore Balasaraswati awarded the title of Sangita Kalanidhi by Madras Music Academy in 1973?

Ans
1. Kathakali
2. Bharatanatyam
3. Mohiniyattam
4. Kathak

Question ID : **264330110267**
Status : **Not Answered**
Chosen Option : **--**

Q.4 Which Article of the Indian Constitution deals with the removal and suspension of a member of Public Service Commission?

Ans
1. Article 320
2. Article 324
3. Article 317
4. Article 315

Question ID : **264330111534**
Status : **Not Answered**
Chosen Option : **--**

Q.5 Identify the correct statement about cell membranes.

Ans
1. Cell membranes are made up of carbohydrates, lipids and proteins.
2. Cell membranes are made up of fats and fibre only.
3. Cell membranes are made up of lipids only.
4. Cell membranes are made up of roughage.

Question ID : **26433064757**
Status : **Not Answered**
Chosen Option : **--**

Q.6 **Which is the only mangrove habitat in the world for the species Panthera Tigris?**

Ans
- ✗ 1. Saranda forest
- ✗ 2. Molai forest
- ✓ 3. Sundarbans
- ✗ 4. Abujmarh forest

Question ID : **26433092206**
Status : **Answered**
Chosen Option : **3**

Q.7 **A long, winding ridge of stratified sand and gravel is known as:**

Ans
- ✗ 1. whorl
- ✓ 2. esker
- ✗ 3. lop
- ✗ 4. arch

Question ID : **26433064188**
Status : **Not Answered**
Chosen Option : **--**

Q.8 **In which of the following sports events is the Syed Mushtaq Ali trophy given?**

Ans
- ✗ 1. Football
- ✓ 2. Cricket
- ✗ 3. Hockey
- ✗ 4. Badminton

Question ID : **264330109666**
Status : **Answered**
Chosen Option : **3**

Q.9 **Who among the following is NOT associated with Brahmo Samaj?**

Ans
- ✓ 1. Atmaram Panduranga
- ✗ 2. Keshab Chandra Sen
- ✗ 3. Debendranath Tagore
- ✗ 4. Raja Ram Mohan Roy

Question ID : **264330130613**
Status : **Not Answered**
Chosen Option : **--**

Q.10 **Which year was designated by UNESCO as the International Year of the Periodic Table (IYPT) to mark the 150th anniversary of the Mendeleev Periodic Table?**

Ans
- ✗ 1. 2018
- ✗ 2. 2020
- ✗ 3. 2017
- ✓ 4. 2019

Question ID : **264330143316**
Status : **Not Answered**
Chosen Option : **--**

Q.11 **The Pradhan Mantri Mudra Yojana (PMMY) was implemented by the Government of India in 2015 to provide collateral free loans up to _____ for facilitating self-employment.**

Ans
- ✗ 1. ₹5 lakh
- ✓ 2. ₹10 lakh
- ✗ 3. ₹20 lakh
- ✗ 4. ₹15 lakh

Question ID : **264330113301**
Status : **Answered**
Chosen Option : **1**

Q.12 **In 2021, India opener Rohit Sharma became the third batsman to complete 3000 runs in T20 international cricket during a match against:**

Ans
- ✗ 1. Australia
- ✗ 2. New Zealand
- ✓ 3. Namibia
- ✗ 4. Pakistan

Question ID : **26433072905**
Status : **Not Answered**
Chosen Option : **--**

Q.13 **To which of the following Gharanas did Hindustani Classical Vocalist, Bhimsen Joshi belong?**

Ans
- ✗ 1. Rampur Sahaswan Gharana
- ✓ 2. Kirana Gharana
- ✗ 3. Agra Gharana
- ✗ 4. Gwalior Gharana

Question ID : **264330143402**
Status : **Not Answered**
Chosen Option : **--**

Q.14 **Which of the following states used EVMs for the first time in the general elections held in May 1982?**

Ans
- ✓ 1. Kerala
- ✗ 2. Andhra Pradesh
- ✗ 3. Tamil Nadu
- ✗ 4. Maharashtra

Question ID : **264330113423**
Status : **Answered**
Chosen Option : **1**

Q.15 **As on March 2021, which of the following states does NOT have an export-processing zone?**

Ans
- ✓ 1. Bihar
- ✗ 2. Gujarat
- ✗ 3. West Bengal
- ✗ 4. Tamil Nadu

Question ID : **26433089220**
Status : **Answered**
Chosen Option : **1**

Q.16 While historians use the term Vijayanagara Empire, contemporaries described it as the _____Samrajyamu.

Ans
1. Kerala
2. Tamil
3. Karnataka
4. Andhra

Question ID : **26433085245**
Status : **Not Answered**
Chosen Option : **--**

Q.17 Who among the following is the author of the book titled 'Fasting, Feasting'?

Ans
1. Jhumpa Lahiri
2. Arundhati Roy
3. Anita Desai
4. Shashi Deshpande

Question ID : **26433054845**
Status : **Not Answered**
Chosen Option : **--**

Q.18 Which of the following States hosted the three-day Civil Air Navigation Services Organisation (CANSO) Conference from 1st to 3rd November 2022?

Ans
1. Maharashtra
2. Goa
3. Tripura
4. Madhya Pradesh

Question ID : **264330132602**
Status : **Answered**
Chosen Option : **2**

Q.19 Which of the following is associated with the origin of the Sutlej river?

Ans
1. Gaumukh
2. Milam
3. Panchnad
4. Rakshas Tal

Question ID : **264330109866**
Status : **Not Answered**
Chosen Option : **--**

Q.20 The Veda Samaj of Madras was inspired by the_____.

Ans
1. Brahmo Samaj
2. Arya Samaj
3. Deoband Movement
4. Wahabi Movement

Question ID : **26433085310**
Status : **Not Answered**
Chosen Option : **--**

Q.21 President Smt. Droupadi Murmu launched 'Pradhan Mantri TB Mukt Bharat Abhiyaan' in Sep 2022 to eliminate TB from India by which of the following years?

Ans
1. 2026
2. 2024
3. 2025
4. 2027

Question ID : **264330130834**
Status : **Answered**
Chosen Option : **3**

Q.22 Which union territory has the highest male literacy rate in the 2011 census?

Ans
1. Andaman and Nicobar
2. Lakshadweep
3. Puducherry
4. Delhi

Question ID : **264330109507**
Status : **Answered**
Chosen Option : **4**

Q.23 The eleventh century structure of Bhojshala in the state of Madhya Pradesh is constructed under the patronage of which dynasty?

Ans
1. Chandela
2. Paramara
3. Nanda
4. Gurjara-Pratihara

Question ID : **264330132429**
Status : **Not Answered**
Chosen Option : **--**

Q.24 The famous source of Gupta empire, the Prayaga Prashasti is also known as the _____.

Ans
1. Allahabad pillar inscription
2. Ahmedabad pillar inscription
3. Bithur pillar inscription
4. Lucknow pillar inscription

Question ID : **264330111368**
Status : **Answered**
Chosen Option : **1**

Q.25 Which of the following statements are true regarding the Family Courts (Amendment) Bill, 2022?

1. The Family Courts (Amendment) Bill was introduced in Lok Sabha on 18 July 2022.
2. The Bill amends the Family Courts Act, 1984.
3. The Act allows state governments to establish Family Courts.
4. The Act is not applicable in Punjab and Tamil Nadu.

Ans
✔ 1. 1, 2 and 3
✘ 2. 1, 3 and 4
✘ 3. 1, 2 and 4
✘ 4. 2, 3 and 4

Question ID : **264330130835**
Status : **Not Answered**
Chosen Option : **--**

Section : **Quantitative Aptitude**

Q.1 At present, Ritika's age is 3 times the age of Vipul. After 7 years, Ritika will be 2 times as old as Vipul. What is the present age of Ritika (in years)?

Ans
✘ 1. 42
✘ 2. 35
✘ 3. 53
✔ 4. 21

Question ID : **264330126544**
Status : **Answered**
Chosen Option : **4**

Q.2 The cost price of milk is increased to ₹62 from ₹60. The milkman sold milk at 10% profit earlier. What is his profit% now if he sells milk at the same rate?

Ans
✘ 1. 5.46%
✘ 2. 6.54 %
✔ 3. 6.45%
✘ 4. 5.64%

Question ID : **264330102066**
Status : **Answered**
Chosen Option : **3**

Q.3 In 46.5 weeks, Ram raised Rs.2,170 for science research. How much money will he raise in 30 weeks?

Ans
✘ 1. Rs.1,500
✘ 2. Rs.1,700
✘ 3. Rs.1,600
✔ 4. Rs.1,400

Question ID : **26433061264**
Status : **Answered**
Chosen Option : **4**

Q.4 The average weight of 30 students in a class is 60 kg. If the weight of the class teacher is included, the average increases by 0.5 kg. The weight (in kg) of the teacher is:

Ans
1. 76.5
2. 75.5
3. 72.5
4. 74.5

Question ID : **264330129389**
Status : **Answered**
Chosen Option : **2**

Q.5 Find the least value of K for which 7864K3 is divisible by 7.

Ans
1. 4
2. 5
3. 2
4. 1

Question ID : **264330130058**
Status : **Answered**
Chosen Option : **1**

Q.6 Ram sold two bags at ₹1,260 each. On one, he gained 20% and on the other, he lost 20%. Find his gain or loss percentage in the whole transaction.

Ans
1. Gain 4%
2. Gain 5%
3. Loss 4%
4. Loss 5%

Question ID : **264330130082**
Status : **Answered**
Chosen Option : **3**

Q.7 Study the given table and answer the following question.

State	Covid 19 cases in thousand			
	Sep 2021	Oct 2021	Nov 2021	Dec 2021
Maharashtra	50	65	55	50
UP	40	48	40	30
Bihar	50	55	48	30
Tamil Nadu	40	45	40	25
Kerala	20	25	22	15

Total number of Covid 19 cases in Dec 2021 is what percentage of the total number Covid 19 cases in Sep 2021 for these five states together ?

Ans
1. 60 Percent
2. 70 Percent
3. 68 Percent
4. 75 Percent

Question ID : **26433080201**
Status : **Answered**
Chosen Option : **4**

Q.8 If $\frac{2x}{x+2}+\frac{1}{2x+4}-\frac{12-x}{2x^2+4x}=a+\frac{b}{x}$, where a and b are integers, then the value of ab = _____.

Ans
- ✗ 1. 3
- ✓ 2. -6
- ✗ 3. 6
- ✗ 4. -3

Question ID : **26433061340**
Status : **Not Answered**
Chosen Option : **--**

Q.9 The value of $\frac{32}{\sec^2\theta}-\frac{20}{1+\tan^2\theta}+12\sin^2\theta$ is:

Ans
- ✗ 1. 20
- ✗ 2. 32
- ✗ 3. 24
- ✓ 4. 12

Question ID : **26433083072**
Status : **Answered**
Chosen Option : **4**

Q.10 **In an examination, a student scores 4 marks for every correct answer and losses 1 mark for every wrong answer. A student attempted all 200 questions and scored 500 marks. What is the number of questions, he answered correctly?**

Ans
- ✓ 1. 140
- ✗ 2. 130
- ✗ 3. 180
- ✗ 4. 160

Question ID : **264330123004**
Status : **Answered**
Chosen Option : **1**

Q.11 **In ΔABC, D and F are the middle points of the sides AB and AC, respectively. E is a point on the segment DF such that DE : EF = 1 : 2. If DE = 4 cm, then BC is equal to:**

Ans
- ✗ 1. 20 cm
- ✗ 2. 26 cm
- ✗ 3. 22 cm
- ✓ 4. 24 cm

Question ID : **26433083000**
Status : **Answered**
Chosen Option : **4**

Q.12 **Find the remainder when 11^7+9 is divided by 10.**

Ans
- ✗ 1. 1
- ✓ 2. 0
- ✗ 3. 3
- ✗ 4. 2

Question ID : **264330126498**
Status : **Answered**
Chosen Option : **2**

Q.13 If $\sin\theta + \cos\theta = \frac{\sqrt{11}}{3}$, then what is $\tan\theta + \cot\theta$ equal to?

Ans
1. 5
2. 9
3. 7
4. 11

Question ID : **264330126225**
Status : **Answered**
Chosen Option : **2**

Q.14 If $(x^2 + \frac{1}{x^2}) = 18$, and $x > 1$, what is the value of $(x^3 - \frac{1}{x^3})$?

Ans
1. 52
2. 76
3. 80
4. 64

Question ID : **264330101337**
Status : **Answered**
Chosen Option : **2**

Q.15 A sum of ₹16,875 was lent out at simple interest, and at the end of 1 year 8 months, the total amount was ₹18,000. Find the rate of interest per annum.

Ans
1. 3.7%
2. 4%
3. 5%
4. 6.66%

Question ID : **26433076190**
Status : **Answered**
Chosen Option : **1**

Q.16 Anita and Anand can complete a work in 12 days and 18 days respectively. They undertook to complete that work for ₹48,000. With the help of Arun, they completed the work in 6 days. Find the sum of the shares of Anita and Anand (in ₹).

Ans
1. 40000
2. 8000
3. 16000
4. 24000

Question ID : **26433079962**
Status : **Answered**
Chosen Option : **1**

Q.17 R and S are the mid points of the sides XY and XZ, respectively, of ΔXYZ. Also, XR = 15 cm, XY = 25 cm, XS = 12 cm and XZ = 20 cm. RS is equal to:

Ans

✗ 1. $\frac{2}{5}YZ$

✗ 2. $\frac{5}{3}YZ$

✓ 3. $\frac{3}{5}YZ$

✗ 4. $\frac{3}{4}YZ$

Question ID : **264330130310**
Status : **Answered**
Chosen Option : **3**

Q.18 Sonam purchased a mobile phone for ₹27,000 and sold it at a loss of 19%. With that money she purchased a Tablet and sold it at a gain of 20%. What is her overall gain or loss?

Ans

✗ 1. gain of ₹870

✓ 2. loss of ₹756

✗ 3. loss of ₹856

✗ 4. gain of ₹756

Question ID : **264330126515**
Status : **Answered**
Chosen Option : **2**

Q.19 20 kg of rice costing ₹80 per kg is mixed with y kg of rice costing ₹100 per kg. If the cost of this mixed rice is ₹84 per kg, what is the value of y?

Ans

✗ 1. 6

✗ 2. 3

✗ 3. 4

✓ 4. 5

Question ID : **264330103239**
Status : **Answered**
Chosen Option : **4**

Q.20 The ratio of cheese to sauce for a single pizza is 1 cup to 1/2 cup. If Rama used 15 cups of sauce to make a number of pizzas, then how many cups of cheese did she use on those pizzas?

Ans

✗ 1. 20 cups

✗ 2. 10 cups

✗ 3. 40 cups

✓ 4. 30 cups

Question ID : **26433061209**
Status : **Answered**
Chosen Option : **4**

Q.21 **What would be the simple interest (in ₹) on principal amount of ₹ 1 lakh for 2 years at the rate of 12 percent per annum?**

Ans

✗ 1. ₹25,000

✗ 2. ₹30,000

✗ 3. ₹12,000

✓ 4. ₹24,000

Question ID : **26433076011**
Status : **Answered**
Chosen Option : **4**

Q.22 **Out of the total income, a family saves 15% and the rest of the amount is spent on three types of expenditure – health, education and food in the ratio of 1 : 2 : 2. The income is Rs.300 less than thrice the expenditure incurred on education. What is the difference between the savings and the expenditure incurred on health?**

Ans

✓ 1. Rs.300

✗ 2. Rs.350

✗ 3. Rs.2,250

✗ 4. Rs.500

Question ID : **26433058208**
Status : **Answered**
Chosen Option : **1**

Q.23 The following table shows the number of centuries scored by cricketers in the past 5 years.

Years / cricketers	2021	2020	2019	2018	2017
A	1	0	2	1	1
B	1	2	0	0	1
C	0	0	1	1	0
D	0	1	1	0	1
E	1	0	1	0	1

The total number of centuries scored in all the years are:

Ans

✗ 1. 15

✗ 2. 16

✗ 3. 14

✓ 4. 17

Question ID : **26433079965**
Status : **Answered**
Chosen Option : **4**

Q.24 **A trader marked a table at ₹37,062, and sold it allowing a 33% discount. If his profit was 42%, then the cost price (in ₹) of the table was:**

Ans

✗ 1. 15,487

✗ 2. 16,487

✓ 3. 17,487

✗ 4. 13,487

Question ID : **264330103482**
Status : **Not Answered**
Chosen Option : **--**

Q.25 If the volume of a cube is given as 12167 cm^3, then the surface area of the cube will be:

Ans
1. 3475 cm^2
2. 4574 cm^2
3. 3174 cm^2 ✔
4. 5413 cm^2

Question ID : **26433076090**
Status : **Answered**
Chosen Option : **3**

Section : **English Language**

Q.1 Select the most appropriate meaning of the given idiom.

On cloud nine

Ans
1. To be extremely cautious
2. To be extremely happy ✔
3. To be extremely shaky
4. To be extremely sad

Question ID : **26433089390**
Status : **Answered**
Chosen Option : **2**

Q.2 Select the most appropriate ANTONYM of the given word.

Prudent

Ans
1. Wise
2. Atrocious
3. Stupid ✔
4. Crafty

Question ID : **26433073991**
Status : **Answered**
Chosen Option : **3**

Q.3 Select the most appropriate option that can substitute the underlined segment in the given sentence.
The rebels <u>laid up</u> their arms.

Ans
1. laid down ✔
2. laid out
3. laid on
4. laid by

Question ID : **26433059679**
Status : **Answered**
Chosen Option : **1**

Q.4 **Select the most appropriate option to fill in the blank.**

_____ UK government continually reiterates its commitment to halting the brain drain.

Ans
✔ 1. The
✘ 2. A
✘ 3. An
✘ 4. Any

Question ID : **26433066081**
Status : **Answered**
Chosen Option : **1**

Q.5 **The following sentence has been split into four segments. Identify the segment that contains a grammatical error.**

I caught / a white cat / rustling / beneath my room.

Ans
✘ 1. a white cat
✘ 2. I caught
✘ 3. rustling
✔ 4. beneath my room.

Question ID : **26433096145**
Status : **Answered**
Chosen Option : **4**

Q.6 **Select the option that expresses the given sentence in reported speech.**

"We will have a thorough search before opening the room," the inspector told his subordinates.

Ans
✘ 1. The inspector told his subordinates that they would be having a thorough search before opening the room.
✘ 2. The inspector told his subordinates that they can have a thorough search before opening the room.
✘ 3. The inspector told his subordinates that they will had a thorough search before opening the room.
✔ 4. The inspector told his subordinates that they would have a thorough search before opening the room.

Question ID : **26433091960**
Status : **Answered**
Chosen Option : **4**

Q.7 **Select the option that expresses the given sentence in reported speech.**
The teacher said, "She had started the fight".

Ans
✘ 1. The teacher complained that she has started the fight.
✔ 2. The teacher said that she had started the fight.
✘ 3. The teacher ordered that she had started the fight.
✘ 4. The teacher said that she has started the fight.

Question ID : **264330120518**
Status : **Answered**
Chosen Option : **2**

Q.8 Select the option that can be used as a one-word substitute for the underlined group of words in the given sentence.

The war resulted in ruthless killing of many people.

Ans
1. sacrilege
2. fratricide
3. carnage
4. murder

Question ID : **26433073857**
Status : **Answered**
Chosen Option : **3**

Q.9 Select the option that expresses the given sentence in passive voice.
The storm destroyed the entire village.

Ans
1. The entire village was destroyed by the storm.
2. The storm was destroying the entire village.
3. The village was being destroyed entirely by the storm.
4. The village was entirely destroyed by the storm.

Question ID : **264330133340**
Status : **Answered**
Chosen Option : **1**

Q.10 Select the most appropriate synonym for the highlighted word.
The hapless incident was a result of sheer negligence by the authorities.

Ans
1. joyful
2. triumphant
3. ill- fated
4. grateful

Question ID : **264330120722**
Status : **Answered**
Chosen Option : **3**

Q.11 Select the most appropriate option to substitute the underlined segment in the given sentence.

She has gained a lot of fame but still she is very realistic and sensible.

Ans
1. down to earth
2. down to it
3. down to bottom
4. down to drown

Question ID : **26433089836**
Status : **Answered**
Chosen Option : **1**

Q.12 Select the INCORRECTLY spelt word.

Ans
1. Publicly
2. Punctual
3. Protien
4. Pursuit

Question ID : **26433088414**
Status : **Answered**
Chosen Option : **3**

Q.13 Select the most appropriate ANTONYM of the given word.

Hasten

Ans
✗ 1. Triumph
✗ 2. Spooky
✗ 3. Present
✓ 4. Dawdle

Question ID : **26433073992**
Status : **Answered**
Chosen Option : **4**

Q.14 Select the most appropriate option to fill in the blank.

Conditions such as stress, depression and anxiety can all affect mental health and _____ a person's routine.

Ans
✗ 1. fragment
✗ 2. crush
✗ 3. dishevel
✓ 4. disrupt

Question ID : **26433060953**
Status : **Answered**
Chosen Option : **4**

Q.15 Select the most appropriate option that can substitute the underlined segment in the given sentence. If there is no need to substitute it, select 'No substitution'.

He was <u>advised for</u> walking alone in the neighbourhood.

Ans
✗ 1. No substitution
✗ 2. advised about
✓ 3. advised against
✗ 4. advised on

Question ID : **26433073167**
Status : **Answered**
Chosen Option : **1**

Comprehension:

In the following passage, some words have been deleted. Read the passage carefully and select the most appropriate option to fill in each blank.
The Publications Division (PD), one of the leading publishing houses in the country and the largest in the public sector, functions (1)_____ the Ministry of Information and Broadcasting. It attempts to promote National Integration by (2)_____ information and creating awareness about the various activities, regions, people and the (3)_____ cultures and beliefs of the Nation. The Division publishes and sells books at affordable prices through its outlets in important cities and also (4)_____ agents. It also participates in exhibitions and books fairs to promote the sale of books and journals. Till date, 7,600 titles (5)_____ published, of which 1,500 are live today. Besides books, the Publication Division has also brought out 21 journals about various issues of national and social significance.

SubQuestion No : 16

Q.16 Select the most appropriate option to fill in blank no. 1.

Ans
✗ 1. of
✗ 2. in
✓ 3. under
✗ 4. on

Question ID : **264330132883**
Status : **Answered**
Chosen Option : **3**

Comprehension:

In the following passage, some words have been deleted. Read the passage carefully and select the most appropriate option to fill in each blank.
The Publications Division (PD), one of the leading publishing houses in the country and the largest in the public sector, functions (1)_____ the Ministry of Information and Broadcasting. It attempts to promote National Integration by (2)_____ information and creating awareness about the various activities, regions, people and the (3)_____ cultures and beliefs of the Nation. The Division publishes and sells books at affordable prices through its outlets in important cities and also (4)_____ agents. It also participates in exhibitions and books fairs to promote the sale of books and journals. Till date, 7,600 titles (5)_____ published, of which 1,500 are live today. Besides books, the Publication Division has also brought out 21 journals about various issues of national and social significance.

SubQuestion No : 17

Q.17 Select the most appropriate option to fill in blank no. 2.

Ans
✗ 1. concealing
✓ 2. disseminating
✗ 3. pouring
✗ 4. assembling

Question ID : **264330132884**
Status : **Answered**
Chosen Option : **4**

Comprehension:

In the following passage, some words have been deleted. Read the passage carefully and select the most appropriate option to fill in each blank.
The Publications Division (PD), one of the leading publishing houses in the country and the largest in the public sector, functions (1)_____ the Ministry of Information and Broadcasting. It attempts to promote National Integration by (2)_____ information and creating awareness about the various activities, regions, people and the (3)_____ cultures and beliefs of the Nation. The Division publishes and sells books at affordable prices through its outlets in important cities and also (4)_____ agents. It also participates in exhibitions and books fairs to promote the sale of books and journals. Till date, 7,600 titles (5)_____ published, of which 1,500 are live today. Besides books, the Publication Division has also brought out 21 journals about various issues of national and social significance.

SubQuestion No : 18

Q.18 Select the most appropriate option to fill in blank no. 3.

Ans
✗ 1. same
✓ 2. myriad
✗ 3. clear
✗ 4. absolute

Question ID : **264330132885**
Status : **Answered**
Chosen Option : **2**

Comprehension:

In the following passage, some words have been deleted. Read the passage carefully and select the most appropriate option to fill in each blank.
The Publications Division (PD), one of the leading publishing houses in the country and the largest in the public sector, functions (1)_____ the Ministry of Information and Broadcasting. It attempts to promote National Integration by (2)_____ information and creating awareness about the various activities, regions, people and the (3)_____ cultures and beliefs of the Nation. The Division publishes and sells books at affordable prices through its outlets in important cities and also (4)_____ agents. It also participates in exhibitions and books fairs to promote the sale of books and journals. Till date, 7,600 titles (5)_____ published, of which 1,500 are live today. Besides books, the Publication Division has also brought out 21 journals about various issues of national and social significance.

SubQuestion No : 19

Q.19 Select the most appropriate option to fill in blank no. 4.

Ans
✔ 1. through
✘ 2. as
✘ 3. about
✘ 4. in

Question ID : **264330132886**
Status : **Answered**
Chosen Option : **1**

Comprehension:

In the following passage, some words have been deleted. Read the passage carefully and select the most appropriate option to fill in each blank.
The Publications Division (PD), one of the leading publishing houses in the country and the largest in the public sector, functions (1)_____ the Ministry of Information and Broadcasting. It attempts to promote National Integration by (2)_____ information and creating awareness about the various activities, regions, people and the (3)_____ cultures and beliefs of the Nation. The Division publishes and sells books at affordable prices through its outlets in important cities and also (4)_____ agents. It also participates in exhibitions and books fairs to promote the sale of books and journals. Till date, 7,600 titles (5)_____ published, of which 1,500 are live today. Besides books, the Publication Division has also brought out 21 journals about various issues of national and social significance.

SubQuestion No : 20

Q.20 Select the most appropriate option to fill in blank no. 5.

Ans
✘ 1. have being
✔ 2. have been
✘ 3. have be
✘ 4. had being

Question ID : **264330132887**
Status : **Answered**
Chosen Option : **2**

Comprehension:

Read the given passage and answer the question that follows.

When the dance had finished, Odysseus stood, his voice raised for all to hear. “We are truly honoured by your performance; not everyone can say that they have seen the dancers of Scyros. As tokens of our admiration we have brought gifts for you and your king.”
A murmur of excitement. Luxuries did not come often to Scyros; no one here had the money to buy them.
“You are too kind.” Lycomedes’ face was flushed with genuine pleasure; he had not expected this generosity. The servants brought trunks forth at Odysseus’ signal and began unloading them on the long tables. I saw the glitter of silver, the shine of glass and gems. All of us, men and women both, leaned towards them, eager to see.
‘Please, take what you like,’ Odysseus said. The girls moved swiftly to the tables, and I watched them fingering the bright trinkets: perfumes in delicate glass bottles stoppered with a bit of wax; mirrors with carved ivory for handles; bracelets of twisted gold; ribbons, dyed deep in purples and reds. Among these were a few things I assumed were meant for Lycomedes and his counsellors: leather-bound shields, carved spear hafts, and silvered swords with supple kidskin sheathes. Lycomedes’ eyes had caught on one of these, like a fish snagged by a line. Odysseus stood near, presiding benevolently.
Achilles kept to the back, drifting slowly along the table. He paused to dab some perfume on his slender wrists, stroke the smooth handle of a mirror. He lingered a moment over a pair of earrings, blue stones set in silver wire.
A movement at the far end of the hall caught my eye. Diomedes had crossed the chamber and was speaking with one of his servants, who nodded and left through the large double doors. Whatever it was could not be important; Diomedes seemed half-asleep, his eyes heavy-lidded and bored.
I looked back to Achilles. He was holding the earrings up to his ears now, turning them this way and that, pursing his lips, playing at girlishness. It amused him, and the corner of his mouth curved up. His eyes flicked around the hall, catching for a moment on my face. I could not help myself. I smiled.

SubQuestion No : 21

Q.21 Which word in the passage is OPPOSITE in meaning to ‘advanced’?

Ans

✗ 1. Flushed

✓ 2. Lingered

✗ 3. Crossed

✗ 4. Snagged

Question ID : **264330132869**
Status : **Answered**
Chosen Option : **2**

Comprehension:

Read the given passage and answer the question that follows.

When the dance had finished, Odysseus stood, his voice raised for all to hear. “We are truly honoured by your performance; not everyone can say that they have seen the dancers of Scyros. As tokens of our admiration we have brought gifts for you and your king.”
A murmur of excitement. Luxuries did not come often to Scyros; no one here had the money to buy them.
“You are too kind.” Lycomedes’ face was flushed with genuine pleasure; he had not expected this generosity. The servants brought trunks forth at Odysseus’ signal and began unloading them on the long tables. I saw the glitter of silver, the shine of glass and gems. All of us, men and women both, leaned towards them, eager to see.
‘Please, take what you like,’ Odysseus said. The girls moved swiftly to the tables, and I watched them fingering the bright trinkets: perfumes in delicate glass bottles stoppered with a bit of wax; mirrors with carved ivory for handles; bracelets of twisted gold; ribbons, dyed deep in purples and reds. Among these were a few things I assumed were meant for Lycomedes and his counsellors: leather-bound shields, carved spear hafts, and silvered swords with supple kidskin sheathes. Lycomedes’ eyes had caught on one of these, like a fish snagged by a line. Odysseus stood near, presiding benevolently.
Achilles kept to the back, drifting slowly along the table. He paused to dab some perfume on his slender wrists, stroke the smooth handle of a mirror. He lingered a moment over a pair of earrings, blue stones set in silver wire.
A movement at the far end of the hall caught my eye. Diomedes had crossed the chamber and was speaking with one of his servants, who nodded and left through the large double doors. Whatever it was could not be important; Diomedes seemed half-asleep, his eyes heavy-lidded and bored.
I looked back to Achilles. He was holding the earrings up to his ears now, turning them this way and that, pursing his lips, playing at girlishness. It amused him, and the corner of his mouth curved up. His eyes flicked around the hall, catching for a moment on my face. I could not help myself. I smiled.

SubQuestion No : 22

Q.22 “He was holding the earrings up to his ears now, turning them this way and that, pursing his lips, playing at girlishness.”

What do you infer as the most probable reason for Achilles’ behaviour?

Ans

✗ 1. Achilles was selecting an ideal gift for Lycomedes.

✗ 2. Achilles was in charge of selecting the best accessories for war.

✓ 3. Achilles was in a woman’s disguise and was playing his part.

✗ 4. Achilles was playing the part of an ideal host.

Question ID : **264330132870**
Status : **Not Answered**
Chosen Option : **--**

Comprehension:

Read the given passage and answer the question that follows.

When the dance had finished, Odysseus stood, his voice raised for all to hear. “We are truly honoured by your performance; not everyone can say that they have seen the dancers of Scyros. As tokens of our admiration we have brought gifts for you and your king.”
A murmur of excitement. Luxuries did not come often to Scyros; no one here had the money to buy them.
“You are too kind.” Lycomedes’ face was flushed with genuine pleasure; he had not expected this generosity. The servants brought trunks forth at Odysseus’ signal and began unloading them on the long tables. I saw the glitter of silver, the shine of glass and gems. All of us, men and women both, leaned towards them, eager to see.
‘Please, take what you like,’ Odysseus said. The girls moved swiftly to the tables, and I watched them fingering the bright trinkets: perfumes in delicate glass bottles stoppered with a bit of wax; mirrors with carved ivory for handles; bracelets of twisted gold; ribbons, dyed deep in purples and reds. Among these were a few things I assumed were meant for Lycomedes and his counsellors: leather-bound shields, carved spear hafts, and silvered swords with supple kidskin sheathes. Lycomedes’ eyes had caught on one of these, like a fish snagged by a line. Odysseus stood near, presiding benevolently.
Achilles kept to the back, drifting slowly along the table. He paused to dab some perfume on his slender wrists, stroke the smooth handle of a mirror. He lingered a moment over a pair of earrings, blue stones set in silver wire.
A movement at the far end of the hall caught my eye. Diomedes had crossed the chamber and was speaking with one of his servants, who nodded and left through the large double doors. Whatever it was could not be important; Diomedes seemed half-asleep, his eyes heavy-lidded and bored.
I looked back to Achilles. He was holding the earrings up to his ears now, turning them this way and that, pursing his lips, playing at girlishness. It amused him, and the corner of his mouth curved up. His eyes flicked around the hall, catching for a moment on my face. I could not help myself. I smiled.

SubQuestion No : 23

Q.23 Why was Odysseus distributing the gifts?

Ans

✗ 1. Because he was very generous and wanted to help the people of Scyros who could not afford such gifts.

✗ 2. Because he knew Achilles’ fascination for jewellery and wanted to gift him earrings and other ornaments.

✓ 3. Because he was pleased after witnessing the performance of the dancers of Scyros.

✗ 4. Because he wanted to take Lycomedes to war and had come to gift him swords and shields.

Question ID : **264330132867**
Status : **Not Answered**
Chosen Option : **--**

Comprehension:

Read the given passage and answer the question that follows.

When the dance had finished, Odysseus stood, his voice raised for all to hear. “We are truly honoured by your performance; not everyone can say that they have seen the dancers of Scyros. As tokens of our admiration we have brought gifts for you and your king.”
A murmur of excitement. Luxuries did not come often to Scyros; no one here had the money to buy them.
“You are too kind.” Lycomedes’ face was flushed with genuine pleasure; he had not expected this generosity. The servants brought trunks forth at Odysseus’ signal and began unloading them on the long tables. I saw the glitter of silver, the shine of glass and gems. All of us, men and women both, leaned towards them, eager to see.
‘Please, take what you like,’ Odysseus said. The girls moved swiftly to the tables, and I watched them fingering the bright trinkets: perfumes in delicate glass bottles stoppered with a bit of wax; mirrors with carved ivory for handles; bracelets of twisted gold; ribbons, dyed deep in purples and reds. Among these were a few things I assumed were meant for Lycomedes and his counsellors: leather-bound shields, carved spear hafts, and silvered swords with supple kidskin sheathes. Lycomedes’ eyes had caught on one of these, like a fish snagged by a line. Odysseus stood near, presiding benevolently.
Achilles kept to the back, drifting slowly along the table. He paused to dab some perfume on his slender wrists, stroke the smooth handle of a mirror. He lingered a moment over a pair of earrings, blue stones set in silver wire.
A movement at the far end of the hall caught my eye. Diomedes had crossed the chamber and was speaking with one of his servants, who nodded and left through the large double doors. Whatever it was could not be important; Diomedes seemed half-asleep, his eyes heavy-lidded and bored.
I looked back to Achilles. He was holding the earrings up to his ears now, turning them this way and that, pursing his lips, playing at girlishness. It amused him, and the corner of his mouth curved up. His eyes flicked around the hall, catching for a moment on my face. I could not help myself. I smiled.

SubQuestion No : 24

Q.24 “Lycomedes’ eyes had caught on one of these, like a fish snagged by a line.” What can be inferred from this statement?

Ans

✗ 1. He was attracted to the unique looking sword which looked like a fishing line with a hook.

✓ 2. Being a warrior, he was attracted to the sword and all the more since he could not afford one like that on his own.

✗ 3. He was very cunning and wanted to take the shields and swords in order to fight Odysseus later on.

✗ 4. He was a greedy man and wanted to take the best gifts for himself without sharing anything with others.

Question ID : **264330132871**
Status : **Not Answered**
Chosen Option : **--**

Comprehension:

Read the given passage and answer the question that follows.

When the dance had finished, Odysseus stood, his voice raised for all to hear. “We are truly honoured by your performance; not everyone can say that they have seen the dancers of Scyros. As tokens of our admiration we have brought gifts for you and your king.”
A murmur of excitement. Luxuries did not come often to Scyros; no one here had the money to buy them.
“You are too kind.” Lycomedes’ face was flushed with genuine pleasure; he had not expected this generosity. The servants brought trunks forth at Odysseus’ signal and began unloading them on the long tables. I saw the glitter of silver, the shine of glass and gems. All of us, men and women both, leaned towards them, eager to see.
‘Please, take what you like,’ Odysseus said. The girls moved swiftly to the tables, and I watched them fingering the bright trinkets: perfumes in delicate glass bottles stoppered with a bit of wax; mirrors with carved ivory for handles; bracelets of twisted gold; ribbons, dyed deep in purples and reds. Among these were a few things I assumed were meant for Lycomedes and his counsellors: leather-bound shields, carved spear hafts, and silvered swords with supple kidskin sheathes. Lycomedes’ eyes had caught on one of these, like a fish snagged by a line. Odysseus stood near, presiding benevolently.
Achilles kept to the back, drifting slowly along the table. He paused to dab some perfume on his slender wrists, stroke the smooth handle of a mirror. He lingered a moment over a pair of earrings, blue stones set in silver wire.
A movement at the far end of the hall caught my eye. Diomedes had crossed the chamber and was speaking with one of his servants, who nodded and left through the large double doors. Whatever it was could not be important; Diomedes seemed half-asleep, his eyes heavy-lidded and bored.
I looked back to Achilles. He was holding the earrings up to his ears now, turning them this way and that, pursing his lips, playing at girlishness. It amused him, and the corner of his mouth curved up. His eyes flicked around the hall, catching for a moment on my face. I could not help myself. I smiled.

SubQuestion No : 25

Q.25 What is the passage based upon?

Ans

✗ 1. A palace scene where the king and his counsellors are deciding to give gifts to the poor people who had just completed their dance performance in front of everyone.

✗ 2. A palace scene where the king is distributing gifts to the performers who are very poor and cannot afford to buy such gifts on their own.

✗ 3. A palace scene where a dance performance is taking place and thereafter, gifts are distributed to the performers and their selecting the trinkets are described.

✓ 4. A palace scene where gifts are being distributed after a dance performance and detailed descriptions of the gifts and the way that people are choosing them are presented.

Question ID : **264330132868**
Status : **Not Answered**
Chosen Option : **--**

Phase-XI/2023/Selection Posts and Selection Posts/Ladakh/2023

Roll Number	Selection Post
Candidate Name	Selection Post
Venue Name	TCS Gito Bitan
Exam Date	28/06/2023
Exam Time	9:00 AM - 10:00 AM
Subject	Selection Post Matriculation Level

Section : **General Intelligence**

Q.1 **Select the option that is related to the third term in the same way as the second term is related to the first term and the sixth term is related to the fifth term.**
FEDERAL : LAREDEF :: ECONOMY : ? :: GENERAL : LARENEG

Ans
✗ 1. MONEYCO
✓ 2. YMONOCE
✗ 3. OMYNECO
✗ 4. COMONEY

Question ID : **264330142836**
Status : **Answered**
Chosen Option : **2**

Q.2 **Select the option that is related to the third word in the same way as the second word is related to the first word. (The words must be considered as meaningful English words and must NOT be related to each other based on the number of letters/number of consonants/vowels in the word)**

Pupils : Class :: Flowers : ?

Ans
✗ 1. Brood
✓ 2. Bouquet
✗ 3. Rose
✗ 4. Band

Question ID : **264330142861**
Status : **Answered**
Chosen Option : **2**

Q.3 Select the correct mirror image of the given combination when the mirror is placed at 'PQ' as shown below.

mS5aT7raKr | (P–Q)

Ans
✗ 1. 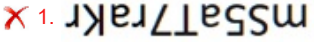
✓ 2. 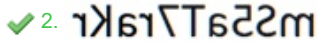
✗ 3. mS5aT7raKr
✗ 4. 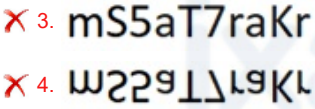

Question ID : **264330143278**
Status : **Answered**
Chosen Option : **2**

Q.4 Select the option that is related to the third word in the same way as the second word is related to the first word. (The words must be considered as meaningful English words and must NOT be related to each other based on the number of letters/number of consonants/vowels in the word)

Escape : Abscond :: Idea : ?

Ans
1. Squander
2. Empty
3. Notion
4. Artificial

Question ID : **264330142859**
Status : **Answered**
Chosen Option : **3**

Q.5 Three Statements are given followed by Three conclusions numbered I, II and III. Assuming the statements to be true, even if they seem to be at variance with commonly known facts, decide which of the conclusions logically follow(s) from the statements.

Statements:
All keys are windows.
No window is a door.
Some doors are locks.

Conclusions:
I. Some locks are keys.
II. No lock is a window.
III. No door is a key.

Ans
1. Both conclusions I and II follow.
2. Only conclusion II follows.
3. Only conclusion I follows.
4. Only conclusion III follows.

Question ID : **264330142877**
Status : **Answered**
Chosen Option : **4**

Q.6 Three statements are followed by three conclusions numbered I, II and III. You have to consider these statements to be true, even if they seem to be at variance with commonly known facts. Decide which of the given conclusions logically follow(s) from the given statements.

Statements:
All bottles are plastics.
Some plastics are fibres.
Some fibres are glasses.

Conclusions:
(I) Some fibres are plastics.
(II) All plastics are bottles.
(III) Some glasses are fibres.

Ans
1. None of the conclusions follows
2. Only conclusions I and III follow
3. Only conclusion II follows
4. Only conclusion I follows

Question ID : **264330142973**
Status : **Answered**
Chosen Option : **2**

Q.7 Which of the following numbers will replace the question mark (?) in the given series?
73, 57, 43, 31, ?, 13

Ans
1. 27
2. 25
3. 29
4. 21

Question ID : **26433056436**
Status : **Answered**
Chosen Option : **4**

Q.8 Select the option that indicates the correct arrangement of the given words in a logical and meaningful order.
1. Wheat
2. Dough
3. Bake
4. Grind
5. Bread

Ans
1. 4, 2, 1, 3, 5
2. 1, 4, 2, 3, 5
3. 3, 1, 5, 2, 4
4. 1, 4, 3, 5, 2

Question ID : **264330125998**
Status : **Answered**
Chosen Option : **4**

Q.9 Select the option that is related to the fourth term in the same way as the first term is related to the second term and the fifth term is related to the sixth term
9 : 126 :: ? : 238 :: 21 : 294

Ans
1. 18
2. 28
3. 17
4. 22

Question ID : **26433040812**
Status : **Answered**
Chosen Option : **3**

Q.10 'A # B' means 'A is the daughter B'
'A @ B' means 'A is the only son of B'.
'A & B' means 'A is the mother of B'.
'A % B' means 'A is the father-in-law of B'.
If P # Q @ R % S & T @ Q , then how is P related to T?

Ans
1. Sister
2. Mother's sister
3. Brother
4. Father's brother

Question ID : **26433091636**
Status : **Answered**
Chosen Option : **3**

Q.11 Select the option that is related to the fifth term in the same way as the second term is related to the first term and the fourth term is related to the third term.
FLIGHT : GHIFLT :: PERIOD : IORPED :: GARLIC : ?

Ans
1. LIRGCA
2. LIRGAC
3. RILACG
4. RILAGC

Question ID : **264330142835**
Status : **Answered**
Chosen Option : **2**

Q.12 Select the option that indicates the correct arrangement of the given words in a logical and meaningful order.
1. Country
2. Continent
3. City
4. Street
5. State

Ans
1. 1, 2, 5, 3, 4
2. 1, 2, 3, 5, 4
3. 2, 1, 5, 3, 4
4. 3, 2, 1, 5, 4

Question ID : **264330125993**
Status : **Answered**
Chosen Option : **1**

Q.13 Which letter-cluster will replace the question mark (?) and complete the given series?
UTSR, XWVU, ?, DCBA, GFED

Ans
1. BZYW
2. BZYX
3. AZWY
4. AZYX

Question ID : **264330142915**
Status : **Answered**
Chosen Option : **4**

Q.14 Which letter cluster will replace the question mark (?) to complete the given series?
TUBE, SXEH, ?, QDKN, PGNQ

Ans
1. RAHK
2. RADG
3. RAKH
4. RAGD

Question ID : **26433056232**
Status : **Answered**
Chosen Option : **1**

Q.15

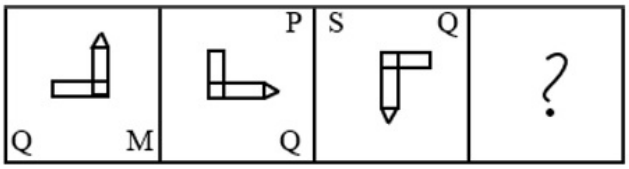

Select the figure from among the given options that can replace the question mark (?) in the following series.

Ans

✗ 1.

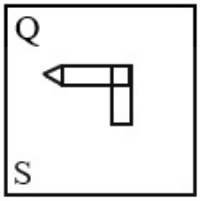

✓ 2.

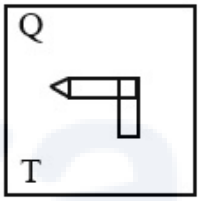

✗ 3.

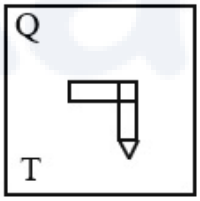

✗ 4.

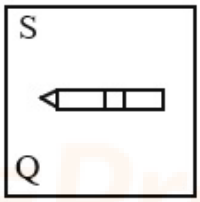

Question ID : **264330143263**
Status : **Answered**
Chosen Option : **1**

Q.16 **A − B means 'A is the wife of B';**
A + B means 'A is the sister of B' and
A * B means 'A is the father of B'.
If Q − T * Y + M − K, then how is Q related to K?

Ans

✓ 1. Mother-in-law

✗ 2. Mother

✗ 3. Sister

✗ 4. Grandmother

Question ID : **26433092469**
Status : **Answered**
Chosen Option : **1**

Q.17 Select the correct combination of mathematical signs to sequentially replace the * signs and to balance the given equation.
83*16*4*57*3

Ans
1. =,÷,+,−
2. −,×,=,÷
3. −,+, =,−
4. −,÷,=,+

Question ID : **264330142882**
Status : **Answered**
Chosen Option : **2**

Q.18

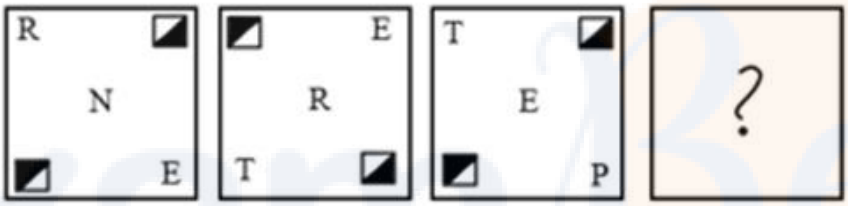

Select the figure that will replace the question mark (?) in the following figure series.

Ans

1. 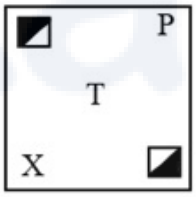

2. 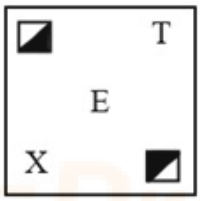

3. 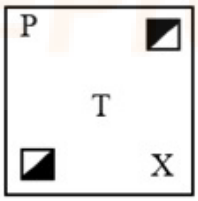

4. 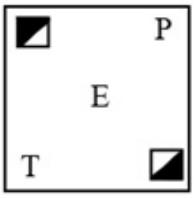

Question ID : **264330143087**
Status : **Answered**
Chosen Option : **1**

Q.19 Three statements are given, followed by three conclusions numbered I, II and III. Assuming the statements to be true, even if they seem to be at variance with commonly known facts, decide which of the conclusions logically follow(s) from the statements.

Statements:
Some diamonds are stones.
Some stones are hard.
All hard are rocks.

Conclusions:
I. Some stones are diamonds.
II. All stones are hard.
III. Some hard are rocks.

Ans
✗ 1. All the conclusions follow
✗ 2. Only conclusions I and II follow
✗ 3. Only conclusions II and III follow
✓ 4. Only conclusions I and III follow

Question ID : **26433092644**
Status : **Answered**
Chosen Option : **4**

Q.20 Select the option that represents the correct order of the given words as they would appear in an English dictionary.

1. Cope
2. Cosmetic
3. Courage
4. Cough
5. Course
6. Courier

Ans
✓ 1. 1, 2, 4, 3, 6, 5
✗ 2. 1, 2, 4, 3, 5, 6
✗ 3. 1, 2, 4, 6, 3, 5
✗ 4. 2, 1, 4, 3, 6, 5

Question ID : **264330142926**
Status : **Answered**
Chosen Option : **1**

Q.21 Select the combination of letters that when sequentially placed in the blanks of the given series, will complete the series.
PB_EP_UF_BU_PBUH

Ans
✓ 1. UBPG
✗ 2. RUPE
✗ 3. URGH
✗ 4. EPRU

Question ID : **26433057811**
Status : **Answered**
Chosen Option : **1**

Q.22 In a code language, 'chores are hobbies' is written as 'tpl esr nil', 'hobbies keep me busy' is written as 'cha esr lon ane', 'busy with chores' is written as 'sia ane nil'. What is the code for the word 'with' in this language?

Ans
✔ 1. sia
✘ 2. ane
✘ 3. cha
✘ 4. tpl

Question ID : **26433056771**
Status : **Answered**
Chosen Option : **1**

Q.23 Read the given statements and conclusions carefully. Assuming that the information given in the statements is true, even if it appears to be at variance with commonly known facts, decide which of the given conclusions logically follow(s) from the statements.

Statements:
All pigeons are ants.
Some ants are birds.
All birds are cats.

Conclusions:
I. Some cats are pigeons.
II. Some birds are pigeons.
III. Some cats are ants.

Ans
✔ 1. Only conclusion III follows
✘ 2. Only conclusion II follows
✘ 3. All conclusions follow
✘ 4. Only conclusion I follows

Question ID : **26433068546**
Status : **Answered**
Chosen Option : **1**

Q.24 Select the option that is related to the fourth term in the same way as the first term is related to the second term and the fifth term is related to the sixth term
22 : 676 :: ? : 361 :: 2 : 36

Ans
✘ 1. 18
✔ 2. 15
✘ 3. 17
✘ 4. 13

Question ID : **26433040803**
Status : **Answered**
Chosen Option : **2**

Q.25 'A # B' means 'A is the brother of B'.
'A @ B' means 'A is the daughter of B'.
'A & B' means 'A is the husband of B'.
'A % B' means 'A is the wife of B'.
If S % D # F @ G & H @ J, then how is F related to H?

Ans
✔ 1. Daughter
✘ 2. Son's wife
✘ 3. Daughter's daughter
✘ 4. Mother

Question ID : **264330142902**
Status : **Answered**
Chosen Option : **4**

Section : **General Awareness**

Q.1 In September 2021, the 'SAATH' initiative was launched in _____, for women associated with Self Help Groups (SHGs).

Ans
1. Tamil Nadu
2. Jammu and Kashmir
3. Kerala
4. Andaman and Nicobar Islands

Question ID : **26433082809**
Status : **Not Answered**
Chosen Option : **--**

Q.2 Rajya Sabha has to return the money bill to Lok Sabha with or without the recommendation within _____ .

Ans
1. 10 days
2. 30 days
3. 14 days
4. 21 days

Question ID : **264330112758**
Status : **Answered**
Chosen Option : **3**

Q.3 In January 2022, TS Tirumurti was in news due to:

Ans
1. being nominated as the president of FIH
2. assuming chair of the Counter-Terrorism Committee of the United Nations
3. becoming FIFA player of the year
4. becoming the first Indian to reach the north pole

Question ID : **26433082814**
Status : **Answered**
Chosen Option : **2**

Q.4 The 2021, U-19 Asia Cup Cricket was hosted by which of the following countries?

Ans
1. Qatar
2. Bangladesh
3. Pakistan
4. UAE

Question ID : **26433054675**
Status : **Answered**
Chosen Option : **2**

Q.5 Identify the odd option in relation to the oceanic layers.

Ans
1. The Oceanic Deeps
2. The Oceanic Slope
3. The Continental Shelf
4. The Continental Slope

Question ID : **264330142699**
Status : **Answered**
Chosen Option : **3**

Q.6 According to standard census definition, who among the following can be categorised as a main worker in India?

Ans
✗ 1. A person who works for at least 160 days
✓ 2. A person who works for at least 183 days
✗ 3. A person who works for at least 200 days
✗ 4. A person who works for at least 100 days

Question ID : **264330109871**
Status : **Not Answered**
Chosen Option : **--**

Q.7 Who is the 50th Chief Justice of India?

Ans
✗ 1. UU Lalit
✓ 2. DY Chandrachud
✗ 3. NV Ramana
✗ 4. Sharad Arvind Bobde

Question ID : **264330113426**
Status : **Answered**
Chosen Option : **2**

Q.8 India lifted a record-extending _____ ICC U19 World Cup title after defeating England in the final at the Sir Vivian Richards Stadium in North Sound, Antigua in February 2022.

Ans
✓ 1. fifth
✗ 2. third
✗ 3. sixth
✗ 4. eighth

Question ID : **26433054451**
Status : **Not Answered**
Chosen Option : **--**

Q.9 Triple point can be defined as:

Ans
✗ 1. the condition of temperature under which the gaseous and liquid phases of a substance can exist in equilibrium
✗ 2. the temperature at which solid is converted into liquid
✗ 3. the condition of pressure under which the solid and liquid phases of a substance can exist in equilibrium
✓ 4. the condition of temperature and pressure under which the gaseous, liquid and solid phases of a substance can exist in equilibrium

Question ID : **26433054913**
Status : **Not Answered**
Chosen Option : **--**

Q.10 In which year, the Koya rebellion took place in the eastern Godavari tract?

Ans
✗ 1. 1882-1883
✗ 2. 1887-1888
✓ 3. 1879-1880
✗ 4. 1874-1875

Question ID : **264330142807**
Status : **Answered**
Chosen Option : **1**

Q.11 For how many days did the Government of India launch the 'Garib Kalyan Rojgar Abhiyan' (GKRA), in June 2020?

Ans
1. 100 days
2. 150 days
3. 125 days
4. 200 days

Question ID : **264330113299**
Status : **Not Answered**
Chosen Option : **--**

Q.12 Devdas Smriti Panthi Dance Award is related to which state?

Ans
1. Rajasthan
2. Bihar
3. Jharkhand
4. Chhattisgarh

Question ID : **26433074137**
Status : **Answered**
Chosen Option : **4**

Q.13 Fazilka Heritage Festival is an annual art, cultural and food festival celebrated in which of the following states?

Ans
1. Punjab
2. Maharashtra
3. Haryana
4. Uttar Pradesh

Question ID : **264330141232**
Status : **Not Answered**
Chosen Option : **--**

Q.14 Identify an algae that undergoes anisogamous fusion of gametes.

Ans
1. Spirogyra
2. Eudorina
3. Volvox
4. Ulothrix

Question ID : **26433064745**
Status : **Answered**
Chosen Option : **1**

Q.15 The correct sequence in descending order of the following states in terms of the proved coal reserves (as of the Ministry of Coal, Government of India, 2018) is _____.

Ans
1. Jharkhand, Odisha, Chhattisgarh, West Bengal
2. Odisha, Chhattisgarh, Madhya Pradesh, Jharkhand
3. Jharkhand, Chhattisgarh, Odisha, Madhya Pradesh
4. Chhattisgarh, Odisha, Jharkhand, Madhya Pradesh

Question ID : **26433097094**
Status : **Not Answered**
Chosen Option : **--**

Q.16 Zakir Hussain is renowned for playing the ____.

Ans
1. santoor
2. sitar
3. shehnai
4. tabla

Question ID : **264330141391**
Status : **Answered**
Chosen Option : **4**

Q.17 In North Indian temple architecture, which element denotes the superstructure or tower above the sanctum and the pillared mandapas?

Ans
1. Kalasha
2. Amalaka
3. Shikhara
4. Antarala

Question ID : **26433090747**
Status : **Answered**
Chosen Option : **3**

Q.18 Lai Haraoba is the earliest form of dance that forms the basis of all stylist dances of _____.

Ans
1. Manipur
2. Madhya Pradesh
3. Punjab
4. Uttar Pradesh

Question ID : **264330141226**
Status : **Answered**
Chosen Option : **1**

Q.19 Which of the following autobiographies was written by the Indian female poet Kamala Das, who was nominated for Nobel Prize for literature in 1984?

Ans
1. My Story
2. A Life Less Ordinary
3. A Life Apart
4. Smritichitre: The Memoire of a Spirited Wife

Question ID : **264330141403**
Status : **Not Answered**
Chosen Option : **--**

Q.20 'Vikramarjuna -Vijaya' composed by Pampa was written in which of the following languages?

Ans
1. Sanskrit
2. Tamil
3. Telugu
4. Kannada

Question ID : **26433081937**
Status : **Not Answered**
Chosen Option : **--**

Q.21 Which of the following National Waterways is located in Tamil Nadu?

Ans
1. National Waterway-97
2. National Waterway-93
3. National Waterway-98
4. National Waterway-99

Question ID : **26433067188**
Status : **Not Answered**
Chosen Option : **--**

Q.22 Pushyamitra, who was the commander of Brihadratha, the last Mauryan emperor, killed the king and established a new dynasty. Which of the following was his dynasty?

Ans
1. Shunga
2. Satavahana
3. Chedi
4. Kanva

Question ID : **264330142802**
Status : **Answered**
Chosen Option : **1**

Q.23 Who among the following founded the 'Forward Bloc'?

Ans
1. Motilal Nehru
2. Dadabhai Naoroji
3. Subhas Chandra Bose
4. Surendranath Banerjee

Question ID : **26433055015**
Status : **Answered**
Chosen Option : **3**

Q.24 Who became the first Indian to win a silver medal in an individual section of the Para Archery World championship in February 2022?

Ans
1. Pooja Jatyan
2. Rakesh Kumar
3. Jyothi Surekha Vennam
4. Harvinder Singh

Question ID : **26433081842**
Status : **Not Answered**
Chosen Option : **--**

Q.25 Identify the type of cell that is long and branched.

Ans
1. Nerve cell
2. Columnar epithelial cell
3. White blood cell
4. Red blood cell

Question ID : **264330142696**
Status : **Answered**
Chosen Option : **1**

Section : **Quantitative Aptitude**

Q.1 The largest number of four digits that is divisible by 12,15 and 18 is _____.

Ans
1. 9450
2. 9900
3. 9000
4. 9750

Question ID : **264330142680**
Status : **Answered**
Chosen Option : **2**

Q.2 Find the time taken by a 150 m long train, running at a speed of 63 km/h, to cross another train of length 100 m, running at a speed of 45 km/h in the same direction.

Ans
1. 40 seconds
2. 45 seconds
3. 50 seconds
4. 60 seconds

Question ID : **264330142540**
Status : **Answered**
Chosen Option : **3**

Q.3 A can complete a piece of work in 12 days while B can the same work in 18 days. If they both work together, then how many days will be required to finish the work?

Ans
1. 6.5
2. 6
3. 7
4. 7.2

Question ID : **26433063961**
Status : **Answered**
Chosen Option : **4**

Q.4 A vehicle travels 200 metres in 5 sec and then another 250 metres in 5 sec. What is its average speed (in meters/sec)?

Ans
1. 45
2. 50
3. 55
4. 40

Question ID : **26433075935**
Status : **Answered**
Chosen Option : **1**

Q.5 In a company, the total customer calls on Monday, Wednesday and Friday are 15,500 and the total calls on Tuesday and Thursday are 12,500. The average calls on Saturday and Sunday are 7,000. What are the average calls per day in a week?

Ans
1. 6500
2. 7500
3. 7000
4. 6000

Question ID : **264330126095**
Status : **Answered**
Chosen Option : **4**

Q.6 In a street there are 20 dogs and cats.If the ratio between dogs and cats is 3:2, then the number of cats is _____.

Ans
1. 16
2. 10
3. 8
4. 22

Question ID : **264330142681**
Status : **Answered**
Chosen Option : **3**

Q.7 X,Y and Z can do a piece of work in 4 days, 5 days and 7 days, respectively. They get ₹415 for completing the work. If X,Y and Z have worked together to complete the work, what is X's share?

Ans
1. ₹275
2. ₹175
3. ₹200
4. ₹225

Question ID : **264330142541**
Status : **Answered**
Chosen Option : **2**

Q.8 The average of 48, 39 and y is 40. Find the value of y.

Ans
1. 33
2. 32
3. 35
4. 31

Question ID : **264330103236**
Status : **Answered**
Chosen Option : **1**

Q.9 The annual incomes of Anand and Bharath are in the ratio 3 : 5 and their annual expenses are in the ratio 1 : 3. If each of them saves ₹10,000 at the end of the year, then the annual income of Bharath is:

Ans
1. ₹25,000
2. ₹12,000
3. ₹15,000
4. ₹30,000

Question ID : **264330142258**
Status : **Answered**
Chosen Option : **1**

Q.10 Mukesh sells almonds at the cost price but uses a false weight and thus gains a 23% profit. How many grams of almonds is he giving for 3.075 kg?

Ans
1. 2500
2. 2700
3. 2400
4. 2600

Question ID : **26433091990**
Status : **Answered**
Chosen Option : **1**

Q.11 A dishonest shopkeeper professes to sell grains at cost price, but he uses a weight of 935 g for 1 kg weight. Find his gain percentage.

Ans
✗ 1. 5.96%
✗ 2. 6.59%
✓ 3. 6.95%
✗ 4. 6.5%

Question ID : **26433090323**
Status : **Answered**
Chosen Option : **4**

Q.12 In an election between two candidates, one candidate got 60% of the valid votes. If the total number of votes polled were 8850, and 10% of the votes were invalid, then find the number of valid votes that the other candidate got.

Ans
✗ 1. 3816
✓ 2. 3186
✗ 3. 3681
✗ 4. 3618

Question ID : **26433081555**
Status : **Answered**
Chosen Option : **2**

Q.13 A person completes 80 km of a journey at 10 km/h and the remaining 70 km in 7 hours. His average speed for the whole journey is:

Ans
✗ 1. 10.5 km/h
✗ 2. 9 km/h
✓ 3. 10 km/h
✗ 4. 9.5 km/h

Question ID : **264330142261**
Status : **Answered**
Chosen Option : **3**

Q.14 By working 12 hours a day, 90 people can complete a work in 16 days. How much work will be left after 24 days if 70 people work for 8 hours per day?

Ans
✗ 1. $\frac{3}{8}$
✓ 2. $\frac{2}{9}$
✗ 3. $\frac{7}{9}$
✗ 4. $\frac{5}{8}$

Question ID : **26433073115**
Status : **Answered**
Chosen Option : **2**

Q.15 To buy a car, Sahil borrowed some amount at 10% simple interest rate. He has paid some loan amount but ₹1,81,500 is due which he has to pay in 3 years. What will be the annual installment (in ₹)?

Ans
✗ 1. 65,000
✗ 2. 47,000
✓ 3. 55,000
✗ 4. 54,500

Question ID : **264330103335**
Status : **Answered**
Chosen Option : **3**

Q.16 A book is sold at a discount of 32% and an additional discount of 25% is allowed on cash payment. If Ramesh purchased the book by paying Rs.2,550 in cash, find the marked price of the book.

Ans
✓ 1. Rs.5,000
✗ 2. Rs.5,050
✗ 3. Rs.4,950
✗ 4. Rs.5,560

Question ID : **26433064981**
Status : **Answered**
Chosen Option : **1**

Q.17 In 5 years, the simple interest on an amount of ₹X is $\frac{2}{5}^{th}$ of the principal. The rate of interest per annum is:

Ans
✓ 1. 8%
✗ 2. 10%
✗ 3. 5%
✗ 4. 12%

Question ID : **264330142675**
Status : **Answered**
Chosen Option : **1**

Q.18 In an examination, the ratio of practical to theory marks is 3:7. If 80% of the marks are scored in the practical and 60% of marks are scored in the theory, what is the ratio of marks scored in the theory and the practical?

Ans
✗ 1. 6 : 7
✗ 2. 5 : 7
✓ 3. 7 : 4
✗ 4. 3 : 7

Question ID : **26433085453**
Status : **Answered**
Chosen Option : **3**

Q.19 What annual instalment will discharge a debt of Rs.35,455 due in three years at 12% simple interest per annum (Installments will be paid at the end of the years)(Round off to nearest Rupee)?

Ans
✔ 1. Rs.10,552
✘ 2. Rs.14,652
✘ 3. Rs.11,804
✘ 4. Rs.12,548

Question ID : **26433075411**
Status : **Not Answered**
Chosen Option : **--**

Q.20 The perimeter of an isosceles right-angled triangle having an area of 200 cm^2 is:

Ans
✔ 1. 68.3 cm
✘ 2. 78.2 cm
✘ 3. 70.6 cm
✘ 4. 58.6 cm

Question ID : **26433082729**
Status : **Answered**
Chosen Option : **1**

Q.21 The height of Ankit was 160 cm last year. In a year, his height increased by 8%. What is his height now?

Ans
✘ 1. 173 cm
✘ 2. 172.2 cm
✔ 3. 172.8 cm
✘ 4. 173.2 cm

Question ID : **26433063299**
Status : **Answered**
Chosen Option : **3**

Q.22 A solid sphere has a surface area of 616 cm^2. This sphere is now cut into two hemispheres. What is the total surface area of one of the hemispheres?

Ans
✘ 1. 440 cm^2
✔ 2. 462 cm^2
✘ 3. 452 cm^2
✘ 4. 390 cm^2

Question ID : **264330142762**
Status : **Not Answered**
Chosen Option : **--**

Q.23 If a shopkeeper sold one-third of his goods at a loss of 20%, then at what gain % should the remainder be sold to gain 25% on the whole transaction?

Ans
✘ 1. 32.5 Percent
✔ 2. 47.5 Percent
✘ 3. 20 Percent
✘ 4. 5 Percent

Question ID : **26433081564**
Status : **Answered**
Chosen Option : **2**

Q.24 **In an election between two candidates, 84 votes were declared as invalid. The winning candidate secures 62% of the valid votes and wins by 96 votes. The number of votes polled is:**

Ans
✗ 1. 424
✗ 2. 543
✗ 3. 641
✓ 4. 484

Question ID : **26433080009**
Status : **Answered**
Chosen Option : **4**

Q.25 **After giving two successive discounts of 30% and 40% on the marked price, an article is sold for Rs.420. Find the marked price of the article.**

Ans
✗ 1. ₹900
✗ 2. ₹800
✓ 3. ₹1,000
✗ 4. ₹1,100

Question ID : **264330132900**
Status : **Answered**
Chosen Option : **3**

Section : **English Language**

Q.1 **Select the idiom that gives the most appropriate meaning of the underlined phrase in the following sentence.**
Chanda always annoys everyone by <u>praising herself</u> all the time.

Ans
✗ 1. Crying over the spilt milk
✗ 2. Catching one's eyes
✓ 3. Blowing her own trumpet
✗ 4. Facing the music

Question ID : **26433086440**
Status : **Answered**
Chosen Option : **1**

Q.2 **Select the most appropriate ANTONYM of the given word.**

Despair

Ans
✗ 1. Distant
✗ 2. Sorrow
✓ 3. Optimism
✗ 4. Distinct

Question ID : **264330135890**
Status : **Answered**
Chosen Option : **3**

Q.3 **Select the option that expresses the given sentence in indirect speech.**
He said, "I will see you now".

Ans
✗ 1. He said he will see you now.
✗ 2. He said he will see me now.
✓ 3. He said he would see me then.
✗ 4. He said I will see you now.

Question ID : **264330133305**
Status : **Answered**
Chosen Option : **3**

Q.4 **Select the most appropriate option to fill in the blank.**
Tropical forests have _____ greenery.

Ans
✗ 1. exciting
✓ 2. lush
✗ 3. thorny
✗ 4. withered

Question ID : **26433060378**
Status : **Not Answered**
Chosen Option : **--**

Q.5 **From among the words given in bold, select the INCORRECTLY spelt word in the following sentence.**
Women's vulnarability due to the denial of ownership of productive resources has been focused on in the analysis of how progressive laws shaped gender relations.

Ans
✗ 1. analysis
✓ 2. vulnarability
✗ 3. progressive
✗ 4. focused

Question ID : **264330143252**
Status : **Answered**
Chosen Option : **2**

Q.6 **Select the most appropriate ANTONYM to replace the italicised word.**

"Can I *borrow* your cell?" She asked.

Ans
✗ 1. bite
✗ 2. rent
✗ 3. hire
✓ 4. lend

Question ID : **26433059651**
Status : **Answered**
Chosen Option : **2**

Q.7 **Select the most appropriate meaning of the given idiom.**

Get out of hand

Ans
✗ 1. Keep control of hand
✓ 2. Go out of control
✗ 3. Hands should be crossed
✗ 4. Fall from hand

Question ID : **26433060411**
Status : **Answered**
Chosen Option : **2**

Q.8 **Select the option that expresses the given sentence in active voice.**
The sweater is knitted by Suman.

Ans
✓ 1. Suman knits the sweater.
✗ 2. Suman be knitted the sweater.
✗ 3. Suman have knitting the sweater.
✗ 4. Suman been knit the sweater.

Question ID : **264330132872**
Status : **Answered**
Chosen Option : **1**

Q.9 **Choose the option that rectifies the grammatical and spelling errors in the given sentence.**

The secret to tightrope walking is to graps the rope between the twos and distribute one's weight evenly on the soles of one's feet.

Ans
✓ 1. to grasp the rope between the toes
✗ 2. evenly on the soul of one's feet
✗ 3. and distribute ones weight
✗ 4. The secrte of tightrope walk is

Question ID : **26433088850**
Status : **Answered**
Chosen Option : **1**

Q.10 **Select the most appropriate option to fill in the blank.**

Time management is essential for a _____ life and career.

Ans
✗ 1. failed
✓ 2. successful
✗ 3. scrupulous
✗ 4. mere

Question ID : **26433060790**
Status : **Answered**
Chosen Option : **2**

Q.11 Select the most appropriate option to fill in the blank.

All desire wealth and some will _____ it.

Ans
1. remove
2. acquire
3. aspire
4. collude

Question ID : **26433059687**
Status : **Answered**
Chosen Option : **2**

Q.12 Select the most appropriate meaning of the given idiom.

Throw caution to the wind

Ans
1. To be indecisive or unsure about a decision
2. To take a big risk or be reckless
3. To be overly cautious or hesitant
4. To be too strict or rigid in following rules

Question ID : **264330133361**
Status : **Answered**
Chosen Option : **1**

Q.13 Select the option that can be used as a one-word substitute for the given group of words.

Jokes and funny remarks amongst friends.

Ans
1. Banter
2. Discussion
3. Meet
4. Saunter

Question ID : **26433060094**
Status : **Not Answered**
Chosen Option : **--**

Q.14 Select the most appropriate meaning of the given idiom.

Through the grapevine

Ans
1. Through difficulties
2. Via gossip
3. Extremely ill
4. Succeeded brilliantly

Question ID : **264330134217**
Status : **Answered**
Chosen Option : **4**

Q.15 Choose the option that rectifies the incorrectly spelt underlined word.

The Swiss entrepreneure has pulled the plug on any further investment in the firm.

Ans
1. antepreneure
2. entreperneur
3. entreprenur
4. entrepreneur ✔

Question ID : **26433088847**
Status : **Answered**
Chosen Option : **4**

Comprehension:

In the following passage, some words have been deleted. Read the passage carefully and select the most appropriate option to fill in each blank.

Children are the future of any country and a country that does not take care of this (1)_____ resource suffers later. A successful nation is that which makes its youth strong enough to lift this (2)_____ responsibility on their shoulders. (3)_____ , this is not the case in our country. Education, which is a necessity, is still a (4)_____ here. Poor people (5) _____ to send their children to school.

SubQuestion No : 16

Q.16 Select the most appropriate option to fill in blank number 1.

Ans
1. valued
2. extravagant
3. valuable ✔
4. worthless

Question ID : **26433073412**
Status : **Answered**
Chosen Option : **3**

Comprehension:

In the following passage, some words have been deleted. Read the passage carefully and select the most appropriate option to fill in each blank.

Children are the future of any country and a country that does not take care of this (1)_____ resource suffers later. A successful nation is that which makes its youth strong enough to lift this (2)_____ responsibility on their shoulders. (3)_____ , this is not the case in our country. Education, which is a necessity, is still a (4)_____ here. Poor people (5) _____ to send their children to school.

SubQuestion No : 17

Q.17 Select the most appropriate option to fill in blank number 2.

Ans
1. impotent
2. mighty ✔
3. bulky
4. frail

Question ID : **26433073413**
Status : **Answered**
Chosen Option : **1**

Comprehension:

In the following passage, some words have been deleted. Read the passage carefully and select the most appropriate option to fill in each blank.

Children are the future of any country and a country that does not take care of this (1)_____ resource suffers later. A successful nation is that which makes its youth strong enough to lift this (2)_____ responsibility on their shoulders. (3)_____ , this is not the case in our country. Education, which is a necessity, is still a (4)_____ here. Poor people (5) _____ to send their children to school.

SubQuestion No : 18

Q.18 Select the most appropriate option to fill in blank number 3.

Ans

✗ 1. Certainly

✗ 2. Necessarily

✓ 3. Unfortunately

✗ 4. Partially

Question ID : **26433073414**
Status : **Answered**
Chosen Option : **3**

Comprehension:

In the following passage, some words have been deleted. Read the passage carefully and select the most appropriate option to fill in each blank.

Children are the future of any country and a country that does not take care of this (1)_____ resource suffers later. A successful nation is that which makes its youth strong enough to lift this (2)_____ responsibility on their shoulders. (3)_____ , this is not the case in our country. Education, which is a necessity, is still a (4)_____ here. Poor people (5) _____ to send their children to school.

SubQuestion No : 19

Q.19 Select the most appropriate option to fill in blank number 4.

Ans

✗ 1. theory

✗ 2. delight

✓ 3. luxury

✗ 4. study

Question ID : **26433073415**
Status : **Answered**
Chosen Option : **3**

Comprehension:

In the following passage, some words have been deleted. Read the passage carefully and select the most appropriate option to fill in each blank.

Children are the future of any country and a country that does not take care of this (1)_____ resource suffers later. A successful nation is that which makes its youth strong enough to lift this (2)_____ responsibility on their shoulders. (3)_____ , this is not the case in our country. Education, which is a necessity, is still a (4)_____ here. Poor people (5) _____ to send their children to school.

SubQuestion No : 20

Q.20 Select the most appropriate option to fill in blank number 5.

Ans

✗ 1. explicate

✗ 2. agitate

✗ 3. fluctuate

✓ 4. hesitate

Question ID : **26433073416**
Status : **Answered**
Chosen Option : **2**

Comprehension:

Read the given passage and answer the questions that follows.
Sparrows are little birds that can be found all throughout the world. Sparrows come in a wide variety of varieties. The length of a sparrow ranges from four to six inches. Their wonderful melody is well-liked and appreciated by a large number of people. On the ground, grass, low trees and bushes are all good sites for sparrows to make their homes. They nest in the cracks and crevices of buildings in urban areas. Nests are rarely constructed at great heights. Nests are constructed from twigs, grasses and other plant fibres. Their nests are usually modest, but well-built.
Four to six eggs are laid by female sparrows at a time. Reddish brown blotches appear on the eggs' white shells. Between eleven and fourteen days, they'll hatch. The young are taken care of by both, male and female parents. After hatching, the young are fed insects. Using their big feet, sparrows scrape seeds. Seeds are the primary food source for adult sparrows. Birds like sparrows can be found nearly anywhere there are people. These lovely birds are beloved by a large number of people all around the world.

SubQuestion No : 21

Q.21 Identify the central theme of the passage.

Ans
✔ 1. Description of lifestyle of sparrows
✘ 2. Description of sparrows' nest
✘ 3. Different shortcomings of sparrows
✘ 4. Availability of sparrows

Question ID : **264330102441**
Status : **Answered**
Chosen Option : **1**

Comprehension:

Read the given passage and answer the questions that follows.
Sparrows are little birds that can be found all throughout the world. Sparrows come in a wide variety of varieties. The length of a sparrow ranges from four to six inches. Their wonderful melody is well-liked and appreciated by a large number of people. On the ground, grass, low trees and bushes are all good sites for sparrows to make their homes. They nest in the cracks and crevices of buildings in urban areas. Nests are rarely constructed at great heights. Nests are constructed from twigs, grasses and other plant fibres. Their nests are usually modest, but well-built.
Four to six eggs are laid by female sparrows at a time. Reddish brown blotches appear on the eggs' white shells. Between eleven and fourteen days, they'll hatch. The young are taken care of by both, male and female parents. After hatching, the young are fed insects. Using their big feet, sparrows scrape seeds. Seeds are the primary food source for adult sparrows. Birds like sparrows can be found nearly anywhere there are people. These lovely birds are beloved by a large number of people all around the world.

SubQuestion No : 22

Q.22 How many eggs are laid by female sparrows at a time?

Ans
✔ 1. Four to six
✘ 2. Two to four
✘ 3. Six to eight
✘ 4. Eight to ten

Question ID : **264330102442**
Status : **Answered**
Chosen Option : **1**

Comprehension:

Read the given passage and answer the questions that follows.
Sparrows are little birds that can be found all throughout the world. Sparrows come in a wide variety of varieties. The length of a sparrow ranges from four to six inches. Their wonderful melody is well-liked and appreciated by a large number of people. On the ground, grass, low trees and bushes are all good sites for sparrows to make their homes. They nest in the cracks and crevices of buildings in urban areas. Nests are rarely constructed at great heights. Nests are constructed from twigs, grasses and other plant fibres. Their nests are usually modest, but well-built.
Four to six eggs are laid by female sparrows at a time. Reddish brown blotches appear on the eggs' white shells. Between eleven and fourteen days, they'll hatch. The young are taken care of by both, male and female parents. After hatching, the young are fed insects. Using their big feet, sparrows scrape seeds. Seeds are the primary food source for adult sparrows. Birds like sparrows can be found nearly anywhere there are people. These lovely birds are beloved by a large number of people all around the world.

SubQuestion No : 23

Q.23 Select the most appropriate ANTONYM of the given word.
Melody

Ans
✗ 1. Musicality
✗ 2. Symphony
✓ 3. Disharmony
✗ 4. Ballad

Question ID : **264330102444**
Status : **Answered**
Chosen Option : **3**

Comprehension:

Read the given passage and answer the questions that follows.
Sparrows are little birds that can be found all throughout the world. Sparrows come in a wide variety of varieties. The length of a sparrow ranges from four to six inches. Their wonderful melody is well-liked and appreciated by a large number of people. On the ground, grass, low trees and bushes are all good sites for sparrows to make their homes. They nest in the cracks and crevices of buildings in urban areas. Nests are rarely constructed at great heights. Nests are constructed from twigs, grasses and other plant fibres. Their nests are usually modest, but well-built.
Four to six eggs are laid by female sparrows at a time. Reddish brown blotches appear on the eggs' white shells. Between eleven and fourteen days, they'll hatch. The young are taken care of by both, male and female parents. After hatching, the young are fed insects. Using their big feet, sparrows scrape seeds. Seeds are the primary food source for adult sparrows. Birds like sparrows can be found nearly anywhere there are people. These lovely birds are beloved by a large number of people all around the world.

SubQuestion No : 24

Q.24 Identify a suitable title for the passage.

Ans
✗ 1. Song of Sparrows
✗ 2. How Sparrows Build Nests
✗ 3. What Do The Sparrows Eat?
✓ 4. The Lives Of Sparrows

Question ID : **264330102440**
Status : **Answered**
Chosen Option : **4**

Comprehension:

Read the given passage and answer the questions that follows.
Sparrows are little birds that can be found all throughout the world. Sparrows come in a wide variety of varieties. The length of a sparrow ranges from four to six inches. Their wonderful melody is well-liked and appreciated by a large number of people. On the ground, grass, low trees and bushes are all good sites for sparrows to make their homes. They nest in the cracks and crevices of buildings in urban areas. Nests are rarely constructed at great heights. Nests are constructed from twigs, grasses and other plant fibres. Their nests are usually modest, but well-built.
Four to six eggs are laid by female sparrows at a time. Reddish brown blotches appear on the eggs' white shells. Between eleven and fourteen days, they'll hatch. The young are taken care of by both, male and female parents. After hatching, the young are fed insects. Using their big feet, sparrows scrape seeds. Seeds are the primary food source for adult sparrows. Birds like sparrows can be found nearly anywhere there are people. These lovely birds are beloved by a large number of people all around the world.

SubQuestion No : 25

Q.25 Identify the tone of the passage.

Ans

✗ 1. Analytical

✓ 2. Descriptive

✗ 3. Satiric

✗ 4. Humorous

Question ID : **264330102443**
Status : **Answered**
Chosen Option : **1**

Phase-XI/2023/Selection Posts and Selection Posts/Ladakh/2023

Roll Number	Selection Post
Candidate Name	Selection Post
Venue Name	iON Digital Zone iDZ Tirunelveli
Exam Date	28/06/2023
Exam Time	11:45 AM - 12:45 PM
Subject	Selection Post Higher Secondary Level

Section : **General Intelligence**

Q.1 Select the option that is related to the third word in the same way as the second word is related to the first word. (The words must be considered as meaningful English words and must NOT be related to each other based on the number of letters/number of consonants/vowels in the word)
Uproar : Peace :: Gloom : ?

Ans
✔ 1. Delight
✘ 2. Obscurity
✘ 3. Shade
✘ 4. Murk

Question ID : **264330142462**
Status : **Answered**
Chosen Option : **1**

Q.2

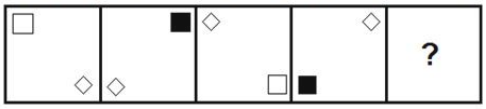

Select the figure from among the given options that can replace the question mark (?) in the following series.

Ans
✘ 1. 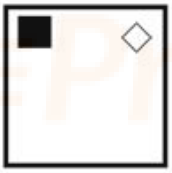
✘ 2. 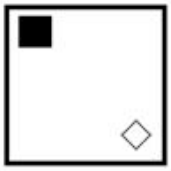
✘ 3. 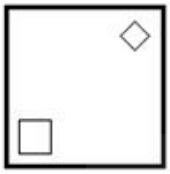
✔ 4. 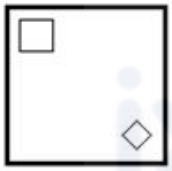

Question ID : **26433055941**
Status : **Answered**
Chosen Option : **4**

Q.3 Read the given statements and conclusions carefully. Assuming that the information given in the statements is true, even if it appears to be at variance with commonly known facts, decide which of the given conclusions logically follow(s) from the statements.

Statements:

All dinosaurs are extinct.
No tigers are extinct.
Some tigers are omnivores.

Conclusions:

I. Some omnivores are dinosaurs.
II. No tigers are dinosaurs.
III. Some tigers are dinosaurs.

Ans
✗ 1. Only conclusions II and III follow
✓ 2. Only conclusion II follows
✗ 3. Only conclusions I and III follow
✗ 4. Only conclusions I and II follow

Question ID : **264330142510**
Status : **Answered**
Chosen Option : **2**

Q.4 Select the correct combination of mathematical signs to sequentially replace the * signs and balance the given equation.

11 * 4 * 12 * 14 * 7 * 530

Ans
✓ 1. ×, ×, +, ÷, =
✗ 2. ×, −, +, ÷, =
✗ 3. −, ×, +, ÷, =
✗ 4. +, ×, +, ÷, =

Question ID : **26433097195**
Status : **Answered**
Chosen Option : **1**

Q.5 If,
'B % D' means 'B is the sister of D',
'B & D' means 'B is the father of D',
'B × D' means 'B is the husband of D',
'B # D' means 'B is the brother of D',
'B $ D' means 'B is the wife of D',
'B @ D' means 'B is the mother-in-law of D',
then how is A related to K in the following expression?
A × B @ C $ D # E & K

Ans
✗ 1. Paternal uncle
✗ 2. Sibling
✓ 3. Grandfather
✗ 4. Brother

Question ID : **264330142505**
Status : **Answered**
Chosen Option : **3**

Q.6 Select the option that represents the correct order of the given words as they would appear in an English dictionary.
1. Goodness
2. Gooseberry
3. Goodbye
4. Goodwill
5. Goodies

Ans
✗ 1. 4, 1, 5, 2, 3
✗ 2. 2, 4, 5, 1, 3
✓ 3. 3, 5, 1, 4, 2
✗ 4. 1, 2, 3, 4, 5

Question ID : **26433057884**
Status : **Answered**
Chosen Option : **3**

Q.7 'A + B' means 'A is the brother of B'
'A – B' means 'A is the mother of B'
'A × B' means 'A is the husband of B'
'A ÷ B' means 'A is the sister of B'
'A @ B' means 'A is the son of B'
If P – Q + R @ S + T, then how is P related to T?

Ans
✗ 1. Husband's brother
✗ 2. Husband
✗ 3. Son
✓ 4. Brother's wife

Question ID : **264330122204**
Status : **Answered**
Chosen Option : **4**

Q.8 Select the correct option that indicates the correct arrangement of the following human body parts from top to bottom.
1. Waist
2. Neck
3. Legs
4. Chest
5. Eyes

Ans
✗ 1. 2, 1, 4, 5, 3
✗ 2. 2, 5, 1, 4, 3
✗ 3. 5, 4, 2, 1, 3
✓ 4. 5, 2, 4, 1, 3

Question ID : **264330129473**
Status : **Answered**
Chosen Option : **4**

Q.9 Select the combination of letters that when sequentially placed from left to right in the blanks of the given series will complete the letter series.
A _ E _ I A C _ G _ _ _ E G I A C E _ _

Ans
✗ 1. C E G I A C I G
✗ 2. C G I E A C I G
✗ 3. C G E I A I G C
✓ 4. C G E I A C G I

Question ID : **264330142490**
Status : **Answered**
Chosen Option : **4**

Q.10 Select the option that is related to the third term in the same way as the second term is related to the first term and the sixth term is related to the fifth term.
22 : 52 :: 17 : ? :: 42 : 92

Ans
1. 48
2. 44
3. 42
4. 34

Question ID : **264330142400**
Status : **Answered**
Chosen Option : **3**

Q.11 Select the option that represents the letters that, when sequentially placed from left to right in the blanks below, will complete the letter series.
J_K_ON_LKM_N_ L_MO_

Ans
1. LMOJJNK
2. LMOKNKJ
3. LMJOJKN
4. LMJLMJO

Question ID : **26433069626**
Status : **Answered**
Chosen Option : **3**

Q.12 In a certain code language, 'DISHRAG' is coded as '132' and 'ENVELOPE' is coded as '188'. How will 'IMMINENT' be coded in that language?

Ans
1. 139
2. 167
3. 107
4. 194

Question ID : **264330118645**
Status : **Answered**
Chosen Option : **4**

Q.13 In a certain code language, 'VIOLENT' is coded as '104' and 'UPDATED' is coded as '78'. How will 'TOUCHED' be coded in that language?

Ans
1. 65
2. 93
3. 83
4. 26

Question ID : **264330118650**
Status : **Answered**
Chosen Option : **3**

Q.14 **Select the option that is related to the third word in the same way as the second word is related to the first word.**
(The words must be considered as meaningful English words and must NOT be related to each other based on the number of letters/number of consonants/vowels in the word)
Son : Daughter :: Fox : ?

Ans
✗ 1. Witch
✗ 2. Doe
✓ 3. Vixen
✗ 4. Filly

Question ID : **264330142482**
Status : **Answered**
Chosen Option : **3**

Q.15

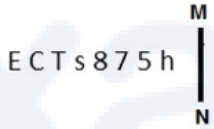

Select the correct mirror image of the given combination when the mirror is placed at MN as shown.

Ans
✗ 1. 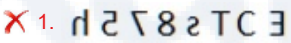
✓ 2. 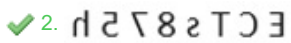
✗ 3. 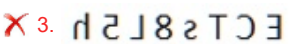
✗ 4. 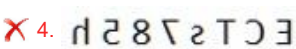

Question ID : **264330142430**
Status : **Answered**
Chosen Option : **2**

Q.16

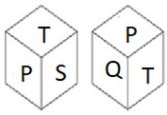

Two different positions of the same dice are shown, the six faces of which are marked as P, Q, R, S, T, U. Select the letter that will be on the face opposite to the one showing 'Q'.

Ans
✗ 1. T
✓ 2. S
✗ 3. R
✗ 4. U

Question ID : **264330142441**
Status : **Answered**
Chosen Option : **2**

Q.17 **In a certain code language, 'PAWS' is written as '59' and 'CLAW' is written as '39'.How will 'TOES' be written in that language?**

Ans
✗ 1. 69
✓ 2. 59
✗ 3. 39
✗ 4. 29

Question ID : **26433068639**
Status : **Answered**
Chosen Option : **2**

Q.18 'M+O' means 'M is the father of O'
'M–O' means 'M is the mother of O'
'M×O' means 'M is the brother of O'
'M÷O' means 'M is the sister of O'

What does 'W+T+S' mean?

Ans
1. W is the father of S
2. W is the sister of S
3. W is the father's father of S
4. W is the brother of S

Question ID : **264330142501**
Status : **Answered**
Chosen Option : **3**

Q.19 Select the combination of letters that when sequentially placed in the blanks of the given series will complete the series.
BA, DC, _ E, H _ , JI, _K

Ans
1. FGL
2. LGF
3. GGL
4. GFL

Question ID : **26433078820**
Status : **Answered**
Chosen Option : **1**

Q.20 Select the correct combination of mathematical signs to sequentially replace the * signs and balance the given equation.

2 * 16 * 11 * 12 * 4 * 355

Ans
1. ×, +, +, ÷, =
2. ×, ×, +, ÷, =
3. −, ×, +, ÷, =
4. ×, −, +, ÷, =

Question ID : **26433097197**
Status : **Answered**
Chosen Option : **2**

Q.21 Three statements are given, followed by three conclusions numbered I, II and III. Assuming the statements to be true, even if they seem to be at variance with commonly known facts, decide which of the conclusions logically follow(s) from the statements.
Statements:
Some pages are words.
All pages are books.
All words are registers.
Conclusions:
I. Some books are registers.
II. Some books are words.
III. All pages are registers.

Ans
1. Only conclusions I and II follow.
2. All conclusions follow.
3. Only conclusions II and III follow.
4. Only conclusions I and III follow.

Question ID : **26433095998**
Status : **Answered**
Chosen Option : **1**

Q.22 Select the option that is related to the fifth letter-cluster in the same way as the second letter-cluster is related to the first letter-cluster and the fourth letter-cluster is related to the third letter-cluster.
GROUNDED : UORGDEDN :: SPECIALS : CEPSSLAI :: BOOKENDS : ?

Ans
1. KOBOSDNE
2. KOOBSDNE
3. KOBODSNE
4. KOOBDSNE

Question ID : **26433056184**
Status : **Answered**
Chosen Option : **2**

Q.23 In a certain code language, 'HAPPY' is written as 'SZKKB' and 'SOUND' is written as 'HLFMW'. How will 'SNORE' be written in that language?

Ans
1. MHLIV
2. HMLEV
3. HMLIV
4. HMLUV

Question ID : **26433068635**
Status : **Answered**
Chosen Option : **3**

Q.24 In a certain code language, 'SUPER' is coded as '61' and 'COLOR' is coded as '77'. How will 'CENTER' be coded in that language?

Ans
1. 88
2. 98
3. 65
4. 103

Question ID : **264330142483**
Status : **Answered**
Chosen Option : **4**

Q.25 Select the option that is related to the fifth term in the same way as the second term is related to the first term and the fourth term is related to the third term.
LOGO : PHPM :: MOCK : LDPN :: DEAR : ?

Ans
1. EFBS
2. SBFE
3. SCFE
4. SBEF

Question ID : **26433067392**
Status : **Answered**
Chosen Option : **2**

Section : **General Awareness**

Q.1 Which of the following food items can be used as natural food preservatives?

Ans
1. Vinegar, ginger, apple and banana
2. Garlic, lemon, sugar and vinegar
3. Garlic, apple, salt and tamarind
4. Ginger, garlic, banana and tamarind

Question ID : **26433054933**
Status : **Not Answered**
Chosen Option : **--**

Q.2 Who among the following won the 2022 JCB Prize for Literature for his book 'The Paradise of Food'?

Ans
1. AS Panneerselvan
2. Amitabha Bagchi
3. Khalid Jawed
4. Ramchandra Guha

Question ID : **264330132596**
Status : **Not Answered**
Chosen Option : **--**

Q.3 Nagarjuni Caves were donated to which of the following sects by Mauryans?

Ans
1. Ajivika
2. Buddhism
3. Lokayat
4. Jainism

Question ID : **264330110200**
Status : **Not Answered**
Chosen Option : **--**

Q.4 Which of the following is NOT a Constitutional Body in India?

Ans
1. Election Commission of India
2. State Human Rights Commission
3. State Public Service Commission
4. Union Public Service Commission of India

Question ID : **264330120509**
Status : **Answered**
Chosen Option : **2**

Q.5 Which Kabaddi player received the defender of the season award of the Pro Kabaddi League Season 8?

Ans
1. Mohit Goyat
2. Mohammadreza Chiyaneh shadloui
3. Naveen Kumar
4. Pradeep Narwal

Question ID : **26433061861**
Status : **Answered**
Chosen Option : **2**

Q.6 Name the hot, dry oppressing winds that blow in between Delhi and Patna.

Ans
✔ 1. Loo
✘ 2. Mango shower
✘ 3. Nor westers
✘ 4. Blossom shower

Question ID : **264330141931**
Status : **Answered**
Chosen Option : **1**

Q.7 Which festival celebrated by Muslims is also known as Barawafat?

Ans
✘ 1. Muharram
✔ 2. Milad-un-Nabi
✘ 3. Id-ul-Zuha
✘ 4. Shab-e-Barat

Question ID : **26433054262**
Status : **Not Answered**
Chosen Option : **--**

Q.8 The noted danseuse Yamini Krishnamurthy opened Yamini School of Dance in _____, in the year 1990.

Ans
✘ 1. Mumbai
✔ 2. Delhi
✘ 3. Chennai
✘ 4. Hyderabad

Question ID : **264330110265**
Status : **Not Answered**
Chosen Option : **--**

Q.9 The name of Bhajan Sopori is associated with which musical instrument?

Ans
✘ 1. Sitar
✘ 2. Surbahar
✔ 3. Santoor
✘ 4. Sarod

Question ID : **264330141607**
Status : **Not Answered**
Chosen Option : **--**

Q.10 Which stone could convert all baser metals like iron into gold?

Ans
✔ 1. Philosopher's stone
✘ 2. Emerald
✘ 3. Jade
✘ 4. Copper stone

Question ID : **26433064766**
Status : **Not Answered**
Chosen Option : **--**

Q.11 Which of the following rulers is credited with the construction of Purana Quila in Delhi?

Ans
✗ 1. Babar and Akbar
✗ 2. Qutub ud din and Illtutmish
✗ 3. ShahJahan and Jahangir
✓ 4. Humayun and Sher Shah

Question ID : **264330130883**
Status : **Answered**
Chosen Option : **4**

Q.12 The capacity of Vishakhapatnam, one of the oil refinery of Hindustan Petroleum Corporation Ltd, is:

Ans
✗ 1. 6.5 million metric tonnes per annum
✗ 2. 9.69 million metric tonnes per annum
✓ 3. 8.3 million metric tonnes per annum
✗ 4. 5.5 million metric tonnes per annum

Question ID : **26433089208**
Status : **Not Answered**
Chosen Option : **--**

Q.13 Who became India's second highest wicket taker in Tests after Anil Kumble by taking his 435th test wicket in March 2022?

Ans
✗ 1. Yuzvendra Chahal
✓ 2. Ravichandran Ashwin
✗ 3. Ishant Sharma
✗ 4. Mohammed Shami

Question ID : **264330122349**
Status : **Answered**
Chosen Option : **2**

Q.14 The Constitution (One Hundred and Twenty Seventh Amendment) Bill, 2021, was introduced in the Lok Sabha by the _____ in August 2021.

Ans
✓ 1. Minister of Social Justice and Empowerment
✗ 2. Minister of Minority Affairs
✗ 3. Minister of Tribal Affairs
✗ 4. Minister of Rural Development

Question ID : **26433090631**
Status : **Not Answered**
Chosen Option : **--**

Q.15 Which of the following correctly define the way the unemployment rate is calculated in India?

Ans
✓ 1. The percentage of persons unemployed among the persons in the labour force
✗ 2. The percentage of persons unemployed among the total population
✗ 3. The percentage of persons in labour force
✗ 4. The percentage of employed persons in the population

Question ID : **264330109518**
Status : **Answered**
Chosen Option : **2**

Q.16 The Election Commission of India was established in _____.

Ans
1. 1953
2. 1952
3. 1950
4. 1951

Question ID : **264330110807**
Status : **Answered**
Chosen Option : **2**

Q.17 The famous tripartite struggle was fought for control over _____ in early medieval period.

Ans
1. Mudgagiri
2. Kannauj
3. Pataliputra
4. Manyakheta

Question ID : **26433085232**
Status : **Answered**
Chosen Option : **2**

Q.18 Vasanta Ritu falls in which months, according to the Gregorian Calendar?

Ans
1. January-February
2. July-August
3. March-April
4. May-June

Question ID : **264330110646**
Status : **Not Answered**
Chosen Option : **--**

Q.19 How many Directive Principles were added or amended in the Indian Constitution by the 42nd Amendment Act of 1976?

Ans
1. Five
2. Three
3. Two
4. Four

Question ID : **264330113403**
Status : **Not Answered**
Chosen Option : **--**

Q.20 When was the Duckworth-Lewis formula used for the first time in international cricket?

Ans
1. 1 January 1998
2. 1 January 1999
3. 1 January 1996
4. 1 January 1997

Question ID : **26433059368**
Status : **Not Answered**
Chosen Option : **--**

Q.21 Who among the following founded the Depressed Classes Association, in 1930?

Ans
1. Swami Sahajanand Saraswati
2. Mahatma Gandhi
3. Dr. BR Ambedkar
4. Jayaprakash Narayan

Question ID : **264330106581**
Status : **Answered**
Chosen Option : **3**

Q.22 Choose from the following the novel written by Salman Rushdie.

Ans
1. In a Free State
2. A Bend in the River
3. An Area of Darkness
4. The Satanic Verses

Question ID : **26433054256**
Status : **Not Answered**
Chosen Option : **--**

Q.23 In which Five-year plan was the following statement quoted?

"The urge to bring economic and social change under present conditions comes from the fact of poverty and inequalities in income, wealth and opportunity".

Ans
1. Second Five-year plan
2. Fourth Five-year plan
3. First Five-year plan
4. Third Five-year plan

Question ID : **264330109877**
Status : **Not Answered**
Chosen Option : **--**

Q.24 Which of the following traditional dances is mainly performed during Navaratri?

Ans
1. Ras leela
2. Nati
3. Dumhal
4. Garba

Question ID : **264330141615**
Status : **Answered**
Chosen Option : **4**

Q.25 What will be the focal length of a convex lens with the power of a +2.5 Diopter?

Ans
1. 20 cm
2. 10 cm
3. 40 cm
4. 5 cm

Question ID : **264330109883**
Status : **Not Answered**
Chosen Option : **--**

Section : **Quantitative Aptitude**

Q.1 **The speed of a boat when travelling downstream is 48 km/h, whereas when travelling upstream it is 32 km/h. What is the speed of the boat in still water?**

Ans

✗ 1. 80 km/h

✗ 2. 30 km/h

✓ 3. 40 km/h

✗ 4. 20 km/h

Question ID : **264330141222**
Status : **Answered**
Chosen Option : **3**

Q.2 **△ABC ≈ △ LMN and their perimeters are 72 cm and 48 cm, respectively. If LM = 8 cm, then what is the length of AB (in cm)?**

Ans

✗ 1. 14

✓ 2. 12

✗ 3. 10

✗ 4. 8

Question ID : **264330126613**
Status : **Answered**
Chosen Option : **2**

Q.3 Maya completes $\frac{7}{10}$ of a work in 15 days and then she completes the remaining work with the help of Suresh in 4 days. In how many days can Maya and Suresh complete the whole work?

Ans

✓ 1. $\frac{40}{3}$

✗ 2. $\frac{38}{3}$

✗ 3. $\frac{35}{3}$

✗ 4. $\frac{32}{3}$

Question ID : **26433096378**
Status : **Answered**
Chosen Option : **1**

Q.4 What is the volume (in cm^3) of a hemisphere having a diameter of 21 cm? (Take $\pi = \frac{22}{7}$)

Ans

✗ 1. 2625.5

✗ 2. 2255.5

✗ 3. 1925.5

✓ 4. 2425.5

Question ID : **264330103346**
Status : **Answered**
Chosen Option : **4**

Q.5 10 men can complete a work in 12 days, and 10 women can complete the same work in 6 days. How many days will it take to complete the work if they work together?

Ans
✔ 1. 4 days
✘ 2. 9 days
✘ 3. 12 days
✘ 4. 6 days

Question ID : **26433091941**
Status : **Answered**
Chosen Option : **1**

Q.6 There was a mock test conducted in a class. The following are the scores of the students who gave all the tests. What is the average score of the subject that has the highest average score for all the students?

Name	English	Hindi	Science	Fine Arts	History
Arjun	115	119	132	140	138
Kapil	118	128	134	135	133
Seema	130	112	111	118	108

Ans
✔ 1. 131
✘ 2. 129.33
✘ 3. 133.33
✘ 4. 126

Question ID : **264330131409**
Status : **Answered**
Chosen Option : **1**

Q.7 For what value of q does the system of equations 38x + qy + 171 = 0 and 46x + 414y + 207 = 0 have infinite number of solutions?

Ans
✘ 1. 380
✘ 2. 345
✔ 3. 342
✘ 4. 350

Question ID : **264330126547**
Status : **Answered**
Chosen Option : **3**

Q.8 Raman buys 18 kg of rice at ₹35 per kg and 30 kg of rice at ₹39 per kg. Find the average price (in ₹) per kg of the total rice.

Ans
✘ 1. 39
✔ 2. 37.5
✘ 3. 38.5
✘ 4. 38

Question ID : **264330102321**
Status : **Answered**
Chosen Option : **2**

Q.9 The following table gives the sales of cars manufactured by a company over the years. Answer the following question based on the data in the table.

Number of different types of cars sold (in thousands)

Year	Types			
	A	B	C	D
2018	70	80	90	85
2019	50	55	70	75
2020	21	43	78	80
2021	22	40	76	85

The average sales of all four years is the minimum for which type of car?

Ans
✗ 1. D
✗ 2. C
✓ 3. A
✗ 4. B

Question ID : **264330130411**
Status : **Answered**
Chosen Option : **3**

Q.10 Find the fourth proportion of the following numbers.

$\frac{1}{3}$ of 6, $\frac{4}{5}$ of 15, $\frac{3}{7}$ of 21.

Ans
✗ 1. 50
✓ 2. 54
✗ 3. 56
✗ 4. 52

Question ID : **26433093249**
Status : **Answered**
Chosen Option : **2**

Q.11 A trader offers to sell a commodity under any of the two schemes mentioned below:
Scheme 1: The trader offers two successive discounts of 20% and 12.5% on the sale of each unit.
Scheme 2: The trader offers the buyer an option to 'pay for y units, get z units free'.
The buyer realizes that if he needs to buy (y + z) units, it does not matter to him which of the two schemes he opts for.
Which of the following options gives a correct ordered pair of (y, z)?

Ans
✗ 1. (3, 7)
✗ 2. (7, 10)
✗ 3. (10, 7)
✓ 4. (7, 3)

Question ID : **264330103266**
Status : **Answered**
Chosen Option : **1**

Q.12 If tan 15θ = cot 15 θ (0° < θ < 10°) , then the value of θ is:

Ans
✓ 1. 3°
✗ 2. 1°
✗ 3. 9°
✗ 4. 6°

Question ID : **264330141583**
Status : **Answered**
Chosen Option : **1**

Q.13 If x = 14, y = 15 and z = 17, then the value of $x^3 + y^3 + z^3 - 3xyz$ is:

Ans
1. 333
2. 322
3. 312
4. 222

Question ID : **264330141412**
Status : **Answered**
Chosen Option : **2**

Q.14 A policeman follows a thief, who is 1 km ahead of him. The thief and the policeman run at speeds of 8 km/h and 10.5 km/h, respectively. What distance (in km) is run by the thief before he is nabbed by the policeman?

Ans
1. 4.4
2. 3.2
3. 3.6
4. 2.5

Question ID : **26433063238**
Status : **Answered**
Chosen Option : **2**

Q.15 Find the least value of '@' to make the number 7@5471 perfectly divisible by 9.

Ans
1. 6
2. 1
3. 3
4. 4

Question ID : **264330129982**
Status : **Answered**
Chosen Option : **3**

Q.16 What is the simple interest on ₹8,000 at the yearly rate of interest of 5% for $3\frac{1}{2}$ years?

Ans
1. Rs.1,250
2. Rs.1,400
3. Rs.1,200
4. Rs.1,350

Question ID : **26433073088**
Status : **Answered**
Chosen Option : **2**

Q.17 Two-thirds of a certain distance was covered at the speed of 15 km/h, one-fifth at the speed of 25 km/h and the rest at the speed of 50 km/h. Find the average speed (in km/h) for the whole journey (rounded off to two decimal places).

Ans
1. 22.65
2. 25.25
3. 18.15
4. 20.25

Question ID : **264330126505**
Status : **Answered**
Chosen Option : **3**

Q.18 What is the least value of * so that the number 457643*4 is divisible by 18?

Ans
1. 9
2. 3
3. 4
4. 5

Question ID : **26433092167**
Status : **Answered**
Chosen Option : **2**

Q.19 The marked price of a commodity was given as ₹y per kg. After two successive discounts of 8% and 12.5%, respectively, the retailer purchased it for ₹3,059 per kg. What was the value of y?

Ans
1. 3840
2. 3800
3. 3900
4. 3750

Question ID : **264330103265**
Status : **Answered**
Chosen Option : **2**

Q.20 A shopkeeper keeps the marked price of his goods 50% more than the cost price. If he gives successive discounts of 5%, 10% and 20% on marked price, then what is his profit percentage?

Ans
1. $2\frac{3}{5}\%$
2. $1\frac{3}{5}\%$
3. $1\frac{2}{5}\%$
4. $2\frac{1}{5}\%$

Question ID : **264330126184**
Status : **Answered**
Chosen Option : **1**

Q.21 A dealer sells rice at a profit of 15% and uses a weight that is 15% less than the actual weight. Find his percentage gain.

Ans
1. 26%
2. 53.3%
3. 35.3%
4. 37.5%

Question ID : **26433092143**
Status : **Answered**
Chosen Option : **3**

Q.22 In a triangle PQR, if QR = 3 cm, PR = 5 cm and $\sin P = \frac{3}{5}$, then ∠Q equals:

Ans

✗ 1. $\frac{\pi}{3}$

✓ 2. $\frac{\pi}{2}$

✗ 3. $\frac{\pi}{4}$

✗ 4. $\frac{\pi}{6}$

Question ID : **26433058419**
Status : **Answered**
Chosen Option : **2**

Q.23

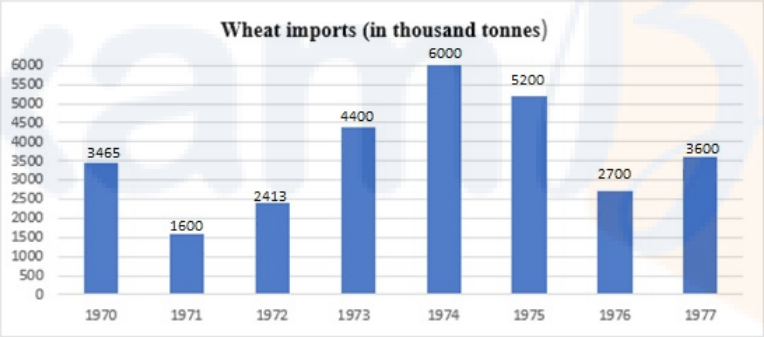

Study the graph carefully.

In which year did the imports register highest increase over its preceding years?

Ans

✓ 1. 1973

✗ 2. 1972

✗ 3. 1974

✗ 4. 1975

Question ID : **26433096367**
Status : **Answered**
Chosen Option : **1**

Q.24 On reducing the entry fee by 25% in a museum, the number of people coming to the museum increased by 50%, Find the percentage increase or decrease in the collection of the entry fee.

Ans

✗ 1. 10% decrease

✗ 2. 12.5% decrease

✗ 3. 10% increase

✓ 4. 12.5% increase

Question ID : **26433081552**
Status : **Answered**
Chosen Option : **4**

Q.25 If x : y = 2 : 1, find the value of (2x + 3y) : (4x + 7y).

Ans
1. 3 : 5
2. 7 : 5
3. 7 : 15
4. 3 : 15

Question ID : **264330141380**
Status : **Answered**
Chosen Option : **3**

Section : **English Language**

Q.1 Select the most appropriate ANTONYM of the underlined word.

Her collection consists of rare stamps.

Ans
1. Disposed
2. Essential
3. Unique
4. Common

Question ID : **26433073444**
Status : **Answered**
Chosen Option : **4**

Q.2 Select the option that can be used as a one-word substitute for the given group of words.

A building containing interesting, rare, and old objects

Ans
1. Auditorium
2. Museum
3. Stockroom
4. Mansion

Question ID : **26433073905**
Status : **Answered**
Chosen Option : **2**

Q.3 Sentences of a paragraph are given below in jumbled order. Arrange the sentences in the correct order to form a meaningful and coherent paragraph.

A.I was taking a stroll along the beach, when I came across a heap of plastic waste.
B.Realising the importance of removing the waste, I joined them
C.Some children came to clean the beach, seeing the dumped waste.
D.The adjacent industry had dumped the waste, which was floating, into the water, therefore polluting the sea water.

Ans
1. DCAB
2. BADC
3. ADBC
4. ADCB

Question ID : **26433072377**
Status : **Answered**
Chosen Option : **4**

Q.4 **Select the most appropriate ANTONYM of the given word.**
Humble

Ans
✔ 1. Pompous
✘ 2. Brilliant
✘ 3. Meek
✘ 4. Compliant

Question ID : **264330135892**
Status : **Answered**
Chosen Option : **1**

Q.5 **Select the INCORRECTLY spelt word.**

Ans
✘ 1. Unconscious
✘ 2. Unnatural
✔ 3. Vaccant
✘ 4. Vengeance

Question ID : **26433088408**
Status : **Answered**
Chosen Option : **3**

Q.6 **Select the most appropriate meaning of the given idiom.**

Pull yourself together

Ans
✘ 1. Fight violently
✘ 2. Work overtime
✘ 3. Help the needy
✔ 4. Calm down

Question ID : **26433089347**
Status : **Answered**
Chosen Option : **4**

Q.7 **Select the INCORRECTLY spelt word.**

Ans
✘ 1. Inflammatory
✘ 2. Whether
✘ 3. Zodiac
✔ 4. Communiqe

Question ID : **26433088407**
Status : **Answered**
Chosen Option : **4**

Q.8 **Select the most appropriate option that can substitute the underlined segment in the given sentence.**

The old man now cherishes only <u>broken</u> memories.

Ans
✘ 1. unified
✘ 2. compact
✘ 3. rectified
✔ 4. fragmented

Question ID : **26433089345**
Status : **Answered**
Chosen Option : **4**

Q.9 Select the most appropriate option that can substitute the underlined segment in the given sentence.

The policemen thoroughly examined the room where the theft had happened.

Ans
1. restricted
2. scrambled
3. groped
4. inspected

Question ID : **26433089346**
Status : **Answered**
Chosen Option : **4**

Q.10 Select the option that expresses the given sentence in indirect speech.
She asked, "Where do you live?"

Ans
1. She asked me where I had lived.
2. She told me where I lived.
3. She asked me where I had been living.
4. She asked me where I lived.

Question ID : **264330133426**
Status : **Answered**
Chosen Option : **4**

Q.11 Select the most appropriate option that can substitute the words in the brackets in the given sentence.

Ten years have passed since my father (is dead).

Ans
1. had died
2. died
3. was dead
4. had been dead

Question ID : **26433061028**
Status : **Answered**
Chosen Option : **3**

Q.12 Select the most appropriate option to fill in the blank.

One is sure _____ what one sees.

Ans
1. about
2. with
3. around
4. without

Question ID : **26433093481**
Status : **Answered**
Chosen Option : **2**

Q.13 The following sentence has been split into four segments. Identify the segment that contains a grammatical error.
He is as concerned as me / regarding / the renewed / examination schedule.

Ans
✗ 1. the renewed
✗ 2. examination schedule
✗ 3. regarding
✓ 4. He is as concerned as me

Question ID : **264330142377**
Status : **Answered**
Chosen Option : **4**

Q.14 Select the option that expresses the given sentence in active voice.

Ice-cream is liked by her.

Ans
✓ 1. She likes ice-cream.
✗ 2. She like to eat ice-cream.
✗ 3. She like ice-cream.
✗ 4. She loves ice-cream.

Question ID : **26433088475**
Status : **Answered**
Chosen Option : **1**

Q.15 Select the option that expresses the given sentence in reported speech.
I said, "They never help anybody".

Ans
✗ 1. I said nobody helped them.
✗ 2. I said they never help anybody.
✓ 3. I said that they never helped anybody.
✗ 4. I said them never helped anybody.

Question ID : **264330120581**
Status : **Answered**
Chosen Option : **3**

Comprehension:

In the following passage, some words have been deleted. Read the passage carefully and select the most appropriate option to fill in each blank.
A healthy diet is (1) _____ in fibre, whole grains, fresh fruits and vegetables, "good" or unsaturated fats, and omega-3 fatty acids. These dietary components turn down inflammation, which can (2)_____ tissue, joints, artery walls and organs. Going easy on processed foods is another (3)_____ of healthy eating. Sweets, foods made with highly refined grains, and sugar-sweetened beverages can (4)_____ spikes in blood sugar that can lead to early hunger. High blood sugar is (5)_____ the development of diabetes, obesity, heart disease and even dementia.

SubQuestion No : 16

Q.16 Select the most appropriate option to fill in blank number 1.

Ans
✗ 1. easy
✓ 2. rich
✗ 3. wealthy
✗ 4. prosperous

Question ID : **26433098983**
Status : **Answered**
Chosen Option : **2**

Comprehension:

In the following passage, some words have been deleted. Read the passage carefully and select the most appropriate option to fill in each blank.
A healthy diet is (1) _____ in fibre, whole grains, fresh fruits and vegetables, "good" or unsaturated fats, and omega-3 fatty acids. These dietary components turn down inflammation, which can (2)_____ tissue, joints, artery walls and organs. Going easy on processed foods is another (3)_____ of healthy eating. Sweets, foods made with highly refined grains, and sugar-sweetened beverages can (4)_____ spikes in blood sugar that can lead to early hunger. High blood sugar is (5)_____ the development of diabetes, obesity, heart disease and even dementia.

SubQuestion No : 17

Q.17 Select the most appropriate option to fill in blank number 2.

Ans
✗ 1. resuscitate
✓ 2. damage
✗ 3. revive
✗ 4. casualty

Question ID : **26433098984**
Status : **Answered**
Chosen Option : **1**

Comprehension:

In the following passage, some words have been deleted. Read the passage carefully and select the most appropriate option to fill in each blank.
A healthy diet is (1) _____ in fibre, whole grains, fresh fruits and vegetables, "good" or unsaturated fats, and omega-3 fatty acids. These dietary components turn down inflammation, which can (2)_____ tissue, joints, artery walls and organs. Going easy on processed foods is another (3)_____ of healthy eating. Sweets, foods made with highly refined grains, and sugar-sweetened beverages can (4)_____ spikes in blood sugar that can lead to early hunger. High blood sugar is (5)_____ the development of diabetes, obesity, heart disease and even dementia.

SubQuestion No : 18

Q.18 Select the most appropriate option to fill in blank number 3.

Ans
✗ 1. ground
✓ 2. element
✗ 3. cause
✗ 4. compartment

Question ID : **26433098985**
Status : **Answered**
Chosen Option : **2**

Comprehension:

In the following passage, some words have been deleted. Read the passage carefully and select the most appropriate option to fill in each blank.
A healthy diet is (1) _____ in fibre, whole grains, fresh fruits and vegetables, "good" or unsaturated fats, and omega-3 fatty acids. These dietary components turn down inflammation, which can (2)_____ tissue, joints, artery walls and organs. Going easy on processed foods is another (3)_____ of healthy eating. Sweets, foods made with highly refined grains, and sugar-sweetened beverages can (4)_____ spikes in blood sugar that can lead to early hunger. High blood sugar is (5)_____ the development of diabetes, obesity, heart disease and even dementia.

SubQuestion No : 19

Q.19 Select the most appropriate option to fill in blank number 4.

Ans
✗ 1. reason
✗ 2. amend
✓ 3. cause
✗ 4. provision

Question ID : **26433098986**
Status : **Answered**
Chosen Option : **3**

Comprehension:

In the following passage, some words have been deleted. Read the passage carefully and select the most appropriate option to fill in each blank.
A healthy diet is (1) _____ in fibre, whole grains, fresh fruits and vegetables, "good" or unsaturated fats, and omega-3 fatty acids. These dietary components turn down inflammation, which can (2)_____ tissue, joints, artery walls and organs. Going easy on processed foods is another (3)_____ of healthy eating. Sweets, foods made with highly refined grains, and sugar-sweetened beverages can (4)_____ spikes in blood sugar that can lead to early hunger. High blood sugar is (5)_____ the development of diabetes, obesity, heart disease and even dementia.

SubQuestion No : 20

Q.20 Select the most appropriate option to fill in blank number 5.

Ans
✗ 1. source of
✗ 2. made of
✓ 3. linked to
✗ 4. affiliated to

Question ID : **26433098987**
Status : **Answered**
Chosen Option : **3**

Comprehension:

Read the given passage and answer the questions that follow.
Like we pollute the earth, we pollute the water; we also pollute the subtle environment through our negative feelings and emotions. We have become a victim of our environment. We are not in control of our mind. How to handle our mind? How to be in the present moment? How to be happy and grateful? This we have not learnt. This is the most unfortunate thing. Then what is the solution? This is where we miss a very fundamental principle that governs our environment, our mind, our emotions and our life in general.
Our body has the capacity to sustain much longer, the vibration of bliss and peace than it does negative emotions because positivity is in the centre of our existence. Just like in the structure of atom, protons and neutrons are in the centre of the atom and electrons are only the periphery, same is with our lives; the centre core of our existence is bliss, positivity and joy but it is surrounded by a cloud of negative ions. Through the help of the breath we can easily get over our negative emotions in a short period of time.
This life has so much to offer to you. You can see this once you take some time off, rejuvenating the soul. Your soul is hungry for a smile from you.
Everyone wants to be successful in life. But without knowing what is success, you want to be successful. What is the sign of success? Because money gives you freedom so that you can do whatever you want. You may have a big bank balance, but, you have stomach aches, ulcers, you may have to go for the bypass surgery; can't eat this, can't do this, can't do that. Look at all those who claim to be successful-are they successful? No, they are miserable. Then, what is sign of success? It is confidence, compassion, generosity and a smile that none can snatch away, being really happy and being able to be more free. These are the signs of a successful person.
Take some time off to look a little deep into yourself and calm the mind down. Thus, erasing all the impressions that we are carrying in our minds and experience the presence, the divine that is very core of our existence.

SubQuestion No : 21

Q.21 Select the most appropriate option that depicts the central theme of the passage.

Ans
✓ 1. Being happy and content are the keys to a successful life.
✗ 2. Positive and negative emotions are a part of life.
✗ 3. Man has polluted life and environment both.
✗ 4. God is the supreme power.

Question ID : **264330121863**
Status : **Answered**
Chosen Option : **1**

Comprehension:

Read the given passage and answer the questions that follow.
Like we pollute the earth, we pollute the water; we also pollute the subtle environment through our negative feelings and emotions. We have become a victim of our environment. We are not in control of our mind. How to handle our mind? How to be in the present moment? How to be happy and grateful? This we have not learnt. This is the most unfortunate thing. Then what is the solution? This is where we miss a very fundamental principle that governs our environment, our mind, our emotions and our life in general.
Our body has the capacity to sustain much longer, the vibration of bliss and peace than it does negative emotions because positivity is in the centre of our existence. Just like in the structure of atom, protons and neutrons are in the centre of the atom and electrons are only the periphery, same is with our lives; the centre core of our existence is bliss, positivity and joy but it is surrounded by a cloud of negative ions. Through the help of the breath we can easily get over our negative emotions in a short period of time.
This life has so much to offer to you. You can see this once you take some time off, rejuvenating the soul. Your soul is hungry for a smile from you.
Everyone wants to be successful in life. But without knowing what is success, you want to be successful. What is the sign of success? Because money gives you freedom so that you can do whatever you want. You may have a big bank balance, but, you have stomach aches, ulcers, you may have to go for the bypass surgery; can't eat this, can't do this, can't do that. Look at all those who claim to be successful-are they successful? No, they are miserable. Then, what is sign of success? It is confidence, compassion, generosity and a smile that none can snatch away, being really happy and being able to be more free. These are the signs of a successful person.
Take some time off to look a little deep into yourself and calm the mind down. Thus, erasing all the impressions that we are carrying in our minds and experience the presence, the divine that is very core of our existence.

SubQuestion No : 22

Q.22 Select the most appropriate ANTONYM for 'Periphery'.

Ans
✗ 1. Troops
✓ 2. Centre
✗ 3. Clatter
✗ 4. Divine

Question ID : **264330121865**
Status : **Answered**
Chosen Option : **2**

Prepare 50% Faster
ixamBee

Comprehension:

Read the given passage and answer the questions that follow.
Like we pollute the earth, we pollute the water; we also pollute the subtle environment through our negative feelings and emotions. We have become a victim of our environment. We are not in control of our mind. How to handle our mind? How to be in the present moment? How to be happy and grateful? This we have not learnt. This is the most unfortunate thing. Then what is the solution? This is where we miss a very fundamental principle that governs our environment, our mind, our emotions and our life in general.
Our body has the capacity to sustain much longer, the vibration of bliss and peace than it does negative emotions because positivity is in the centre of our existence. Just like in the structure of atom, protons and neutrons are in the centre of the atom and electrons are only the periphery, same is with our lives; the centre core of our existence is bliss, positivity and joy but it is surrounded by a cloud of negative ions. Through the help of the breath we can easily get over our negative emotions in a short period of time.
This life has so much to offer to you. You can see this once you take some time off, rejuvenating the soul. Your soul is hungry for a smile from you.
Everyone wants to be successful in life. But without knowing what is success, you want to be successful. What is the sign of success? Because money gives you freedom so that you can do whatever you want. You may have a big bank balance, but, you have stomach aches, ulcers, you may have to go for the bypass surgery; can't eat this, can't do this, can't do that. Look at all those who claim to be successful-are they successful? No, they are miserable. Then, what is sign of success? It is confidence, compassion, generosity and a smile that none can snatch away, being really happy and being able to be more free. These are the signs of a successful person.
Take some time off to look a little deep into yourself and calm the mind down. Thus, erasing all the impressions that we are carrying in our minds and experience the presence, the divine that is very core of our existence.

SubQuestion No : 23

Q.23 According to the passage, what is the human soul hungry for?

Ans

✗ 1. More wealth

✗ 2. Success

✗ 3. A positive feeling

✓ 4. A smile

Question ID : **264330121864**
Status : **Answered**
Chosen Option : **4**

Comprehension:

Read the given passage and answer the questions that follow.
Like we pollute the earth, we pollute the water; we also pollute the subtle environment through our negative feelings and emotions. We have become a victim of our environment. We are not in control of our mind. How to handle our mind? How to be in the present moment? How to be happy and grateful? This we have not learnt. This is the most unfortunate thing. Then what is the solution? This is where we miss a very fundamental principle that governs our environment, our mind, our emotions and our life in general.
Our body has the capacity to sustain much longer, the vibration of bliss and peace than it does negative emotions because positivity is in the centre of our existence. Just like in the structure of atom, protons and neutrons are in the centre of the atom and electrons are only the periphery, same is with our lives; the centre core of our existence is bliss, positivity and joy but it is surrounded by a cloud of negative ions. Through the help of the breath we can easily get over our negative emotions in a short period of time.
This life has so much to offer to you. You can see this once you take some time off, rejuvenating the soul. Your soul is hungry for a smile from you.
Everyone wants to be successful in life. But without knowing what is success, you want to be successful. What is the sign of success? Because money gives you freedom so that you can do whatever you want. You may have a big bank balance, but, you have stomach aches, ulcers, you may have to go for the bypass surgery; can't eat this, can't do this, can't do that. Look at all those who claim to be successful-are they successful? No, they are miserable. Then, what is sign of success? It is confidence, compassion, generosity and a smile that none can snatch away, being really happy and being able to be more free. These are the signs of a successful person.
Take some time off to look a little deep into yourself and calm the mind down. Thus, erasing all the impressions that we are carrying in our minds and experience the presence, the divine that is very core of our existence.

SubQuestion No : 24

Q.24 Select the option that is NOT true, according to the passage.

Ans

✗ 1. One should take out time to look deep into oneself.

✗ 2. Life has so much to offer.

✓ 3. Human beings are in control of their mind.

✗ 4. Money gives freedom to do whatever we want to do.

Question ID : **264330121866**
Status : **Answered**
Chosen Option : **4**

Prepare 50% Faster
ixamBee

Comprehension:

Read the given passage and answer the questions that follow.
Like we pollute the earth, we pollute the water; we also pollute the subtle environment through our negative feelings and emotions. We have become a victim of our environment. We are not in control of our mind. How to handle our mind? How to be in the present moment? How to be happy and grateful? This we have not learnt. This is the most unfortunate thing. Then what is the solution? This is where we miss a very fundamental principle that governs our environment, our mind, our emotions and our life in general.
Our body has the capacity to sustain much longer, the vibration of bliss and peace than it does negative emotions because positivity is in the centre of our existence. Just like in the structure of atom, protons and neutrons are in the centre of the atom and electrons are only the periphery, same is with our lives; the centre core of our existence is bliss, positivity and joy but it is surrounded by a cloud of negative ions. Through the help of the breath we can easily get over our negative emotions in a short period of time.
This life has so much to offer to you. You can see this once you take some time off, rejuvenating the soul. Your soul is hungry for a smile from you.
Everyone wants to be successful in life. But without knowing what is success, you want to be successful. What is the sign of success? Because money gives you freedom so that you can do whatever you want. You may have a big bank balance, but, you have stomach aches, ulcers, you may have to go for the bypass surgery; can't eat this, can't do this, can't do that. Look at all those who claim to be successful-are they successful? No, they are miserable. Then, what is sign of success? It is confidence, compassion, generosity and a smile that none can snatch away, being really happy and being able to be more free. These are the signs of a successful person.
Take some time off to look a little deep into yourself and calm the mind down. Thus, erasing all the impressions that we are carrying in our minds and experience the presence, the divine that is very core of our existence.

SubQuestion No : 25

Q.25 Select the most suitable title for the passage.

Ans

✗ 1. Earth and Environment

✗ 2. Environment Pollution

✓ 3. Core of Human Existence

✗ 4. How to be Successful?

Question ID : **264330121862**
Status : **Answered**
Chosen Option : **3**

Phase-XI/2023/Selection Posts and Selection Posts/Ladakh/2023

Roll Number	Selection Post
Candidate Name	Selection Post
Venue Name	iON Digital Zone iDZ Sirsakala Bhilai-3
Exam Date	28/06/2023
Exam Time	2:30 PM - 3:30 PM
Subject	Selection Post Graduate Level

Section : **General Intelligence**

Q.1 Which of the following numbers will replace the question mark (?) in the given series?
5, 8, 19, 36, 75, ?

Ans
✔ 1. 148
✘ 2. 146
✘ 3. 164
✘ 4. 184

Question ID : **264330143333**
Status : **Not Answered**
Chosen Option : **--**

Q.2 In a certain code language, 'FANG' is written as '24' and 'CRAZY' is written as '69'.How will 'PLAY' be written in that language?

Ans
✘ 1. 52
✔ 2. 50
✘ 3. 48
✘ 4. 45

Question ID : **264330143369**
Status : **Marked For Review**
Chosen Option : **2**

Q.3 Pointing to a man in a picture, Sunny said, "He is the brother of the husband of my sister's mother". How is Sunny related to the man in the picture?

Ans
✘ 1. Grandfather
✔ 2. Nephew
✘ 3. Brother
✘ 4. Son

Question ID : **26433070275**
Status : **Answered**
Chosen Option : **2**

Q.4 In a certain code language, 'CLIMATE' is written as '763', 'GLOBAL' is written as '649'. How will 'CREEP' be written as in that language?

Ans
✘ 1. 74
✘ 2. 475
✘ 3. 47
✔ 4. 547

Question ID : **264330122371**
Status : **Answered**
Chosen Option : **4**

Q.5

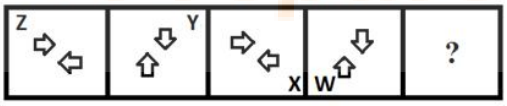

Select the figure that will come in place of the question mark (?) in the following figure series.

Ans

✗ 1.
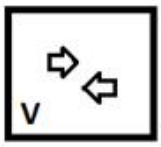

✓ 2.
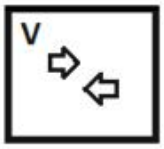

✗ 3.
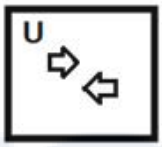

✗ 4.
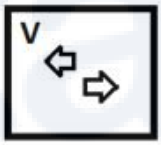

Question ID : **26433056949**
Status : **Answered**
Chosen Option : **2**

Q.6 **'A # B' means 'A is the brother of B'**
'A @ B' means 'A is the father of B'
'A & B' means 'A is the mother of B'
'A % B' means 'A is the wife of B'
If 'P & Q # R % S @ T # U', then how is P related to U?

Ans
✗ 1. Mother
✓ 2. Mother's mother
✗ 3. Father's mother
✗ 4. Son's daughter

Question ID : **264330143357**
Status : **Answered**
Chosen Option : **2**

Q.7 **In a certain code language, 'COLDER' is written as '105' and 'MOUSE' is written as '62'.**
How will 'PLIGHT' be written in that language?

Ans
✗ 1. 82
✓ 2. 90
✗ 3. 80
✗ 4. 102

Question ID : **26433069610**
Status : **Answered**
Chosen Option : **2**

Q.8 Select the option that is related to the third word in the same way as the second word is related to the first word.
(The words must be considered as meaningful English words and must not be related to each other based on the number of letters/number of consonants/vowels in the word)
Exclude : Include : : Elementary : ?

Ans
1. Beginners
2. Preliminary
3. Basic
4. Advanced

Question ID : **26433068409**
Status : **Answered**
Chosen Option : **4**

Q.9 In this question, three statements are given, followed by two conclusions numbered I and II. Assuming the statements to be true, even if they seem to be at variance with commonly known facts, decide which of the conclusion(s) logically follows/follow from the statements.
Statements:
Some flowers are fruits.
All fruits are vegetables.
Some vegetables are healthy.
Conclusions:
I. All fruits are healthy.
II. Some vegetables are flowers.

Ans
1. Only conclusion II follows.
2. Neither conclusion I nor II follows.
3. Both conclusions I and II follow.
4. Only conclusion I follows.

Question ID : **264330143342**
Status : **Answered**
Chosen Option : **1**

Q.10 Select the option that represents the letters that, when sequentially placed from left to right in the blanks below, will complete the letter series.
_ A A _ F _ A N F A _ _ _ A A N

Ans
1. F A A F N A
2. A A F F N A
3. F A N A N F
4. F N A A N F

Question ID : **26433067729**
Status : **Answered**
Chosen Option : **4**

Q.11 Select the option that is related to the third word in the same way as the second word is related to the first word.(The words must be considered as meaningful English words and must not be related to each other based on the number of letters/number of consonants/vowels in the word)
Horror : Fright :: Joy : ?

Ans
1. Peace
2. Calm
3. Delight
4. Sadness

Question ID : **26433067985**
Status : **Answered**
Chosen Option : **3**

Q.12 **Select the option that represents the correct order of the given words as they would appear in an English dictionary?**

1. Dash
2. Damage
3. Darkness
4. Damp
5. Danger
6. Dancer

Ans

✔ 1. 2, 4, 6, 5, 3, 1

✘ 2. 4, 2, 6, 5, 3, 1

✘ 3. 2, 4, 1, 5, 3, 6

✘ 4. 2, 4, 5, 6, 3, 1

Question ID : **264330117380**
Status : **Answered**
Chosen Option : **1**

Q.13

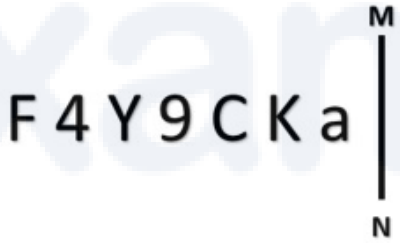

Select the correct mirror image of the given combination when the mirror is placed at MN as shown.

Ans

✘ 1. 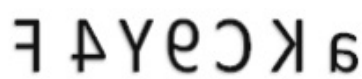

✘ 2. 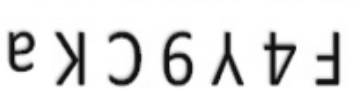

✔ 3. 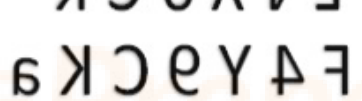

✘ 4. 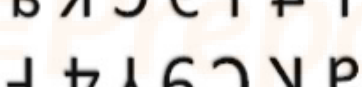

Question ID : **264330143446**
Status : **Answered**
Chosen Option : **3**

Q.14 **Select the correct option that indicates the arrangement of the following words in a logical and meaningful order.**

1. Primary
2. Lower secondary
3. Kindergarten
4. University
5. Upper Secondary

Ans

✘ 1. 3, 1, 2, 4, 5

✘ 2. 3, 2, 1, 5, 4

✔ 3. 3, 1, 2, 5, 4

✘ 4. 3, 1, 5, 2, 4

Question ID : **264330129559**
Status : **Answered**
Chosen Option : **3**

Q.15 Select the correct combination of mathematical signs to sequentially replace the * signs and balance the given equation.

5 * 14 * 11 * 9 * 10 * 82

Ans
1. ×, −, −, +, =
2. ×, ×, −, +, =
3. ×, +, −, +, =
4. ×, +, −, ×, =

Question ID : **26433097201**
Status : **Answered**
Chosen Option : **3**

Q.16 Select the combination of letters that when sequentially placed in the blanks of the given series will complete the series.
A C _ E _ A _ D E F _ C D _ F

Ans
1. DCFAE
2. DFCAE
3. ADFCE
4. DCAEF

Question ID : **26433078822**
Status : **Answered**
Chosen Option : **2**

Q.17 Select the option that is related to the fifth letter-cluster in the same way as the second letter-cluster is related to the first letter-cluster and the fourth letter-cluster is related to the third letter-cluster.
CAMERA : MACARE :: BEYOND : YEBDNO :: DEBATE : ?

Ans
1. BEDEAT
2. BDETEA
3. BEDETA
4. BEDTEA

Question ID : **26433068518**
Status : **Answered**
Chosen Option : **3**

Q.18 In this question, three statements are given, followed by two conclusions numbered I and II. Assuming the statements to be true, even if they seem to be at variance with commonly known facts, decide which of the conclusions logically follows/follow from the statements.

Statements:
I. No forest is a jungle.
II. All hills are jungles.
III. All orchards are hills.

Conclusions:
I. All orchards are jungles.
II. No forest is a hill.

Ans
1. Only conclusion II follows
2. Both conclusions I and II follow
3. Neither conclusion I nor II follows
4. Only conclusion I follows

Question ID : **264330104067**
Status : **Answered**
Chosen Option : **2**

Q.19

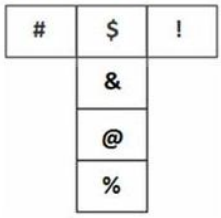

If the given sheet is folded to form a cube, which among the given figures is NOT possible?

Ans

✗ 1. 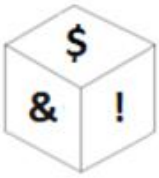

✗ 2. 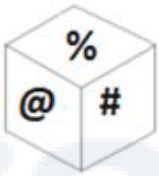

✓ 3. 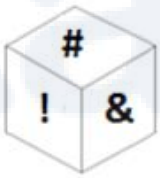

✗ 4. 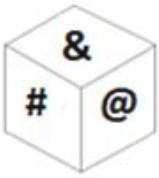

Question ID : **264330143437**
Status : **Answered**
Chosen Option : **3**

Q.20 **Select the option that represents the letters that, when sequentially placed from left to right in the blanks below, will complete the letter series.**
F _ L O R F W L _ R _ W _ O R F _ L O _

Ans
✗ 1. F W O L R F
✗ 2. O W F L R W
✗ 3. L F O W R W
✓ 4. W O F L W R

Question ID : **26433067733**
Status : **Answered**
Chosen Option : **4**

Q.21 **Which of the following numbers will replace the question mark (?) in the given series?**
4, 7, 17, 38, 72, 123, 193, 286, 408, ?

Ans
✗ 1. 521
✓ 2. 561
✗ 3. 512
✗ 4. 516

Question ID : **264330143334**
Status : **Answered**
Chosen Option : **2**

Q.22

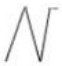

Select the option in which the given figure is embedded. (Rotation is NOT allowed)

Ans

✔ 1. 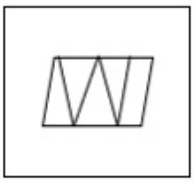

✘ 2. 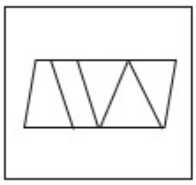

✘ 3. 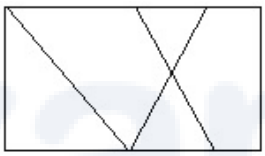

✘ 4. 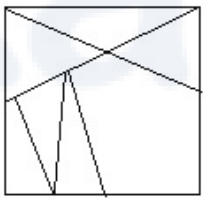

Question ID : **26433080448**
Status : **Answered**
Chosen Option : **1**

Q.23 **In a certain code language, 'SPECIAL' is written as 'KBJBFOR' and 'PENSION' is written as 'MPJRMFO'. How will 'RELEASE' be written as in that language?**

Ans
✘ 1. FTBFKFQ
✘ 2. QFKFBRF
✘ 3. FRZFKFQ
✔ 4. FRBFKFQ

Question ID : **264330122202**
Status : **Marked For Review**
Chosen Option : **4**

Q.24 **Select the option that represents the correct order of the given words as they would appear in an English dictionary.**
1. Emigrant
2. Emissary
3. Embolden
4. Embezzle
5. Eminence
6. Empathize
7. Emphatic

Ans
✘ 1. 4,3,2,5,1,7,6
✘ 2. 4,3,2,1,6,7,5
✔ 3. 4,3,1,5,2,6,7
✘ 4. 4,2,3,1,5,6,7

Question ID : **26433097399**
Status : **Answered**
Chosen Option : **3**

Q.25 In a certain code language, 'SINGER' is coded as '96' and 'CRACK' is coded as '104'.How will 'JACKAL' be coded in that language?

Ans
1. 128
2. 122
3. 111
4. 130

Question ID : **264330143391**
Status : **Answered**
Chosen Option : **4**

Section : **General Awareness**

Q.1 The Principal of a Sanskrit College who represented a blend of Indian and Western culture was _____.

Ans
1. Raja Ram Mohan Roy
2. Keshab Chandra Sen
3. Ishwar Chandra Vidyasagar
4. Debendranath Tagore

Question ID : **264330132691**
Status : **Answered**
Chosen Option : **3**

Q.2 The Tomb of Razia Sultan in the state of Haryana is made of which building material?

Ans
1. Red sandstone
2. Granite
3. Marble
4. Baked bricks

Question ID : **264330132428**
Status : **Answered**
Chosen Option : **4**

Q.3 Initially who among the following were subordinate to the Chalukyas of Karnataka?

Ans
1. Rashtrakutas
2. Satavahanas
3. Pratiharas
4. Palas

Question ID : **26433089865**
Status : **Answered**
Chosen Option : **1**

Q.4 Shahid Parvez Khan, Budhaditya Mukherjee, Anushka Shankar and Hara Shankar Bhattacharya are well known players of which of the following instruments?

Ans
1. Veena
2. Sitar
3. Mohan veena
4. Surbahar

Question ID : **264330143394**
Status : **Not Answered**
Chosen Option : **--**

Q.5 What is the name of the evacuation operation conducted by the Government of India to evacuate the Indian citizens amidst the 2022 Russian invasion of Ukraine?

Ans
✔ 1. Operation Ganga
✘ 2. Operation Eagle
✘ 3. Operation Tabas
✘ 4. Operation Aquarius

Question ID : **26433055032**
Status : **Answered**
Chosen Option : **2**

Q.6 Forest Research Institute, Dehradun was established as Imperial Forest Research Institute. In which year was it established as "Imperial Forest Research Institute"?

Ans
✘ 1. 1905
✘ 2. 1908
✘ 3. 1907
✔ 4. 1906

Question ID : **26433089209**
Status : **Not Answered**
Chosen Option : **--**

Q.7 Which of the following players is associated with billiards?

Ans
✘ 1. Sourabh Chaudhari
✘ 2. Manika Batra
✘ 3. Sankalp Gupta
✔ 4. Pankaj Advani

Question ID : **264330109667**
Status : **Answered**
Chosen Option : **4**

Q.8 Which of the following is NOT a constitutional body in India?

Ans
✔ 1. National human rights commission
✘ 2. Finance commission
✘ 3. State public service commission
✘ 4. National commission for SCs

Question ID : **264330111535**
Status : **Answered**
Chosen Option : **1**

Q.9 Makaravilakku festival is celebrated in which of the following Indian states?

Ans
✘ 1. Andhra Pradesh
✘ 2. Tamil Nadu
✔ 3. Kerala
✘ 4. Karnataka

Question ID : **26433064690**
Status : **Not Answered**
Chosen Option : **--**

Q.10 According to Human Development Index (HDI) report 2021-22, out of all the neighbouring countries of India, how many countries have got ranking in the 'Very High Human Development' category of HDI?

Ans
✗ 1. 3
✗ 2. 1
✗ 3. 2
✓ 4. 0

Question ID : **264330109522**
Status : **Not Answered**
Chosen Option : **--**

Q.11 What is the strength of a hydrogen bond determined by?

Ans
✓ 1. Interaction between the lone-pair electrons of the electronegative atom of one molecule and the hydrogen atom of another molecule
✗ 2. Interaction between the lone-pair electrons of the electropositive atom of one molecule and the hydrogen atom of another molecule
✗ 3. Interaction between the lone-pair electrons of the electronegative atom of one molecule and the oxygen atom of another molecule
✗ 4. Interaction between the lone-pair electrons of the polar molecule and the hydrogen atom of another molecule

Question ID : **264330143313**
Status : **Answered**
Chosen Option : **4**

Q.12 Which disease is caused by excessive iron deposition within the reticuloendothelial cells of the liver, spleen and bone marrow?

Ans
✗ 1. Paraesthesia
✓ 2. Hemosiderosis
✗ 3. Ariboflavinosis
✗ 4. Dermatitis

Question ID : **26433092196**
Status : **Answered**
Chosen Option : **2**

Q.13 As of January 2023, who among the following is the Chairman of Khadi & Village Industries Commission (KVIC) of India?

Ans
✗ 1. Manoj Kumar Singh
✗ 2. Dr. Shireesh Kedare
✓ 3. Manoj Kumar
✗ 4. Nagendra Raghuvanshi

Question ID : **264330132604**
Status : **Not Answered**
Chosen Option : **--**

Q.14 'Long Walk to Freedom' is written by:

Ans
✗ 1. Aung San Suu Kyi
✗ 2. Mahatma Gandhi
✗ 3. Dalai Lama
✓ 4. Nelson Mandela

Question ID : **26433064622**
Status : **Answered**
Chosen Option : **4**

Q.15 The Purva Mimansa school of philosophy was founded by _____ in ancient India.

Ans
1. Vyasa
2. Kapila
3. Patanjali
4. Jaimini

Question ID : **264330111366**
Status : **Answered**
Chosen Option : **4**

Q.16 Which danseuse among the following was called to perform for Queen Elizabeth-II's coronation festivities in 1953?

Ans
1. Mrinalini Sarabhai
2. Sitara Devi
3. Rukmini Devi Arundale
4. Kamala Lakshmi Narayanan

Question ID : **264330110268**
Status : **Not Answered**
Chosen Option : **--**

Q.17 The Padma Bhushan award in the field of sports was bestowed on _____ for the year 2022.

Ans
1. Devendra Jhajharia
2. Sankarnarayana Menon Chundayil
3. Brahmanand Sankhwalkar
4. Sumit Antil

Question ID : **26433086888**
Status : **Not Answered**
Chosen Option : **--**

Q.18 Which of the following parts of India was affected by the Kuka movement?

Ans
1. Bihar
2. Jharkhand
3. Punjab
4. Bengal

Question ID : **26433089143**
Status : **Answered**
Chosen Option : **3**

Q.19 The total female literacy in India as per the 2011 census was _____.

Ans
1. 56.8%
2. 65.46%
3. 43.5%
4. 85.45%

Question ID : **264330109512**
Status : **Answered**
Chosen Option : **1**

Q.20 The High Court and Supreme Court Judges (Salaries and Conditions of Service) Amendment Bill, 2021 was introduced in the Lok Sabha on _____by the Minister of Law and Justice, Kiren Rijiju.

Ans
✔ 1. November 2021
✘ 2. September 2021
✘ 3. October 2021
✘ 4. December 2021

Question ID : **264330122340**
Status : **Not Answered**
Chosen Option : **--**

Q.21 Which of the following ritual dances is performed by the Kamar tribe of Madhya Pradesh?

Ans
✘ 1. Ghapal
✘ 2. Munari
✘ 3. Painka
✔ 4. Tertali

Question ID : **26433072630**
Status : **Not Answered**
Chosen Option : **--**

Q.22 In which year was the Andhra Pradesh Reorganisation Act passed?

Ans
✘ 1. 2013
✘ 2. 2012
✔ 3. 2014
✘ 4. 2015

Question ID : **264330113439**
Status : **Answered**
Chosen Option : **3**

Q.23 Which of the following rivers is NOT a tributary of the Indus river?

Ans
✘ 1. The Zaskar
✘ 2. The Hunza
✔ 3. The Rind
✘ 4. The Gilgit

Question ID : **264330109865**
Status : **Not Answered**
Chosen Option : **--**

Q.24 Which water reservoir has been declared a 'Ramsar site' on the list of wetlands of international importance in 2020?

Ans
✘ 1. Chilika Lake
✔ 2. Sur Sarovar
✘ 3. Pong Dam Lake
✘ 4. Sarsai Nawar Jheel

Question ID : **264330143305**
Status : **Not Answered**
Chosen Option : **--**

Q.25 **Plants that are adapted to live under plenty of sunlight are called:**

Ans
- ✗ 1. xerophytes
- ✓ 2. heliophytes
- ✗ 3. neophytes
- ✗ 4. protophytes

Question ID : **26433066710**
Status : **Not Answered**
Chosen Option : **--**

Section : **Quantitative Aptitude**

Q.1 **What is the side of a cube (in metres) in which an iron rod of maximum length 10 metres can be put?**

Ans
- ✓ 1. 5.77
- ✗ 2. 7.57
- ✗ 3. 5.57
- ✗ 4. 7.75

Question ID : **26433081751**
Status : **Answered**
Chosen Option : **1**

Q.2 **Let M denote the mean proportional between 16 and 9 and let N denote the third proportional of 9 and 15. Find the value of 5M +3N.**

Ans
- ✗ 1. 300
- ✗ 2. 125
- ✓ 3. 135
- ✗ 4. 225

Question ID : **264330143417**
Status : **Answered**
Chosen Option : **3**

Q.3 **The average weight of 10 parcels is 28.6 kg. The addition of a new parcel reduces the average weight by 0.6 kg. What is the weight (in kg) of the new parcel?**

Ans
- ✗ 1. 23
- ✗ 2. 21
- ✓ 3. 22
- ✗ 4. 20

Question ID : **264330129390**
Status : **Answered**
Chosen Option : **3**

Q.4 **Ramu can build a wall alone in 15 days, while Ravan can build it alone in 10 days. Ramu worked for 5 days. Then Ravan joined Ramu for the next 3 days. How many more days could Ramu take to build the remaining wall?**

Ans
- ✗ 1. 7.5
- ✗ 2. 10.5
- ✓ 3. 2.5
- ✗ 4. 5.5

Question ID : **26433081608**
Status : **Answered**
Chosen Option : **3**

Q.5 A car travels the first 180 km at a speed of 20 km/h. It covers the next 210 km at a speed of 35 km/h. Find the average speed of the car (in km/h).

Ans
1. 15
2. 55
3. 27.5
4. 26 ✔

Question ID : **264330102322**
Status : **Answered**
Chosen Option : **4**

Q.6 A shopkeeper is incurring a loss of cost price of 4 pens while selling 20 pens to Ajay. If the shopkeeper had purchased 20 pens at 10% less price and had sold 20 pens to Ajay at 25% more than the selling price, then how much percentage would he have gained (rounded off to 1 decimal place)?

Ans
1. 8.0
2. 11.1 ✔
3. 10.0
4. 12.5

Question ID : **264330130299**
Status : **Not Answered**
Chosen Option : **--**

Q.7 A certain sum of money lent out at simple interest amounts ₹13,000 in 3 years and ₹15,000 in 5 years. Find the rate per cent per annum.

Ans
1. 14%
2. 15%
3. 12%
4. 10% ✔

Question ID : **26433081034**
Status : **Answered**
Chosen Option : **4**

Q.8 If tan θ + sec θ = a , then what is sec θ?

Ans
1. $\frac{a-1}{2a}$
2. $\frac{a^2+1}{2a}$ ✔
3. $\frac{1}{2a}$
4. $\frac{a^2-1}{2a}$

Question ID : **264330126224**
Status : **Answered**
Chosen Option : **2**

Q.9 The simple interest on ₹2,460 will be ₹162 less than the simple interest on ₹3,000 at the rate of 5% per annum simple interest. Find the time taken in years.

Ans
1. 4
2. 6
3. 5
4. 3

Question ID : **26433080187**
Status : **Answered**
Chosen Option : **2**

Q.10

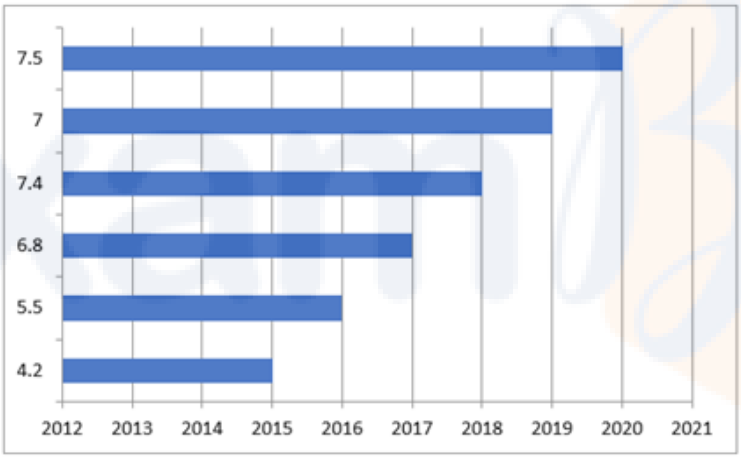

Study the given bar-graph and answer the question that follows.
A company in India exports ready-made clothes. The bar-graph indicates the export of clothes (in crores of rupees) over 6 years from 2015 to 2020.

Find the average export of clothes over the years 2015 to 2020 (in crores of rupees).

Ans
1. 5.4
2. 6.4
3. 5.2
4. 6.2

Question ID : **264330129951**
Status : **Answered**
Chosen Option : **2**

Q.11 Arun is driving a car to cover a distance of 225.5 km in 660 minutes. What is his speed, in km/h?

Ans
1. 21.5
2. 20.2
3. 22
4. 20.5

Question ID : **264330103337**
Status : **Answered**
Chosen Option : **4**

Q.12 If M is the mid-point of the side BC of ABC, and the area of ABM is 19 cm^2, then the area of ABC is:

Ans
✗ 1. 36 cm^2
✗ 2. 42 cm^2
✗ 3. 40 cm^2
✓ 4. 38 cm^2

Question ID : **26433083001**
Status : **Answered**
Chosen Option : **4**

Q.13 During the previous year, the price of an electronic item increased by 10%, and this year, the price of the same item decreased by 10%. If the price of the electronic item at present is ₹66,000, then what was the price of the discussed electronic item in the beginning of the previous year? (Rounded off to one decimal place)

Ans
✗ 1. ₹91,262.5
✗ 2. ₹72,432.4
✓ 3. ₹66,666.7
✗ 4. ₹82,345.4

Question ID : **26433080007**
Status : **Answered**
Chosen Option : **3**

Q.14 If 2P = 3Q = 4R = 5S, the find P : Q : R : S.

Ans
✗ 1. 30 : 20 : 12 : 15
✗ 2. 12 : 20 : 30 : 15
✗ 3. 20 : 30 : 15 : 12
✓ 4. 30 : 20 : 15 : 12

Question ID : **26433061667**
Status : **Answered**
Chosen Option : **4**

Q.15

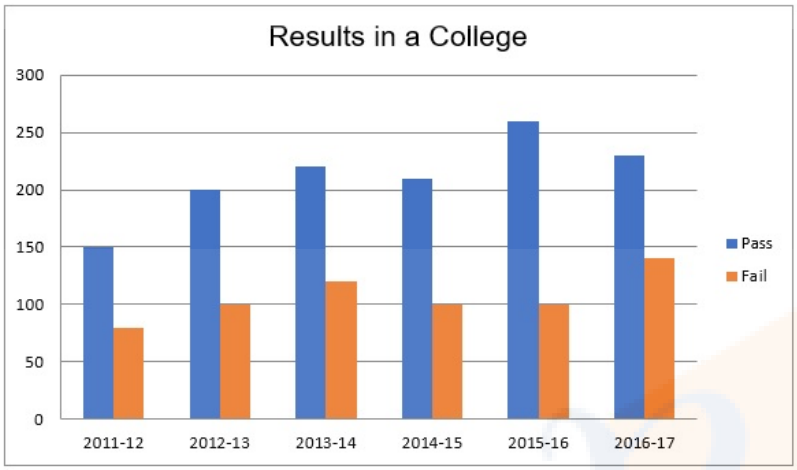

The given bar graph shows the results of students in a college. Study the graph and answer the question that follows.

How many times number of failed students is same out of the given data?

Ans
1. 1
2. 2
3. 4
4. 3 ✔

Question ID : **264330122700**
Status : **Answered**
Chosen Option : **4**

Q.16 A piece of land was sold to a person through two middlemen, each gaining 25%. If the person purchased the land for ₹6,25,000, the original cost (in ₹) of the land was:

Ans
1. 4,25,000
2. 4,00,000 ✔
3. 3,50,000
4. 3,75,000

Question ID : **264330129412**
Status : **Answered**
Chosen Option : **2**

Q.17 If the seven digit number 965x475 is divisible by 9, then the value of x is:

Ans
1. 0 ✔
2. 6
3. 2
4. 3

Question ID : **264330126166**
Status : **Answered**
Chosen Option : **1**

Q.18 In ΔPQR, S and T are points on the sides PQ and PR, respectively, such that ΔPST is similar to ΔPRQ. If m∠PQR = 47°, then find m∠STR.

Ans
✗ 1. 130°
✓ 2. 133°
✗ 3. 120°
✗ 4. 123°

Question ID : **264330131413**
Status : **Marked For Review**
Chosen Option : **2**

Q.19 A company is manufacturing three different products – Glass, Plate and Bowl. The number of Plates is double the number of Glasses. The number of Glasses manufactured is twice the number of Bowls. What is the difference between the number of Plates and the number of Bowls if the total units manufactured by the company is 2380?

Ans
✗ 1. 1360
✗ 2. 680
✗ 3. 1120
✓ 4. 1020

Question ID : **26433058210**
Status : **Answered**
Chosen Option : **4**

Q.20 What is the solution to the following system of linear equations?

$$3x-9y+4z=5$$
$$2x+7y+z=12$$
$$3x-z=0$$

Ans
✗ 1. $x=\frac{143}{150}, y=\frac{31}{37}, z=\frac{143}{50}$
✓ 2. $x=\frac{143}{150}, y=\frac{31}{30}, z=\frac{143}{50}$
✗ 3. $x=\frac{137}{150}, y=\frac{31}{30}, z=\frac{143}{50}$
✗ 4. $x=\frac{143}{150}, y=\frac{31}{30}, z=\frac{143}{51}$

Question ID : **264330126543**
Status : **Marked For Review**
Chosen Option : **2**

Q.21 If 2a + b = 10 and 2ab = 9, then one of the values of 2a − b is:

Ans
✓ 1. 8
✗ 2. 4
✗ 3. 6
✗ 4. 10

Question ID : **26433083019**
Status : **Answered**
Chosen Option : **1**

Q.22 In a sale, a shop is giving discount as per the following scheme:
10% discount on clothes, 12% on groceries, 15% on stationery and 20% on footwear.
Anjali bought a packet of tea, a notebook and bathroom sleepers whose marked prices are ₹450, ₹100 and ₹850, respectively. How much amount (in ₹) does she have to pay?

Ans
✗ 1. 1116
✗ 2. 1261
✓ 3. 1161
✗ 4. 1471

Question ID : **264330103326**
Status : **Answered**
Chosen Option : **3**

Q.23 If $x > 1$, and $x^2 + \frac{1}{x^2} = 2\sqrt{5}$, what is the value of $x^4 - \frac{1}{x^4}$?

Ans
✗ 1. $4\sqrt{5}$
✗ 2. $4\sqrt{30}$
✓ 3. $8\sqrt{5}$
✗ 4. $8\sqrt{6}$

Question ID : **264330101341**
Status : **Answered**
Chosen Option : **3**

Q.24 What is the value of $\cos 1^\circ \cdot \cos 2^\circ \cdot \cos 3^\circ \cdots \cos 177^\circ \cdot \cos 178^\circ \cdot \cos 179^\circ$

Ans
✓ 1. 0
✗ 2. 1
✗ 3. $\frac{1}{\sqrt{2}}$
✗ 4. $\frac{1}{2}$

Question ID : **26433080387**
Status : **Answered**
Chosen Option : **1**

Q.25 The present age of a husband and wife is in the ratio 5 : 4. After 6 years their ages will be in the ratio 6 : 5. At the time of their marriage the ratio of their ages was 4 : 3. In how many years ago they were married?

Ans
✗ 1. 8 years
✗ 2. 10 years
✓ 3. 6 years
✗ 4. 4 years

Question ID : **264330129977**
Status : **Answered**
Chosen Option : **3**

Section : **English Language**

Q.1 **Select the most appropriate option that can substitute the underlined segment in the given sentence. If there is no need to substitute it, select 'No substitution required'.**

Ria sits right <u>besides</u> Shimona in the craft class.

Ans
✔ 1. beside
✘ 2. be side
✘ 3. besides to
✘ 4. No substitution required

Question ID : **26433060073**
Status : **Answered**
Chosen Option : **4**

Q.2 **Select the most appropriate ANTONYM of the underlined word in the given sentence.**

The library sessions were <u>conducive</u> for healthy discussions.

Ans
✘ 1. Exclusive
✘ 2. Integrated
✘ 3. Invaluable
✔ 4. Unfavourable

Question ID : **26433073872**
Status : **Answered**
Chosen Option : **4**

Q.3 **Select the option that can be used as a one-word substitute for the underlined part of the given sentence.**

Dogs are known for possession of <u>the quality of being faithful</u>.

Ans
✘ 1. honesty
✘ 2. genuineness
✘ 3. creditability
✔ 4. fidelity

Question ID : **26433072479**
Status : **Answered**
Chosen Option : **1**

Q.4 **Select the sentence that has the most appropriate meaning of the given idiom.**

Kill two birds with one stone

Ans
✘ 1. Today's fishing session was a success as both the fishermen were working together.
✘ 2. He was so unlucky that he never won a single coin toss in the entire tournament.
✔ 3. Maya decided to clean the house but at the end of the day, she realised it was a great workout.
✘ 4. He ruined his chances of getting into college as he got distracted while studying for two different entrance tests and not perfecting even a single one.

Question ID : **26433089734**
Status : **Answered**
Chosen Option : **3**

Q.5 **Select the most appropriate option to fill in the blank.**

_____ being an officer, he lives in a very tiny apartment.

Ans
- ✗ 1. Except
- ✓ 2. Despite
- ✗ 3. Instead
- ✗ 4. Unlike

Question ID : **26433060982**
Status : **Answered**
Chosen Option : **2**

Q.6 **Select the option that expresses the given sentence in direct speech.**
The ticket collector asked the passengers where their tickets were.

Ans
- ✗ 1. The ticket collector said to the passengers, “Where your tickets were?”
- ✗ 2. The ticket collector said to the passengers, “Where were your tickets?”
- ✗ 3. The ticket collector demanded the passengers, “Show me your tickets”
- ✓ 4. The ticket collector said to the passengers, “Where are your tickets?”

Question ID : **264330132827**
Status : **Answered**
Chosen Option : **4**

Q.7 **Select the correct indirect narration of the given sentence.**
He said to me, “My phone is switched off.”

Ans
- ✓ 1. He told me that his phone was switched off.
- ✗ 2. He told me that our phone had switch off.
- ✗ 3. He told me that his phone was switch off.
- ✗ 4. He told me that my phone was switched off.

Question ID : **264330132786**
Status : **Answered**
Chosen Option : **1**

Q.8 **Select the most appropriate synonym for the highlighted word.**
There were a plethora of options available to the applicant.

Ans
- ✗ 1. destructive
- ✗ 2. recess
- ✓ 3. excess
- ✗ 4. insufficient

Question ID : **264330120719**
Status : **Answered**
Chosen Option : **3**

Q.9 **The following sentence has been split into four segments. Identify the segment that contains a grammatical error.**

Kids learn / a lot by / their / school activities and homework.

Ans
- ✗ 1. Kids learn
- ✗ 2. school activities and homework.
- ✗ 3. their
- ✓ 4. a lot by

Question ID : **26433096146**
Status : **Answered**
Chosen Option : **4**

Q.10 Select the most appropriate ANTONYM of the underlined word in the following sentence.

Suraj has always shown a willingness to accept and respect the differences in others' lives with impartiality and avoid prejudice.

Ans
1. Willingness
2. Impartiality
3. Avoid
4. Differences

Question ID : **26433073642**
Status : **Answered**
Chosen Option : **2**

Q.11 Select the grammatically correct sentence.

A.I would like to spend an evening near pool with a cup of coffee.
B.I would like to spend an evening near pool with cup of coffee.
C.I would like to spend a evening near a pool with a cup of coffee.
D.I would like to spend an evening near a pool with a cup of coffee.

Ans
1. C
2. D
3. B
4. A

Question ID : **26433073536**
Status : **Answered**
Chosen Option : **2**

Q.12 Select the most appropriate option to fill in the blank.
That night the dinner was special, and the _____ himself came out to read out the menu list.

Ans
1. servant
2. public
3. guest
4. chef

Question ID : **26433098880**
Status : **Answered**
Chosen Option : **4**

Q.13 Select the most appropriate meaning of the given idiom.

A cock and bull story

Ans
1. A story of animals
2. A foolish and concocted story
3. A true story
4. A children's story

Question ID : **26433088140**
Status : **Marked For Review**
Chosen Option : **2**

Q.14 Select the INCORRECTLY spelt word.

Ans
- ✗ 1. Psychic
- ✗ 2. Though
- ✗ 3. Truthfully
- ✓ 4. Suddeness

Question ID : **26433088413**
Status : **Answered**
Chosen Option : **4**

Q.15 Select the option that expresses the given sentence in active voice.
Why was such a letter written by your brother?

Ans
- ✗ 1. Why is your brother writing such a letter?
- ✗ 2. Why has your brother written such a letter?
- ✓ 3. Why did your brother write such a letter?
- ✗ 4. Why your brother wrote such a letter?

Question ID : **264330133302**
Status : **Answered**
Chosen Option : **3**

Comprehension:

In the following passage, some words have been deleted. Read the passage carefully and select the most appropriate option to fill in each blank.
The earliest kind of print technology was developed in China. This was a system of hand (1)_____. From AD 594 onwards, (2)_____ in China were printed by (3)_____ paper, against the inked surface (4)_____ woodblocks. As both sides of (5)_____ thin, porous sheet could not be printed, the traditional Chinese 'accordion book' was folded and stitched at the side.

SubQuestion No : 16

Q.16 Select the most appropriate option for blank number 1.

Ans
- ✗ 1. writing
- ✗ 2. inking
- ✗ 3. reading
- ✓ 4. printing

Question ID : **264330132855**
Status : **Answered**
Chosen Option : **2**

Comprehension:

In the following passage, some words have been deleted. Read the passage carefully and select the most appropriate option to fill in each blank.
The earliest kind of print technology was developed in China. This was a system of hand (1)_____. From AD 594 onwards, (2)_____ in China were printed by (3)_____ paper, against the inked surface (4)_____ woodblocks. As both sides of (5)_____ thin, porous sheet could not be printed, the traditional Chinese 'accordion book' was folded and stitched at the side.

SubQuestion No : 17

Q.17 Select the most appropriate option for blank number 2.

Ans
- ✗ 1. page
- ✓ 2. books
- ✗ 3. paper
- ✗ 4. book

Question ID : **264330132856**
Status : **Answered**
Chosen Option : **2**

Comprehension:

In the following passage, some words have been deleted. Read the passage carefully and select the most appropriate option to fill in each blank.
The earliest kind of print technology was developed in China. This was a system of hand (1)_____. From AD 594 onwards, (2)_____ in China were printed by (3)_____ paper, against the inked surface (4)_____ woodblocks. As both sides of (5)_____ thin, porous sheet could not be printed, the traditional Chinese 'accordion book' was folded and stitched at the side.

SubQuestion No : 18

Q.18 Select the most appropriate option for blank number 3.

Ans
✗ 1. write
✗ 2. rub
✓ 3. rubbing
✗ 4. writing

Question ID : **264330132857**
Status : **Answered**
Chosen Option : **3**

Comprehension:

In the following passage, some words have been deleted. Read the passage carefully and select the most appropriate option to fill in each blank.
The earliest kind of print technology was developed in China. This was a system of hand (1)_____. From AD 594 onwards, (2)_____ in China were printed by (3)_____ paper, against the inked surface (4)_____ woodblocks. As both sides of (5)_____ thin, porous sheet could not be printed, the traditional Chinese 'accordion book' was folded and stitched at the side.

SubQuestion No : 19

Q.19 Select the most appropriate option for blank number 4.

Ans
✓ 1. of
✗ 2. in
✗ 3. by
✗ 4. from

Question ID : **264330132858**
Status : **Answered**
Chosen Option : **1**

Comprehension:

In the following passage, some words have been deleted. Read the passage carefully and select the most appropriate option to fill in each blank.
The earliest kind of print technology was developed in China. This was a system of hand (1)_____. From AD 594 onwards, (2)_____ in China were printed by (3)_____ paper, against the inked surface (4)_____ woodblocks. As both sides of (5)_____ thin, porous sheet could not be printed, the traditional Chinese 'accordion book' was folded and stitched at the side.

SubQuestion No : 20

Q.20 Select the most appropriate option for blank number 5.

Ans
✗ 1. from
✗ 2. by
✗ 3. a
✓ 4. the

Question ID : **264330132859**
Status : **Answered**
Chosen Option : **4**

Comprehension:

Read the given passage and answer the questions that follow.
Satyajit Ray's films are rich in sociological elements which portray themes like faulty social structures, childhood experiences, poverty-stricken India, rural life, complexities in relationships and politics, religion, gender and on. Films like Devi or The Goddess and Mahapurush or The Godman show how religion becomes a breeding ground of superstitions and how the blind faith of people in 'Godmen', without analysing the reality, leave people trapped in the end. In Pather Panchali or Song of the Road, Ray shows how Apu and Durga enjoy their childhood despite their poverty. The innocence and mirth of childhood offers a sharp contrast with the disconsolate faces of other adults in the family who are affected by the present harsh situations. A critique of autocracy is found in his film Hirak Rajar Deshe or In the Country of the Diamond King which is an overall political satire. Although Satyajit Ray's films are deeply rooted in Bengali culture, they have a universal significance, and much of it is perhaps because his film making is heavily inspired by neo-realist principles.

SubQuestion No : 21

Q.21 Which of the following is NOT a theme of any of Satyajit Ray's movies, according to the passage?

Ans
✔ 1. Motivational life stories
✘ 2. Rural life
✘ 3. Faulty social structures
✘ 4. Complexities in relationships

Question ID : **264330134176**
Status : **Not Answered**
Chosen Option : **--**

Comprehension:

Read the given passage and answer the questions that follow.
Satyajit Ray's films are rich in sociological elements which portray themes like faulty social structures, childhood experiences, poverty-stricken India, rural life, complexities in relationships and politics, religion, gender and on. Films like Devi or The Goddess and Mahapurush or The Godman show how religion becomes a breeding ground of superstitions and how the blind faith of people in 'Godmen', without analysing the reality, leave people trapped in the end. In Pather Panchali or Song of the Road, Ray shows how Apu and Durga enjoy their childhood despite their poverty. The innocence and mirth of childhood offers a sharp contrast with the disconsolate faces of other adults in the family who are affected by the present harsh situations. A critique of autocracy is found in his film Hirak Rajar Deshe or In the Country of the Diamond King which is an overall political satire. Although Satyajit Ray's films are deeply rooted in Bengali culture, they have a universal significance, and much of it is perhaps because his film making is heavily inspired by neo-realist principles.

SubQuestion No : 22

Q.22 Which film by Satyajit Ray deals with the theme of autocracy?

Ans
✘ 1. Pather Panchali
✘ 2. Devi
✔ 3. Hirak Rajar Deshe
✘ 4. Mahapurush

Question ID : **264330134173**
Status : **Answered**
Chosen Option : **3**

Comprehension:

Read the given passage and answer the questions that follow.
Satyajit Ray's films are rich in sociological elements which portray themes like faulty social structures, childhood experiences, poverty-stricken India, rural life, complexities in relationships and politics, religion, gender and on. Films like Devi or The Goddess and Mahapurush or The Godman show how religion becomes a breeding ground of superstitions and how the blind faith of people in 'Godmen', without analysing the reality, leave people trapped in the end. In Pather Panchali or Song of the Road, Ray shows how Apu and Durga enjoy their childhood despite their poverty. The innocence and mirth of childhood offers a sharp contrast with the disconsolate faces of other adults in the family who are affected by the present harsh situations. A critique of autocracy is found in his film Hirak Rajar Deshe or In the Country of the Diamond King which is an overall political satire. Although Satyajit Ray's films are deeply rooted in Bengali culture, they have a universal significance, and much of it is perhaps because his film making is heavily inspired by neo-realist principles.

SubQuestion No : 23

Q.23 According to the passage, which of the following was a major inspiration for Satyajit Ray?

Ans
✔ 1. Neo realism
✘ 2. The society
✘ 3. Comics
✘ 4. Early Bengali cinema

Question ID : **264330134174**
Status : **Answered**
Chosen Option : **1**

Comprehension:

Read the given passage and answer the questions that follow.
Satyajit Ray's films are rich in sociological elements which portray themes like faulty social structures, childhood experiences, poverty-stricken India, rural life, complexities in relationships and politics, religion, gender and on. Films like Devi or The Goddess and Mahapurush or The Godman show how religion becomes a breeding ground of superstitions and how the blind faith of people in 'Godmen', without analysing the reality, leave people trapped in the end. In Pather Panchali or Song of the Road, Ray shows how Apu and Durga enjoy their childhood despite their poverty. The innocence and mirth of childhood offers a sharp contrast with the disconsolate faces of other adults in the family who are affected by the present harsh situations. A critique of autocracy is found in his film Hirak Rajar Deshe or In the Country of the Diamond King which is an overall political satire. Although Satyajit Ray's films are deeply rooted in Bengali culture, they have a universal significance, and much of it is perhaps because his film making is heavily inspired by neo-realist principles.

SubQuestion No : 24

Q.24 Which film by Satyajit Ray deals with the portrayal of childhood?

Ans
✔ 1. Pather Panchali
✘ 2. Hirak Rajar Deshe
✘ 3. Mahapurush
✘ 4. Devi

Question ID : **264330134175**
Status : **Answered**
Chosen Option : **1**

Comprehension:

Read the given passage and answer the questions that follow.
Satyajit Ray's films are rich in sociological elements which portray themes like faulty social structures, childhood experiences, poverty-stricken India, rural life, complexities in relationships and politics, religion, gender and on. Films like Devi or The Goddess and Mahapurush or The Godman show how religion becomes a breeding ground of superstitions and how the blind faith of people in 'Godmen', without analysing the reality, leave people trapped in the end. In Pather Panchali or Song of the Road, Ray shows how Apu and Durga enjoy their childhood despite their poverty. The innocence and mirth of childhood offers a sharp contrast with the disconsolate faces of other adults in the family who are affected by the present harsh situations. A critique of autocracy is found in his film Hirak Rajar Deshe or In the Country of the Diamond King which is an overall political satire. Although Satyajit Ray's films are deeply rooted in Bengali culture, they have a universal significance, and much of it is perhaps because his film making is heavily inspired by neo-realist principles.

SubQuestion No : 25

Q.25 According to the passage, how has Mahapurush been translated?

Ans

✗ 1. Great man

✗ 2. The one man

✓ 3. Godman

✗ 4. Great being

Question ID : **264330134172**
Status : **Answered**
Chosen Option : **3**

Phase-XI/2023/Selection Posts and Selection Posts/Ladakh/2023

Roll Number	Selection Post
Candidate Name	Selection Post
Venue Name	Oriental Association For Education And Research
Exam Date	28/06/2023
Exam Time	5:15 PM - 6:15 PM
Subject	Selection Post Matriculation Level

Section : **General Intelligence**

Q.1

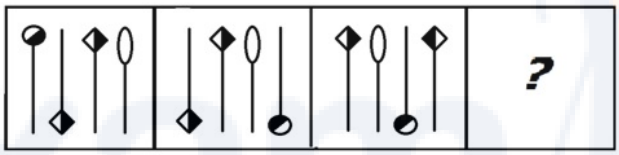

Select the correct figure from the answer figures which would replace the question mark (?).

Ans

✗ 1.
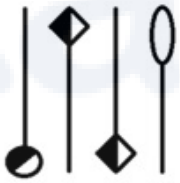

✓ 2.
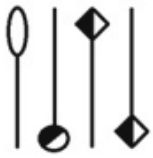

✗ 3.
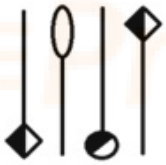

✗ 4.
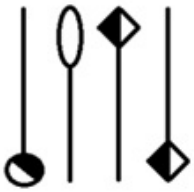

Question ID : **264330143267**
Status : **Answered**
Chosen Option : **2**

Q.2

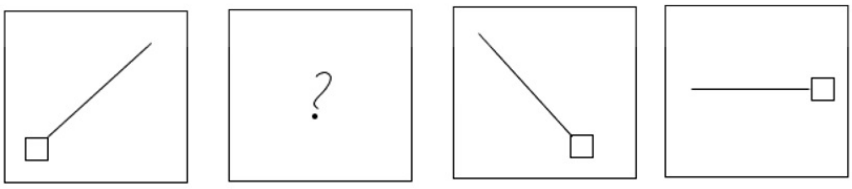

Select the figure that will replace the question mark (?) in the following series.

Ans

✗ 1.

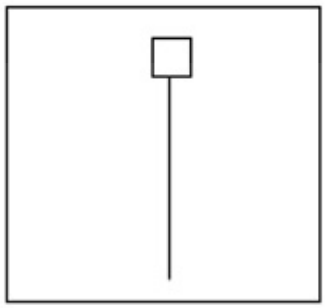

✗ 2.

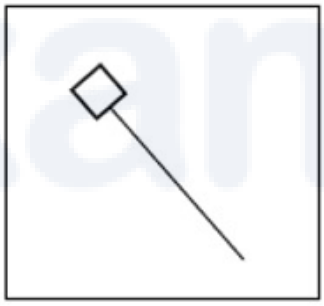

✗ 3.

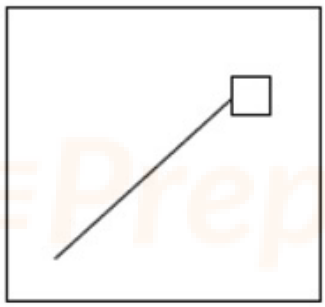

✓ 4.

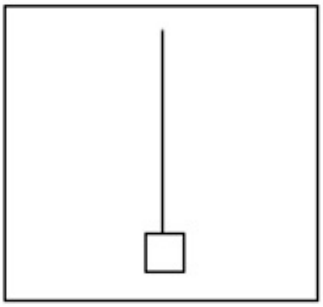

Question ID : **264330143273**
Status : **Answered**
Chosen Option : **4**

Q.3

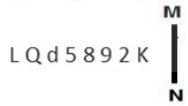

Select the correct mirror image of the given combination when the mirror is placed at MN as shown.

Ans

✗ 1. 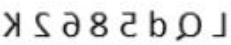

✗ 2. 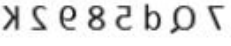

✓ 3. 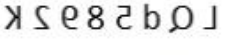

✗ 4. 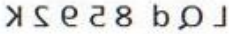

Question ID : **264330143262**
Status : **Answered**
Chosen Option : **3**

Q.4 **Select the option that indicates the correct arrangement of the given words in the order in which they appear in an English dictionary.**
1. Reduce
2. Refer
3. Redress
4. Reedy
5. Redeem

Ans

✗ 1. 5, 1, 4, 3, 2

✗ 2. 4, 3, 5, 2, 1

✓ 3. 5, 3, 1, 4, 2

✗ 4. 4, 5, 1, 2, 3

Question ID : **264330126647**
Status : **Answered**
Chosen Option : **3**

Q.5 **In this question, three statements are given, followed by two conclusions numbered I and II. Assuming the statements to be true, even if they seem to be at variance with commonly known facts, decide which of the conclusions logically follows/follow from the statements.**

Statements:
All candies are gems.
All gems are cakes.
Some cakes are sweets.

Conclusions:
I. All candies are cakes.
II. Some gems are sweets.

Ans

✗ 1. Neither conclusion I nor II follows.

✗ 2. Both conclusions I and II follow.

✗ 3. Only conclusion II follows.

✓ 4. Only conclusion I follows.

Question ID : **26433070377**
Status : **Answered**
Chosen Option : **4**

Q.6 'A # B' means 'A is the father of B'.
'A @ B' means 'A is the brother of B'.
'A & B' means 'A is the husband of B'.
'A % B' means 'A is the mother of B'.
If D # L @ M & N % P @ T, then how is L related to P?

Ans
1. Brother's son
2. Father's brother
3. Father's brother's wife
4. Wife's brother

Question ID : **26433091635**
Status : **Answered**
Chosen Option : **2**

Q.7 Select the correct combination of mathematical signs to sequentially replace the * signs and to balance the given equation.
59 * 11 * 11 * 48 * 1 * 12

Ans
1. –, ÷, +, ×, =
2. –, +, ÷, ×, =
3. +, ÷, –, ×, =
4. ×, –, +, ÷, =

Question ID : **264330142885**
Status : **Answered**
Chosen Option : **3**

Q.8 Select the option that represents the correct order of the given words as they would appear in an English dictionary.

1. Base
2. Barrier
3. Basin
4. Basic
5. Batter
6. Battle

Ans
1. 2, 1, 4, 3, 6, 5
2. 2, 1, 3, 4, 6, 5
3. 2, 4, 3, 6, 5, 1
4. 2, 1, 4, 3, 5, 6

Question ID : **264330142923**
Status : **Answered**
Chosen Option : **4**

Q.9 'A + B' means 'A is the sister of B'.
'A – B' means 'A is the mother of B'.
'A × B' means 'A is the husband of B'.
'A ÷ B' means 'A is the father-in-law of B'.
if U ÷ V – W + X × Y, then which of the following statements is NOT correct?

Ans
1. W is the granddaughter of U.
2. Y is the sister of W .
3. V is the mother of X.
4. W is the sister-in-law of Y.

Question ID : **26433095990**
Status : **Answered**
Chosen Option : **2**

Q.10 Select the option that is related to the third word in the same way as the second word is related to the first word. (The words must be considered as meaningful English words and must NOT be related to each other based on the number of letters/number of consonants/vowels in the word)

Warrior : Battlefield :: Gambler : ?

Ans
1. Field
2. Casino
3. Factory
4. Garage

Question ID : **264330142867**
Status : **Answered**
Chosen Option : **2**

Q.11 In a certain code language, 'CARRY' is written as 'DBSSZ' and 'DELAY' is written as 'EFMBZ'. How will 'FAITH' be written in that language?

Ans
1. GCKVJ
2. HBKUJ
3. GBJUI
4. KCJVI

Question ID : **26433056559**
Status : **Answered**
Chosen Option : **3**

Q.12 Select the option that indicates the correct arrangement of the given words in a logical and meaningful order.
1. Fortnight
2. Year
3. Month
4. Decade
5. Week

Ans
1. 2, 4, 5, 3, 1
2. 4, 2, 3, 1, 5
3. 2, 4, 3, 5, 1
4. 4, 2, 3, 5, 1

Question ID : **264330125996**
Status : **Answered**
Chosen Option : **2**

Q.13 Select the option that is related to the fifth term in the same way as the second term is related to the first term and the fourth term is related to the third term.
CORRECT : ROCRTCE :: WRONGLY : ORWNYLG :: NEUTRAL : ?

Ans
1. RALTNEW
2. UENTLAR
3. LARTUEN
4. ENUTRLA

Question ID : **264330142845**
Status : **Answered**
Chosen Option : **2**

Q.14 Select the option that is related to the fourth term in the same way as the first term is related to the second term and the fifth term is related to the sixth term
7 : 58 :: ? : 370 :: 12 : 153

Ans
1. 18
2. 21
3. 20
4. 19 ✔

Question ID : **26433040802**
Status : **Answered**
Chosen Option : **4**

Q.15 Three statements are given, followed by three conclusions numbered I, II and III. Assuming the statements to be true, even if they seem to be at variance with commonly known facts, decide which of the conclusions logically follow(s) from the statements.

Statements:
All bottles are buildings.
Some buildings are short.
Some short are girls.

Conclusions:
I. Some buildings are bottles.
II. All buildings are short.
III. Some girls are short.

Ans
1. Only conclusions II and III follow
2. Only conclusions I and III follow ✔
3. All the conclusions follow
4. Only conclusions I and II follow

Question ID : **26433092645**
Status : **Answered**
Chosen Option : **2**

Q.16 Select the option that is related to the fourth term in the same way as the first term is related to the second term and the fifth term is related to the sixth term
28 : 841 :: ? : 324 :: 2 : 9

Ans
1. 22
2. 7
3. 19
4. 17 ✔

Question ID : **26433040800**
Status : **Answered**
Chosen Option : **4**

Q.17 Which letter-cluster will replace the question mark (?) and complete the given series?
BIRD, DMTG, ?, HUXM, JYZP

Ans
1. FRVJ
2. FQWJ
3. FQVJ ✔
4. FRWJ

Question ID : **264330142910**
Status : **Answered**
Chosen Option : **3**

Q.18 **Which of the following letter-clusters will replace the question mark (?) in the given series?**
BW, DV, ET, GS, HQ, JP, ?

Ans
✗ 1. JN
✗ 2. MN
✗ 3. LN
✓ 4. KN

Question ID : **26433057204**
Status : **Answered**
Chosen Option : **4**

Q.19 **Select the option that represents the letters that, when sequentially placed from left to right in the blanks below, will complete the letter series.**
_BC_C_A_CDC_AB_D_B

Ans
✓ 1. ADBBBCC
✗ 2. ADBBBCA
✗ 3. DBDBBCC
✗ 4. AABBCCD

Question ID : **26433069624**
Status : **Answered**
Chosen Option : **1**

Q.20 **Select the option that is related to the fifth term in the same way as the second term is related to the first term and the fourth term is related to the third term.**
HISTORY : HIOTSRY :: FEATURE : FEUTARE :: JOURNAL : ?

Ans
✗ 1. JORUNAL
✗ 2. JORNUAL
✓ 3. JONRUAL
✗ 4. JOUNRAL

Question ID : **264330142838**
Status : **Answered**
Chosen Option : **3**

Q.21 Select the correct combination of mathematical signs to sequentially replace the * signs and to balance the given equation.

$\sqrt[4]{256}$ * 9 * 26 * 33 * (18 *2) * (63 * 9)

Ans
✗ 1. ÷, +, =, −, ×, +, ÷
✗ 2. ×, +, −, +, ×, =, ÷
✗ 3. +, −, +, ÷, =, ×, +
✓ 4. ×, +, =, +, ×, −, ÷

Question ID : **26433057656**
Status : **Answered**
Chosen Option : **3**

Q.22 'A # B' means 'A is the brother of B'.
'A @ B' means 'A is the daughter of B'.
'A & B' means 'A is the husband of B'.
'A % B' means 'A is the wife of B'.
If D @ N @ H & Y @ F % V, then how is Y related to D?

Ans
1. Father's sister
2. Mother
3. Husband's mother
4. Mother's mother

Question ID : **264330142906**
Status : **Answered**
Chosen Option : **4**

Q.23 Select the option that is related to the third word in the same way as the second word is related to the first word. (The words must be considered as meaningful English words and must NOT be related to each other based on the number of letters/number of consonants/vowels in the word)

Pen : Write :: Shovel : ?

Ans
1. Scoop
2. Feed
3. Amplify
4. View

Question ID : **264330142868**
Status : **Answered**
Chosen Option : **4**

Q.24 Three Statements are given followed by Three conclusions numbered I, II and III. Assuming the statements to be true, even if they seem to be at variance with commonly known facts, decide which of the conclusions logically follow(s) from the statements.

Statements:
All dogs are cats.
No bat is a cat.
Some rats are bats.

Conclusions:
I. Some cats are rats.
II. Some dogs are bats.
III. No dog is a bat.

Ans
1. Both conclusions I and II follow.
2. Both conclusions I and III follow.
3. Only conclusion I follows.
4. Only conclusion III follows.

Question ID : **264330142875**
Status : **Answered**
Chosen Option : **4**

Q.25 Select the option that represents the letters that, when sequentially placed from left to right in the blanks below, will complete the letter series.

_ T _ OE _ U _ E _ _ O_ _UO

Ans
1. E U T O T U E U
2. E U T U T U E T
3. E U E O T U E T
4. E U T O T U E T

Question ID : **264330142852**
Status : **Answered**
Chosen Option : **4**

Section : **General Awareness**

Q.1 Which of the following statements is INCORRECT about the characteristic features of the Indian Desert?

Ans
1. It is also known as Marusthali.
2. It lies northwest of the Aravalli hills.
3. It receives 250 mm rainfall per year.
4. It has sand dunes.

Question ID : **264330142781**
Status : **Answered**
Chosen Option : **3**

Q.2 In December 2021, who became the 3rd fastest Indian fast bowler to pick up 200 Test wickets?

Ans
1. Ishant Sharma
2. Jasprit Bumrah
3. Bhuvneshwar Kumar
4. Mohammed Shami

Question ID : **264330142689**
Status : **Answered**
Chosen Option : **4**

Q.3 In which of the following states is the Tamu Lachar festival celebrated as the New Year by the Gurung Community?

Ans
1. Goa
2. Assam
3. Sikkim
4. Madhya Pradesh

Question ID : **264330141231**
Status : **Answered**
Chosen Option : **3**

Q.4 In 1948, Ernest Mackay mentioned that in the Harappan city of Lothal, the drains for the drainage system were made of _____ bricks.

Ans
1. red
2. burnt
3. mud
4. sandstone

Question ID : **26433072652**
Status : **Answered**
Chosen Option : **2**

Q.5 In hockey, if the umpire indicates the direction with one arm raised horizontally, it means _____.

Ans
1. Goal scored
2. Bully
3. Timing
4. Free hit

Question ID : **26433054701**
Status : **Answered**
Chosen Option : **4**

Q.6 Who among the following social reformers of British India is known as Lokhitwadi?

Ans
1. Balshastri Jambhekar
2. Daboda Pandurang
3. Gopal Ganesh Agarkar
4. Gopal Hari Deshmukh

Question ID : **26433065570**
Status : **Not Answered**
Chosen Option : **--**

Q.7 The _____ is an embryonic midline structure common to all members of the phylum Chordata that serves as a source of midline signals to surrounding tissues and as a major skeletal element of the developing embryo.

Ans
1. notochord
2. nerve cord
3. tail fin
4. anus

Question ID : **264330142713**
Status : **Not Answered**
Chosen Option : **--**

Q.8 Which of the following is NOT an example of a minor industrial region of India?

Ans
1. Ambala-Amritsar region
2. Durg-Raipur region
3. Hugli region
4. Northern Malabar region

Question ID : **264330142798**
Status : **Answered**
Chosen Option : **2**

Q.9 **Who among the following was conferred with the Major Dhyan Chand Khel Ratna Award 2021?**

Ans
✔ 1. Pramod Bhagat
✘ 2. Sharad Kumar
✘ 3. Harvinder Singh
✘ 4. Amit Rohidas

Question ID : **26433072906**
Status : **Answered**
Chosen Option : **1**

Q.10 **Hideki Yukawa, who received the Nobel Prize in 1949, is well known for which discovery?**

Ans
✘ 1. Thermal ionization
✘ 2. Cascade process of cosmic radiation
✔ 3. Theory of nuclear forces
✘ 4. Measurement of electronic charge

Question ID : **264330142737**
Status : **Not Answered**
Chosen Option : **--**

Q.11 **Which Indian state launched the CLAP Mission on 2nd October 2021?**

Ans
✘ 1. Arunachal Pradesh
✘ 2. Uttar Pradesh
✔ 3. Andhra Pradesh
✘ 4. Himachal Pradesh

Question ID : **26433086870**
Status : **Not Answered**
Chosen Option : **--**

Q.12 **Who among the following won the 'World Choreography Award 2020' ?**

Ans
✘ 1. Geeta Kapoor
✘ 2. Prabhu Deva
✔ 3. Suresh Mukund
✘ 4. Farah Khan

Question ID : **26433097102**
Status : **Answered**
Chosen Option : **3**

Q.13 **Who among the following has been credited with taking the shehnai from the marriage mandap to the concert hall?**

Ans
✘ 1. Ali Ahmed Hussain Khan
✔ 2. Ustad Bismillah Khan
✘ 3. Rajendra Prasanna
✘ 4. Anant Lal

Question ID : **264330141394**
Status : **Answered**
Chosen Option : **2**

Q.14 In which year did the Election Commission of India for the first time in its history become multimember body?

Ans
1. 2004
2. 2014
3. 1995
4. 1989

Question ID : **264330114492**
Status : **Not Answered**
Chosen Option : **--**

Q.15 Raichur doab, the land between Krishna and Tungabhadra was a reason of conflict between the kings of Vijayanagar and _____.

Ans
1. Malwa
2. Golconda
3. Bahamani
4. Bengal

Question ID : **26433081942**
Status : **Answered**
Chosen Option : **3**

Q.16 Who among the following announced the 'Sushma Swaraj Award' for women in the state budget in 2022?

Ans
1. Ashok Gehlot
2. Yogi Adityanath
3. Manohar Lal Khattar
4. Amarinder Singh

Question ID : **26433061838**
Status : **Not Answered**
Chosen Option : **--**

Q.17 Pottery was first traceable to which period of ancient Indian history?

Ans
1. Chalcolithic
2. Palaeolithic
3. Neolithic
4. Mesolithic

Question ID : **264330108991**
Status : **Answered**
Chosen Option : **1**

Q.18 As per the 2011 Census, what percentage of the total population in India lives in rural areas?

Ans
1. 68.8%
2. 58.8%
3. 66.8%
4. 67.8%

Question ID : **264330142775**
Status : **Not Answered**
Chosen Option : **--**

Q.19 Which is a multicellular filamentous green alga consisting of thin unbranched chains of cylindrical cells and found in floating masses near the surface of streams and ponds?

Ans
1. Ectocarpus
2. Laminaria
3. Spirogyra
4. Chlorella

Question ID : **264330142711**
Status : **Not Attempted and Marked For Review**
Chosen Option : **--**

Q.20 Surupa Sen is a famous _____ dancer.

Ans
1. Kathak
2. Kathakali
3. Odissi
4. Bharatanatyam

Question ID : **264330141228**
Status : **Not Answered**
Chosen Option : **--**

Q.21 'How I Became a Hindu' is an autobiography of _____.

Ans
1. Paramahansa Yogananda
2. Kiran Bedi
3. Kamala Surayya
4. Sita Ram Goel

Question ID : **264330141362**
Status : **Answered**
Chosen Option : **4**

Q.22 'Dzongkha' is the official language of which country?

Ans
1. Myanmar
2. Maldives
3. Bangladesh
4. Bhutan

Question ID : **264330113310**
Status : **Not Answered**
Chosen Option : **--**

Q.23 Some of Swami Dayanand's followers started a network of schools and colleges called D.A.V. What does 'A' stand for in D.A.V.?

Ans
1. Author
2. Angel
3. Anglo
4. Accept

Question ID : **26433082080**
Status : **Answered**
Chosen Option : **3**

Q.24 **Which form of government is established by the Constitution of India both, at the centre and states?**

Ans
✔ 1. Parliamentary
✘ 2. Socialist
✘ 3. Confederal
✘ 4. Presidential

Question ID : **26433086772**
Status : **Answered**
Chosen Option : **2**

Q.25 **What type of climate occurs along the west coast of continents in subtropical latitudes between 30°-40° latitudes, covering Central California, Central Chile along the coast in South East and South Western Australia?**

Ans
✘ 1. Subtropical steppe climate
✘ 2. Humid subtropical climate
✔ 3. Mediterranean climate
✘ 4. Marine west coast climate

Question ID : **264330142720**
Status : **Not Answered**
Chosen Option : **--**

Section : **Quantitative Aptitude**

Q.1 **The third proportional to 12 and 36 is:**

Ans
✘ 1. 96
✘ 2. 36
✘ 3. 12
✔ 4. 108

Question ID : **26433073021**
Status : **Answered**
Chosen Option : **4**

Q.2 **A man sells a bicycle for ₹990 at a loss of 10%. At what price (in ₹) should he sell the bicycle to earn a profit of 24%?**

Ans
✘ 1. 1,640
✘ 2. 1,664
✔ 3. 1,364
✘ 4. 1,380

Question ID : **264330142588**
Status : **Answered**
Chosen Option : **3**

Q.3 **What annual payment (in ₹) will discharge a debt of ₹1,500 in 10 years at 5% per annum simple interest? (Correct to two decimal places)**

Ans
✘ 1. 111.44
✔ 2. 122.44
✘ 3. 123.44
✘ 4. 125.44

Question ID : **264330102357**
Status : **Answered**
Chosen Option : **3**

Q.4 **If by selling 12 textbooks, a seller earns profit equal to the selling price of 4 textbooks, what is his percentage profit?**

Ans

✗ 1. 25%

✓ 2. 50%

✗ 3. $16\frac{2}{3}\%$

✗ 4. 30%

Question ID : **26433082678**
Status : **Answered**
Chosen Option : **2**

Q.5 **Total savings of X and Y is 40% of their total income. Their average expenditure is ₹21,000. What is the total salary of X and Y?**

Ans

✗ 1. ₹55,000

✗ 2. ₹65,000

✗ 3. ₹60,000

✓ 4. ₹70,000

Question ID : **26433081557**
Status : **Answered**
Chosen Option : **4**

Q.6 A spherical ball of diameter 8 cm is cut into two equal parts. The curved area of one such part has to be painted with green colour, while the other part has to be painted with red colour. The bases of both the hemispheres are to be painted with blue colour. The cost of painting with blue is ₹2 / cm^2, while the cost of painting the curved area is ₹3 / cm^2. What will be the cost (in ₹) of painting the hemispheres?
Take $\pi = 3.14$

Ans

✗ 1. ₹451.92

✗ 2. ₹492.92

✓ 3. ₹803.84

✗ 4. ₹401.92

Question ID : **26433081652**
Status : **Answered**
Chosen Option : **3**

Q.7 **The monthly income of Anvita was ₹28,500 and her monthly expenditure was ₹22,500. Next year her income increased by 16% and her expenditure increased by 10%. Find the percentage increase in her savings.**

Ans

✗ 1. 35.5 Percent

✗ 2. 35.8 Percent

✓ 3. 38.5 Percent

✗ 4. 21.05 Percent

Question ID : **26433074334**
Status : **Answered**
Chosen Option : **3**

Q.8 A shopkeeper sold an article at 25% profit. On selling it for ₹225 more he would get a profit of 40%. The cost price of the article was:

Ans
1. ₹1,350
2. ₹1,800
3. ₹1,500
4. ₹1,200

Question ID : **26433087359**
Status : **Answered**
Chosen Option : **3**

Q.9 Find the average of first 38 natural numbers.

Ans
1. 16.5
2. 19.5
3. 20.5
4. 19

Question ID : **264330102319**
Status : **Answered**
Chosen Option : **2**

Q.10 The average of four numbers was 44. With the inclusion of a fifth number, y, the new average dropped to 42. What is the value of y?

Ans
1. 36
2. 34
3. 32
4. 40

Question ID : **264330103237**
Status : **Answered**
Chosen Option : **2**

Q.11 A solid iron sphere of radius 21 cm is melted down into a cone of height 84 cm. What will be the radius of the cone ?

Ans
1. 24 cm
2. 28 cm
3. 32 cm
4. 21 cm

Question ID : **264330142754**
Status : **Answered**
Chosen Option : **4**

Q.12 Find the mean proportional of $\frac{625}{2401}$ and $\frac{49}{25}$.

Ans
1. $\frac{25}{49}$
2. $\frac{49}{25}$
3. $\frac{5}{7}$
4. $\frac{7}{5}$

Question ID : **264330103409**
Status : **Answered**
Chosen Option : **3**

Q.13 It takes 4 hours to go from Delhi to Chandigarh at an average speed of 60 km/h. How long it will take a person to go from Delhi to Chandigarh at an average speed of 50 km/h?

Ans
1. 4 hours 40 minutes
2. 4 hours 30 minutes
3. 4 hours 48 minutes
4. 5 hours

Question ID : **264330142277**
Status : **Answered**
Chosen Option : **3**

Q.14 If a : b : c = 4 : 7 : 9 and b : c : d = 28 : 36 : 21, then a : b : c : d is:

Ans
1. 12 : 21 : 27 : 17
2. 16 : 28 : 36 : 21
3. 8 : 14 : 18 : 21
4. 4 : 7 : 9 : 11

Question ID : **264330142256**
Status : **Answered**
Chosen Option : **2**

Q.15 What is the net discount for two successive discounts of 15% and 35%?

Ans
1. 50%
2. 44.75%
3. 44.57%
4. 25%

Question ID : **264330122074**
Status : **Answered**
Chosen Option : **2**

Q.16 **Medha covers 81 km at a speed of 27 km/h by bike, 12 km at a speed of 6 km/h by bicycle, and another 270 km at a speed of 45 km/h by car. Find her average speed for the whole journey.**

Ans
✔ 1. 33 km/h
✘ 2. 36 km/h
✘ 3. 34 km/h
✘ 4. 35 km/h

Question ID : **264330142246**
Status : **Answered**
Chosen Option : **1**

Q.17 **The number 974581297426 is divisible by:**

Ans
✘ 1. 6
✔ 2. 11
✘ 3. 4
✘ 4. 9

Question ID : **264330126162**
Status : **Answered**
Chosen Option : **2**

Q.18
Find the simple interest on ₹1,35,000 at $6\frac{3}{4}$% per annum for 6 years.

Ans
✘ 1. ₹54,575
✔ 2. ₹54,675
✘ 3. ₹54,475
✘ 4. ₹54,875

Question ID : **264330142244**
Status : **Answered**
Chosen Option : **2**

Q.19 **15 men can complete a work in 15 days, whereas it takes 18 women to complete the work in 15 days. In how many days will 20 men and 9 women, together, complete the work? (Rounded off to complete number of days.)**

Ans
✔ 1. 8
✘ 2. 15
✘ 3. 12
✘ 4. 5

Question ID : **26433092029**
Status : **Answered**
Chosen Option : **1**

Q.20 **Rajesh marks his goods 30% above the cost price but allows a 12% discount for cash payment. If he sells the goods for ₹3,500, find his cost price (up to one place of decimal).**

Ans
✘ 1. ₹3,090.5
✘ 2. ₹3,095.9
✘ 3. ₹3,054.9
✔ 4. ₹3,059.4

Question ID : **26433099035**
Status : **Answered**
Chosen Option : **4**

Q.21 A person covers 11 km at a speed of 3 km/h, 21 km at a speed of 5 km/h and 37 km at a speed of 10 km/h. Find the average speed for the entire journey.

Ans

✔ 1. $5\frac{335}{347}$ km/h

✘ 2. $5\frac{235}{247}$ km/h

✘ 3. $5\frac{347}{335}$ km/h

✘ 4. $5\frac{135}{347}$ km/h

Question ID : **26433074221**
Status : **Answered**
Chosen Option : **1**

Q.22 Ravi borrowed ₹1,380 from a bank which he repaid in 6 years at the rate of 6% per annum simple interest. If payment was made in six equal instalment, then each instalment was:

Ans

✘ 1. ₹220

✔ 2. ₹200

✘ 3. ₹180

✘ 4. ₹190

Question ID : **26433099599**
Status : **Answered**
Chosen Option : **2**

Q.23 Which of the following numbers is divisible by 120?

Ans

✔ 1. 170280

✘ 2. 140240

✘ 3. 156200

✘ 4. 170360

Question ID : **264330142591**
Status : **Answered**
Chosen Option : **1**

Q.24 If in an examination, the marks obtained by Rohan is 36% less than that of Pawan, then marks obtained by Pawan is how much percentage more than the marks obtained by Rohan?

Ans

✘ 1. 26.47%

✘ 2. 63.25%

✔ 3. 56.25%

✘ 4. 52.47%

Question ID : **26433063681**
Status : **Answered**
Chosen Option : **3**

Q.25 13 men can complete a work in 7 days. After 3 days, 4 more men joined them. How many days will they now take to complete the remaining work?

Ans

✗ 1. $3\frac{4}{17}$ days

✗ 2. $3\frac{3}{17}$ days

✗ 3. $3\frac{2}{17}$ days

✓ 4. $3\frac{1}{17}$ days

Question ID : **264330142250**
Status : **Answered**
Chosen Option : **4**

Section : **English Language**

Q.1 Select the most appropriate option to fill in the blank.

A fire _____ out in the basement of the house.

Ans

✓ 1. broke

✗ 2. breaking

✗ 3. burned

✗ 4. burnt

Question ID : **26433060084**
Status : **Answered**
Chosen Option : **1**

Q.2 Select the option that expresses the given sentence in active voice.
The gardening is done by Anil.

Ans

✗ 1. Anil had been done the gardening

✓ 2. Anil does the gardening

✗ 3. Anil is be done the gardening

✗ 4. Anil been done the gardening

Question ID : **264330132873**
Status : **Answered**
Chosen Option : **2**

Q.3 Select the most appropriate option to fill in the blank.

The weather report shows the _____ of rainfall.

Ans

✗ 1. tranquillity

✗ 2. mobility

✗ 3. validity

✓ 4. probability

Question ID : **26433060086**
Status : **Answered**
Chosen Option : **4**

Q.4 **Select the correct direct narration of the given sentence.**
They said that they would go the next day.

Ans
✔ 1. They said, "We will go tomorrow."
✘ 2. They said, "I will have went tomorrow."
✘ 3. They said, "I would go tomorrow."
✘ 4. They said, "We will be go tomorrow."

Question ID : **264330132788**
Status : **Answered**
Chosen Option : **1**

Q.5 **Select the most appropriate option that can substitute the underlined segment in the given sentence. If there is no need to substitute it, select 'No substitution'.**

For a little while Binod was the media's <u>blue-eyed boy</u>.

Ans
✔ 1. No substitution
✘ 2. blue-shirt boy
✘ 3. green-eyed boy
✘ 4. big-name boy

Question ID : **26433087931**
Status : **Answered**
Chosen Option : **1**

Q.6 **Choose the most appropriate ANTONYM of the underlined word in the given sentence.**

The <u>melancholy</u> song brought tears to my eyes.

Ans
✘ 1. Seclusion
✔ 2. Ecstasy
✘ 3. Tremendousness
✘ 4. Aesthetic

Question ID : **26433071838**
Status : **Answered**
Chosen Option : **3**

Q.7 **Select the option that can be used as a one-word substitute for the given group of words.**

The supervisor in the examination hall.

Ans
✘ 1. Teacher
✘ 2. Monitor
✘ 3. Principal
✔ 4. Invigilator

Question ID : **26433060102**
Status : **Answered**
Chosen Option : **4**

Q.8 Select the INCORRECTLY spelt word.

Ans
✔ 1. Corporeale
✘ 2. Diminutives
✘ 3. Credulous
✘ 4. Sagacious

Question ID : **26433060196**
Status : **Answered**
Chosen Option : **1**

Q.9 Select the most appropriate meaning of the given idiom.

To go down in flames

Ans
✘ 1. To burn completely
✘ 2. To take risks whole heartedly
✔ 3. To fail miserably at something
✘ 4. To mend permanently

Question ID : **26433091742**
Status : **Answered**
Chosen Option : **3**

Q.10 Select the most appropriate ANTONYM of the given word.

Humane

Ans
✘ 1. cordial
✔ 2. merciless
✘ 3. forgiving
✘ 4. generous

Question ID : **26433059804**
Status : **Answered**
Chosen Option : **2**

Q.11 Select the most appropriate meaning of the given idiom.

Ruffle someone's feathers

Ans
✘ 1. Be relaxed and in control
✘ 2. Do something very easily
✘ 3. Make more of an effort
✔ 4. Make someone annoyed

Question ID : **264330132896**
Status : **Answered**
Chosen Option : **4**

Q.12 Select the most appropriate meaning of the underlined idiom.

Those were only <u>crocodile tears</u>.

Ans
✘ 1. Mild regret
✘ 2. Very gloomy
✔ 3. Pretended sadness
✘ 4. A weeping sign

Question ID : **26433088143**
Status : **Answered**
Chosen Option : **3**

Q.13 Select the INCORRECTLY spelt word.

Ans
1. Impious
2. Renonce
3. Admirable
4. Cautious

Question ID : **26433087935**
Status : **Answered**
Chosen Option : **2**

Q.14 Select the INCORRECTLY spelt word.

Ans
1. Longevity
2. Leftinant
3. Ludicrous
4. Location

Question ID : **26433088537**
Status : **Not Attempted and Marked For Review**
Chosen Option : **--**

Q.15 Select the most appropriate option to fill in the blank.

Rome grew from a small town on the Tiber River in central Italy into a _____ empire that ultimately embraced England.

Ans
1. vast
2. voluminous
3. bountiful
4. lofty

Question ID : **26433060958**
Status : **Answered**
Chosen Option : **1**

Comprehension:

In the following passage, some words have been deleted. Read the passage carefully and select the most appropriate option to fill in each blank.

Shark Tank has struck a chord with the aspiring, hardworking people who have a (1)_____ and a stake in India's future in a very short period since its (2)_____. What is particularly exciting to observe are the stories from across India (3)_____centre stage to carve out their individuality via entrepreneurial (4)_____. The Sharks have made incredible (5)_____ with new ventures ranging from gadget start-ups to food firms.

SubQuestion No : 16

Q.16 Select the most appropriate option to fill in blank number 1.

Ans
1. vision
2. priority
3. perception
4. consistency

Question ID : **26433096168**
Status : **Answered**
Chosen Option : **1**

Comprehension:

In the following passage, some words have been deleted. Read the passage carefully and select the most appropriate option to fill in each blank.

Shark Tank has struck a chord with the aspiring, hardworking people who have a (1)_____ and a stake in India's future in a very short period since its (2)_____. What is particularly exciting to observe are the stories from across India (3)_____centre stage to carve out their individuality via entrepreneurial (4)_____. The Sharks have made incredible (5)_____ with new ventures ranging from gadget start-ups to food firms.

SubQuestion No : 17

Q.17 Select the most appropriate option to fill in blank number 2.

Ans
✗ 1. birth
✓ 2. debut
✗ 3. departure
✗ 4. formation

Question ID : **26433096169**
Status : **Answered**
Chosen Option : **4**

Comprehension:

In the following passage, some words have been deleted. Read the passage carefully and select the most appropriate option to fill in each blank.

Shark Tank has struck a chord with the aspiring, hardworking people who have a (1)_____ and a stake in India's future in a very short period since its (2)_____. What is particularly exciting to observe are the stories from across India (3)_____centre stage to carve out their individuality via entrepreneurial (4)_____. The Sharks have made incredible (5)_____ with new ventures ranging from gadget start-ups to food firms.

SubQuestion No : 18

Q.18 Select the most appropriate option to fill in blank number 3.

Ans
✗ 1. gratifying
✗ 2. measuring
✓ 3. taking
✗ 4. reinventing

Question ID : **26433096170**
Status : **Answered**
Chosen Option : **3**

Comprehension:

In the following passage, some words have been deleted. Read the passage carefully and select the most appropriate option to fill in each blank.

Shark Tank has struck a chord with the aspiring, hardworking people who have a (1)_____ and a stake in India's future in a very short period since its (2)_____. What is particularly exciting to observe are the stories from across India (3)_____centre stage to carve out their individuality via entrepreneurial (4)_____. The Sharks have made incredible (5)_____ with new ventures ranging from gadget start-ups to food firms.

SubQuestion No : 19

Q.19 Select the most appropriate option to fill in blank number 4.

Ans
✗ 1. integrity
✓ 2. enthusiasm
✗ 3. collaboration
✗ 4. limitation

Question ID : **26433096171**
Status : **Answered**
Chosen Option : **2**

Comprehension:

In the following passage, some words have been deleted. Read the passage carefully and select the most appropriate option to fill in each blank.

Shark Tank has struck a chord with the aspiring, hardworking people who have a (1)_____ and a stake in India's future in a very short period since its (2)_____. What is particularly exciting to observe are the stories from across India (3)_____centre stage to carve out their individuality via entrepreneurial (4)_____. The Sharks have made incredible (5)_____ with new ventures ranging from gadget start-ups to food firms.

SubQuestion No : 20

Q.20 Select the most appropriate option to fill in blank number 5.

Ans
✔ 1. agreements
✘ 2. promises
✘ 3. accounts
✘ 4. association

Question ID : **26433096172**
Status : **Answered**
Chosen Option : **1**

Comprehension:

Read the given passage and answer the questions that follow.
When it comes to nutrition, 'power foods' are those with a high concentration of nutrients, such fibre and potassium. A growing number of fitness trainers advise their customers to include these items in their regular diets in order to boost muscle growth. Power foods can be incorporated into your diet in a variety of ways. Of course, careful preparation, the use of season-fresh items and identifying your preferred flavour among power meals are the keys to enjoying these dishes.
Even if you're not a gourmet cook, you may find some of the best power food combos in your own pantry. Onions and chickpeas are an excellent pairing. In order for the body to deliver oxygen to all of its numerous parts, it needs iron. The symptoms of an iron deficiency include anaemia, fatigue, mental fog and exhaustion.
Bananas and yoghurt are another popular power food pairing. After a long football game, this is the ideal post-game snack. Exercising reduces blood sugar by reducing the amount of glucose in the bloodstream. Yoghurt is rich in protein and bananas are rich in carbohydrates, both of which aid in refuelling and preventing muscular stiffness after a workout.
Green tea is the best source of catechins, antioxidants that can protect cells from oxidative damage, in the beverage market. Adding a squeeze of lemon to green tea, say Purdue University researchers, increases the body's ability to absorb catechins. So, the next time you have friends around, serve them iced green tea with mint and lemon juice in a pitcher.

SubQuestion No : 21

Q.21 Who says that adding a squeeze of lemon to green tea increases the body's ability to absorb catechins?

Ans
✘ 1. Western Cape University researchers
✔ 2. Purdue University researchers
✘ 3. Harvard University researchers
✘ 4. Kentucky University researchers

Question ID : **264330102436**
Status : **Answered**
Chosen Option : **2**

Comprehension:

Read the given passage and answer the questions that follow.
When it comes to nutrition, 'power foods' are those with a high concentration of nutrients, such fibre and potassium. A growing number of fitness trainers advise their customers to include these items in their regular diets in order to boost muscle growth. Power foods can be incorporated into your diet in a variety of ways. Of course, careful preparation, the use of season-fresh items and identifying your preferred flavour among power meals are the keys to enjoying these dishes.
Even if you're not a gourmet cook, you may find some of the best power food combos in your own pantry. Onions and chickpeas are an excellent pairing. In order for the body to deliver oxygen to all of its numerous parts, it needs iron. The symptoms of an iron deficiency include anaemia, fatigue, mental fog and exhaustion.
Bananas and yoghurt are another popular power food pairing. After a long football game, this is the ideal post-game snack. Exercising reduces blood sugar by reducing the amount of glucose in the bloodstream. Yoghurt is rich in protein and bananas are rich in carbohydrates, both of which aid in refuelling and preventing muscular stiffness after a workout.
Green tea is the best source of catechins, antioxidants that can protect cells from oxidative damage, in the beverage market. Adding a squeeze of lemon to green tea, say Purdue University researchers, increases the body's ability to absorb catechins. So, the next time you have friends around, serve them iced green tea with mint and lemon
juice in a pitcher.

SubQuestion No : 22

Q.22 Identify the central theme of the passage.

Ans
✔ 1. Food and lifestyle
✘ 2. Impact of consuming green tea
✘ 3. Maintenance of unhealthy food habits
✘ 4. Usefulness of bananas and yoghurt

Question ID : **264330102435**
Status : **Answered**
Chosen Option : **1**

Comprehension:

Read the given passage and answer the questions that follow.
When it comes to nutrition, 'power foods' are those with a high concentration of nutrients, such fibre and potassium. A growing number of fitness trainers advise their customers to include these items in their regular diets in order to boost muscle growth. Power foods can be incorporated into your diet in a variety of ways. Of course, careful preparation, the use of season-fresh items and identifying your preferred flavour among power meals are the keys to enjoying these dishes.
Even if you're not a gourmet cook, you may find some of the best power food combos in your own pantry. Onions and chickpeas are an excellent pairing. In order for the body to deliver oxygen to all of its numerous parts, it needs iron. The symptoms of an iron deficiency include anaemia, fatigue, mental fog and exhaustion.
Bananas and yoghurt are another popular power food pairing. After a long football game, this is the ideal post-game snack. Exercising reduces blood sugar by reducing the amount of glucose in the bloodstream. Yoghurt is rich in protein and bananas are rich in carbohydrates, both of which aid in refuelling and preventing muscular stiffness after a workout.
Green tea is the best source of catechins, antioxidants that can protect cells from oxidative damage, in the beverage market. Adding a squeeze of lemon to green tea, say Purdue University researchers, increases the body's ability to absorb catechins. So, the next time you have friends around, serve them iced green tea with mint and lemon
juice in a pitcher.

SubQuestion No : 23

Q.23 Identify a suitable title for the passage.

Ans
✘ 1. Food Choices
✘ 2. Foods for Enjoyment
✘ 3. Easy to Prepare Snacks
✔ 4. Foods for Fitness

Question ID : **264330102434**
Status : **Answered**
Chosen Option : **4**

Comprehension:

Read the given passage and answer the questions that follow.
When it comes to nutrition, 'power foods' are those with a high concentration of nutrients, such fibre and potassium. A growing number of fitness trainers advise their customers to include these items in their regular diets in order to boost muscle growth. Power foods can be incorporated into your diet in a variety of ways. Of course, careful preparation, the use of season-fresh items and identifying your preferred flavour among power meals are the keys to enjoying these dishes.
Even if you're not a gourmet cook, you may find some of the best power food combos in your own pantry. Onions and chickpeas are an excellent pairing. In order for the body to deliver oxygen to all of its numerous parts, it needs iron. The symptoms of an iron deficiency include anaemia, fatigue, mental fog and exhaustion.
Bananas and yoghurt are another popular power food pairing. After a long football game, this is the ideal post-game snack. Exercising reduces blood sugar by reducing the amount of glucose in the bloodstream. Yoghurt is rich in protein and bananas are rich in carbohydrates, both of which aid in refuelling and preventing muscular stiffness after a workout.
Green tea is the best source of catechins, antioxidants that can protect cells from oxidative damage, in the beverage market. Adding a squeeze of lemon to green tea, say Purdue University researchers, increases the body's ability to absorb catechins. So, the next time you have friends around, serve them iced green tea with mint and lemon
juice in a pitcher.

SubQuestion No : 24

Q.24 Identify the tone of the passage.

Ans
✗ 1. Deductive
✓ 2. Informative
✗ 3. Imperative
✗ 4. Assertive

Question ID : **264330102437**
Status : **Answered**
Chosen Option : **2**

Comprehension:

Read the given passage and answer the questions that follow.
When it comes to nutrition, 'power foods' are those with a high concentration of nutrients, such fibre and potassium. A growing number of fitness trainers advise their customers to include these items in their regular diets in order to boost muscle growth. Power foods can be incorporated into your diet in a variety of ways. Of course, careful preparation, the use of season-fresh items and identifying your preferred flavour among power meals are the keys to enjoying these dishes.
Even if you're not a gourmet cook, you may find some of the best power food combos in your own pantry. Onions and chickpeas are an excellent pairing. In order for the body to deliver oxygen to all of its numerous parts, it needs iron. The symptoms of an iron deficiency include anaemia, fatigue, mental fog and exhaustion.
Bananas and yoghurt are another popular power food pairing. After a long football game, this is the ideal post-game snack. Exercising reduces blood sugar by reducing the amount of glucose in the bloodstream. Yoghurt is rich in protein and bananas are rich in carbohydrates, both of which aid in refuelling and preventing muscular stiffness after a workout.
Green tea is the best source of catechins, antioxidants that can protect cells from oxidative damage, in the beverage market. Adding a squeeze of lemon to green tea, say Purdue University researchers, increases the body's ability to absorb catechins. So, the next time you have friends around, serve them iced green tea with mint and lemon
juice in a pitcher.

SubQuestion No : 25

Q.25 Select the most appropriate ANTONYM of the given word.
Absorb

Ans
✗ 1. Ingest
✗ 2. Dissipate
✗ 3. Blot
✓ 4. Emit

Question ID : **264330102438**
Status : **Answered**
Chosen Option : **2**

Phase-XI/2023/Selection Posts and Selection Posts/Ladakh/2023

Roll Number	Selection Post
Candidate Name	Selection Post
Venue Name	iON Digital Zone iDZ Ramtekdi 2
Exam Date	30/06/2023
Exam Time	9:00 AM - 10:00 AM
Subject	Selection Post Graduate Level

Section : **General Intelligence**

Q.1 Select the option that represents the correct order of the given words as they would appear in an English dictionary.
1- Labial
2- Labefaction
3- Laboratory
4- Label
5- Labile

Ans
✗ 1. 4, 2, 5, 1, 3
✗ 2. 4, 2, 1, 5, 3
✓ 3. 2, 4, 1, 5, 3
✗ 4. 2, 4, 5, 1, 3

Question ID : **26433079446**
Status : **Answered**
Chosen Option : **3**

Q.2 In a certain code language, 'free prison' is coded as 'float-away microphone', 'prison and' is coded as 'microphone cucumber' and 'free and' is coded as 'float-away cucumber'. What is the code word for 'free'?

Ans
✗ 1. cucumber
✗ 2. microphone
✗ 3. float
✓ 4. float-away

Question ID : **264330118657**
Status : **Answered**
Chosen Option : **4**

Q.3 In a code language, 'MUMBAI' is written as 'N46' and 'KOLKATA' is written as 'L60'. How will 'LUCKNOW' be written in that language?

Ans
✗ 1. K85
✓ 2. M87
✗ 3. M82
✗ 4. Q97

Question ID : **264330120821**
Status : **Answered**
Chosen Option : **2**

Q.4 Select the option that represents the letters that, when placed from left to right in the blanks below, will complete the letter-series.
x_y y _ y x x _ y yy _ x y _ y _

Ans
✔ 1. xyyxyy
✘ 2. xyxxyx
✘ 3. xxxxyy
✘ 4. xyxxxy

Question ID : **26433080455**
Status : **Answered**
Chosen Option : **1**

Q.5 Which of the following numbers will replace the question mark (?) in the given series?
11, 21, 16, 26, ?, 31

Ans
✘ 1. 29
✘ 2. 27
✘ 3. 25
✔ 4. 21

Question ID : **26433056430**
Status : **Answered**
Chosen Option : **4**

Q.6 Three statements are given followed by three conclusions numbered I, II and III. Assuming the statements to be true, even if they seem to be at variance with commonly known facts, decide which of the conclusions logically follow(s) from the statements.

Statements:
Some gifts are presents.
Some presents are boxes.
All presents are tables.

Conclusions:
I. Some gifts are tables.
II. Some tables are boxes.
III. All gifts are boxes.

Ans
✔ 1. Only I and II follow
✘ 2. Only I follows
✘ 3. Only III follows
✘ 4. Only II and III follow

Question ID : **264330143352**
Status : **Answered**
Chosen Option : **1**

Q.7 Select the option that is related to the third word in the same way as the second word is related to the first word.
(The words must be considered as meaningful English words and must not be related to each other based on the number of letters/number of consonants/vowels in the word)
Chair : Stool :: Ladder : ?

Ans
✘ 1. Table
✘ 2. Cupboard
✘ 3. Shelf
✔ 4. Staircase

Question ID : **26433067984**
Status : **Answered**
Chosen Option : **4**

Q.8 Select the correct option that indicates the arrangement of the following words in a logical and meaningful order.
1. Knee
2. Neck
3. Thigh
4. Head
5. Toe
6. Waist

Ans
✗ 1. 5, 1, 3, 6, 4, 2
✗ 2. 5, 3, 1, 6, 2, 4
✓ 3. 5, 1, 3, 6, 2, 4
✗ 4. 5, 1, 6, 3, 2, 4

Question ID : **264330129560**
Status : **Answered**
Chosen Option : **3**

Q.9 Select the option that is related to the third word in the same way as the second word is related to the first word.
(The words must be considered as meaningful English words and must not be related to each other based on the number of letters/number of consonants/vowels in the word)
Extrovert : Introvert : : Religious : ?

Ans
✗ 1. Pessimist
✗ 2. Optimist
✗ 3. Narcissist
✓ 4. Atheist

Question ID : **26433068408**
Status : **Answered**
Chosen Option : **4**

Q.10 Select the correct combination of mathematical signs to sequentially replace the * signs and balance the given equation.

9 * 13 * 4 * 15 * 5 * 64

Ans
✗ 1. +, ×, ×, ÷, =
✗ 2. −, ×, +, ÷, =
✗ 3. +, ×, −, ÷, =
✓ 4. +, ×, +, ÷, =

Question ID : **26433097203**
Status : **Answered**
Chosen Option : **4**

Q.11

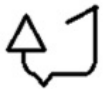

Select the option figure which is embedded in the given figure as its part (rotation is NOT allowed).

Ans

✔ 1. 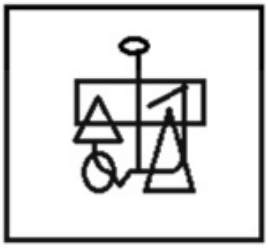

✘ 2. 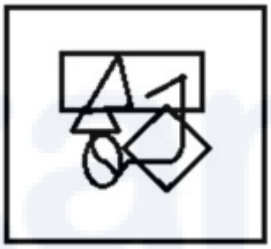

✘ 3. 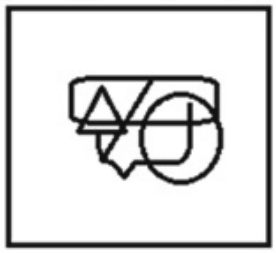

✘ 4. 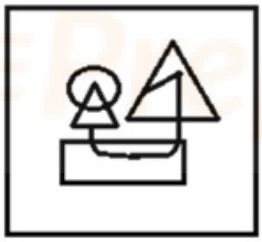

Question ID : **26433078910**
Status : **Answered**
Chosen Option : **1**

Q.12 In a certain code language, 'DIFFRENT' is written as 'EHGESDOS' and 'COMBINE' is written as 'DNNAJMF'. How will 'LETTER' be written in that language?

Ans

✔ 1. MDUSFQ

✘ 2. MUDFSQ

✘ 3. NDFSUS

✘ 4. NEVTGR

Question ID : **26433070265**
Status : **Answered**
Chosen Option : **1**

Q.13 **Select the option that is related to the third term in the same way as the second term is related to the first term and the sixth term is related to the fifth term.**
7 : 51 :: 12 : ? :: 14 : 198

Ans
✔ 1. 146
✘ 2. 148
✘ 3. 144
✘ 4. 141

Question ID : **26433057064**
Status : **Answered**
Chosen Option : **1**

Q.14 **In a certain code language, 'Broken' is written as '1171410413', 'Bottle' is written as '1141919114', how will 'Sample' be written in that language?**

Ans
✘ 1. 1711215114
✔ 2. 1801215114
✘ 3. 1801214114
✘ 4. 1811114103

Question ID : **264330143380**
Status : **Answered**
Chosen Option : **2**

Q.15

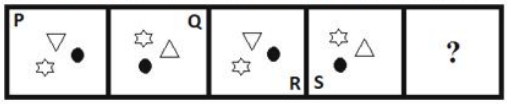

Select the figure that will come in place of the question mark (?) in the following figure series.

Ans
✘ 1.
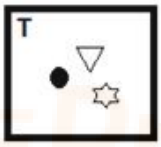

✘ 2.
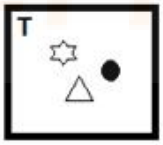

✘ 3.
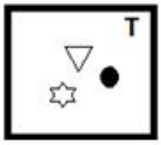

✔ 4.
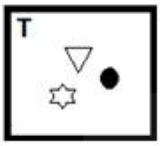

Question ID : **26433056948**
Status : **Answered**
Chosen Option : **4**

Q.16 In this question, three statements are given, followed by two conclusions numbered I and II. Assuming the statements to be true, even if they seem to be at variance with commonly known facts, decide which of the conclusions logically follows/follow from the statements.

Statements:
I. Some pins are needles.
II. All pins are nails.
III. All needles are screws.

Conclusions:
I. No nail is a screw.
II. Some needles are nails.

Ans
✗ 1. Only conclusion I follows
✗ 2. Both conclusions I and II follow
✗ 3. Neither conclusion I nor II follows
✓ 4. Only conclusion II follows

Question ID : **264330104069**
Status : **Answered**
Chosen Option : **4**

Q.17 Select the option that is related to the third word in the same way as the second word is related to the first word. (The words must be considered as meaningful English words and must not be related to each other based on the number of letters/number of consonants/vowels in the word)
Mettle : Diffidence :: Noxious : ?

Ans
✓ 1. Harmless
✗ 2. Disastrous
✗ 3. Pernicious
✗ 4. Profitable

Question ID : **264330143389**
Status : **Answered**
Chosen Option : **4**

Q.18

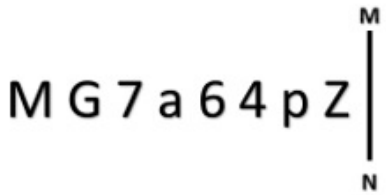

Select the correct mirror image of the given combination when the mirror is placed at MN as shown.

Ans
✗ 1. 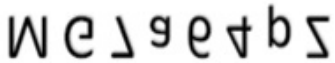
✗ 2. Z p 4 6 a 7 GM
✓ 3. 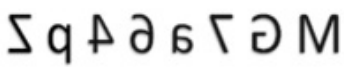
✗ 4. 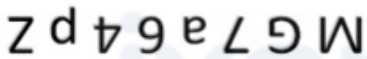

Question ID : **264330143449**
Status : **Answered**
Chosen Option : **3**

Q.19 Select the option that represents the correct order of the given words as they would appear in an English dictionary.
1- Refine
2- Reflect
3- Referendum
4- Refill
5- Refinery

Ans
1. 4, 2, 1, 3, 5
2. 3, 4, 1, 5, 2
3. 4, 3, 5, 1, 2
4. 4, 1, 2, 5, 3

Question ID : **26433079448**
Status : **Answered**
Chosen Option : **2**

Q.20 'Z + Q' means 'Z is the brother of Q',
'Z × Q' means 'Z is the father of Q',
'Z ÷ Q' means 'Z is the mother of Q'.
Which of the following would mean 'A is the son of B'?

Ans
1. B × I × A
2. B + A × I
3. B ÷ A ÷ I
4. B × A + I

Question ID : **264330143370**
Status : **Answered**
Chosen Option : **4**

Q.21

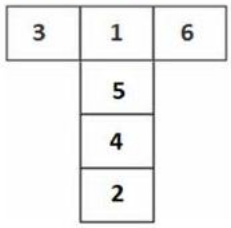

If the given sheet is folded to form a cube, which among the given figures is possible?

Ans

✗ 1.

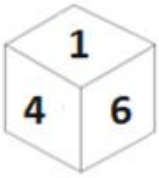

✓ 2.

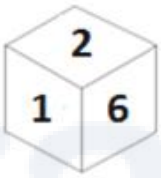

✗ 3.

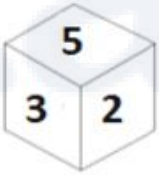

✗ 4.

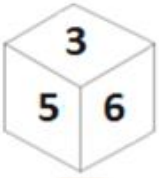

Question ID : **264330143436**
Status : **Answered**
Chosen Option : **2**

Q.22 Select the option that represents the letters that, when sequentially placed from left to right in the blanks below, will complete the letter series.
C _ L L A_ _ O L _ A R CO_ L _ R

Ans

✗ 1. C O L L A R

✓ 2. O R C L L A

✗ 3. C L L R O L

✗ 4. R A L O C R

Question ID : **26433067728**
Status : **Answered**
Chosen Option : **2**

Q.23 In a certain code language, 'SOUTH' is written as '83' and 'CONVOY' is written as '94'. How will 'SYSTEM' be written in that language?

Ans

✗ 1. 93

✓ 2. 101

✗ 3. 98

✗ 4. 108

Question ID : **26433069612**
Status : **Answered**
Chosen Option : **2**

Q.24 Pointing to the photograph of a man, Muskan said, "He is the only grandson of my father's grandfather". How is Muskan related to the man in the photograph?

Ans
1. Sister-in-law
2. Daughter
3. Mother
4. Sister

Question ID : **26433070274**
Status : **Answered**
Chosen Option : **2**

Q.25 Select the option that represents the letters that, when sequentially placed from left to right in the blanks below, will complete the letter series.
D K _ Y D _ N _ _ K N Y D _ N Y _ K N _

Ans
1. N K Y D K D Y
2. D N Y D K D D
3. K D Y N K Y D
4. K K D N Y K D

Question ID : **26433067732**
Status : **Answered**
Chosen Option : **1**

Section : **General Awareness**

Q.1 Which is a saltwater lake located in the Tibet Autonomous Region, China, to the west of Lake Mansarovar and to the south of Mount Kailash?

Ans
1. Lake Yamdrok Tso
2. Lake Rawok
3. Lake Rakshastal
4. Lake Basum Tso

Question ID : **264330143306**
Status : **Answered**
Chosen Option : **1**

Q.2 The Sun Temple of Modhera was built by the king of which dynasty?

Ans
1. Rashtrakuta
2. Paramara
3. Tomar
4. Solanki

Question ID : **26433089131**
Status : **Not Attempted and Marked For Review**
Chosen Option : **--**

Q.3 Which state/union territory has the highest percentage of literacy rate in India according to the 2011 census?

Ans
1. Delhi
2. Lakshadweep
3. Kerala
4. Maharashtra

Question ID : **264330109508**
Status : **Answered**
Chosen Option : **3**

Q.4 In 2022, under which of the following schemes was it announced that more than 14,500 schools across the country will be developed to showcase all the components of NEP 2020?

Ans
✔ 1. PM Schools for Rising India
✘ 2. Rashtriya Madhyamik Shiksha Abhiyan
✘ 3. Sharva Shiksha Abhiyan
✘ 4. Beti Bachao Beti Padhao

Question ID : **264330130833**
Status : **Answered**
Chosen Option : **1**

Q.5 Eugene Odum is well known for:

Ans
✔ 1. contribution in ecology
✘ 2. contribution in animal hormonal balance
✘ 3. contribution in plant stress regulation
✘ 4. contribution in animal physiology

Question ID : **26433082213**
Status : **Not Answered**
Chosen Option : **--**

Q.6 Who among the following said that "English education has enslaved us"?

Ans
✘ 1. Raja Rammohan Roy
✔ 2. Mahatma Gandhi
✘ 3. Muhammad Ali Jinnah
✘ 4. Muhammad Iqbal

Question ID : **26433085293**
Status : **Answered**
Chosen Option : **1**

Q.7 Vasundhara Doraswamy was awarded the Sangeet Natak Akademi Award (Akademi Puraskar) for the year 2019 for her contribution to which of the following?

Ans
✔ 1. Bharatanatyam
✘ 2. Kuchipudi
✘ 3. Odissi
✘ 4. Kathak

Question ID : **264330130893**
Status : **Not Answered**
Chosen Option : **--**

Q.8 _____won the National Award for the Best Music Director for his music album in the movie 'Viswasam' at the 67th National Award.

Ans
✘ 1. Mani Sharma
✘ 2. MM Keeravani
✘ 3. Anirudh Ravi Chander
✔ 4. D Imman

Question ID : **264330143403**
Status : **Not Attempted and Marked For Review**
Chosen Option : **--**

Q.9 _____ lead India at the Women's Hockey Asia Cup 2022 in Muscat.

Ans
1. Deep Grace Ekka
2. Savita Punia
3. Nikki Pradhan
4. Rani Rampal

Question ID : **26433081882**
Status : **Answered**
Chosen Option : **4**

Q.10 In the Winter Session of Parliament, which was held from 29 November 2021 to 22 December 2021, _____ bills were passed (excluding an Appropriation Bill).

Ans
1. 6
2. 16
3. 10
4. 3

Question ID : **264330122341**
Status : **Not Answered**
Chosen Option : **--**

Q.11 'Six Machine: I Don't Like Cricket ... I Love It' is a book written by:

Ans
1. Andre Russell
2. Kieron Pollard
3. Chris Gayle
4. MS Dhoni

Question ID : **26433064624**
Status : **Answered**
Chosen Option : **3**

Q.12 Which part of the Indian Constitution deals with the organisation, composition and powers of state legislature?

Ans
1. Part IV
2. Part VI
3. Part III
4. Part V

Question ID : **264330111546**
Status : **Answered**
Chosen Option : **2**

Q.13 Which of the following states is associated with the tropical thorn forests?

Ans
1. Andaman and Nicobar Islands
2. West Bengal
3. Madhya Pradesh
4. Mizoram

Question ID : **264330109869**
Status : **Answered**
Chosen Option : **3**

Q.14 In November 2022, who among the following from India was elected as a Member of International Committee for Weight and Measures (CIPM)?

Ans
1. CR Rao
2. Amartya Sen
3. Jean Dreeze
4. Venu Gopal Achanta

Question ID : **264330132605**
Status : **Answered**
Chosen Option : **1**

Q.15 Who were the first to make land grants to Brahmins?

Ans
1. Sakas
2. Satavahanas
3. Guptas
4. Kushans

Question ID : **264330110201**
Status : **Not Answered**
Chosen Option : **--**

Q.16 Which dancer was the first person from Odisha to get Padma Vibhushan in 2000?

Ans
1. Guru Shyama Charan Pati
2. Guru Bipin Singh
3. Guru Mayadhar Rout
4. Guru Kelucharan Mohapatra

Question ID : **264330112685**
Status : **Answered**
Chosen Option : **4**

Q.17 'Moksha' is an item of which of the following classical dance forms of India?

Ans
1. Odissi
2. Sattriya
3. Bharatanatyam
4. Kathak

Question ID : **26433086630**
Status : **Not Answered**
Chosen Option : **--**

Q.18 The East West Corridor connects _____ in India.

Ans
1. Silchar to Porbandar
2. Udaipur to Aurangabad
3. Jorhat to Dawki
4. Kolkata to Delhi

Question ID : **26433089225**
Status : **Answered**
Chosen Option : **4**

Q.19 **In which of the following countries is the Hindu religious place 'Chandranath Hill' located?**

Ans
- ✗ 1. Bhutan
- ✗ 2. Nepal
- ✓ 3. Bangladesh
- ✗ 4. Sri Lanka

Question ID : **264330113313**
Status : **Answered**
Chosen Option : **2**

Q.20 **In which of the following sports is the term 'Leg bye' used?**

Ans
- ✗ 1. Volleyball
- ✗ 2. Hockey
- ✓ 3. Cricket
- ✗ 4. Football

Question ID : **26433071563**
Status : **Answered**
Chosen Option : **3**

Q.21 **Hindustan Republican Association took to socialist ideas, under whose leadership, in 1928?**

Ans
- ✗ 1. Ram Prasad Bismil
- ✗ 2. Rajguru
- ✗ 3. Bhagat Singh
- ✓ 4. Chandra Sekhar Azad

Question ID : **264330132676**
Status : **Answered**
Chosen Option : **4**

Q.22 **Easter is celebrated on which of the following days of the week?**

Ans
- ✗ 1. Wednesday
- ✗ 2. Monday
- ✓ 3. Sunday
- ✗ 4. Tuesday

Question ID : **26433064682**
Status : **Not Answered**
Chosen Option : **--**

Q.23 **When will you find the magnetic field stronger?**

Ans
- ✓ 1. When field lines are crowded
- ✗ 2. When the lines are together
- ✗ 3. When the field lines are not seen
- ✗ 4. When the poles are together

Question ID : **264330143315**
Status : **Answered**
Chosen Option : **4**

Q.24 In which of the following places is the Tomb of Ahmad Shah Al Wali Bahmani built?

Ans
1. Fatehpur Sikri
2. Agra
3. Ashtoor
4. Ajmer

Question ID : **264330132435**
Status : **Not Answered**
Chosen Option : **--**

Q.25 Which of the following is NOT a part of the electoral college of the president of India?

Ans
1. Governor of States
2. Elected members of legislative assemblies of states
3. Elected members of Rajya Sabha
4. Elected members of Lok Sabha

Question ID : **264330109841**
Status : **Answered**
Chosen Option : **1**

Section : **Quantitative Aptitude**

Q.1 If $x > 1$, and $x^4 + \frac{1}{x^4} = 79$, what is the value of $x - \frac{1}{x}$?

Ans
1. $2\sqrt{2}$
2. $\sqrt{7}$
3. $\sqrt{11}$
4. $\sqrt{10}$

Question ID : **264330101340**
Status : **Answered**
Chosen Option : **2**

Q.2 A shopkeeper bought articles A and B for a total ₹2,540. He sold A at a gain of 15% and sold B at a loss of 25%. The selling price of A was ₹109 more than that of B. His profit or loss percentage in the entire transaction was (rounded off to one decimal place):

Ans
1. Loss, 8.3%
2. Profit, 8.3%
3. Profit, 9.5%
4. Loss, 9.5%

Question ID : **264330109337**
Status : **Not Attempted and Marked For Review**
Chosen Option : **--**

Q.3 If $x + y = \sqrt{13}$ and $x - y = \sqrt{11}$, then the value of $xy(x^2 + y^2)$ is:

Ans
✗ 1. 10
✓ 2. 6
✗ 3. $\sqrt{6}$
✗ 4. $\sqrt{10}$

Question ID : **26433058452**
Status : **Answered**
Chosen Option : **2**

Q.4 What is the simple interest of Rs.320 at the rate of $1\frac{1}{2}$% per annum in $2\frac{1}{2}$ years?

Ans
✗ 1. Rs.15
✗ 2. Rs.14
✓ 3. Rs.12
✗ 4. Rs.11

Question ID : **26433075674**
Status : **Answered**
Chosen Option : **3**

Q.5

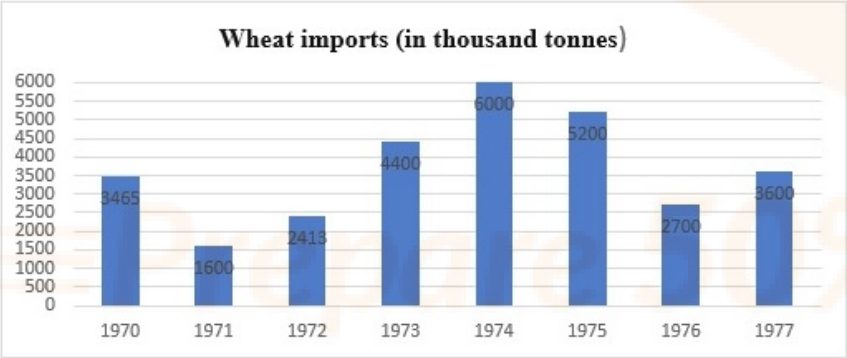

Study the given graph carefully and answer the question that follows.

In which year were the wheat imports maximum?

Ans
✗ 1. 1973
✗ 2. 1975
✓ 3. 1974
✗ 4. 1972

Question ID : **264330122571**
Status : **Answered**
Chosen Option : **3**

Q.6 **Two different kinds of rice of quantities R1 and R2, costing ₹60 per kg and ₹75 per kg, respectively, are mixed to get a mixture that costs ₹65 per kg. What is the ratio in which R1 is mixed with R2?**

Ans
✗ 1. 3 : 4
✗ 2. 4 : 3
✓ 3. 2 : 1
✗ 4. 3 : 2

Question ID : **264330126559**
Status : **Answered**
Chosen Option : **3**

Q.7 The solution of the equation $\cos^2\theta + \sin\theta + 1 = 0$ lies between:

Ans

✗ 1. $\left(\frac{3\pi}{4}, \frac{5\pi}{4}\right)$

✓ 2. $\left(\frac{5\pi}{4}, \frac{7\pi}{4}\right)$

✗ 3. $\left(\frac{\pi}{4}, \frac{3\pi}{4}\right)$

✗ 4. $\left(-\frac{\pi}{4}, \frac{\pi}{4}\right)$

Question ID : **26433058937**
Status : **Answered**
Chosen Option : **2**

Q.8

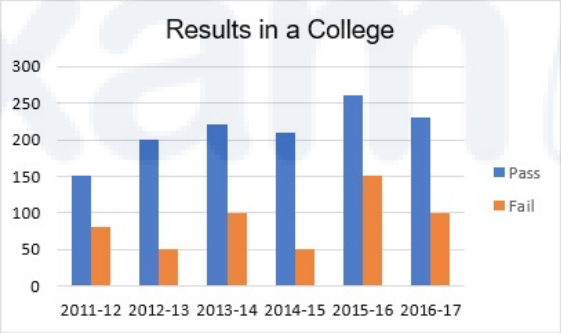

The given bar graph shows the results of students in a college. Study the graph and answer the question that follows.

Find the average number of students who failed in the college in the last 5 years as per the given data.

Ans

✗ 1. 160

✓ 2. 90

✗ 3. 80

✗ 4. 180

Question ID : **264330122701**
Status : **Answered**
Chosen Option : **2**

Q.9 Three numbers are given as $\frac{1}{4}^{th}$ of 28, $\frac{2}{3}^{rd}$ of 18 and $\frac{2}{5}^{th}$ of 35. What is the fourth proportional of these numbers?

Ans

✓ 1. 24

✗ 2. 20

✗ 3. 30

✗ 4. 26

Question ID : **264330143416**
Status : **Answered**
Chosen Option : **1**

Q.10 The volume of a cylinder is $1650 m^3$, whereas the surface area of its base is $78\frac{4}{7} m^2$. Find the height of the cylinder.

Ans
- ✗ 1. 7.5 m
- ✗ 2. 14 m
- ✓ 3. 21 m
- ✗ 4. 2.1 m

Question ID : **26433063909**
Status : **Answered**
Chosen Option : **3**

Q.11 **Which of the following is a prime number?**

Ans
- ✗ 1. 161
- ✗ 2. 171
- ✓ 3. 193
- ✗ 4. 177

Question ID : **264330129984**
Status : **Answered**
Chosen Option : **3**

Q.12 **In ΔABC, a line is drawn parallel to BC, intersecting sides AB and AC at Points S and T, where AB = 8.3 cm, BC = 16.6 cm and BS = 5.3 cm. What is the length of ST (in cm)?**

Ans
- ✓ 1. 6
- ✗ 2. 12
- ✗ 3. 24
- ✗ 4. 18

Question ID : **264330130422**
Status : **Answered**
Chosen Option : **1**

Q.13 If $\Delta ABC \sim \Delta DEF$, $\angle A = 47°$, and $\angle E = 63°$, then what is the measure of $\angle C$?

Ans
- ✓ 1. $70°$
- ✗ 2. $37°$
- ✗ 3. $63°$
- ✗ 4. $47°$

Question ID : **26433082107**
Status : **Answered**
Chosen Option : **1**

Q.14 If $ab + bc + ca = 0$, then find the value of $\frac{1}{a^2 - bc} + \frac{1}{b^2 - ca} + \frac{1}{c^2 - ab}$.

Ans
✔ 1. 0
✘ 2. $\frac{1}{abc}$
✘ 3. 1
✘ 4. ab

Question ID : **26433061774**
Status : **Answered**
Chosen Option : **1**

Q.15 The cost price of 10 goods is equal to the selling price of 8 goods. Find the profit percentage.

Ans
✔ 1. 25%
✘ 2. 15.2%
✘ 3. 11.11%
✘ 4. 13.3%

Question ID : **26433092025**
Status : **Answered**
Chosen Option : **1**

Q.16 S sold his phone for ₹15,500, which he had bought for ₹12,000. What was his percentage profit?

Ans
✘ 1. 26.67%
✔ 2. 29.17%
✘ 3. 32.67%
✘ 4. 22.67%

Question ID : **264330126108**
Status : **Answered**
Chosen Option : **2**

Q.17 A train takes 7 seconds to pass man standing on a platform and another train whose length is double that of the first train, and moving in the opposite direction, takes 10 seconds to pass him. The time taken (in seconds, to the nearest integer) by the trains to pass each other will be:

Ans
✘ 1. 8
✔ 2. 9
✘ 3. 10
✘ 4. 12

Question ID : **264330103562**
Status : **Not Answered**
Chosen Option : **--**

Q.18 A money lender finds that due to the fall in the annual rate of interest from 18% to 15%, his yearly income diminishes by Rs.750. His capital is:

Ans
✗ 1. Rs.25,500
✓ 2. Rs.25,000
✗ 3. Rs.5,000
✗ 4. Rs.2,500

Question ID : **26433081035**
Status : **Answered**
Chosen Option : **2**

Q.19 Gori and Gopal alone can do a piece of work in 9 and 21 days respectively. In how many days will the work be completed, if they both work on alternate days starting with Gopal?

Ans
✗ 1. $13\frac{3}{7}$
✗ 2. $12\frac{3}{7}$
✗ 3. 11
✓ 4. 13

Question ID : **26433080055**
Status : **Answered**
Chosen Option : **4**

Q.20 Find the fourth proportional of $(x^4 - y^4), (x + y)$ and $(x - y)$, provided $x \neq y$.

Ans
✗ 1. $(x^2 - y^2)^{-1}$
✗ 2. $(x^2 + y^2)^{-2}$
✗ 3. $(x^2 - y^2)^{-2}$
✓ 4. $(x^2 + y^2)^{-1}$

Question ID : **26433061675**
Status : **Answered**
Chosen Option : **4**

Q.21 Rakhi is 20 years older than her daughter Shikha. In 6 years, Rakhi will be twice as old as Shikha. Therefore, Rakhi's present age is ____ years.

Ans
✗ 1. 42
✗ 2. 37
✓ 3. 34
✗ 4. 36

Question ID : **264330126622**
Status : **Answered**
Chosen Option : **3**

Q.22 A number is increased by 25%, and subsequently decreased by 15%. Find the percentage of net increase or decrease.

Ans
1. 7.93% decrease
2. 6.25% increase
3. 7.23% increase
4. 9.18% decrease

Question ID : **26433080006**
Status : **Answered**
Chosen Option : **2**

Q.23 A football team won 10 games from the total they played. This was 40% of the total. How many games were played in all?

Ans
1. 25
2. 15
3. 45
4. 35

Question ID : **26433061199**
Status : **Answered**
Chosen Option : **1**

Q.24 The marked price of every item being sold by a wholesaler was ₹400. The wholesaler was offering a stock-clearance sale, under which for every four items paid for, one item was being given free. In addition to that, a further 5% discount on the amount payable on the 'Buy 4, Get 1 free' scheme price was being offered to anyone making purchases worth more than ₹15,000. Rameshwar made purchases for which the amount payable, before applying the 5% discount, was ₹16,000. What was the effective discount percentage that was finally offered to Rameshwar during this transaction?

Ans
1. 30%
2. 25%
3. 28.75%
4. 24%

Question ID : **264330103269**
Status : **Answered**
Chosen Option : **4**

Q.25 If $1 + \sin^2\theta = a\cos^2\theta$, then find $\sec^4\theta - \tan^4\theta$.

Ans
1. a^{-2}
2. a^{-1}
3. a
4. a^2

Question ID : **26433079984**
Status : **Answered**
Chosen Option : **3**

Section : **English Language**

Q.1 **Select the option that expresses the given sentence in active voice.**
By whom was this done?

Ans
✗ 1. Who has been doing this?
✗ 2. Who was doing this?
✗ 3. Who has done this?
✓ 4. Who did this?

Question ID : **264330133301**
Status : **Answered**
Chosen Option : **4**

Q.2 **Select the option that expresses the given sentence in reported speech.**
Rohit said, "The board game is mine."

Ans
✓ 1. Rohit said that the board game was his.
✗ 2. Rohit said that the board game was me.
✗ 3. Rohit said that he was the board game.
✗ 4. Rohit said that the board game were hers.

Question ID : **264330137235**
Status : **Answered**
Chosen Option : **1**

Q.3 **Select the most appropriate synonym for the highlighted word.**
The moral values in this nation were at their nadir during the autocrat's rule.

Ans
✗ 1. highest point
✓ 2. lowest point
✗ 3. equatorial
✗ 4. medial point

Question ID : **264330120720**
Status : **Answered**
Chosen Option : **2**

Q.4 **The following sentence has been split into four segments. Identify the segment that contains a grammatical error.**
If you live / in a foreign country, / you should / try and learn language.

Ans
✗ 1. If you live
✗ 2. you should
✓ 3. try and learn language
✗ 4. in a foreign country

Question ID : **264330120576**
Status : **Answered**
Chosen Option : **3**

Q.5 **Select the option that expresses the given sentence in direct speech.**
Mrs. Mane said that she regretted having supplied us with an inferior brand of TV set and was ready to apologise for that.

Ans
✗ 1. Mrs. Mane said, "I regret supplying you with an inferior brand of TV set and I am ready to apologise for that."
✗ 2. Mrs. Mane said, "I am regretting having supplied you with an inferior brand of TV set and I am ready to apologise for that."
✓ 3. Mrs. Mane said, "I regret having supplied you with an inferior brand of TV set and I am ready to apologise for that."
✗ 4. Mrs. Mane said, "I regret to supply you with an inferior brand of TV set and I am ready to apologise for that."

Question ID : **264330117440**
Status : **Answered**
Chosen Option : **3**

Q.6 **Select the most appropriate ANTONYM of the underlined word in the following sentence.**

It is a fact that Pradip's bigotry results out of his lack of <u>appreciation</u> for another group's activities, and disregard of others' belief systems.

Ans
✗ 1. System
✓ 2. Disregard
✗ 3. Lack
✗ 4. Bigotry

Question ID : **26433073644**
Status : **Answered**
Chosen Option : **2**

Q.7 **Select the most appropriate option that can substitute the underlined segment in the given sentence. If there is no need to substitute it, select 'No substitution'.**

The patient was suggested to <u>cut off</u> on the daily intake of carbs.

Ans
✗ 1. cut for
✗ 2. No substitution
✓ 3. cut down
✗ 4. cut about

Question ID : **26433073166**
Status : **Answered**
Chosen Option : **3**

Q.8 **Select the most appropriate option to fill in the blank.**

Their conviction and determination helped Kimirica overcome _____ odds and become India's largest manufacturer of luxury hotel toiletries and guest room amenities.

Ans
✗ 1. undefeated
✗ 2. inviolable
✓ 3. insurmountable
✗ 4. unstoppable

Question ID : **26433060951**
Status : **Answered**
Chosen Option : **3**

Q.9 **The following sentence has been split into four segments. Identify the segment that contains a grammatical error.**

There are more than two million / job-seekers who are already / completed their fitness test / for the post since 2020.

Ans
✗ 1. There are more than two million
✓ 2. job-seekers who are already
✗ 3. completed their fitness test
✗ 4. for the post since 2020

Question ID : **26433091954**
Status : **Answered**
Chosen Option : **2**

Q.10 **Select the INCORRECTLY spelt word.**

Ans
✗ 1. Professor
✓ 2. Mosquitose
✗ 3. Systematically
✗ 4. Prophet

Question ID : **26433088411**
Status : **Answered**
Chosen Option : **2**

Q.11 **Select the most appropriate meaning of the underlined phrase.**

Julia has the habit of <u>comparing apples to oranges</u>.

Ans
✓ 1. Comparing two things that cannot be compared
✗ 2. Blaming others for her mistakes
✗ 3. Choosing things after careful scrutiny
✗ 4. Purchasing different fruits for different purposes

Question ID : **26433089349**
Status : **Answered**
Chosen Option : **1**

Q.12 **Select the option that can be used as a one-word substitute for the underlined group of words in the given sentence.**

The two women chatted <u>in a friendly and peaceable manner</u>, as if they'd known one another for a lifetime.

Ans
✗ 1. apparently
✗ 2. assuredly
✗ 3. absurdly
✓ 4. amicably

Question ID : **26433073858**
Status : **Answered**
Chosen Option : **4**

Q.13 **Select the most appropriate option that can substitute the underlined segment in the given sentence.**

The volunteers of the organisation <u>refused point blank of do</u> what was requested.

Ans
✔ 1. refused point blank to do
✘ 2. refused point blank doing
✘ 3. refused point blankedly to do
✘ 4. refused in point blank of doing

Question ID : **26433091969**
Status : **Answered**
Chosen Option : **1**

Q.14 **Select the most appropriate ANTONYM of the underlined word in the following sentence.**

Rather than being deceitful, we need to be <u>truthful</u> and work together to stop the unrestrained growth of corruption in all areas of our society.

Ans
✔ 1. Deceitful
✘ 2. Growth
✘ 3. Unrestrained
✘ 4. Stop

Question ID : **26433073643**
Status : **Answered**
Chosen Option : **1**

Q.15 **Select the sentence that has the most appropriate meaning of the given idiom.**

Die a dog's death

Ans
✘ 1. The old businessman died in peace after meeting his whole family on his deathbed.
✘ 2. Yesterday, a poor vegetable seller died in an unfortunate accident.
✔ 3. The doctor who used illegal methods to conduct experiments on humans must die a shameful death.
✘ 4. Wars compel people to starve to death and they are helpless.

Question ID : **26433089733**
Status : **Answered**
Chosen Option : **2**

Comprehension:

In the following passage, some words have been deleted. Read the passage carefully and select the most appropriate option to fill in each blank.
Agriculture, with its (1)_____ sectors, is unquestionably the largest livelihood provider in India, more so in the vast rural areas. It also (2)_____ a significant figure to the Gross Domestic Product (GDP). Sustainable agriculture, in (3)_____ food security, rural employment and environmentally sustainable technologies, such as soil conservation, sustainable natural resource management and biodiversity protection, are essential (4)_____ holistic rural development. Indian agriculture and allied activities (5)_____ witnessed a green revolution, a white revolution, a yellow revolution and a blue revolution.

SubQuestion No : 16

Q.16 **Select the most appropriate option to fill in blank no. 1.**

Ans
✘ 1. social
✘ 2. another
✘ 3. secured
✔ 4. allied

Question ID : **264330132889**
Status : **Answered**
Chosen Option : **4**

Comprehension:

In the following passage, some words have been deleted. Read the passage carefully and select the most appropriate option to fill in each blank.
Agriculture, with its (1)_____ sectors, is unquestionably the largest livelihood provider in India, more so in the vast rural areas. It also (2)_____ a significant figure to the Gross Domestic Product (GDP). Sustainable agriculture, in (3)_____ food security, rural employment and environmentally sustainable technologies, such as soil conservation, sustainable natural resource management and biodiversity protection, are essential (4)_____ holistic rural development. Indian agriculture and allied activities (5)_____ witnessed a green revolution, a white revolution, a yellow revolution and a blue revolution.

SubQuestion No : 17

Q.17 Select the most appropriate option to fill in blank no. 2.

Ans
✗ 1. assume
✗ 2. insist
✓ 3. contributes
✗ 4. insight

Question ID : **264330132890**
Status : **Answered**
Chosen Option : **3**

Comprehension:

In the following passage, some words have been deleted. Read the passage carefully and select the most appropriate option to fill in each blank.
Agriculture, with its (1)_____ sectors, is unquestionably the largest livelihood provider in India, more so in the vast rural areas. It also (2)_____ a significant figure to the Gross Domestic Product (GDP). Sustainable agriculture, in (3)_____ food security, rural employment and environmentally sustainable technologies, such as soil conservation, sustainable natural resource management and biodiversity protection, are essential (4)_____ holistic rural development. Indian agriculture and allied activities (5)_____ witnessed a green revolution, a white revolution, a yellow revolution and a blue revolution.

SubQuestion No : 18

Q.18 Select the most appropriate option to fill in blank no. 3.

Ans
✗ 1. condition of
✗ 2. time of
✗ 3. spite of
✓ 4. terms of

Question ID : **264330132891**
Status : **Answered**
Chosen Option : **4**

Comprehension:

In the following passage, some words have been deleted. Read the passage carefully and select the most appropriate option to fill in each blank.
Agriculture, with its (1)_____ sectors, is unquestionably the largest livelihood provider in India, more so in the vast rural areas. It also (2)_____ a significant figure to the Gross Domestic Product (GDP). Sustainable agriculture, in (3)_____ food security, rural employment and environmentally sustainable technologies, such as soil conservation, sustainable natural resource management and biodiversity protection, are essential (4)_____ holistic rural development. Indian agriculture and allied activities (5)_____ witnessed a green revolution, a white revolution, a yellow revolution and a blue revolution.

SubQuestion No : 19

Q.19 Select the most appropriate option to fill in blank no. 4.

Ans
✗ 1. in
✗ 2. on
✓ 3. for
✗ 4. as

Question ID : **264330132892**
Status : **Answered**
Chosen Option : **3**

Comprehension:

In the following passage, some words have been deleted. Read the passage carefully and select the most appropriate option to fill in each blank.
Agriculture, with its (1)_____ sectors, is unquestionably the largest livelihood provider in India, more so in the vast rural areas. It also (2)_____ a significant figure to the Gross Domestic Product (GDP). Sustainable agriculture, in (3)_____ food security, rural employment and environmentally sustainable technologies, such as soil conservation, sustainable natural resource management and biodiversity protection, are essential (4)_____ holistic rural development. Indian agriculture and allied activities (5)_____ witnessed a green revolution, a white revolution, a yellow revolution and a blue revolution.

SubQuestion No : 20

Q.20 Select the most appropriate option to fill in blank no. 5.

Ans
✗ 1. being
✗ 2. will
✓ 3. have
✗ 4. be

Question ID : **264330132893**
Status : **Answered**
Chosen Option : **3**

Comprehension:

Read the given passage and answer the questions that follow.
People often become helpless while dealing with anxiety. Anxiety can be caused by several factors, some of which can emerge from hypertension, the inability to share one's thoughts, sudden contextual differences, broken relationships, work stress, and so on. The fear of missing out, also known as FOMO, leading to anxiety issues is mostly prevalent among youngsters nowadays. Meditation, physical exercises, and proper sleep cycles, among other such productive habits, can help cure anxiety. Most importantly, one must respect and love oneself, which in turn will help in boosting self-confidence and positive energy. A person can be one's own therapist if he/she sits back for a while contemplating and meditating. A deep breath, a calm mind, and a healthy body helps to inculcate positivity, which otherwise gets cancelled out due to several blocks of negativity created by limited mindsets.

SubQuestion No : 21

Q.21 Which of the following is NOT a productive habit, according to the passage?

Ans
✓ 1. Brushing teeth
✗ 2. Proper sleep cycles
✗ 3. Physical exercise
✗ 4. Meditation

Question ID : **264330134168**
Status : **Answered**
Chosen Option : **1**

Comprehension:

Read the given passage and answer the questions that follow.
People often become helpless while dealing with anxiety. Anxiety can be caused by several factors, some of which can emerge from hypertension, the inability to share one's thoughts, sudden contextual differences, broken relationships, work stress, and so on. The fear of missing out, also known as FOMO, leading to anxiety issues is mostly prevalent among youngsters nowadays. Meditation, physical exercises, and proper sleep cycles, among other such productive habits, can help cure anxiety. Most importantly, one must respect and love oneself, which in turn will help in boosting self-confidence and positive energy. A person can be one's own therapist if he/she sits back for a while contemplating and meditating. A deep breath, a calm mind, and a healthy body helps to inculcate positivity, which otherwise gets cancelled out due to several blocks of negativity created by limited mindsets.

SubQuestion No : 22

Q.22 The given passage is mainly based _____.

Ans

✗ 1. On Positivity

✓ 2. On Anxiety

✗ 3. On FOMO

✗ 4. On Negativity

Question ID : **264330134166**
Status : **Answered**
Chosen Option : **2**

Comprehension:

Read the given passage and answer the questions that follow.
People often become helpless while dealing with anxiety. Anxiety can be caused by several factors, some of which can emerge from hypertension, the inability to share one's thoughts, sudden contextual differences, broken relationships, work stress, and so on. The fear of missing out, also known as FOMO, leading to anxiety issues is mostly prevalent among youngsters nowadays. Meditation, physical exercises, and proper sleep cycles, among other such productive habits, can help cure anxiety. Most importantly, one must respect and love oneself, which in turn will help in boosting self-confidence and positive energy. A person can be one's own therapist if he/she sits back for a while contemplating and meditating. A deep breath, a calm mind, and a healthy body helps to inculcate positivity, which otherwise gets cancelled out due to several blocks of negativity created by limited mindsets.

SubQuestion No : 23

Q.23 What is the primary inference that can be made by reading this passage?

Ans

✓ 1. Anxiety can be defeated by a positive attitude and productive practices.

✗ 2. There is no clinical cure to anxiety and one must always live with it.

✗ 3. FOMO is the main reason why people experience anxiety.

✗ 4. Anxiety is very harmful for our emotional as well as physical health and cannot be dealt with individually.

Question ID : **264330134170**
Status : **Answered**
Chosen Option : **1**

Comprehension:

Read the given passage and answer the questions that follow.
People often become helpless while dealing with anxiety. Anxiety can be caused by several factors, some of which can emerge from hypertension, the inability to share one's thoughts, sudden contextual differences, broken relationships, work stress, and so on. The fear of missing out, also known as FOMO, leading to anxiety issues is mostly prevalent among youngsters nowadays. Meditation, physical exercises, and proper sleep cycles, among other such productive habits, can help cure anxiety. Most importantly, one must respect and love oneself, which in turn will help in boosting self-confidence and positive energy. A person can be one's own therapist if he/she sits back for a while contemplating and meditating. A deep breath, a calm mind, and a healthy body helps to inculcate positivity, which otherwise gets cancelled out due to several blocks of negativity created by limited mindsets.

SubQuestion No : 24

Q.24 What is the full form of FOMO?

Ans
- ✗ 1. Fear of Moving Out
- ✗ 2. Fear of Moping on
- ✓ 3. Fear of Missing Out
- ✗ 4. Fear of Managing Overstress

Question ID : **264330134167**
Status : **Answered**
Chosen Option : **3**

Comprehension:

Read the given passage and answer the questions that follow.
People often become helpless while dealing with anxiety. Anxiety can be caused by several factors, some of which can emerge from hypertension, the inability to share one's thoughts, sudden contextual differences, broken relationships, work stress, and so on. The fear of missing out, also known as FOMO, leading to anxiety issues is mostly prevalent among youngsters nowadays. Meditation, physical exercises, and proper sleep cycles, among other such productive habits, can help cure anxiety. Most importantly, one must respect and love oneself, which in turn will help in boosting self-confidence and positive energy. A person can be one's own therapist if he/she sits back for a while contemplating and meditating. A deep breath, a calm mind, and a healthy body helps to inculcate positivity, which otherwise gets cancelled out due to several blocks of negativity created by limited mindsets.

SubQuestion No : 25

Q.25 Which of the following best defines the word 'inculcate' as used in the passage?

Ans
- ✗ 1. Cancel
- ✗ 2. Scream
- ✓ 3. Develop
- ✗ 4. Break

Question ID : **264330134169**
Status : **Answered**
Chosen Option : **3**

Phase-XI/2023/Selection Posts and Selection Posts/Ladakh/2023

Roll Number	Selection Post
Candidate Name	Selection Post
Venue Name	iON Digital Zone iDZ 1 Mathura Road
Exam Date	30/06/2023
Exam Time	11:45 AM - 12:45 PM
Subject	Selection Post Higher Secondary Level

Section : **General Intelligence**

Q.1 Which of the following numbers will replace the question mark (?) in the given series?
18, 54, 29, 87, 62, 186, ?

Ans
✗ 1. 174
✗ 2. 154
✓ 3. 161
✗ 4. 156

Question ID : **264330142401**
Status : **Answered**
Chosen Option : **3**

Q.2 Which of the following interchanges of signs would make the given equation correct?
288 × 72 + 36 ÷ 12 - 6 = 20770

Ans
✗ 1. × and −
✓ 2. − and ÷
✗ 3. + and ×
✗ 4. ÷ and +

Question ID : **26433057930**
Status : **Answered**
Chosen Option : **2**

Q.3 Read the given statements and conclusions carefully. Assuming that the information given in the statements is true, even if it appears to be at variance with commonly known facts, decide which of the given conclusions logically follow from the statements.

Statements:
All streams are rivers.
All ponds are rivers.
All rivers are oceans.

Conclusions:
I. Some oceans are streams.
II. All ponds are oceans.
III. Some oceans are not rivers.

Ans
✓ 1. Only conclusions I and II follow
✗ 2. Only conclusions II and III follow
✗ 3. Only conclusions I and III follow
✗ 4. Conclusions I, II and III follow

Question ID : **264330142511**
Status : **Answered**
Chosen Option : **4**

Q.4 Select the correct option that indicates the arrangement of the given words in the order in which they appear in an English dictionary.
1. Glacier
2. Gloomy
3. Glossy
4. Glorious
5. Glitter

Ans
✔ 1. 1,5,2,4,3
✘ 2. 1,2,4,3,5
✘ 3. 1,3,2,4,5
✘ 4. 1,5,4,2,3

Question ID : **26433057964**
Status : **Answered**
Chosen Option : **1**

Q.5 In a certain code language, 'OFFCUTS' is written as 'LUUXDEF' and 'PARADOX' is written as 'KZIZUJA'. How will 'NAILING' be written in that language?

Ans
✘ 1. CSAWQMI
✘ 2. VTGDESF
✘ 3. BJMUROL
✔ 4. MZROPKR

Question ID : **264330118648**
Status : **Answered**
Chosen Option : **4**

Q.6 Select the option that represents the correct order of the given words as they would appear in an English dictionary.
1.Bachelor
2.Backdoor
3.Bacteria
4.Backbone
5.Badgered

Ans
✘ 1. 1,3,2,4,5
✘ 2. 1,2,3,4,5
✘ 3. 2,1,3,4,5
✔ 4. 1,4,2,3,5

Question ID : **264330142447**
Status : **Answered**
Chosen Option : **4**

Q.7 Select the option that is related to the third word in the same way as the second word is related to the first word. (The words must be considered as meaningful English words and must not be related to each other based on the number of letters / number of consonants / vowels in the word.)
Omelette : Egg :: Metal : ?

Ans
✘ 1. Wood
✘ 2. Latex
✘ 3. Axe
✔ 4. Ore

Question ID : **26433056587**
Status : **Answered**
Chosen Option : **4**

Q.8 यदि,
'A % Z' का अर्थ है 'A, Z का पुत्र है',
'A & Z' का अर्थ है 'A, Z के पिता है',
'A × Z' का अर्थ है 'A, Z की बहन है',
'A # Z' का अर्थ है 'A, Z की माता है',
'A $ Z' का अर्थ है 'A, Z की पुत्री है',
'A @ Z' का अर्थ है 'A, Z की पुत्रवधू है',
तो दिए गए व्यंजक में, C का D से क्या संबंध है?
C $ A # E & B % G @ D

Ans
✗ 1. पत्नी
✗ 2. भाई
✗ 3. बहन
✓ 4. पुत्री

Question ID : **264330142507**
Status : **Answered**
Chosen Option : **4**

Q.9 Select the option that is related to the fifth word in the same way as the second word is related to the first word and the fourth word is related to the third word. (The words must be considered as meaningful English words and must NOT be related to each other based on the number of letters/number of consonants/vowels in the word)
APPOINT : APPOINTMENT :: ARRANGE : ARRANGEMENT :: ADJUST : ?

Ans
✓ 1. ADJUSTMENT
✗ 2. ANNOUNCEMENT
✗ 3. ACKNOWLEDGEMENT
✗ 4. ADVANCEMENT

Question ID : **264330142470**
Status : **Answered**
Chosen Option : **1**

Q.10 In a code language, 'STATE' is written as '19-20-1-20-5' and 'HOME' is written as '8-15-13-5'. How will 'TELEVISION' be written in that language?

Ans
✗ 1. 5-20-5-12-9-22-1-19-14-15
✓ 2. 20-5-12-5-22-9-19-9-15-14
✗ 3. 19-4-11-4-21-8-18-0-14-13
✗ 4. 21-6-13-6-23-10-20-2-16-15

Question ID : **26433068446**
Status : **Answered**
Chosen Option : **2**

Q.11 Select the option that is related to the fifth term in the same way as the second term is related to the first term and fourth term is related to third term.
SHIRT : RGISU :: KNIFE : JMIGF :: CHAIR : ?

Ans
✗ 1. CGAJS
✗ 2. BGBJS
✗ 3. CGBJS
✓ 4. BGAJS

Question ID : **264330142457**
Status : **Answered**
Chosen Option : **4**

Q.12 **Select the combination of letters that when sequentially placed from left to right in the blanks of the given series will complete the letter series.**
G _ _ A B G H I _ _ G _ I _ B _ H I _ B

Ans
✔ 1. H I A B H A G A
✘ 2. I H A B H A G A
✘ 3. I H A B H A A G
✘ 4. H I B A H A A G

Question ID : **264330142487**
Status : **Answered**
Chosen Option : **1**

Q.13

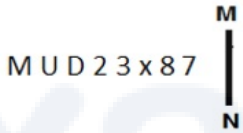

Select the correct mirror image of the given combination when the mirror is placed at MN as shown.

Ans
✔ 1. 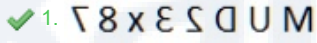
✘ 2. 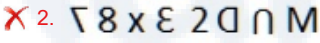
✘ 3. 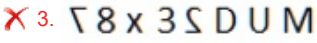
✘ 4. 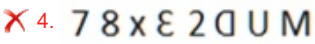

Question ID : **264330142428**
Status : **Answered**
Chosen Option : **1**

Q.14 **Select the combination of letters that when sequentially placed in the blanks of the given series will complete the series.**
CFL, EIK, GLJ, IOI, _ _ _

Ans
✔ 1. KRH
✘ 2. KQH
✘ 3. JRH
✘ 4. KRK

Question ID : **26433078821**
Status : **Answered**
Chosen Option : **1**

Q.15 In this question, three statements are given, followed by two conclusions numbered I and II. Assuming the statements to be true, even if they seem to be at variance with commonly known facts, decide which of the conclusions logically follows/follow from the statements.

Statements:
I. All pens are sketches.
II. All sketches are books.
III. Some books are colours.

Conclusions:
I. Some books are pens.
II. Some colours are sketches.

Ans
✔ 1. Only conclusion I follows
✘ 2. Only conclusion II follows
✘ 3. Neither conclusion I nor II follows
✘ 4. Both conclusions I and II follow

Question ID : **264330104059**
Status : **Answered**
Chosen Option : **1**

Q.16 Which of the following numbers will replace the question mark (?) in the given series?
287, 195, 286, 189, 284, 184, 281, 180, ?

Ans
✘ 1. 197
✘ 2. 177
✔ 3. 277
✘ 4. 265

Question ID : **264330142404**
Status : **Answered**
Chosen Option : **3**

Q.17

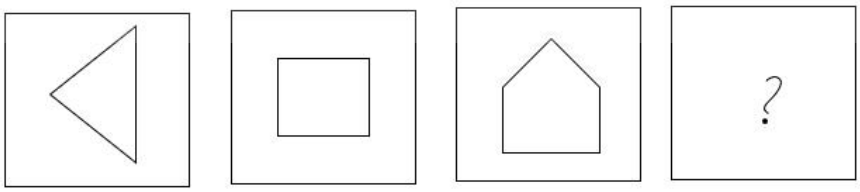

Select the figure that will replace the question mark (?) in the following series.

Ans

✗ 1.
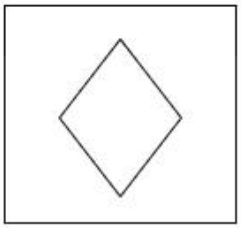

✓ 2.
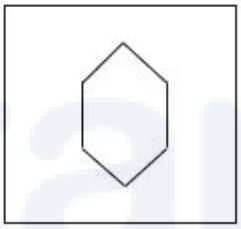

✗ 3.
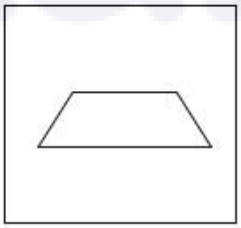

✗ 4.
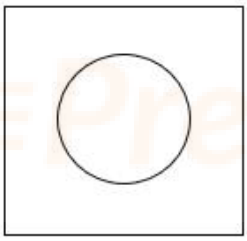

Question ID : **264330142412**
Status : **Answered**
Chosen Option : **2**

Q.18 'A + B' का अर्थ है 'A, B का पुत्र है'।
'A - B' का अर्थ है 'A, B की माता है'।
'A × B' का अर्थ है 'A, B का पिता है'।
'A ÷ B' का अर्थ है 'A, B की बहन है'।
यदि J ÷ K × L + M – N है, तो निम्नलिखित में से कौन सा कथन सही नहीं है?

Ans
✗ 1. K, N का पिता है।
✗ 2. K, M का पति है।
✓ 3. J, L की माता है।
✗ 4. L, N का भाई है।

Question ID : **264330103771**
Status : **Answered**
Chosen Option : **3**

Q.19 Select the correct option that indicates the arrangement of the following words in a logical and meaningful order.
1. Month
2. Day
3. Decade
4. Year
5. Century

Ans
✗ 1. 3, 5, 4, 1, 2
✗ 2. 5, 4, 3, 1, 2
✓ 3. 5, 3, 4, 1, 2
✗ 4. 3, 5, 1, 4, 2

Question ID : **264330129474**
Status : **Answered**
Chosen Option : **3**

Q.20 In a code language, 'BOARD' is written as '40' and 'TIME' is written as '47'. How will 'CUDDLE' be written in that language?

Ans
✓ 1. 49
✗ 2. 30
✗ 3. 33
✗ 4. 35

Question ID : **26433068447**
Status : **Answered**
Chosen Option : **1**

Q.21

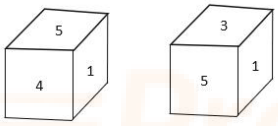

Two different positions of the same dice are shown, the six faces of which are numbered from 1 to 6. What will be the sum of the expected numbers on the face opposite to the one showing '1'?

Ans
✓ 1. 8
✗ 2. 6
✗ 3. 5
✗ 4. 7

Question ID : **264330142442**
Status : **Answered**
Chosen Option : **2**

Q.22 'F + C' का अर्थ है कि 'F, C की बहन है',
'F – C' का अर्थ है कि 'F, C का पति है',
'F × C' का अर्थ है कि 'F, C के पिता है',
'F ÷ C' का अर्थ है कि 'F, C की पुत्री है'।

यदि 'R+ T÷P × Q' है, तो P का R से क्या रिश्ता है?

Ans
✗ 1. भाई
✗ 2. बहन
✗ 3. माता
✓ 4. पिता

Question ID : **264330142500**
Status : **Answered**
Chosen Option : **4**

Q.23 Select the option that is related to the fifth letter-cluster in the same way as the second letter-cluster is related to the first letter-cluster and the fourth letter-cluster is related to the third letter-cluster.
ISLE : GNVL :: JUMP : ROXM :: KATE : ?

Ans
✔ 1. GVDN
✘ 2. GVEM
✘ 3. GVDM
✘ 4. GVEN

Question ID : **26433056192**
Status : **Answered**
Chosen Option : **1**

Q.24 In a certain code language, 'ALUMNUS' is written as 'ZOFMMFH' and 'EMINENT' is written as 'VNRNVMG'. How will 'HAPPENS' be written in that language?

Ans
✔ 1. SZKPVMH
✘ 2. SZLQVMH
✘ 3. SZKQVMH
✘ 4. SZLPVMH

Question ID : **26433097291**
Status : **Answered**
Chosen Option : **1**

Q.25 In a certain code language, 'MATURE' is coded as '7 26 14 22 9 6', and 'OUTPUT' is coded as '7 6 12 7 6 11'. How will 'REMOVE' be coded in that language?

Ans
✘ 1. 9 12 22 12 22 5
✘ 2. 22 14 9 22 12 5
✔ 3. 14 22 9 22 5 12
✘ 4. 12 22 9 5 12 22

Question ID : **264330142445**
Status : **Answered**
Chosen Option : **1**

Section : **General Awareness**

Q.1 Who among the following musicians was awarded India's highest civilian honour, the Bharat Ratna, in 1999?

Ans
✘ 1. Ustad Zakir Hussain
✘ 2. Pandit Ram Narayan
✘ 3. Ustad Amjad Ali Khan Bangash
✔ 4. Pandit Ravi Shankar

Question ID : **264330141606**
Status : **Answered**
Chosen Option : **4**

Q.2 Ganesh Chaturthi is observed in _____ month of Hindu calendar.

Ans
✘ 1. Kartika
✘ 2. Ashadha
✔ 3. Bhadrapada
✘ 4. Vaishakh

Question ID : **26433064328**
Status : **Answered**
Chosen Option : **3**

Q.3 On the occasion of Azadi Ka Amrit Mahotsav, which of the following departments of the Government of India organised 'Nari Samagam & Spardha' – a Women Sports Meet in January 2023?

Ans
1. Department of Home Affairs
2. Department of Personnel and Training
3. Department of Finance
4. Department of Sports, Arts and Culture

Question ID : **264330132593**
Status : **Answered**
Chosen Option : **4**

Q.4 Who among the following was the author of the book 'Tarikh-i-Firoz Shahi'?

Ans
1. Minhas-us-Siraj
2. Ziauddin Barani
3. Abul Fazal
4. Badr-ud-din Muhammad

Question ID : **26433090576**
Status : **Answered**
Chosen Option : **3**

Q.5 Who among the following is the first Indian girl to win Jr. Squash Open in the US in December 2021?

Ans
1. Sunayna Kuruvilla
2. Dipika Karthik
3. Akanksha Salunkhe
4. Anahat Singh

Question ID : **26433092458**
Status : **Answered**
Chosen Option : **2**

Q.6 Which Indian musician's autobiography is titled 'Raga Mala'?

Ans
1. Ravi Shankar
2. Vishwa Mohan Bhatt
3. Zakir Hussain
4. Amjad Ali Khan

Question ID : **26433054842**
Status : **Answered**
Chosen Option : **1**

Q.7 Which of the following is a Rabi crop in Northern India?

Ans
1. Rice
2. Cotton
3. Maize
4. Mustard

Question ID : **26433092870**
Status : **Answered**
Chosen Option : **4**

Q.8 Which of the following pair of dances belongs to Kerala?

Ans
1. Sattriya and Bharatanatyam
2. Kathakali and Mohiniyattam
3. Kathakali and Kuchipudi
4. Mohiniyattam and Kathak

Question ID : **264330141616**
Status : **Answered**
Chosen Option : **2**

Q.9 What is the ratio by mass of carbon and oxygen in carbon dioxide?

Ans
1. 3 : 8
2. 3 : 13
3. 3 : 1
4. 3 : 2

Question ID : **26433059454**
Status : **Answered**
Chosen Option : **1**

Q.10 Who was appointed as the Union Minister of Law and Justice in July 2021?

Ans
1. Narendra Singh Tomar
2. MN Pandey
3. Rajnath Singh
4. Kiren Rijiju

Question ID : **26433081855**
Status : **Answered**
Chosen Option : **1**

Q.11 Under _____ a new policy of "paramountcy" was initiated. In this policy the Company claimed that its authority was paramount or supreme, hence its power was greater than that of Indian states.

Ans
1. Charles Cornwallis
2. Thomas Munro
3. Lord Hastings
4. Robert Clive

Question ID : **26433082067**
Status : **Answered**
Chosen Option : **4**

Q.12 Which union territory has the highest sex ratio value according to the 2011 census?

Ans
1. Daman and Diu
2. Andaman and Nicobar Islands
3. Puducherry
4. Delhi

Question ID : **264330109505**
Status : **Answered**
Chosen Option : **3**

Q.13 The Kandariya Mahadeva temple, which is dedicated to Shiva and was constructed in 999 by the Chandela dynasty, is an example of which of the following styles of architecture?

Ans
1. Dravida style
2. Nagara style
3. Ahom style
4. Pagoda style

Question ID : **264330141648**
Status : **Answered**
Chosen Option : **4**

Q.14 Who among the following was the founder and director of the 'Darpana Academy of Performing Arts', an institute that focuses on training students in dance, drama, music and puppetry, in the city of Ahmedabad?

Ans
1. Amala Shankar
2. Sitara Devi
3. Padmini Chettur
4. Mrinalini Sarabhai

Question ID : **264330110263**
Status : **Answered**
Chosen Option : **3**

Q.15 From the given alternatives, identify the dwarf planet.

Ans
1. Pluto
2. Mercury
3. Neptune
4. Mars

Question ID : **264330141927**
Status : **Answered**
Chosen Option : **1**

Q.16 Which of the following is the oldest text of ancient India?

Ans
1. Mahabhashya
2. Arthashastra
3. Rig Veda
4. Manu Smriti

Question ID : **264330111364**
Status : **Answered**
Chosen Option : **2**

Q.17 The Jhelum River rises from which of the following sources?

Ans
1. Chemayungdung Glacier
2. Mansarovar Lake
3. Spring at Verinag
4. Rakas Lake

Question ID : **26433089235**
Status : **Answered**
Chosen Option : **2**

Q.18 According to recent UNFPA estimates, 68 per cent of India's population is between _____ years of age in 2022.

Ans
1. 10 and 19
2. 10 and 24
3. 15 and 29
4. 15 and 64 ✔

Question ID : **264330111347**
Status : **Answered**
Chosen Option : **3**

Q.19 How many Fundamental Duties are there in the Indian Constitution?

Ans
1. 11 ✔
2. 9
3. 12
4. 10

Question ID : **264330110782**
Status : **Answered**
Chosen Option : **4**

Q.20 भारत में संघ की कार्यपालिका शक्ति _____ को प्राप्त है।

Ans
1. प्रधानमंत्री
2. मुख्य न्यायमूर्ति
3. उप राष्ट्रपति
4. राष्ट्रपति ✔

Question ID : **26433055542**
Status : **Answered**
Chosen Option : **4**

Q.21 There shall be a _____ with the Prime Minister at the head to aid and advise the President of India.

Ans
1. Council of States
2. Council of Ministers ✔
3. Advocate General
4. Attorney General for India

Question ID : **264330110596**
Status : **Answered**
Chosen Option : **2**

Q.22 Which of the following does NOT belong to class Insecta?

Ans
1. Cockroach
2. Mosquito
3. Scorpion ✔
4. Silverfish

Question ID : **26433064138**
Status : **Answered**
Chosen Option : **4**

Q.23 What is the distance between the two goal posts in a football match?

Ans
✔ 1. 7.32 m
✘ 2. 8.32 m
✘ 3. 9.32 m
✘ 4. 6.32 m

Question ID : **26433054704**
Status : **Answered**
Chosen Option : **2**

Q.24 Peeling, cutting or crushing onion tissue releases which enzyme that makes our eyes water?

Ans
✘ 1. Xylanases
✘ 2. Bordelaises
✔ 3. Allinases
✘ 4. Pectinases

Question ID : **26433055146**
Status : **Answered**
Chosen Option : **1**

Q.25 Which of the following women personalities has the honour of being a 'Double Medalist' at the Olympics?

Ans
✘ 1. Sakshi Malik
✘ 2. Saina Nehwal
✘ 3. Karnam Malleswari
✔ 4. P V Sindhu

Question ID : **26433092455**
Status : **Answered**
Chosen Option : **4**

Section : **Quantitative Aptitude**

Q.1 The value of cosec 41° – sec 49° is:

Ans
✘ 1. 1
✔ 2. 0
✘ 3. $\frac{1}{4}$
✘ 4. $\frac{1}{2}$

Question ID : **264330141579**
Status : **Answered**
Chosen Option : **2**

Q.2 For what value of p does the system of equations 18x + 36y + 45 = 0 and px - 54y + 67 = 0 have no solution?

Ans
1. 54
2. −27
3. −36
4. 27

Question ID : **264330126546**
Status : **Not Answered**
Chosen Option : **--**

Q.3 विक्टोरिया ने ऐसी वस्तुएँ खरीदीं जिनका संयुक्त अंकित मूल्य $4,00,000 था। उसे नकद में किए गए भुगतान के हिस्से पर 10% की छूट और क्रेडिट कार्ड के माध्यम से किए गए भुगतान के हिस्से पर 2% अधिभार की पेशकश की गई थी। यदि विक्टोरिया ने कुल $3,78,000 का भुगतान किया, तो उसने क्रेडिट कार्ड के माध्यम से अधिभार सहित कितना भुगतान किया?

Ans
1. $1,53,000
2. $1,58,100
3. $1,63,200
4. $1,47,900

Question ID : **264330103268**
Status : **Answered**
Chosen Option : **2**

Q.4 Two numbers are in the ratio of 7 : 6. If the difference between their squares is 637, then the numbers are:

Ans
1. 49 and 42
2. 49 and 12
3. 43 and 36
4. 14 and 12

Question ID : **264330141372**
Status : **Answered**
Chosen Option : **1**

Q.5 Two triangles PRS and DEF are similar whose perimeters are 36 cm and 40 cm, respectively. If length of DE is 10 cm, then what is the length (in cm) of PR?

Ans
1. 15
2. 9
3. 8
4. 12

Question ID : **264330130043**
Status : **Answered**
Chosen Option : **2**

Q.6 A car starts running at an initial speed of 60km/h, with its speed increasing every hour by 10km/h. How many hours will it take to cover a distance of 1210km?

Ans
1. 12
2. 8
3. 10
4. 11

Question ID : **264330103425**
Status : **Answered**
Chosen Option : **4**

Q.7 Muskan buys two kg of pulses for ₹400 and sells it for ₹440. She also uses the weight of 850 gm instead of 1 kg. What is Muskan's actual profit percentage?

Ans
1. 30%
2. 27%
3. $25\frac{15}{17}\%$
4. $29\frac{7}{17}\%$ ✔

Question ID : **264330123976**
Status : **Answered**
Chosen Option : **4**

Q.8 13 विद्यार्थियों के औसत अंक 67 हैं। यदि पहले सात विद्यार्थियों के औसत अंक 61 हैं और अंतिम सात विद्यार्थियों के औसत अंक 65 हैं, तो सातवें विद्यार्थी के अंक क्या हैं?

Ans
1. 11 ✔
2. 9
3. 7
4. 6

Question ID : **264330126172**
Status : **Answered**
Chosen Option : **1**

Q.9 Mohan divides 14817 by a certain number. If the quotient and the remainder he gets are 98 and 117, respectively, then the divisor is:

Ans
1. 150 ✔
2. 145
3. 155
4. 140

Question ID : **26433090296**
Status : **Answered**
Chosen Option : **2**

Q.10 The driver of a car travelling at a speed of 60 km/h decides to slow down to 40 km/h after covering half of the distance. What is the average speed of the car (in km/h)?

Ans
1. 30
2. 36
3. 42
4. 48 ✔

Question ID : **26433091530**
Status : **Answered**
Chosen Option : **4**

Q.11

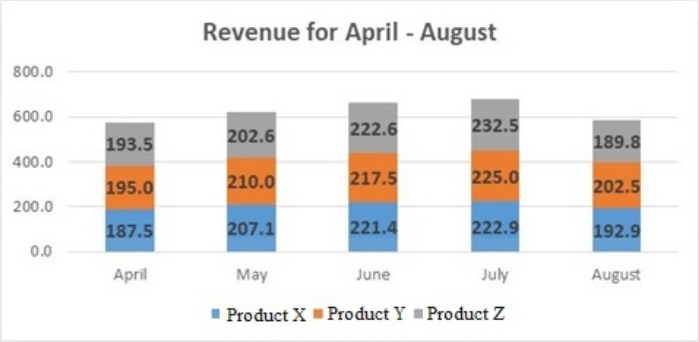

The following diagram shows the revenue (in million USD) of a company for five months. What is the average revenue (in million USD) of Product Y?

Ans
✔ 1. 210
✘ 2. 209
✘ 3. 211.2
✘ 4. 212.5

Question ID : **26433096362**
Status : **Answered**
Chosen Option : **1**

Q.12 A merchant purchases a smartwatch for ₹1,800 and fixes its list price in such a way that, after allowing a discount of 10%, he earns a profit of 22%. The list price of the smartwatch (in ₹) is:

Ans
✔ 1. 2440
✘ 2. 2450
✘ 3. 2520
✘ 4. 2180

Question ID : **264330102351**
Status : **Answered**
Chosen Option : **4**

Q.13

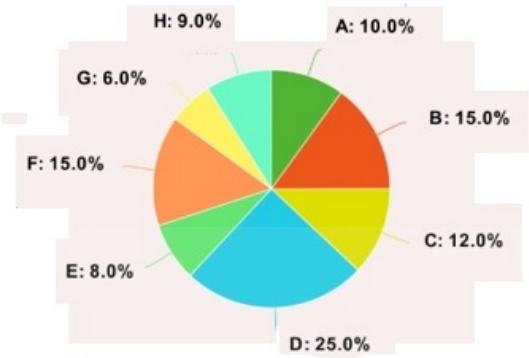

The following pie chart shows the number of workers of different categories A, B, C, D, E, F, G and H of a factory in 1995.

What is the central angle (angular value) for the category D of the pie chart?

Ans
1. 30°
2. 60°
3. 90°
4. 80°

Question ID : **26433066388**
Status : **Answered**
Chosen Option : **3**

Q.14 Which of the following numbers will completely divide $(6^{61} + 6^{62} + 6^{63} + 6^{64})$?

Ans
1. 10
2. 13
3. 7
4. 11

Question ID : **26433086268**
Status : **Answered**
Chosen Option : **3**

Q.15

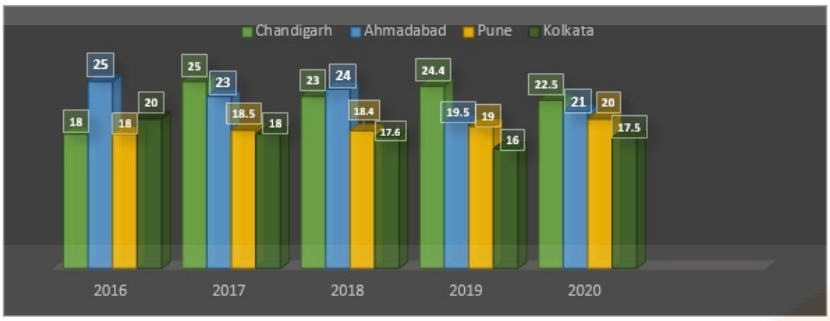

The given graph shows the number (in hundreds) of trees axed in four cities during the period 2016-2020.

Find the average number of trees axed from all the four cities in 2019 (neglect the decimal part).

Ans
1. 1792
2. 1952
3. 1800
4. 1972

Question ID : **264330100285**
Status : **Answered**
Chosen Option : **2**

Q.16 Two numbers are, respectively, 16% and 30% less than a third number. The ratio of the two numbers is:

Ans
1. 5 : 8
2. 5 : 7
3. 8 : 5
4. 6 : 5

Question ID : **264330103543**
Status : **Answered**
Chosen Option : **4**

Q.17 Anita travelled a distance for 11 minutes at the speed of 35 km/h in an autorikshaw. She travelled for 11 minutes in a taxi at 55 km/h and finally she travelled for 11 minutes by bus at 42 km/h to reach home. Find her average speed for the whole journey.

Ans
1. 34 km/h
2. 54 km/h
3. 44 km/h
4. 64 km/h

Question ID : **26433063889**
Status : **Answered**
Chosen Option : **3**

Q.18 **The area of the triangle whose sides are 3 cm, 5 cm, and 6 cm is:**

Ans

✗ 1. $\sqrt{14}$ cm^2

✓ 2. $2\sqrt{14}$ cm^2

✗ 3. $4\sqrt{14}$ cm^2

✗ 4. $3\sqrt{14}$ cm^2

Question ID : **26433081618**
Status : **Answered**
Chosen Option : **2**

Q.19 **In an election between two candidates, 80% of the voters cast their votes, out of which 10% of the votes were declared invalid. A candidate got 9,936 votes which were 60% of the total valid votes. Find the total number of voters enrolled in that election.**

Ans

✗ 1. 24000

✓ 2. 23000

✗ 3. 25500

✗ 4. 24320

Question ID : **26433083032**
Status : **Answered**
Chosen Option : **4**

Q.20 **The monthly income of a person was Rs.80,000 and his monthly expenditure was Rs.45,000. Next year, his income increased by 16% and his expenditure increased by 8%. Find the percentage increase in his savings (correct to 2 decimal places).**

Ans

✗ 1. 25.35%

✓ 2. 26.29%

✗ 3. 30.25%

✗ 4. 44.36%

Question ID : **264330141378**
Status : **Answered**
Chosen Option : **2**

Q.21 **Which of the following is perfectly divisible by 11?**

Ans

✗ 1. 57464054

✓ 2. 57464044

✗ 3. 57463822

✗ 4. 57463823

Question ID : **264330129983**
Status : **Answered**
Chosen Option : **2**

Q.22 At what rate per annum will the simple interest on Rs.550 be Rs.33 in 3 years?

Ans
1. 5%
2. 2%
3. 6%
4. 3%

Question ID : **26433075498**
Status : **Answered**
Chosen Option : **2**

Q.23 The diagonal (in cm) of a cuboid with dimensions 9cm × 12cm × 20cm is:

Ans
1. 9
2. 12
3. 25
4. 20

Question ID : **26433082930**
Status : **Answered**
Chosen Option : **3**

Q.24 Solve $\left(\frac{9}{8}+\frac{8}{9}\right)^2-\left(\frac{9}{8}-\frac{8}{9}\right)^2$.

Ans
1. 4
2. 1
3. 8
4. 2

Question ID : **264330141410**
Status : **Answered**
Chosen Option : **3**

Q.25 What sum of money amounts to Rs. 2,600 in 2 years and to Rs. 2,700 in 3 years at a fixed rate of simple interest annually?

Ans
1. Rs. 2,300
2. Rs. 2,200
3. Rs. 2,600
4. Rs. 2,400

Question ID : **26433064916**
Status : **Answered**
Chosen Option : **4**

Section : **English Language**

Q.1 Select the most appropriate ANTONYM of the underlined word.
My cousin's <u>fanatical</u> views made him very unpopular with his friends.

Ans
1. Apathetic
2. Impartial
3. Weary
4. Moderate

Question ID : **26433073369**
Status : **Answered**
Chosen Option : **1**

Q.2 **The following sentence has been split into four segments. Identify the segment that contains a grammatical error.**

After that long afternoon, / when I quietly entered her room / to hand over the packet to her, / she asked me to sit reluctant

Ans
✔ 1. she asked me to sit reluctant
✘ 2. After that long afternoon,
✘ 3. to hand over the packet to her,
✘ 4. when I quietly entered her room

Question ID : **26433055585**
Status : **Answered**
Chosen Option : **2**

Q.3 **Select the option that expresses the given sentence in direct speech.**
Anant said that he was feeling sleepy.

Ans
✘ 1. Anant said, “He was feeling sleepy.”
✘ 2. Anant said, “I was feeling sleepy.”
✘ 3. “I was feeling sleepy,” says Anant.
✔ 4. Anant said, “I am feeling sleepy.”

Question ID : **264330134143**
Status : **Answered**
Chosen Option : **3**

Q.4 **Select the option that can be used as a one-word substitute for the given group of words.**

Something which lasts forever

Ans
✘ 1. Transitory
✘ 2. Memorable
✘ 3. Pertinent
✔ 4. Eternal

Question ID : **26433073906**
Status : **Answered**
Chosen Option : **4**

Q.5 **Select the option that expresses the given sentence in active voice.**
A diamond necklace was to be bought by my wife.

Ans
✘ 1. My wife were to buy a diamond necklace.
✔ 2. My wife was to buy a diamond necklace.
✘ 3. My wife was to buy a necklace of diamond.
✘ 4. My wife was buying a diamond necklace.

Question ID : **26433084725**
Status : **Answered**
Chosen Option : **2**

Q.6 Select the most appropriate synonym of the underlined word.

We always love to get the updated version of gadgets we use.

Ans
✔ 1. Latest
✘ 2. Refurbished
✘ 3. Corrected
✘ 4. Old

Question ID : **26433089383**
Status : **Answered**
Chosen Option : **1**

Q.7 Select the most appropriate option to fill in the blank.
_____ for an hour made me lose my breath.

Ans
✘ 1. Sitting
✘ 2. Sleeping
✔ 3. Walking
✘ 4. Eating

Question ID : **26433098877**
Status : **Answered**
Chosen Option : **3**

Q.8 Select the INCORRECTLY spelt word.

Ans
✘ 1. Violence
✘ 2. Tyranny
✘ 3. Valorous
✔ 4. Persuesive

Question ID : **26433088410**
Status : **Answered**
Chosen Option : **1**

Q.9 Select the most appropriate ANTONYM of the given word from the following sentence.
Elegant
The table cloth on my brother's study table was classic and splendid, yet my mother found it very awkward and odd.

Ans
✘ 1. Classic
✘ 2. Odd
✘ 3. Splendid
✔ 4. Awkward

Question ID : **26433072813**
Status : **Not Answered**
Chosen Option : **--**

Q.10 Select the most appropriate option to fill in the blank.
Ravi _____ to my house yesterday.

Ans
✘ 1. left
✔ 2. came
✘ 3. come
✘ 4. go

Question ID : **26433098872**
Status : **Answered**
Chosen Option : **2**

Q.11 Select the most appropriate meaning of the given idiom.
Hand and glove

Ans
✗ 1. Oppressive
✓ 2. Intimate
✗ 3. Discourage
✗ 4. Enemy

Question ID : **26433086332**
Status : **Answered**
Chosen Option : **1**

Q.12 Select the most appropriate synonym of the given word.

Paranoia

Ans
✗ 1. Assurance
✓ 2. Anxiety
✗ 3. Belief
✗ 4. Faith

Question ID : **26433060979**
Status : **Answered**
Chosen Option : **2**

Q.13 Identify the sentence that contains no spelling errors.

Ans
✗ 1. Drones are imployed for a variety of purposes, including transporting commodities, acisting in search and rescue efforts, etc.
✓ 2. Drones are employed for a variety of purposes, including transporting commodities, assisting in search and rescue efforts, etc.
✗ 3. Drones are imployed for a variety of purposes, including transporting commodities, assisting in search and resque efforts, etc.
✗ 4. Drones are employed for a variety of purposes, including transporting comodities, assisting in search and resque efforts, etc.

Question ID : **26433088540**
Status : **Answered**
Chosen Option : **2**

Q.14 Select the most appropriate option to fill in the blank.
It is only a rope, she _____ herself, though it looked very much like a snake.

Ans
✗ 1. retained
✗ 2. replied
✗ 3. remembered
✓ 4. reassured

Question ID : **26433098875**
Status : **Answered**
Chosen Option : **4**

Q.15 Select the option that expresses the given sentence in direct speech.

Bidding farewell to me, my juniors wished me a bright and successful career ahead.

Ans

✗ 1. Bidding farewell to me, my juniors inquired, "Wish you a bright and successful career ahead."

✗ 2. Bidding farewell to me, my juniors said to themselves, "Wish you a bright and successful career ahead."

✓ 3. Bidding farewell to me, my juniors said to me, "Wish you a bright and successful career ahead."

✗ 4. Bidding farewell to me, my juniors wish me, "Wish you a bright and successful career ahead."

Question ID : **26433099083**
Status : **Answered**
Chosen Option : **3**

Comprehension:

In the following passage, some words have been deleted. Read the passage carefully and select the most appropriate option to fill in each blank.

Many parents think of overweight children as 'cute' and cuddly. However, obesity must not be (1)_____ as a healthy sign. (2)_____ obese children grow up, they will be more prone (3)_____ health problems like high blood pressure (4)_____ diabetes. Today, overweight children are becoming a common (5)_____ in many countries.

SubQuestion No : 16

Q.16 Select the most appropriate option to fill in blank number 1.

Ans

✓ 1. seen

✗ 2. casted

✗ 3. keen

✗ 4. wasted

Question ID : **26433099099**
Status : **Answered**
Chosen Option : **1**

Comprehension:

In the following passage, some words have been deleted. Read the passage carefully and select the most appropriate option to fill in each blank.

Many parents think of overweight children as 'cute' and cuddly. However, obesity must not be (1)_____ as a healthy sign. (2)_____ obese children grow up, they will be more prone (3)_____ health problems like high blood pressure (4)_____ diabetes. Today, overweight children are becoming a common (5)_____ in many countries.

SubQuestion No : 17

Q.17 Select the most appropriate option to fill in blank number 2.

Ans

✓ 1. When

✗ 2. Then

✗ 3. Here

✗ 4. There

Question ID : **26433099100**
Status : **Answered**
Chosen Option : **1**

Comprehension:

In the following passage, some words have been deleted. Read the passage carefully and select the most appropriate option to fill in each blank.

Many parents think of overweight children as 'cute' and cuddly. However, obesity must not be (1)_____ as a healthy sign. (2)_____ obese children grow up, they will be more prone (3)_____ health problems like high blood pressure (4)_____ diabetes. Today, overweight children are becoming a common (5)_____ in many countries.

SubQuestion No : 18

Q.18 Select the most appropriate option to fill in blank number 3.

Ans

✗ 1. the

✗ 2. on

✗ 3. for

✓ 4. to

Question ID : **26433099101**
Status : **Answered**
Chosen Option : **4**

Comprehension:

In the following passage, some words have been deleted. Read the passage carefully and select the most appropriate option to fill in each blank.

Many parents think of overweight children as 'cute' and cuddly. However, obesity must not be (1)_____ as a healthy sign. (2)_____ obese children grow up, they will be more prone (3)_____ health problems like high blood pressure (4)_____ diabetes. Today, overweight children are becoming a common (5)_____ in many countries.

SubQuestion No : 19

Q.19 Select the most appropriate option to fill in blank number 4.

Ans

✓ 1. or

✗ 2. if

✗ 3. either

✗ 4. nor

Question ID : **26433099102**
Status : **Answered**
Chosen Option : **1**

Comprehension:

In the following passage, some words have been deleted. Read the passage carefully and select the most appropriate option to fill in each blank.

Many parents think of overweight children as 'cute' and cuddly. However, obesity must not be (1)_____ as a healthy sign. (2)_____ obese children grow up, they will be more prone (3)_____ health problems like high blood pressure (4)_____ diabetes. Today, overweight children are becoming a common (5)_____ in many countries.

SubQuestion No : 20

Q.20 Select the most appropriate option to fill in blank number 5.

Ans

✗ 1. thing

✗ 2. find

✗ 3. solution

✓ 4. sight

Question ID : **26433099103**
Status : **Answered**
Chosen Option : **4**

Comprehension:

Read the given passage and answer the question that follows.
Time is the essence of life. It is the wealth given to us by God. Everyday all of us get 24 hours; nothing less, nothing more. Now, it is up to us how we use it. People who know how to make the best use of every moment easily open the doors of success in their lives and those who misuse time get failures one after the other. There is a saying that, "Spent time and spent words cannot come back." Everybody is tied by the limits of time. Work wins appreciation only when it gets completed in a requisite time frame. Beyond the time allotted, work loses all its utility, however good may have been its quality. Just as falling of rains after the crops have dried up have no use; likewise, when the time is past the deadline, the work loses its importance and value. When iron is hot it can be cast into whichever shape we want. Once it gets cold nothing can be made out of it, however much we may beat the same. In the same way, a person who has learnt to wisely use his time and has understood how to cast himself according to the need of the time has actually learnt the true mantra of life. Shakespeare wrote in one of his plays, "I wasted time, and now doth time waste me." It is true that a person who wastes even a little bit of time loses wonderful opportunities that he could have otherwise availed of by utilising that time. All the great leaders have one thing in common. They wisely utilise every moment of their time. When other people are busy in wasting time in laziness, great men are busy in making plans for the future. There is no person in history who wasted his time and still managed to achieve greatness. Therefore, there is great need to manage time wisely. "Careful Time Management" refers to careful planning of time and sincere execution of this plan. This is the only mantra to attain success in any endeavour. A simple change in outlook and some modification in one's daily routine can result in a big jump forward towards greater achievements.

SubQuestion No : 21

Q.21 Select the most appropriate synonym of the word 'endeavour' given in the second paragraph.

Ans
✗ 1. Quit
✗ 2. Idle
✗ 3. Drop
✓ 4. Attempt

Question ID : **264330121507**
Status : **Answered**
Chosen Option : **4**

Comprehension:

Read the given passage and answer the question that follows.
Time is the essence of life. It is the wealth given to us by God. Everyday all of us get 24 hours; nothing less, nothing more. Now, it is up to us how we use it. People who know how to make the best use of every moment easily open the doors of success in their lives and those who misuse time get failures one after the other. There is a saying that, "Spent time and spent words cannot come back." Everybody is tied by the limits of time. Work wins appreciation only when it gets completed in a requisite time frame. Beyond the time allotted, work loses all its utility, however good may have been its quality. Just as falling of rains after the crops have dried up have no use; likewise, when the time is past the deadline, the work loses its importance and value. When iron is hot it can be cast into whichever shape we want. Once it gets cold nothing can be made out of it, however much we may beat the same. In the same way, a person who has learnt to wisely use his time and has understood how to cast himself according to the need of the time has actually learnt the true mantra of life. Shakespeare wrote in one of his plays, "I wasted time, and now doth time waste me." It is true that a person who wastes even a little bit of time loses wonderful opportunities that he could have otherwise availed of by utilising that time. All the great leaders have one thing in common. They wisely utilise every moment of their time. When other people are busy in wasting time in laziness, great men are busy in making plans for the future. There is no person in history who wasted his time and still managed to achieve greatness. Therefore, there is great need to manage time wisely. "Careful Time Management" refers to careful planning of time and sincere execution of this plan. This is the only mantra to attain success in any endeavour. A simple change in outlook and some modification in one's daily routine can result in a big jump forward towards greater achievements.

SubQuestion No : 22

Q.22 What should be done in order to achieve success in whatever you do?

Ans
✗ 1. Doing quality work
✓ 2. Planning of one's time
✗ 3. Keeping your routine same
✗ 4. Keeping your outlook fixed

Question ID : **264330121504**
Status : **Answered**
Chosen Option : **1**

Comprehension:

Read the given passage and answer the question that follows.
Time is the essence of life. It is the wealth given to us by God. Everyday all of us get 24 hours; nothing less, nothing more. Now, it is up to us how we use it. People who know how to make the best use of every moment easily open the doors of success in their lives and those who misuse time get failures one after the other. There is a saying that, "Spent time and spent words cannot come back." Everybody is tied by the limits of time. Work wins appreciation only when it gets completed in a requisite time frame. Beyond the time allotted, work loses all its utility, however good may have been its quality. Just as falling of rains after the crops have dried up have no use; likewise, when the time is past the deadline, the work loses its importance and value. When iron is hot it can be cast into whichever shape we want. Once it gets cold nothing can be made out of it, however much we may beat the same. In the same way, a person who has learnt to wisely use his time and has understood how to cast himself according to the need of the time has actually learnt the true mantra of life. Shakespeare wrote in one of his plays, "I wasted time, and now doth time waste me." It is true that a person who wastes even a little bit of time loses wonderful opportunities that he could have otherwise availed of by utilising that time. All the great leaders have one thing in common. They wisely utilise every moment of their time. When other people are busy in wasting time in laziness, great men are busy in making plans for the future. There is no person in history who wasted his time and still managed to achieve greatness. Therefore, there is great need to manage time wisely. "Careful Time Management" refers to careful planning of time and sincere execution of this plan. This is the only mantra to attain success in any endeavour. A simple change in outlook and some modification in one's daily routine can result in a big jump forward towards greater achievements.

SubQuestion No : 23

Q.23 What do great leaders have in common?

Ans
- ✗ 1. They follow a fixed daily routine.
- ✗ 2. They are not tied by limits of time.
- ✗ 3. They learn from failures.
- ✓ 4. They plan and use their time wisely.

Question ID : **264330121505**
Status : **Answered**
Chosen Option : **1**

Comprehension:

Read the given passage and answer the question that follows.
Time is the essence of life. It is the wealth given to us by God. Everyday all of us get 24 hours; nothing less, nothing more. Now, it is up to us how we use it. People who know how to make the best use of every moment easily open the doors of success in their lives and those who misuse time get failures one after the other. There is a saying that, "Spent time and spent words cannot come back." Everybody is tied by the limits of time. Work wins appreciation only when it gets completed in a requisite time frame. Beyond the time allotted, work loses all its utility, however good may have been its quality. Just as falling of rains after the crops have dried up have no use; likewise, when the time is past the deadline, the work loses its importance and value. When iron is hot it can be cast into whichever shape we want. Once it gets cold nothing can be made out of it, however much we may beat the same. In the same way, a person who has learnt to wisely use his time and has understood how to cast himself according to the need of the time has actually learnt the true mantra of life. Shakespeare wrote in one of his plays, "I wasted time, and now doth time waste me." It is true that a person who wastes even a little bit of time loses wonderful opportunities that he could have otherwise availed of by utilising that time. All the great leaders have one thing in common. They wisely utilise every moment of their time. When other people are busy in wasting time in laziness, great men are busy in making plans for the future. There is no person in history who wasted his time and still managed to achieve greatness. Therefore, there is great need to manage time wisely. "Careful Time Management" refers to careful planning of time and sincere execution of this plan. This is the only mantra to attain success in any endeavour. A simple change in outlook and some modification in one's daily routine can result in a big jump forward towards greater achievements.

SubQuestion No : 24

Q.24 Identify the tone of the passage.

Ans
- ✓ 1. Realistic
- ✗ 2. Sarcastic
- ✗ 3. Impractical
- ✗ 4. Aggressive

Question ID : **264330121506**
Status : **Answered**
Chosen Option : **1**

Comprehension:

Read the given passage and answer the question that follows.
Time is the essence of life. It is the wealth given to us by God. Everyday all of us get 24 hours; nothing less, nothing more. Now, it is up to us how we use it. People who know how to make the best use of every moment easily open the doors of success in their lives and those who misuse time get failures one after the other. There is a saying that, ‘‘Spent time and spent words cannot come back.’’ Everybody is tied by the limits of time. Work wins appreciation only when it gets completed in a requisite time frame. Beyond the time allotted, work loses all its utility, however good may have been its quality. Just as falling of rains after the crops have dried up have no use; likewise, when the time is past the deadline, the work loses its importance and value. When iron is hot it can be cast into whichever shape we want. Once it gets cold nothing can be made out of it, however much we may beat the same. In the same way, a person who has learnt to wisely use his time and has understood how to cast himself according to the need of the time has actually learnt the true mantra of life. Shakespeare wrote in one of his plays, ‘‘I wasted time, and now doth time waste me.’’ It is true that a person who wastes even a little bit of time loses wonderful opportunities that he could have otherwise availed of by utilising that time. All the great leaders have one thing in common. They wisely utilise every moment of their time. When other people are busy in wasting time in laziness, great men are busy in making plans for the future. There is no person in history who wasted his time and still managed to achieve greatness. Therefore, there is great need to manage time wisely. ‘‘Careful Time Management’’ refers to careful planning of time and sincere execution of this plan. This is the only mantra to attain success in any endeavour. A simple change in outlook and some modification in one’s daily routine can result in a big jump forward towards greater achievements.

SubQuestion No : 25

Q.25 Select the most appropriate ANTONYM of the word ‘laziness’ given in the second paragraph.

Ans

✗ 1. Indolent

✗ 2. Inactive

✓ 3. Industrious

✗ 4. Lethargic

Question ID : **264330121503**
Status : **Answered**
Chosen Option : **4**

Phase-XI/2023/Selection Posts and Selection Posts/Ladakh/2023

Roll Number	Selection Post
Candidate Name	Selection Post
Venue Name	ION DIGITAL ZONE IDZ TUPUDANA
Exam Date	30/06/2023
Exam Time	2:30 PM - 3:30 PM
Subject	Selection Post Matriculation Level

Section : **General Intelligence**

Q.1 Three statements are given followed by three conclusions numbered I, II and III. Assuming the statements to be true, even if they seem to be at variance with commonly known facts, decide which of the conclusions logically follow(s) from the statements.

Statements:
All rackets are lotions.
All lotions are wickets.
Some tables are wickets.

Conclusions:
I. Some wickets are rackets.
II. Some tables are lotions.
III. All lotions are rackets.

Ans
✗ 1. Only conclusions I and III follow
✗ 2. Only conclusions I and II follow
✗ 3. Only conclusion II follows
✓ 4. Only conclusion I follows

Question ID : **264330142959**
Status : **Answered**
Chosen Option : **4**

Q.2 Select the option that indicates the correct arrangement of the given words in a logical and meaningful order.
1. Chapter
2. Library
3. Book
4. Page
5. Sentence

Ans
✓ 1. 2, 3, 1, 4, 5
✗ 2. 5, 2, 3, 1, 4
✗ 3. 4, 5, 3, 1, 2
✗ 4. 3, 1, 2, 4, 5

Question ID : **264330125994**
Status : **Answered**
Chosen Option : **1**

Q.3 'A # B' means 'A is the brother of B'.
'A @ B' means 'A is the daughter of B'.
'A & B' means 'A is the husband of B'.
'A % B' means 'A is the wife of B'.
If S % D # F @ G & H @ J, then how is F related to J?

Ans
1. Sister's daughter
2. Daughter's daughter
3. Son's wife
4. Daughter

Question ID : **264330142901**
Status : **Answered**
Chosen Option : **2**

Q.4 Select the option that represents the letters that, when sequentially placed from left to right in the blanks below, will complete the letter series.

A_ M X _ Z _ X A Z _ _

Ans
1. Z A M M X
2. Z A X M X
3. Z A M M A
4. X A M M X

Question ID : **264330142850**
Status : **Answered**
Chosen Option : **1**

Q.5 Select the option that represents the letters which when sequentially placed from left to right in the blanks below will complete the letter series.
B _ _ C V _ N M _ V B _ M E _ B N M _ _

Ans
1. N M B D N W F V
2. N M B D N V F V
3. N M B C N W F V
4. N M B C N V F V

Question ID : **26433067545**
Status : **Answered**
Chosen Option : **2**

Q.6 Select the correct combination of mathematical signs to sequentially replace the * signs and to balance the given equation.
193 * 2 * 2 * 56 * 107 * 142

Ans
1. ×, ÷, +, –, =
2. ×, ÷, ×, –, =
3. –, +, ÷, ×, =
4. ÷, +, –, ×, =

Question ID : **264330142887**
Status : **Not Attempted and Marked For Review**
Chosen Option : **--**

Q.7 Three statements are followed by three conclusions numbered I, II and III. You have to consider these statements to be true, even if they seem to be at variance with commonly known facts. Decide which of the given conclusions logically follow(s) from the given statements.

Statement:
All papers are pulps.
All pulps are branches.
All branches are trees.

Conclusions:
(I) Some trees are papers.
(II) All pulps are papers.
(III) No pulp is a paper.

Ans
✔ 1. Only conclusion I follows
✘ 2. Either conclusion I or conclusion III follows
✘ 3. None of the conclusions follow
✘ 4. Only conclusion II follows

Question ID : **264330142974**
Status : **Answered**
Chosen Option : **1**

Q.8 Three statements are given, followed by three conclusions numbered I, II and III. Assuming the statements to be true, even if they seem to be at variance with commonly known facts, decide which of the conclusions logically follow(s) from the statements.

Statements:
All trucks are buses.
Some buses are bikes.
All bikes are planes.

Conclusions:
I. Some planes are buses.
II. Some buses are trucks.
III. All planes are trucks.

Ans
✘ 1. Only conclusions I and III follow
✘ 2. Only conclusions II and III follow
✘ 3. All the conclusions follow
✔ 4. Only conclusions I and II follow

Question ID : **26433092646**
Status : **Answered**
Chosen Option : **4**

Q.9 उस विकल्प का चयन कीजिए जो तीसरे शब्द से उसी प्रकार संबंधित है जिस प्रकार दूसरा शब्द पहले शब्द से संबंधित है। (शब्दों को अर्थपूर्ण हिंदी शब्दों के रूप में माना जाना चाहिए और शब्द में अक्षरों की संख्या/व्यंजनों/स्वरों की संख्या के आधार पर वे एक-दूसरे से संबंधित नहीं होने चाहिए।)

एंथ्रोपोलॉजी (Anthropology) : मनुष्य :: कॉन्कोलॉजी (Conchology) : ?

Ans
✔ 1. शंख/शीप (Shells)
✘ 2. खोपड़ी (Skull)
✘ 3. मिट्टी (Soil)
✘ 4. नाम (Names)

Question ID : **264330142870**
Status : **Answered**
Chosen Option : **2**

Q.10 Select the option that is related to the fifth term in the same way as the second term is related to the first term and the fourth term is related to the third term.
HOPE : QFIP :: CUTE : UFDV :: MARS : ?

Ans
1. SRAM
2. TQLB
3. RSMA
4. STNB

Question ID : **264330142839**
Status : **Answered**
Chosen Option : **4**

Q.11 Select the option that represents the letters that, when sequentially placed from left to right in the blanks below, will complete the letter series.

_ M _ _ U _ D _ _ M _ C U _ D C

Ans
1. U D C M C U D M
2. U D C M C U D U
3. U U C M C U D M
4. U D C U C U D M

Question ID : **264330142854**
Status : **Answered**
Chosen Option : **1**

Q.12 In a certain code language, 'CREDIT' is written as 'SHCFSD' and 'DEMAND' is written as 'CMZNFE'. How will 'FAMILY' be written in that language?

Ans
1. XKHNBG
2. GBNJMZ
3. EZLHKX
4. EBLHMX

Question ID : **26433056577**
Status : **Answered**
Chosen Option : **1**

Q.13 Select the correct combination of mathematical signs to sequentially replace the * signs and to balance the given equation.
14*7*88*37*47

Ans
1. +,×,=,−
2. −,+,=,×
3. =,−,×,+
4. ×,−,+,=

Question ID : **264330142884**
Status : **Not Attempted and Marked For Review**
Chosen Option : **--**

Q.14 'L & M' means 'L is the father of M'.
'L = M' means 'L is the sister of M'.
'L ^ M' means 'L is the son of M's brother'.
'L # M' means 'L is the wife of M'.
Which of the following options means, 'B is the father-in-law of D'?

Ans
1. B ^ A = C # D
2. A ^ B & C # D
3. B = C # A & D
4. D & A = C # B

Question ID : **26433086989**
Status : **Answered**
Chosen Option : **2**

Q.15 Select the option that is related to the fifth term in the same way as the second term is related to the first term and the fourth term is related to the third term.
FAST : UZHG :: SLOW : HOLD :: WALK : ?

Ans
1. ULAJ
2. DYSP
3. DZOP
4. LKWA

Question ID : **264330142843**
Status : **Answered**
Chosen Option : **3**

Q.16 उस विकल्प का चयन कीजिए जो तीसरे शब्द से उसी प्रकार संबंधित है जिस प्रकार दूसरा शब्द पहले शब्द से संबंधित है। (शब्दों को अर्थपूर्ण हिंदी शब्दों के रूप में माना जाना चाहिए और शब्द में अक्षरों की संख्या/व्यंजनों/स्वरों की संख्या के आधार पर वे एक-दूसरे से संबंधित नहीं होने चाहिए।)

सुस्ती (Lethargy) : सतर्कता (Alertness) :: क्रमिक (Gradual) : ?

Ans
1. नष्ट करना (Destroy)
2. विलाप (mourn)
3. उथला (Shallow)
4. आकस्मिक (Abrupt)

Question ID : **264330142860**
Status : **Answered**
Chosen Option : **4**

Q.17

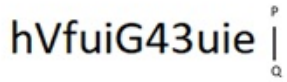

Select the correct mirror image of the given combination when the mirror is placed at 'PQ' as shown below.

Ans
1. 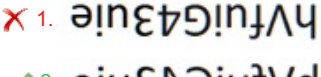
2. 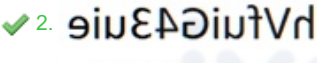
3. 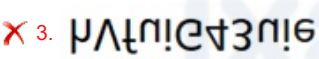
4. hVfuiG43uie

Question ID : **264330143277**
Status : **Answered**
Chosen Option : **2**

Q.18 Select the option that represents the correct order of the given words as they would appear in an English dictionary.
1. OBSCURE
2. OBLIQUE
3. OBLIGE
4. OBLIGATE
5. OBEY
6. OBJECT

Ans
✗ 1. 6, 5, 4, 3, 2, 1
✓ 2. 5, 6, 4, 3, 2, 1
✗ 3. 2, 6, 5, 4, 3, 1
✗ 4. 3, 6, 5, 4, 2, 1

Question ID : **264330142856**
Status : **Answered**
Chosen Option : **2**

Q.19 Which of the following numbers will replace the question mark (?) in the given series?
17, 21, 28, 38, 51, 67, ?

Ans
✓ 1. 86
✗ 2. 96
✗ 3. 88
✗ 4. 98

Question ID : **264330142985**
Status : **Answered**
Chosen Option : **1**

Q.20 In a certain code language, 'FRANK' is written as '121811422' and 'CRIED' is written as '618958'. How will 'GREAT' be written in that language?

Ans
✓ 1. 14185140
✗ 2. 14185240
✗ 3. 141810120
✗ 4. 14185120

Question ID : **26433056201**
Status : **Answered**
Chosen Option : **1**

Q.21

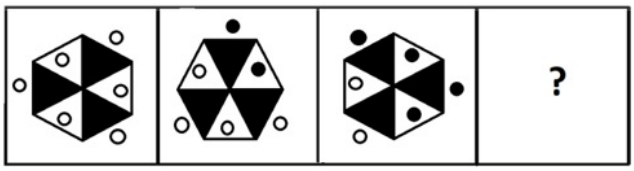

Select the correct figure from the answer figures which would replace the question mark (?).

Ans

✗ 1. 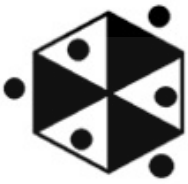

✗ 2. 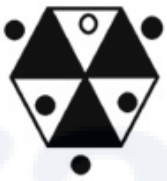

✓ 3. 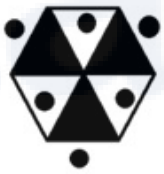

✗ 4. 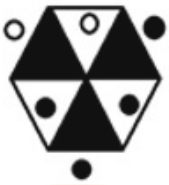

Question ID : **264330143266**
Status : **Not Attempted and Marked For Review**
Chosen Option : **--**

Q.22 **'A + B' means 'A is the father of B'.**
'A – B' means 'A is the sister of B'.
'A × B' means 'A is the mother of B'.
'A ÷ B' means 'A is the son of B'.
if P – Q + R ÷ S × T, then which of the following statements is NOT correct?

Ans
✗ 1. R is the nephew of P.

✗ 2. P is the sister-in-law of S.

✗ 3. Q is the husband of S.

✓ 4. S is the mother of Q.

Question ID : **26433095989**
Status : **Answered**
Chosen Option : **4**

Q.23

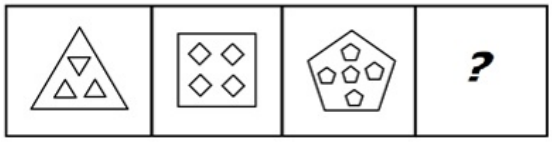

Select a suitable figure from the answer figures which would replace the question mark (?).

Ans

✔ 1. 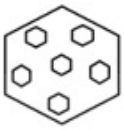

✘ 2. 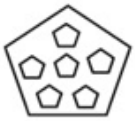

✘ 3. 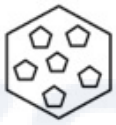

✘ 4. 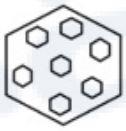

Question ID : **264330143291**
Status : **Answered**
Chosen Option : **1**

Q.24 Select the option that is related to the third term in the same way as the second term is related to the first term and the sixth term is related to the fifth term.
7: 1000 :: 4:? :: 9: 1728

Ans
✘ 1. 344
✘ 2. 340
✔ 3. 343
✘ 4. 348

Question ID : **264330142991**
Status : **Answered**
Chosen Option : **3**

Q.25 Select the option that indicates the correct arrangement of the given words in a logical and meaningful order.
1. House
2. Wall
3. Clay
4. Bricks
5. Room

Ans
✘ 1. 3, 2, 4, 5, 1
✘ 2. 3, 4, 1, 2, 5
✘ 3. 3, 5, 2, 4, 1
✔ 4. 3, 4, 2, 5, 1

Question ID : **264330125999**
Status : **Answered**
Chosen Option : **4**

Section : **General Awareness**

Q.1 Which foods is a good source of vitamin B12?

Ans
✔ 1. Meats
✘ 2. Fruits
✘ 3. Pulses
✘ 4. Vegetables

Question ID : **264330142724**
Status : **Answered**
Chosen Option : **3**

Q.2 Zangtalam is the folk dance of which Indian state?

Ans
✘ 1. Nagaland
✘ 2. Assam
✔ 3. Mizoram
✘ 4. West Bengal

Question ID : **264330141324**
Status : **Answered**
Chosen Option : **1**

Q.3 As per the 2011 census, what is the sex ratio of Daman & Diu?

Ans
✘ 1. 775
✘ 2. 678
✘ 3. 886
✔ 4. 618

Question ID : **264330109870**
Status : **Not Answered**
Chosen Option : **--**

Q.4 Amarsimha was one of the luminaries in the court of _____.

Ans
✔ 1. Chandragupta II
✘ 2. Kumaragupta
✘ 3. Chandragupta I
✘ 4. Samudragupta

Question ID : **264330108995**
Status : **Answered**
Chosen Option : **1**

Q.5 Who among the following unveiled a statue of Chhatrapati Shivaji Maharaj in Pune, Maharashtra, in March 2022?

Ans
✘ 1. Uddhav Thackeray
✘ 2. Ram Nath Kovind
✘ 3. Bhagat Singh Koshyari
✔ 4. Narendra Modi

Question ID : **26433090633**
Status : **Not Attempted and Marked For Review**
Chosen Option : **--**

Q.6 Which of the following is NOT a fundamental duty for Indian citizens?

Ans
✗ 1. To defend the country
✗ 2. To safeguard public property
✓ 3. To develop philosophical temper and spirit of enquiry
✗ 4. To protect and improve the natural environment

Question ID : **264330109836**
Status : **Answered**
Chosen Option : **3**

Q.7 Which of the following temples is built in the style of the Rekha Deula or the one with a curvilinear superstructure?

Ans
✗ 1. Kailasanathar Temple in Tamil Nadu
✓ 2. Sri Jagannath Temple in Odisha
✗ 3. Shree Padmanabhaswamy Temple in Kerala
✗ 4. Kandariya Mahadev Temple in Madhya Pradesh

Question ID : **26433090748**
Status : **Not Answered**
Chosen Option : **--**

Q.8 What was the capital of the Bahmani kingdom at the time of its foundation?

Ans
✗ 1. Ahmednagar
✗ 2. Bidar
✗ 3. Kolar
✓ 4. Gulbarga

Question ID : **26433065576**
Status : **Answered**
Chosen Option : **3**

Q.9 'Moon Walk' is an autobiographical work of which famous American dancer and singer?

Ans
✗ 1. Debbie Reynolds
✓ 2. Michael Jackson
✗ 3. Lindsey Stirling
✗ 4. Donna McKechnie

Question ID : **264330141397**
Status : **Answered**
Chosen Option : **2**

Q.10 How/By whom is the Attorney General of India appointed?

Ans
✗ 1. Voting by the Supreme Court judges
✓ 2. President
✗ 3. Prime Minister
✗ 4. UPSC

Question ID : **264330113428**
Status : **Answered**
Chosen Option : **1**

Q.11 Who was the recipient of Ustad Bismillah Khan Yuva Puraskar 2017 for Kathak?

Ans
1. Jitendra Maharaj
2. Rajendra Gangani
3. Geetanjali Lal
4. Vidha Lal

Question ID : **26433074826**
Status : **Not Answered**
Chosen Option : **--**

Q.12 Which is a flowerless, spore-producing plant that is usually a thin, horn-like, or needle-like capsule with spores that develops from a flat, green leaf?

Ans
1. Hornwort
2. Chara
3. Celandine
4. Riccia

Question ID : **264330142712**
Status : **Not Answered**
Chosen Option : **--**

Q.13 Which Indian Grandmaster defeated World No.1 Magnus Carlsen in the eighth round of the Airthings Masters, an online rapid chess tournament in February 2022?

Ans
1. Gukesh D
2. Nihal Sarin
3. Raunak Sidhwani
4. R Praggnanandhaa

Question ID : **26433054450**
Status : **Answered**
Chosen Option : **4**

Q.14 उड़ीसा में चावल को किस प्रकार की फसल माना जाता है?

Ans
1. व्यावसायिक
2. निर्वाह
3. बागवानी
4. रोपण

Question ID : **264330142769**
Status : **Answered**
Chosen Option : **1**

Q.15 Which of the following statements is INCORRECT about migration in India?

Ans
1. Migration may be rural to urban.
2. Migration does not depend on social factors.
3. Migration has pull and push factors.
4. It may be urban to rural areas.

Question ID : **264330142799**
Status : **Answered**
Chosen Option : **4**

Q.16 Who among the following founded the Asiatic Society in 1784 in Calcutta?

Ans
1. Jonathan Duncan
2. William Jones
3. Warren Hastings
4. Charles Eyre

Question ID : **26433065569**
Status : **Answered**
Chosen Option : **2**

Q.17 The Social Service League was founded in Bombay by:

Ans
1. Manabendra Nath Roy
2. Gopal Krishna Gokhale
3. Narayan Malhar Joshi
4. Mahadev Govind Ranade

Question ID : **26433089162**
Status : **Not Answered**
Chosen Option : **--**

Q.18 Papanasam Sivan was related to which of following music?

Ans
1. Carnatic
2. Punjabi
3. Khyal
4. Dhrupad

Question ID : **264330141205**
Status : **Not Answered**
Chosen Option : **--**

Q.19 The Padma Awardee 2021, Anshu Jamsenpa, has received the award for her illustrious achievements in which of the following fields?

Ans
1. Athletics
2. Basketball
3. Mountaineering
4. Swimming

Question ID : **264330142684**
Status : **Not Answered**
Chosen Option : **--**

Q.20 Which of the following rivers is a tributary of the Indus river system?

Ans
1. Sutlej
2. Son
3. Betwa
4. Kosi

Question ID : **26433082192**
Status : **Answered**
Chosen Option : **1**

Q.21 In June 2021, the Government of India extended the FAME India Scheme II that aims to give a boost to the development of Electric Vehicles until _____.

Ans
✔ 1. March 2024
✘ 2. March 2025
✘ 3. March 2023
✘ 4. March 2026

Question ID : **26433074177**
Status : **Not Attempted and Marked For Review**
Chosen Option : **--**

Q.22 Which of the following weight lifting styles is used in power lifting?

Ans
✘ 1. Straight lift
✔ 2. Dead lift
✘ 3. Clean and jerk
✘ 4. Power lift

Question ID : **264330142824**
Status : **Answered**
Chosen Option : **2**

Q.23 Which of the following states won the best tableau award at the Republic Day parade of 2022?

Ans
✘ 1. Gujarat
✘ 2. Meghalaya
✔ 3. Uttar Pradesh
✘ 4. Karnataka

Question ID : **264330141332**
Status : **Answered**
Chosen Option : **3**

Q.24 What is the average temperature usually in the hills of the western ghats?

Ans
✘ 1. Above 35°C
✘ 2. Below 15°C
✔ 3. Below 25°C
✘ 4. Above 25°C

Question ID : **264330142725**
Status : **Not Answered**
Chosen Option : **--**

Q.25 In 1887, whose experiment was an attempt to find the velocity of the Earth with respect to the hypothetical luminiferous ether?

Ans
✘ 1. James Clerk Maxwell
✔ 2. Michelson and Morley
✘ 3. Pieter Zeeman
✘ 4. Hendrik Antoon Lorentz

Question ID : **264330142735**
Status : **Not Answered**
Chosen Option : **--**

Section : **Quantitative Aptitude**

Q.1 Ajay offers his customers a discount of 20% on an overcoat and he still makes a profit of 28%. What is the actual cost of the overcoat marked at ₹1,800?

Ans
✔ 1. ₹1,125
✘ 2. ₹1,122
✘ 3. ₹1,124
✘ 4. ₹1,120

Question ID : **26433063404**
Status : **Answered**
Chosen Option : **2**

Q.2 The curved surface area of a cylindrical pillar is 528 m^2 and its volume is 1848 m^3. The ratio between its radius and height is _____.

Ans
✘ 1. 9 : 10
✔ 2. 7 : 12
✘ 3. 7 : 3
✘ 4. 9 : 5

Question ID : **26433063976**
Status : **Not Answered**
Chosen Option : **--**

Q.3 A motorboat, whose speed in 20 km/h in still water goes 75 km downstream and comes back in a total of 8 hours. The speed of the stream is:

Ans
✔ 1. 5 km/h
✘ 2. 6 km/h
✘ 3. 4.5 km /h
✘ 4. 6.5 km/h

Question ID : **264330142264**
Status : **Not Answered**
Chosen Option : **--**

Q.4 If 180 : y :: y : 245, and y > 0, find the value of y.

Ans
✘ 1. 220
✘ 2. 190
✘ 3. 200
✔ 4. 210

Question ID : **264330103271**
Status : **Answered**
Chosen Option : **4**

Q.5 What is the fourth proportional to the numbers 8, 66 and 112?

Ans
✘ 1. 784
✘ 2. 848
✔ 3. 924
✘ 4. 729

Question ID : **26433061899**
Status : **Answered**
Chosen Option : **3**

Q.6 What annual payment will discharge a debt of ₹38,700 due 4 years hence, at the rate of 5% per annum simple interest?

Ans
✔ 1. ₹9,000
✘ 2. ₹9,150
✘ 3. ₹9,100
✘ 4. ₹9,050

Question ID : **264330104194**
Status : **Not Attempted and Marked For Review**
Chosen Option : **--**

Q.7 The smallest six-digit number which is divisible by 12, 16, 24, 28 is:

Ans
✔ 1. 100128
✘ 2. 100190
✘ 3. 100180
✘ 4. 100160

Question ID : **26433082956**
Status : **Not Attempted and Marked For Review**
Chosen Option : **--**

Q.8 Mahesh buys a water cooler for ₹28,500 and sells it for ₹24,800. What is his loss percentage? (Correct to 2 decimal places)

Ans
✔ 1. 12.98%
✘ 2. 14.98%
✘ 3. 25.75%
✘ 4. 15.25%

Question ID : **26433082596**
Status : **Answered**
Chosen Option : **1**

Q.9 The average age of 17 persons is 37 years. The average age increases by 1 year when 2 new persons are included. What is the average age of the new persons?

Ans
✘ 1. $48\frac{1}{2}$
✘ 2. $36\frac{1}{2}$
✔ 3. $46\frac{1}{2}$
✘ 4. $38\frac{1}{2}$

Question ID : **26433061062**
Status : **Answered**
Chosen Option : **3**

Q.10 A class of 40 students took a mathematics test. 18 students had an average score of 75. The other students had an average score of 62. What is the average score of the entire class?

Ans
✔ 1. 67.85
✘ 2. 72.52
✘ 3. 68.50
✘ 4. 69.85

Question ID : **264330102320**
Status : **Answered**
Chosen Option : **1**

Q.11 Jay spends 50% of his monthly income on grocery and bills, 20% of his monthly income on buying clothes, 5% of his monthly income on medicines, and the remaining amount of ₹12,500 he saves. What is Jay's monthly income?

Ans
✘ 1. ₹45,000
✘ 2. ₹57,500
✘ 3. ₹65,000
✔ 4. ₹50,000

Question ID : **264330142516**
Status : **Answered**
Chosen Option : **4**

Q.12 The average age of 35 students in a group is 12 years. When the teacher's age is included, the average increases by one. What is the teacher's age?

Ans
✘ 1. 42 years
✔ 2. 48 years
✘ 3. 45 years
✘ 4. 39 years

Question ID : **264330142515**
Status : **Answered**
Chosen Option : **2**

Q.13 If a watch that is marked at ₹1,800 is being sold for ₹1,250, then the discount percentage at which the watch is being sold is:

Ans
✔ 1. $30\frac{5}{9}\%$
✘ 2. $28\frac{2}{9}\%$
✘ 3. $31\frac{3}{5}\%$
✘ 4. $32\frac{5}{9}\%$

Question ID : **264330129416**
Status : **Answered**
Chosen Option : **1**

Q.14 In a 1610 m race, Amarjeet reaches the final point in 91 seconds and Dinesh reaches the final point in 115 seconds. By how much distance does Amarjeet beat Dinesh?

Ans
1. 326 m
2. 340 m
3. 336 m
4. 330 m

Question ID : **26433063423**
Status : **Not Answered**
Chosen Option : **--**

Q.15 A reduction of 15% in the price of washing powder enables a purchaser to obtain 5 kg more for Rs.1,275. The original price of the washing powder per kg is:

Ans
1. Rs.40
2. Rs.35
3. Rs.45
4. Rs.50

Question ID : **26433075463**
Status : **Not Answered**
Chosen Option : **--**

Q.16 Anand can construct a wall in 4 days, while Rajan can complete the same work in 7 days. In how many days will Anand and Rajan construct the wall if they work together?

Ans
1. $2\frac{6}{11}$
2. $3\frac{6}{11}$
3. $2\frac{6}{13}$
4. $2\frac{5}{11}$

Question ID : **26433074567**
Status : **Answered**
Chosen Option : **1**

Q.17 The radius of the base of a solid right circular cone is 20 cm and its height is 21 cm. What is its total surface area (in cm^2)?

Ans
1. 760π
2. 980π
3. 890π
4. 680π

Question ID : **264330142755**
Status : **Not Answered**
Chosen Option : **--**

Q.18 16 men can dig a ditch 24 m long in 18 days, working 6 hours a day. How many more men should be engaged to dig a similar ditch 42 m long in 9 days, each man now working 12 hours per day?

Ans
1. 14
2. 10
3. 12
4. 9

Question ID : **264330142259**
Status : **Answered**
Chosen Option : **3**

Q.19 The retail price of a fan is Rs.2,530. If the manufacturer gains 10%, the wholesale dealer gains 15% and the retailer gains 25%, then the cost of the product is:

Ans
1. Rs.1,500
2. Rs.1,800
3. Rs.1,600
4. Rs.1,700

Question ID : **26433082371**
Status : **Not Answered**
Chosen Option : **--**

Q.20 What is the annual payment Sunil should pay (in ₹) to clear his debt of ₹15,750, which he borrowed from his cousin and promised to return in 3 years at 5% simple interest?

Ans
1. 4,800
2. 5,000
3. 2,500
4. 4,850

Question ID : **264330104258**
Status : **Not Answered**
Chosen Option : **--**

Q.21 A sum becomes triple in 9 years. Find the annual rate of simple interest.

Ans
1. $33\frac{1}{3}\%$
2. $22\frac{2}{9}\%$
3. $27\frac{1}{9}\%$
4. $38\frac{2}{9}\%$

Question ID : **264330142668**
Status : **Answered**
Chosen Option : **2**

Q.22 In an election, 15% of the voters on the voters list did not cast their votes and 100 voters cast their ballot paper blank. There were only two candidates Ram and Shyam. The winner, Ram, was supported by 69% of all the voters in the list and he got 630 votes more than Shyam. Find the number of voters on the list.

Ans
1. 1200
2. 1000
3. 1100
4. 1300

Question ID : **26433075527**
Status : **Not Answered**
Chosen Option : **--**

Q.23 Anil buys a shirt for ₹1,400 and sells it at a loss of 15%. What is the selling price of the shirt?

Ans
1. ₹1,250
2. ₹1,190
3. ₹1,140
4. ₹ 1,200

Question ID : **264330142584**
Status : **Answered**
Chosen Option : **2**

Q.24 When 151314 is divided by 15, the remainder is:

Ans
1. 11
2. 6
3. 9
4. 7

Question ID : **264330126161**
Status : **Answered**
Chosen Option : **3**

Q.25 Shivam can do a piece of work in 6 days and Vivek in 24 days. They started work together but Shivam left the work 3 days before its completion. In how many days was the work completed?

Ans
1. $7\frac{4}{5}$ days
2. $7\frac{2}{5}$ days
3. $7\frac{3}{5}$ days
4. $7\frac{1}{5}$ days

Question ID : **26433074943**
Status : **Not Answered**
Chosen Option : **--**

Section : **English Language**

Q.1 **Select the INCORRECTLY spelt word.**

Ans
✔ 1. Bureacracy
✘ 2. Bequeath
✘ 3. Beverage
✘ 4. Beguile

Question ID : **26433073879**
Status : **Marked For Review**
Chosen Option : **2**

Q.2 **Select the correct indirect narration of the given sentence.**
Aravind said, "Let us wait for the cab."

Ans
✔ 1. Aravind proposed that they should wait for the cab.
✘ 2. Aravind proposed that they should has wait for the cab.
✘ 3. Aravind proposes that let we waited for the cab.
✘ 4. Aravind propose that they should been wait for the cab.

Question ID : **264330132877**
Status : **Answered**
Chosen Option : **1**

Q.3 **Select the most appropriate ANTONYM of the word 'Decipher' from the given sentence.**

Many sculptures of our history are like the unravelled path as we cannot garble and there is a lot of work that is yet to be interpreted or translated.

Ans
✘ 1. Unravelled
✔ 2. Garble
✘ 3. Interpreted
✘ 4. Translated

Question ID : **26433071887**
Status : **Answered**
Chosen Option : **1**

Q.4 **Select the option that expresses the given sentence in active voice.**
The shop owners were requested to close the shops by the agitators.

Ans
✘ 1. The agitators request the shop owners to close the shops.
✘ 2. The agitators have requested the shop owners to close the shops.
✘ 3. The agitators are requesting the shop owners to close the shops.
✔ 4. The agitators requested the shop owners to close the shops.

Question ID : **264330132821**
Status : **Answered**
Chosen Option : **4**

Q.5 **Select the idiom that gives the most appropriate meaning of the underlined phrase in the following sentence.**

Our secretary is always in the mood for an argument. He must <u>learn to keep quiet</u>.

Ans
✘ 1. To go through
✘ 2. To turn up
✘ 3. To take off
✔ 4. To hold his tongue

Question ID : **26433086437**
Status : **Answered**
Chosen Option : **4**

Q.6 **Fill in the blank with the most appropriate word that can be used here based on the given context.**

Macaulay _____ the western education system in India.

Ans
✔ 1. introduced
✘ 2. improvising
✘ 3. accepting
✘ 4. revisiting

Question ID : **26433059830**
Status : **Answered**
Chosen Option : **1**

Q.7 **Select the INCORRECTLY spelt word.**

Ans
✘ 1. Bourgeoisie
✘ 2. Burlesque
✔ 3. Burgaler
✘ 4. Beggar

Question ID : **26433088823**
Status : **Answered**
Chosen Option : **1**

Q.8 **Select the most appropriate meaning of the underlined idiom.**

We must <u>draw the line</u> somewhere as living expenses are increasing daily.

Ans
✔ 1. Fix the limit
✘ 2. Line up expenses
✘ 3. Fix the broken line
✘ 4. Draw a straight line

Question ID : **26433098329**
Status : **Answered**
Chosen Option : **1**

Q.9 **Select the option that can be used as a one-word substitute for the given group of words.**

A place where coins are made

Ans
✘ 1. Furnace
✘ 2. Mine
✔ 3. Mint
✘ 4. Factory

Question ID : **26433060347**
Status : **Answered**
Chosen Option : **3**

Q.10 **Select the most appropriate meaning of the underlined segment in the given sentence.**

Reghu's been trying to <u>keep a lid on</u> his emotions, but every now and then his anger erupts.

Ans
✗ 1. make things difficult for someone
✗ 2. either take less care of your appearance or relax completely and enjoy yourself
✗ 3. leave someone at a time when they need you to stay and help them
✓ 4. control the level of something in order to stop it increasing

Question ID : **26433059815**
Status : **Answered**
Chosen Option : **4**

Q.11 **Substitute one word for the italicised expression.**
As a port it was notorious for its smuggling and the *trade was prohibited by law*.

Ans
✗ 1. licit
✗ 2. chaste
✗ 3. legitimate
✓ 4. illicit

Question ID : **26433059752**
Status : **Answered**
Chosen Option : **4**

Q.12 **Identify the idiom that best expresses the meaning of the underlined group of words.**

There are a number of things that the country needs to improve but the <u>main part of the problem</u> is corruption.

Ans
✓ 1. Crux of the matter
✗ 2. Last resort
✗ 3. Grasping at straws
✗ 4. Dodged a bullet

Question ID : **264330121052**
Status : **Answered**
Chosen Option : **4**

Q.13 **Choose the option that rectifies the incorrectly spelt underlined word.**

John chanced upon a former <u>collegeue</u> of his at the airport.

Ans
✗ 1. collegue
✗ 2. coleageu
✓ 3. colleague
✗ 4. coleague

Question ID : **26433088846**
Status : **Answered**
Chosen Option : **3**

Q.14 **Select the most appropriate synonym of the underlined word in the following sentence.**

As far as possible, solid waste should be managed at the household level so that minimum waste is <u>delivered</u> for management at the community level.

Ans
✗ 1. withdrew
✗ 2. relocated
✗ 3. replaced
✓ 4. deposited

Question ID : **26433059802**
Status : **Answered**
Chosen Option : **4**

Q.15 **Select the most appropriate option to fill in the blank.**

When you apply the medicine, the wound _____.

Ans
✗ 1. feels
✗ 2. kills
✓ 3. heals
✗ 4. deals

Question ID : **26433060081**
Status : **Answered**
Chosen Option : **3**

Comprehension:

In the following passage, some words have been deleted. Read the passage carefully and select the most appropriate option to fill in each blank.
Palaeontologists are like detectives who (1) _____ the evidence that (2) _____ animals left behind. Those clues to what dinosaurs were like are found in fossils—the ancient (3) _____ of an organism, such as teeth, bone or shell—or (4) _____ of animal activity, such as (5) _____ and trackways.

SubQuestion No : 16

Q.16 **Select the most appropriate option to fill in blank number 1.**

Ans
✓ 1. examine
✗ 2. dominate
✗ 3. control
✗ 4. conduct

Question ID : **26433078994**
Status : **Answered**
Chosen Option : **1**

Comprehension:

In the following passage, some words have been deleted. Read the passage carefully and select the most appropriate option to fill in each blank.
Palaeontologists are like detectives who (1) _____ the evidence that (2) _____ animals left behind. Those clues to what dinosaurs were like are found in fossils—the ancient (3) _____ of an organism, such as teeth, bone or shell—or (4) _____ of animal activity, such as (5) _____ and trackways.

SubQuestion No : 17

Q.17 Select the most appropriate option to fill in blank number 2.

Ans
✗ 1. surviving
✗ 2. vanished
✓ 3. extinct
✗ 4. inactive

Question ID : **26433078995**
Status : **Answered**
Chosen Option : **3**

Comprehension:

In the following passage, some words have been deleted. Read the passage carefully and select the most appropriate option to fill in each blank.
Palaeontologists are like detectives who (1) _____ the evidence that (2) _____ animals left behind. Those clues to what dinosaurs were like are found in fossils—the ancient (3) _____ of an organism, such as teeth, bone or shell—or (4) _____ of animal activity, such as (5) _____ and trackways.

SubQuestion No : 18

Q.18 Select the most appropriate option to fill in blank number 3.

Ans
✗ 1. memories
✗ 2. fragments
✓ 3. remains
✗ 4. leftovers

Question ID : **26433078996**
Status : **Answered**
Chosen Option : **3**

Comprehension:

In the following passage, some words have been deleted. Read the passage carefully and select the most appropriate option to fill in each blank.
Palaeontologists are like detectives who (1) _____ the evidence that (2) _____ animals left behind. Those clues to what dinosaurs were like are found in fossils—the ancient (3) _____ of an organism, such as teeth, bone or shell—or (4) _____ of animal activity, such as (5) _____ and trackways.

SubQuestion No : 19

Q.19 Select the most appropriate option to fill in blank number 4.

Ans
✗ 1. proposal
✗ 2. submission
✓ 3. evidence
✗ 4. compliance

Question ID : **26433078997**
Status : **Answered**
Chosen Option : **3**

Comprehension:

In the following passage, some words have been deleted. Read the passage carefully and select the most appropriate option to fill in each blank.
Palaeontologists are like detectives who (1) _____ the evidence that (2) _____ animals left behind. Those clues to what dinosaurs were like are found in fossils—the ancient (3) _____ of an organism, such as teeth, bone or shell—or (4) _____ of animal activity, such as (5) _____ and trackways.

SubQuestion No : 20

Q.20 Select the most appropriate option to fill in blank number 5.

Ans
✗ 1. routes
✗ 2. pathways
✗ 3. canals
✓ 4. footprints

Question ID : **26433078998**
Status : **Answered**
Chosen Option : **4**

Comprehension:

Read the given passage and answer the question that follows.

Wetlands, the most economically valuable and among the most biodiverse ecosystems in the world, are disappearing three times faster than forests which will lead to severe consequences. Approximately 35 per cent of the world's wetlands were lost between 1970 - 2015 with annual rates of loss accelerating from 2000, according to the first-ever Global Wetland Outlook of the Ramsar Convention, a global treaty ratified by 170 countries to protect wetlands and promote their wise use. Wetlands, which include lakes, rivers, marshes and peatlands as well as coastal and marine areas such as estuaries, lagoons, mangroves and coral reefs, are currently estimated to cover more than 12.1 million km^2, an area greater than Canada.
Wetlands contribute to climate regulation and support ecosystems and biodiversity. Plants in swamps absorb pollutants, mangroves store carbon, lakes and underground aquifers are a crucial source of water, and coral reefs protect coastlines from wave action and serve as shelter for marine organisms. Wetlands are home to indigenous peoples and a natural source of livelihoods for their communities. They provide drinking water, energy, fisheries, agriculture, transport, recreation, cultural values and tourism. While human-made wetlands - largely rice paddy and reservoirs - have almost doubled between 1970 and 2015, natural wetlands have been progressively declining. Losses have been driven by megatrends such as climate change, population increase, urbanisation, and changing consumption patterns that have all fuelled changes to land and water use and to agriculture. Increasing pollution and land overuse significantly affect wetlands' water quality. This impacts the livelihoods of communities living near wetlands. Untreated wastewater, industrial waste, agricultural runoff and erosion can severely compromise the water by escalating the levels of nitrogen, phosphorous, salinity and faecal coliform bacteria. The main international efforts to promote the conservation and prudent use of wetlands are through the secretariat of the Convention on Wetlands, an intergovernmental treaty adopted in Ramsar, Iran in 1971. 170 countries - or almost 90 per cent of UN member states - from all regions have become Contracting Parties of the treaty.

SubQuestion No : 21

Q.21 Select the most appropriate ANTONYM of the given word.

Fuel

Ans
✗ 1. Encourage
✗ 2. Project
✓ 3. Deter
✗ 4. Associate

Question ID : **26433072745**
Status : **Answered**
Chosen Option : **3**

Comprehension:

Read the given passage and answer the question that follows.

Wetlands, the most economically valuable and among the most biodiverse ecosystems in the world, are disappearing three times faster than forests which will lead to severe consequences. Approximately 35 per cent of the world's wetlands were lost between 1970 - 2015 with annual rates of loss accelerating from 2000, according to the first-ever Global Wetland Outlook of the Ramsar Convention, a global treaty ratified by 170 countries to protect wetlands and promote their wise use. Wetlands, which include lakes, rivers, marshes and peatlands as well as coastal and marine areas such as estuaries, lagoons, mangroves and coral reefs, are currently estimated to cover more than 12.1 million km^2, an area greater than Canada.

Wetlands contribute to climate regulation and support ecosystems and biodiversity. Plants in swamps absorb pollutants, mangroves store carbon, lakes and underground aquifers are a crucial source of water, and coral reefs protect coastlines from wave action and serve as shelter for marine organisms. Wetlands are home to indigenous peoples and a natural source of livelihoods for their communities. They provide drinking water, energy, fisheries, agriculture, transport, recreation, cultural values and tourism. While human-made wetlands - largely rice paddy and reservoirs - have almost doubled between 1970 and 2015, natural wetlands have been progressively declining. Losses have been driven by megatrends such as climate change, population increase, urbanisation, and changing consumption patterns that have all fuelled changes to land and water use and to agriculture. Increasing pollution and land overuse significantly affect wetlands' water quality. This impacts the livelihoods of communities living near wetlands. Untreated wastewater, industrial waste, agricultural runoff and erosion can severely compromise the water by escalating the levels of nitrogen, phosphorous, salinity and faecal coliform bacteria. The main international efforts to promote the conservation and prudent use of wetlands are through the secretariat of the Convention on Wetlands, an intergovernmental treaty adopted in Ramsar, Iran in 1971. 170 countries - or almost 90 per cent of UN member states - from all regions have become Contracting Parties of the treaty.

SubQuestion No : 22

Q.22 Select an appropriate tone of the passage.

Ans

✗ 1. Critical and cynical

✗ 2. Sarcastic and offensive

✓ 3. Objective and concerned

✗ 4. Pleading and indifferent

Question ID : **26433072746**
Status : **Answered**
Chosen Option : **3**

Comprehension:

Read the given passage and answer the question that follows.

Wetlands, the most economically valuable and among the most biodiverse ecosystems in the world, are disappearing three times faster than forests which will lead to severe consequences. Approximately 35 per cent of the world's wetlands were lost between 1970 - 2015 with annual rates of loss accelerating from 2000, according to the first-ever Global Wetland Outlook of the Ramsar Convention, a global treaty ratified by 170 countries to protect wetlands and promote their wise use. Wetlands, which include lakes, rivers, marshes and peatlands as well as coastal and marine areas such as estuaries, lagoons, mangroves and coral reefs, are currently estimated to cover more than 12.1 million km^2, an area greater than Canada.

Wetlands contribute to climate regulation and support ecosystems and biodiversity. Plants in swamps absorb pollutants, mangroves store carbon, lakes and underground aquifers are a crucial source of water, and coral reefs protect coastlines from wave action and serve as shelter for marine organisms. Wetlands are home to indigenous peoples and a natural source of livelihoods for their communities. They provide drinking water, energy, fisheries, agriculture, transport, recreation, cultural values and tourism. While human-made wetlands - largely rice paddy and reservoirs - have almost doubled between 1970 and 2015, natural wetlands have been progressively declining. Losses have been driven by megatrends such as climate change, population increase, urbanisation, and changing consumption patterns that have all fuelled changes to land and water use and to agriculture. Increasing pollution and land overuse significantly affect wetlands' water quality. This impacts the livelihoods of communities living near wetlands. Untreated wastewater, industrial waste, agricultural runoff and erosion can severely compromise the water by escalating the levels of nitrogen, phosphorous, salinity and faecal coliform bacteria. The main international efforts to promote the conservation and prudent use of wetlands are through the secretariat of the Convention on Wetlands, an intergovernmental treaty adopted in Ramsar, Iran in 1971. 170 countries - or almost 90 per cent of UN member states - from all regions have become Contracting Parties of the treaty.

SubQuestion No : 23

Q.23 Ramsar Convention was signed in the year _____.

Ans

✗ 1. 2000

✗ 2. 1969

✗ 3. 2015

✓ 4. 1971

Question ID : **26433072743**
Status : **Answered**
Chosen Option : **4**

Comprehension:

Read the given passage and answer the question that follows.

Wetlands, the most economically valuable and among the most biodiverse ecosystems in the world, are disappearing three times faster than forests which will lead to severe consequences. Approximately 35 per cent of the world's wetlands were lost between 1970 - 2015 with annual rates of loss accelerating from 2000, according to the first-ever Global Wetland Outlook of the Ramsar Convention, a global treaty ratified by 170 countries to protect wetlands and promote their wise use. Wetlands, which include lakes, rivers, marshes and peatlands as well as coastal and marine areas such as estuaries, lagoons, mangroves and coral reefs, are currently estimated to cover more than 12.1 million km^2, an area greater than Canada.

Wetlands contribute to climate regulation and support ecosystems and biodiversity. Plants in swamps absorb pollutants, mangroves store carbon, lakes and underground aquifers are a crucial source of water, and coral reefs protect coastlines from wave action and serve as shelter for marine organisms. Wetlands are home to indigenous peoples and a natural source of livelihoods for their communities. They provide drinking water, energy, fisheries, agriculture, transport, recreation, cultural values and tourism. While human-made wetlands - largely rice paddy and reservoirs - have almost doubled between 1970 and 2015, natural wetlands have been progressively declining. Losses have been driven by megatrends such as climate change, population increase, urbanisation, and changing consumption patterns that have all fuelled changes to land and water use and to agriculture. Increasing pollution and land overuse significantly affect wetlands' water quality. This impacts the livelihoods of communities living near wetlands. Untreated wastewater, industrial waste, agricultural runoff and erosion can severely compromise the water by escalating the levels of nitrogen, phosphorous, salinity and faecal coliform bacteria. The main international efforts to promote the conservation and prudent use of wetlands are through the secretariat of the Convention on Wetlands, an intergovernmental treaty adopted in Ramsar, Iran in 1971. 170 countries - or almost 90 per cent of UN member states - from all regions have become Contracting Parties of the treaty.

SubQuestion No : 24

Q.24 Select an appropriate title from the given options.

Ans

✗ 1. Brief into the stretch of Canadian Wetlands

✗ 2. Natural and human-made wetlands - A review

✓ 3. Disappearing wetlands - A study

✗ 4. An overview of effects of water contamination

Question ID : **26433072747**
Status : **Answered**
Chosen Option : **3**

Comprehension:

Read the given passage and answer the question that follows.

Wetlands, the most economically valuable and among the most biodiverse ecosystems in the world, are disappearing three times faster than forests which will lead to severe consequences. Approximately 35 per cent of the world's wetlands were lost between 1970 - 2015 with annual rates of loss accelerating from 2000, according to the first-ever Global Wetland Outlook of the Ramsar Convention, a global treaty ratified by 170 countries to protect wetlands and promote their wise use. Wetlands, which include lakes, rivers, marshes and peatlands as well as coastal and marine areas such as estuaries, lagoons, mangroves and coral reefs, are currently estimated to cover more than 12.1 million km^2, an area greater than Canada.

Wetlands contribute to climate regulation and support ecosystems and biodiversity. Plants in swamps absorb pollutants, mangroves store carbon, lakes and underground aquifers are a crucial source of water, and coral reefs protect coastlines from wave action and serve as shelter for marine organisms. Wetlands are home to indigenous peoples and a natural source of livelihoods for their communities. They provide drinking water, energy, fisheries, agriculture, transport, recreation, cultural values and tourism. While human-made wetlands - largely rice paddy and reservoirs - have almost doubled between 1970 and 2015, natural wetlands have been progressively declining. Losses have been driven by megatrends such as climate change, population increase, urbanisation, and changing consumption patterns that have all fuelled changes to land and water use and to agriculture. Increasing pollution and land overuse significantly affect wetlands' water quality. This impacts the livelihoods of communities living near wetlands. Untreated wastewater, industrial waste, agricultural runoff and erosion can severely compromise the water by escalating the levels of nitrogen, phosphorous, salinity and faecal coliform bacteria. The main international efforts to promote the conservation and prudent use of wetlands are through the secretariat of the Convention on Wetlands, an intergovernmental treaty adopted in Ramsar, Iran in 1971. 170 countries - or almost 90 per cent of UN member states - from all regions have become Contracting Parties of the treaty.

SubQuestion No : 25

Q.25 _____ exerts influence on the sustenance of people dwelling adjacent to the wetland.

Ans

✗ 1. Rapid coastland erosion

✗ 2. Recreational activities

✓ 3. Depletion of water quality

✗ 4. Agricultural patterns

Question ID : **26433072744**
Status : **Answered**
Chosen Option : **3**

Phase-XI/2023/Selection Posts and Selection Posts/Ladakh/2023

Roll Number	Selection Post
Candidate Name	Selection Post
Venue Name	Sarthak Educational Trust
Exam Date	30/06/2023
Exam Time	5:15 PM - 6:15 PM
Subject	Selection Post Matriculation Level

Section : **General Intelligence**

Q.1

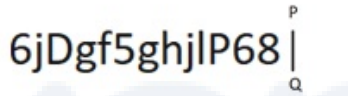

Select the correct mirror image of the given combination when the mirror is placed at 'PQ' as shown below.

Ans

✗ 1. 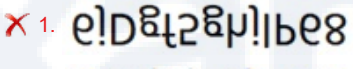

✓ 2. 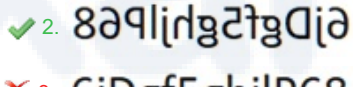

✗ 3. 6jDgf5ghjlP68

✗ 4. 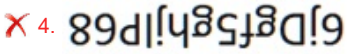

Question ID : **264330143276**
Status : **Answered**
Chosen Option : **2**

Q.2 **Which of the following numbers will replace the question mark (?) in the given series?**
3, 12, 30, 57, 93, 138, 192, ?

Ans

✗ 1. 222

✓ 2. 255

✗ 3. 252

✗ 4. 225

Question ID : **264330142984**
Status : **Answered**
Chosen Option : **2**

Q.3 **Select the option that is related to the fourth term in the same way as the first term is related to the second term and the fifth term is related to the sixth term**
8 : 512 :: ? : 1728 :: 18 : 5832

Ans

✗ 1. 8

✗ 2. 14

✗ 3. 9

✓ 4. 12

Question ID : **26433040810**
Status : **Answered**
Chosen Option : **4**

Q.4 A # B means 'A is the husband of B'.
A & B means 'A is the daughter of B'.
A @ B means 'A is the grandmother of B'.
A % B means 'A is the son of B'.
If E @ F % G # H & I @ J, then how is G related to J if I has only one child?

Ans
✔ 1. Father
✘ 2. Uncle
✘ 3. Grandfather
✘ 4. Son

Question ID : **26433091668**
Status : **Answered**
Chosen Option : **2**

Q.5 Select the option that is related to the third word in the same way as the second word is related to the first word. (The words must be considered as meaningful English words and must NOT be related to each other based on the number of letters/number of consonants/vowels in the word)
Termites : Colony :: Musicians : ?

Ans
✘ 1. Crowd
✘ 2. Army
✔ 3. Band
✘ 4. Brood

Question ID : **264330142862**
Status : **Answered**
Chosen Option : **3**

Q.6 Which letter-cluster will replace the question mark (?) and complete the given series?
HERO, GISM, ?, EQUI, DUVG

Ans
✔ 1. FMTK
✘ 2. FMUL
✘ 3. FNUL
✘ 4. FMUK

Question ID : **264330142913**
Status : **Answered**
Chosen Option : **1**

Q.7 'P # Q' means 'P is the wife of Q'.
'P % Q' means 'P is the father of Q'.
'P & Q' means 'P is the son of Q'.
'P @ Q' means 'P is the mother of Q'.
If A % B # C % D & B @ E, then how is A related to E?

Ans
✘ 1. Father's father
✘ 2. Wife
✔ 3. Mother's father
✘ 4. Brother

Question ID : **26433091634**
Status : **Answered**
Chosen Option : **3**

Q.8 In a certain code language, 'DEVOUT' is written as 'FIXSWX' and 'BLAMED' is written as 'DPCQGH'. How will 'SWEET' be written in that language?

Ans
1. UZIIV
2. UAIGV
3. UYGGV
4. UAGIV

Question ID : **26433056205**
Status : **Answered**
Chosen Option : **4**

Q.9 Select the correct combination of mathematical signs to sequentially replace the * signs and to balance the given equation.
41 * 5 * 3 * 10 * 2 = 31

Ans
1. + × ÷ −
2. − × + ÷
3. × − + ÷
4. ÷ − + ×

Question ID : **26433057475**
Status : **Answered**
Chosen Option : **2**

Q.10 In a certain code language, 'GOLDEN' is written as 'OFEMPH' and 'INCOME' is written as 'FNPDOJ'. How will 'METHOD' be written in that language?

Ans
1. DOHTEM
2. EQIUFN
3. EPIUFN
4. DPUIEN

Question ID : **26433056568**
Status : **Answered**
Chosen Option : **3**

Q.11 'A # B' means 'A is the brother of B'.
'A @ B' means 'A is the daughter of B'.
'A & B' means 'A is the husband of B'.
'A % B' means 'A is the wife of B'.
If V & S @ F % H # T @ Q, then how is F related to Q?

Ans
1. Mother
2. Husband's mother
3. Daughter
4. Son's wife

Question ID : **264330142905**
Status : **Answered**
Chosen Option : **4**

Q.12 Select the option that represents the correct order of the given words as they would appear in an English dictionary.

1. Earn
2. Efficient
3. Educator
4. Effort
5. Elite
6. Eloquence

Ans
✗ 1. 1, 3, 4, 2, 5, 6
✗ 2. 1, 3, 2, 4, 6, 5
✓ 3. 1, 3, 2, 4, 5, 6
✗ 4. 1, 3, 4, 5, 6, 2

Question ID : **264330142925**
Status : **Answered**
Chosen Option : **3**

Q.13 Select the option that represents the letters that, when sequentially placed from left to right in the blanks below, will complete the letter series.
h f _ _ r p i _ _ x t _ p i h f _ t r _ _

Ans
✗ 1. xthfrpxi
✓ 2. xthfrxpi
✗ 3. xthfxrpi
✗ 4. xthrxpfi

Question ID : **26433056246**
Status : **Answered**
Chosen Option : **2**

Q.14 Select the option that is related to the fourth term in the same way as the first term is related to the second term and the fifth term is related to the sixth term
64 : 320 :: ? : 70 :: 22 : 110

Ans
✗ 1. 17
✗ 2. 8
✗ 3. 12
✓ 4. 14

Question ID : **26433040807**
Status : **Answered**
Chosen Option : **4**

Q.15 Select the option that indicates the correct arrangement of the given words in a logical and meaningful order.
1. Shear
2. Wool
3. Knit
4. Sweater
5. Sheep

Ans
✓ 1. 5, 1, 2, 3, 4
✗ 2. 4, 1, 3, 2, 5
✗ 3. 5, 1, 3, 2, 4
✗ 4. 3, 2, 1, 4, 5

Question ID : **264330126001**
Status : **Answered**
Chosen Option : **3**

Q.16 Which letter-cluster will replace the question mark (?) and complete the given series?
STAR, PUBO, ?, JWDI, GXEF

Ans
1. MVCK
2. NVCM
3. MVCL
4. NVCL

Question ID : **264330142911**
Status : **Answered**
Chosen Option : **3**

Q.17 Three statements are followed by three conclusions numbered I, II and III. You have to consider these statements to be true, even if they seem to be at variance with commonly known facts. Decide which of the given conclusions logically follow(s) from the given statements.

Statements:
Some horses are donkeys.
Some goats are sheep.
All sheep are fishes.

Conclusions:
(I) Some goats are donkeys.
(II) Some fishes are goats.
(III) Some horses are sheep.

Ans
1. Either conclusion I or conclusion III follows
2. None of the conclusions follow
3. Only conclusion I follows
4. Only conclusion II follows

Question ID : **264330142975**
Status : **Answered**
Chosen Option : **4**

Q.18 Select the figure from among the given options that can replace the question mark (?) in the following series.

P △ M ●	● P △ S	S ● P ✳	?

Ans

✗ 1.

T
S
●
P

✗ 2.

✳
P
●
T

✓ 3.

✳
S
●
T

✗ 4.

✳
S
●
P

Question ID : **264330143264**
Status : **Answered**
Chosen Option : **1**

Q.19 Three Statements are given followed by Three conclusions numbered I, II and III. Assuming the statements to be true, even if they seem to be at variance with commonly known facts, decide which of the conclusions logically follow(s) from the statements.

Statements:
All beds are pillows.
No pillow is a chair.
Some tables are chairs.

Conclusions:
I. Some tables are pillows.
II. Some beds are tables.
III. No bed is a chair.

Ans

✗ 1. Both conclusions I and II follow.

✗ 2. Both conclusions I and III follow.

✓ 3. Only conclusion III follows.

✗ 4. Only conclusion II follows.

Question ID : **264330142876**
Status : **Answered**
Chosen Option : **3**

Q.20 Select the option that is related to the third word in the same way as the second word is related to the first word. (The words must be considered as meaningful English words and must NOT be related to each other based on the number of letters/number of consonants/vowels in the word)

Sculptor : Chisel :: Woodcutter : ?

Ans
1. Scalpel
2. Anvil
3. Axe
4. Plough

Question ID : **264330142865**
Status : **Answered**
Chosen Option : **3**

Q.21 Select the option that is related to the fifth term in the same way as the second term is related to the first term and the fourth term is related to the third term.
SCENE : DMDBR :: STORY : XQNSR :: WRITE : ?

Ans
1. DUHSV
2. DSJSV
3. ETIRW
4. DSHQV

Question ID : **264330142842**
Status : **Answered**
Chosen Option : **4**

Q.22

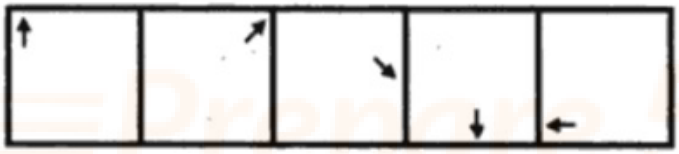

Select the figure that will come next in the following figure series.

Ans
1. 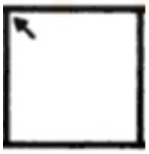
2. 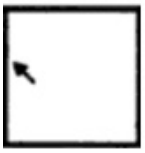
3. 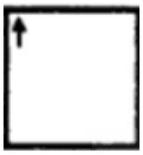
4. 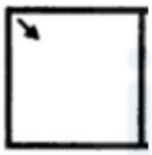

Question ID : **264330143290**
Status : **Answered**
Chosen Option : **2**

Q.23 Three statements are given, followed by three conclusions numbered I, II and III. Assuming the statements to be true, even if they seem to be at variance with commonly known facts, decide which of the conclusions logically follow(s) from the statements.

Statements:
Some shops are houses.
Some houses are garages.
Some garages are cameras.

Conclusions:
I. Some cameras are shops.
II. All cameras are houses.
III. Some cameras are garages.

Ans
1. Only conclusion II follows
2. All the conclusions follow
3. Only conclusion III follows
4. Only conclusion I follows

Question ID : **26433092647**
Status : **Answered**
Chosen Option : **3**

Q.24 Select the option that is related to the fifth term in the same way as the second term is related to the first term and the fourth term is related to the third term.
LARGEST : ESTGLAR :: QUALITY : ITYLQUA :: QUICKLY : ?

Ans
1. UCLKYQI
2. KLYCQUI
3. KQICUYL
4. KYLCUQI

Question ID : **264330142832**
Status : **Answered**
Chosen Option : **2**

Q.25 Three statements are given, followed by three conclusions numbered I, II and III. Assuming the statements to be true, even if they seem to be at variance with commonly known facts, decide which of the conclusions logically follow(s) from the statements.

Statements:
Some chairs are tables.
All chairs are stairs.
All tables are roofs.

Conclusions:
I. Some roofs are stairs.
II. Some roofs are chairs.
III. All tables are stairs.

Ans
1. Only conclusions II and III follow.
2. All conclusions follow.
3. Only conclusions I and III follow.
4. Only conclusions I and II follow.

Question ID : **26433095996**
Status : **Answered**
Chosen Option : **4**

Section : **General Awareness**

Q.1 What is another name for centre-seeking force?

Ans
1. Van der Waals
2. Centrifugal
3. Gravitational
4. Centripetal ✔

Question ID : **26433064737**
Status : **Not Answered**
Chosen Option : **--**

Q.2 Which cell organelle containing millions of membrane-bound ribosomes is involved in the production, folding, quality control and dispatch of certain proteins?

Ans
1. Peroxisome
2. Rough endoplasmic reticulum ✔
3. Mitochondrion
4. Golgi apparatus

Question ID : **264330142715**
Status : **Not Answered**
Chosen Option : **--**

Q.3 Which is the oldest oil producing state of India?

Ans
1. Gujarat
2. Maharashtra
3. Assam ✔
4. Telangana

Question ID : **264330110647**
Status : **Answered**
Chosen Option : **3**

Q.4 Who among the following Gupta king adopted the title of Vikramaditya?

Ans
1. Chandragupta I
2. Chandragupta II ✔
3. Skandagupta
4. Samudragupta

Question ID : **264330108994**
Status : **Answered**
Chosen Option : **2**

Q.5 Which mobile app was launched to strengthen the pre-litigation mechanism in the country in November 2021?

Ans
1. Citizens' Tele-Law Mobile App ✔
2. Citizens' e-salah Mobile App
3. Citizens' e-Law Mobile App
4. Citizens' e-legal Mobile App

Question ID : **26433081805**
Status : **Not Answered**
Chosen Option : **--**

Q.6 What does the Lincoln index measure?

Ans
✔ 1. Population Size
✘ 2. Population Natality Rate
✘ 3. Population Mortality Rate
✘ 4. Population Density

Question ID : **26433064444**
Status : **Answered**
Chosen Option : **4**

Q.7 Which of the following Articles of the Constitution of India lays down the maximum strength of the Rajya Sabha as 250?

Ans
✘ 1. Article 85
✔ 2. Article 80
✘ 3. Article 83
✘ 4. Article 81

Question ID : **264330113432**
Status : **Answered**
Chosen Option : **2**

Q.8 In January 2022, which Indian badminton player won the Yonex-Sunrise India Open with a straight-game victory over the reigning world champion Loh Kean Yew of Singapore in the men's singles final in Delhi?

Ans
✘ 1. Srikanth Kidambi
✘ 2. Prannoy Kumar
✘ 3. B Sai Praneeth
✔ 4. Lakshya Sen

Question ID : **26433054456**
Status : **Not Answered**
Chosen Option : **--**

Q.9 Who among the following was given the Filmfare Award in the Best Choreographer category in 2008?

Ans
✔ 1. Saroj Khan
✘ 2. Remo D'Souza
✘ 3. Geeta Kapoor
✘ 4. Farah Khan

Question ID : **26433074133**
Status : **Not Answered**
Chosen Option : **--**

Q.10 Which of the following states has the highest literacy rate as per the census of India 2011?

Ans
✔ 1. Kerala
✘ 2. Tamil Nadu
✘ 3. West Bengal
✘ 4. Maharashtra

Question ID : **26433089252**
Status : **Answered**
Chosen Option : **1**

Q.11 The second session of Round Table Conference was held in:

Ans
1. 1932
2. 1929
3. 1931
4. 1930

Question ID : **264330106572**
Status : **Answered**
Chosen Option : **3**

Q.12 Which clause of Article 51A of the Constitution of India requires to value and preserve the rich heritage of our composite culture?

Ans
1. Clause d
2. Clause c
3. Clause a
4. Clause f

Question ID : **26433086791**
Status : **Not Answered**
Chosen Option : **--**

Q.13 Which sea, located in the north-western part of the Indian Ocean, joins the Gulf of Oman in the north-west and the Gulf of Aden in the south-west and covers a total area of 1,491,000 square miles?

Ans
1. Arabian Sea
2. Mediterranean Sea
3. Caribbean Sea
4. Coral Sea

Question ID : **264330142709**
Status : **Not Answered**
Chosen Option : **--**

Q.14 Who among the following musicians was awarded Grammy in Music Album category for his collaborative album 'Global Drum Project' along with Mickey Hart, Sikiru Adepoju and Giovanni Hidalgo?

Ans
1. Ricky Kej
2. Vikku Vinayakram
3. Zakir Hussain
4. A R Rahman

Question ID : **264330141388**
Status : **Answered**
Chosen Option : **1**

Q.15 Who among the following succeeded K Sivan as the ISRO chairman, in January 2022?

Ans
1. Shailesh Nayak
2. A S Kiran Kumar
3. VK Saraswat
4. S Somanath

Question ID : **26433082813**
Status : **Answered**
Chosen Option : **4**

Q.16 Who among the following sportspersons is credited with the autobiography 'Undisputed Truth'?

Ans
✔ 1. Mike Tyson
✘ 2. Matthew Hayden
✘ 3. Muhammad Ali
✘ 4. Kevin Pietersen

Question ID : **264330141413**
Status : **Not Answered**
Chosen Option : **--**

Q.17 'Amuktamalyada', a Telugu work, is composed by which of the following rulers?

Ans
✘ 1. Sadasiva Raya
✔ 2. Krishnadevaraya
✘ 3. Vira Narasimha Raya
✘ 4. Achyuta Deva Raya

Question ID : **26433055611**
Status : **Answered**
Chosen Option : **2**

Q.18 What was the minimum consumption expenditure (₹ per capita per month) set as a benchmark of the poverty line for rural India in 1979?

Ans
✔ 1. 49.09
✘ 2. 43.5
✘ 3. 56.7
✘ 4. 62.1

Question ID : **26433092888**
Status : **Not Answered**
Chosen Option : **--**

Q.19 In which of the following sessions of the Indian National Congress was Dadabhai Naoroji the President?

Ans
✔ 1. Calcutta Session, 1886
✘ 2. Madras Session, 1887
✘ 3. Bombay Session, 1889
✘ 4. Allahabad Session, 1892

Question ID : **26433065559**
Status : **Answered**
Chosen Option : **1**

Q.20 How many urban post offices are there in India in 2020?

Ans
✘ 1. 17503
✔ 2. 15703
✘ 3. 15793
✘ 4. 15907

Question ID : **264330142772**
Status : **Not Answered**
Chosen Option : **--**

Q.21 The first ICC T20 Cricket World Cup was held in the year_____.

Ans
1. 2009
2. 2003
3. 2006
4. 2007

Question ID : **26433054678**
Status : **Answered**
Chosen Option : **1**

Q.22 Which of the following terms is NOT related to the structure of a stupa?

Ans
1. Harmika
2. Vedika
3. Chhatra
4. Vimana

Question ID : **264330132974**
Status : **Answered**
Chosen Option : **2**

Q.23 Who among the following has won the ICC Women's Cricketer of the Year 2021?

Ans
1. Lizelle Lee
2. Harmanpreet Kaur
3. Tammy Beaumont
4. Smriti Mandhana

Question ID : **264330142686**
Status : **Answered**
Chosen Option : **4**

Q.24 Which of the following steps must be performed first in the classical Odissi dance?

Ans
1. Mangalacharan
2. Pallavi
3. Abhinaya
4. Batu

Question ID : **264330141321**
Status : **Answered**
Chosen Option : **1**

Q.25 In which year did Rajpath become the permanent venue for the Republic Day parade?

Ans
1. 1956
2. 1957
3. 1954
4. 1955

Question ID : **264330141330**
Status : **Answered**
Chosen Option : **1**

Section : **Quantitative Aptitude**

Q.1 S and M can do a piece of work in 9 days, while M alone can finish it in 12 days. In how many days can S alone finish the work?

Ans
1. 46 days
2. 35 days
3. 36 days
4. 27 days

Question ID : **26433063495**
Status : **Answered**
Chosen Option : **3**

Q.2 What is the average marks of all the students if the average marks of three batches of 55, 60, and 45 students is 50, 55, and 60, respectively?

Ans
1. 51.23
2. 55.98
3. 57.42
4. 54.68

Question ID : **264330142581**
Status : **Answered**
Chosen Option : **3**

Q.3 A starts a business with ₹45,000 and was joined afterwards by B with ₹30,000. When did B join if the profit at the end of the year was divided in the ratio 2 : 1?

Ans
1. After 6 months
2. After 12 months
3. After 3 months
4. After 9 months

Question ID : **264330142670**
Status : **Answered**
Chosen Option : **4**

Q.4 Find the mean proportion between $\frac{p-q}{p+q}$ and $\frac{(pq)^2}{p^2-q^2}$.

Ans
1. $\frac{pq}{p-q}$
2. $\frac{p-q}{pq}$
3. $\frac{pq}{p+q}$
4. $\frac{p+q}{pq}$

Question ID : **264330142257**
Status : **Answered**
Chosen Option : **3**

Q.5 Ram reads 200 pages at the rate of 70 pages/hour in the morning. In the evening, when he was tired, he read 200 pages at the rate of 30 pages/hour. What was his average rate of reading, in pages per hour?

Ans
✔ 1. 42 pages/hour
✘ 2. 50 pages/hour
✘ 3. 62 pages/hour
✘ 4. 30 pages/hour

Question ID : **26433061243**
Status : **Answered**
Chosen Option : **1**

Q.6 The six-digit number 7x1yyx is a multiple of 33 for non-zero digits x and y. Which of the following could be a possible value of (x + y)?

Ans
✔ 1. 5
✘ 2. 4
✘ 3. 2
✘ 4. 3

Question ID : **26433083028**
Status : **Not Answered**
Chosen Option : **--**

Q.7 A book seller bought a book for Rs.40 and sold it for Rs.45. Find his gain percentage.

Ans
✘ 1. 20%
✘ 2. 15%
✔ 3. 12.5%
✘ 4. 17.5%

Question ID : **26433063860**
Status : **Answered**
Chosen Option : **3**

Q.8 Despite giving 23% discount on the book, Raj makes 10% profit. If Raj earns Rs.63 profit, then find the marked price of the book.

Ans
✔ 1. Rs.900
✘ 2. Rs.880
✘ 3. Rs.988
✘ 4. Rs.852

Question ID : **26433065279**
Status : **Not Answered**
Chosen Option : **--**

Q.9 A family member spends 25% of his monthly income on food, 35% of the remaining on a home loan and other bank debts, and half of the rest on the education of the children. If the member saves $46,215 every year, then the monthly income of the member is:

Ans
✔ 1. $15,800
✘ 2. $190,248
✘ 3. $15,520
✘ 4. $19,200

Question ID : **26433075435**
Status : **Not Answered**
Chosen Option : **--**

Q.10 In a grocery shop, Samarth sold 950 g of sugar to a customer in place of 1 kg for ₹54. The cost price of 1 kg sugar was ₹36. How much profit (in ₹) did he earn on selling the sugar?

Ans
1. 16.2
2. 18.7
3. 20.2
4. 19.8 ✔

Question ID : **26433091620**
Status : **Answered**
Chosen Option : **3**

Q.11 Find the simple interest on ₹24,000 at 18% per annum for a period of 7 months.

Ans
1. ₹2,525
2. ₹2,520 ✔
3. ₹2,530
4. ₹2,535

Question ID : **264330142590**
Status : **Answered**
Chosen Option : **2**

Q.12 In an 800 m race, the ratio of the speeds of two contestants Alka and Mira is 4 : 7. If Alka has a start of 520 m, then, Alka will win by:

Ans
1. 490 m
2. 280 m
3. 310 m ✔
4. 210 m

Question ID : **26433081477**
Status : **Answered**
Chosen Option : **2**

Q.13 The perimeter of equilateral triangle is 3 *($\sqrt[4]{\frac{16}{3}}$) units. Determine the area of the triangle.

Ans
1. 4 unit^2
2. 1 unit^2 ✔
3. 3 unit^2
4. 2 unit^2

Question ID : **26433071345**
Status : **Not Answered**
Chosen Option : **--**

Q.14 If 30% of P =0.25 of Q = $\frac{1}{5}$ of S, then P:Q:R is _____.

Ans
1. 12 : 14 : 17
2. 10 : 12 : 15 ✔
3. 5 : 9 : 12
4. 3 : 4 : 5

Question ID : **26433063939**
Status : **Answered**
Chosen Option : **2**

Q.15 A certain amount of work can be done by a man, a woman and a boy in 20, 30 and 60 days, respectively. How many boys should be there in order to complete the work in 2 days with 2 men and 8 women?

Ans
1. 5 boys
2. 10 boys
3. 12 boys
4. 8 boys ✔

Question ID : **26433073114**
Status : **Not Answered**
Chosen Option : **--**

Q.16 What annual payment will discharge a debt of ₹1,936 in four annual equal instalments at the rate of 14% on simple interest?

Ans
1. ₹500
2. ₹475
3. ₹425
4. ₹400 ✔

Question ID : **264330104195**
Status : **Not Answered**
Chosen Option : **--**

Q.17 Which of the following numbers is divisible by 12?

Ans
1. 5409844
2. 4298123
3. 4512984 ✔
4. 3215678

Question ID : **264330142547**
Status : **Answered**
Chosen Option : **4**

Q.18 A person covers 35 km distance at the speed of 45 km/h, and after that he covers 95 km distance at the speed of 105 km/h. What is the average speed during the whole journey?

Ans
1. $67\frac{21}{53}$ km/h
2. $31\frac{31}{53}$ km/h
3. $71\frac{41}{53}$ km/h
4. $77\frac{14}{53}$ km/h ✔

Question ID : **26433082794**
Status : **Answered**
Chosen Option : **4**

Q.19 To pack a set of books, Surbhi made a carton that was 48 inches long, 27 inches wide and 30 inches tall. What will be the total surface area (in square feet) of this carton, once it closed from all sides? [Use 1 foot = 12 inches]

Ans
✔ 1. 49.25
✘ 2. 48.25
✘ 3. 48.75
✘ 4. 49.75

Question ID : **26433075300**
Status : **Not Answered**
Chosen Option : **--**

Q.20 Simple interest gained on ₹9,000 at the rate of 8% is equal to ₹2,160. Calculate the time.

Ans
✘ 1. 5 years
✘ 2. 4 years
✘ 3. 2 years
✔ 4. 3 years

Question ID : **264330142534**
Status : **Answered**
Chosen Option : **4**

Q.21 The ratio of the number of boys to that of girls in a village is 5 : 3. If 40% of the boys and 60% of the girls appeared in an examination, then the ratio of the number of boys and girls who appeared in the examination to the number who did not appear in the same examination, is:

Ans
✘ 1. 17 : 21
✔ 2. 19 : 21
✘ 3. 17 : 27
✘ 4. 19 : 23

Question ID : **26433074984**
Status : **Answered**
Chosen Option : **2**

Q.22 After offering two successive discounts of 10% each, the seller earns 10% profit. The cost price is what per cent (rounded off to 2 decimal places) of the tag price?

Ans
✘ 1. 70.64%
✘ 2. 76.64%
✔ 3. 73.64%
✘ 4. 79.64%

Question ID : **264330130174**
Status : **Answered**
Chosen Option : **3**

Q.23 The cost price of 15 apples is the same as the selling price of 12 apples. Find the percentage profit.

Ans
✘ 1. 30
✘ 2. 20
✘ 3. 15
✔ 4. 25

Question ID : **26433081484**
Status : **Answered**
Chosen Option : **3**

Q.24 Rekha has two laptops of the same kind. She sold one of them at ₹32,000 and incurred a loss of 20%. At what price (in ₹) should she sell the second laptop to gain a profit of 20%?

Ans
1. 38,400
2. 41,600
3. 48,000
4. 44,000

Question ID : **264330142671**
Status : **Answered**
Chosen Option : **3**

Q.25 A runs 4/3 times as fast as B. In a race, if A gives a lead of 80 m to B, find the distance from the starting point where they both will meet.

Ans
1. 300 m
2. 360 m
3. 320 m
4. 340 m

Question ID : **264330142265**
Status : **Answered**
Chosen Option : **3**

Section : **English Language**

Q.1 Select the option that expresses the given sentence in active voice.
The first prize will be won by Williams in the singing competition.

Ans
1. Williams will win the first prize in the singing competition.
2. Williams will be winning the first prize in the singing competition.
3. Williams had won the first prize in the singing competition.
4. Williams wins the first prize in the singing competition.

Question ID : **264330135921**
Status : **Answered**
Chosen Option : **1**

Q.2 Select the most appropriate option to fill in the blank.
The Thar desert is _____ in the state of Rajasthan.

Ans
1. bounded
2. seen
3. situated
4. placed

Question ID : **26433060379**
Status : **Answered**
Chosen Option : **3**

Q.3 Select the most appropriate meaning of the given idiom.

A piece of information received by word of mouth has no authenticity.

Ans
1. through an official order
2. through rumours
3. in written form
4. in spoken form

Question ID : **26433099088**
Status : **Answered**
Chosen Option : **2**

Q.4 Select the most appropriate option to fill in the blank.
I hope you _____ what I taught you today.

Ans
1. cleared
2. divided
3. summoned
4. understood

Question ID : **26433059691**
Status : **Answered**
Chosen Option : **4**

Q.5 Select the INCORRECTLY spelt word.

Ans
1. Authority
2. Illegitimate
3. Inaffectual
4. Authentic

Question ID : **26433087937**
Status : **Answered**
Chosen Option : **2**

Q.6 Select the idiom that gives the most appropriate meaning of the underlined phrase in the following sentence.
I finally understood how to operate the new smart television.

Ans
1. Cast aside
2. Hit the sack
3. Don't know
4. Figured out

Question ID : **26433086441**
Status : **Answered**
Chosen Option : **4**

Q.7 Select the most appropriate option to fill in the blank.

The propaganda was made to invade _____ neighbouring countries.

Ans
1. smaller
2. largest
3. stranger
4. strongest

Question ID : **26433060789**
Status : **Answered**
Chosen Option : **2**

Q.8 **Select the most appropriate synonym of the given word.**

Awful

Ans
✗ 1. Inoffensive
✗ 2. Delightful
✗ 3. Acceptable
✓ 4. Terrible

Question ID : **26433071874**
Status : **Answered**
Chosen Option : **2**

Q.9 **Select the most appropriate option that can substitute the underlined segment in the given sentence.**

Athira would like to get him a special birthday present, but nothing <u>springs to mind</u>.

Ans
✗ 1. almost always
✗ 2. forget about something
✓ 3. dawns on
✗ 4. from the beginning of time

Question ID : **264330133177**
Status : **Not Answered**
Chosen Option : **--**

Q.10 **Identify the sentence that contains no spelling errors.**

Ans
✗ 1. Games insteal in people the values of timliness, honesty and consistency in their routines.
✗ 2. Games instil in people the values of timeliness, honesty and consistensy in their routeenes.
✓ 3. Games instil in people the values of timeliness, honesty and consistency in their routines.
✗ 4. Games insteal in people the values of timeliness, honesty and consistensy in their routines.

Question ID : **26433088541**
Status : **Answered**
Chosen Option : **4**

Q.11 **Select the option that expresses the given sentence in indirect speech.**
Arya said, "I am very busy now."

Ans
✗ 1. Arya said that she is being very busy now.
✗ 2. Arya said that she is be very busy now.
✓ 3. Arya said that she was very busy then.
✗ 4. Arya said that she was being very busy then.

Question ID : **264330135983**
Status : **Answered**
Chosen Option : **3**

Q.12 Select the most appropriate option that can substitute the underlined words in the given sentence.
Students were asked to write the historical events in the order of their occurrence.

Ans
1. aesthetic order
2. historic order
3. chronological order
4. diachronic order

Question ID : **26433059721**
Status : **Answered**
Chosen Option : **3**

Q.13 Identify the idiom/phrase that can best substitute the underlined segment.

They discussed everything in the meeting and finalised the next step.

Ans
1. the home stretch
2. through thick and thin
3. the eleventh hour
4. the whole nine yards

Question ID : **26433088459**
Status : **Answered**
Chosen Option : **2**

Q.14 Select the most appropriate synonym of the underlined word in the following sentence.

UNESCO is committed to protecting individual privacy and securing the personal information made available to us when you visit unesco.org, as well as UNESCO pages on other sites.

Ans
1. disloyal
2. devoted
3. unfaithful
4. inconstant

Question ID : **26433059799**
Status : **Answered**
Chosen Option : **2**

Q.15 The following sentence has been split into four segments. Identify the segment that contains an INCORRECTLY spelt word.
Since the health hazards have reduced, / the ministry has relaxed the earlier regulations / and has suggested only a short period / of quarrantine for the affected people.

Ans
1. of quarrantine for the affected people
2. the ministry has relaxed the earlier regulations
3. Since the health hazards have reduced
4. and has suggested only a short period

Question ID : **264330143249**
Status : **Answered**
Chosen Option : **1**

Comprehension:

In the following passage, some words have been deleted. Read the passage carefully and select the most appropriate option to fill in each blank.
The white tiger is an offspring of Bengal tiger, which has the necessary gene for white colouring. It has beautiful black stripes on (1) _____ white coat. (2)_____ species of animal has blue eyes and a pink nose.
A pure white tiger is totally white without any stripes, which is due to the presence of double recessive allele in the genetic code. It happens only in the Bengal tiger subspecies, and only one in 10,000 births can have it naturally. White tigers are rarely seen in the wild, and only twelve of them have been spotted in India (3)_____ the last one-hundred years. Tigers have a lifespan of 10-15 years. They are (4) _____ animals, and are fond of hunting at night. Their diet consists of any animals that they can catch, and can eat up to 40 pounds of meat at one time. After such a big meal, they usually remain away for several days from food.
They are slow runners, (5) _____ good swimmers. They are poor climbers and cannot climb a tree easily. They live in an area ranging from 10 to 30 square miles depending upon the availability of prey, water and shelter. Habitat loss, poaching and expansion of the human population have together contributed to their becoming endangered. They are widely hunted for their body-parts, which are used in traditional Chinese medicines.

SubQuestion No : 16

Q.16 Select the most appropriate option to fill in blank number 1.

Ans
✔ 1. a
✘ 2. an
✘ 3. the
✘ 4. of

Question ID : **26433094225**
Status : **Answered**
Chosen Option : **1**

Comprehension:

In the following passage, some words have been deleted. Read the passage carefully and select the most appropriate option to fill in each blank.
The white tiger is an offspring of Bengal tiger, which has the necessary gene for white colouring. It has beautiful black stripes on (1) _____ white coat. (2)_____ species of animal has blue eyes and a pink nose.
A pure white tiger is totally white without any stripes, which is due to the presence of double recessive allele in the genetic code. It happens only in the Bengal tiger subspecies, and only one in 10,000 births can have it naturally. White tigers are rarely seen in the wild, and only twelve of them have been spotted in India (3)_____ the last one-hundred years. Tigers have a lifespan of 10-15 years. They are (4) _____ animals, and are fond of hunting at night. Their diet consists of any animals that they can catch, and can eat up to 40 pounds of meat at one time. After such a big meal, they usually remain away for several days from food.
They are slow runners, (5) _____ good swimmers. They are poor climbers and cannot climb a tree easily. They live in an area ranging from 10 to 30 square miles depending upon the availability of prey, water and shelter. Habitat loss, poaching and expansion of the human population have together contributed to their becoming endangered. They are widely hunted for their body-parts, which are used in traditional Chinese medicines.

SubQuestion No : 17

Q.17 Select the most appropriate option to fill in blank number 2.

Ans
✔ 1. This
✘ 2. These
✘ 3. Those
✘ 4. Them

Question ID : **26433094226**
Status : **Answered**
Chosen Option : **2**

Comprehension:

In the following passage, some words have been deleted. Read the passage carefully and select the most appropriate option to fill in each blank.
The white tiger is an offspring of Bengal tiger, which has the necessary gene for white colouring. It has beautiful black stripes on (1) _____ white coat. (2)_____ species of animal has blue eyes and a pink nose.
A pure white tiger is totally white without any stripes, which is due to the presence of double recessive allele in the genetic code. It happens only in the Bengal tiger subspecies, and only one in 10,000 births can have it naturally. White tigers are rarely seen in the wild, and only twelve of them have been spotted in India (3)_____ the last one-hundred years. Tigers have a lifespan of 10-15 years. They are (4) _____ animals, and are fond of hunting at night. Their diet consists of any animals that they can catch, and can eat up to 40 pounds of meat at one time. After such a big meal, they usually remain away for several days from food.
They are slow runners, (5) _____ good swimmers. They are poor climbers and cannot climb a tree easily. They live in an area ranging from 10 to 30 square miles depending upon the availability of prey, water and shelter. Habitat loss, poaching and expansion of the human population have together contributed to their becoming endangered. They are widely hunted for their body-parts, which are used in traditional Chinese medicines.

SubQuestion No : 18

Q.18 Select the most appropriate option to fill in blank number 3.

Ans
✗ 1. following
✗ 2. next to
✗ 3. behind
✓ 4. in

Question ID : **26433094227**
Status : **Answered**
Chosen Option : **4**

Comprehension:

In the following passage, some words have been deleted. Read the passage carefully and select the most appropriate option to fill in each blank.
The white tiger is an offspring of Bengal tiger, which has the necessary gene for white colouring. It has beautiful black stripes on (1) _____ white coat. (2)_____ species of animal has blue eyes and a pink nose.
A pure white tiger is totally white without any stripes, which is due to the presence of double recessive allele in the genetic code. It happens only in the Bengal tiger subspecies, and only one in 10,000 births can have it naturally. White tigers are rarely seen in the wild, and only twelve of them have been spotted in India (3)_____ the last one-hundred years. Tigers have a lifespan of 10-15 years. They are (4) _____ animals, and are fond of hunting at night. Their diet consists of any animals that they can catch, and can eat up to 40 pounds of meat at one time. After such a big meal, they usually remain away for several days from food.
They are slow runners, (5) _____ good swimmers. They are poor climbers and cannot climb a tree easily. They live in an area ranging from 10 to 30 square miles depending upon the availability of prey, water and shelter. Habitat loss, poaching and expansion of the human population have together contributed to their becoming endangered. They are widely hunted for their body-parts, which are used in traditional Chinese medicines.

SubQuestion No : 19

Q.19 Select the most appropriate option to fill in blank number 4.

Ans
✓ 1. solitary
✗ 2. separate
✗ 3. loner
✗ 4. unaccompanied

Question ID : **26433094228**
Status : **Answered**
Chosen Option : **1**

Comprehension:

In the following passage, some words have been deleted. Read the passage carefully and select the most appropriate option to fill in each blank.
The white tiger is an offspring of Bengal tiger, which has the necessary gene for white colouring. It has beautiful black stripes on (1) _____ white coat. (2)_____ species of animal has blue eyes and a pink nose.
A pure white tiger is totally white without any stripes, which is due to the presence of double recessive allele in the genetic code. It happens only in the Bengal tiger subspecies, and only one in 10,000 births can have it naturally. White tigers are rarely seen in the wild, and only twelve of them have been spotted in India (3)_____ the last one-hundred years. Tigers have a lifespan of 10-15 years. They are (4) _____ animals, and are fond of hunting at night. Their diet consists of any animals that they can catch, and can eat up to 40 pounds of meat at one time. After such a big meal, they usually remain away for several days from food.
They are slow runners, (5) _____ good swimmers. They are poor climbers and cannot climb a tree easily. They live in an area ranging from 10 to 30 square miles depending upon the availability of prey, water and shelter. Habitat loss, poaching and expansion of the human population have together contributed to their becoming endangered. They are widely hunted for their body-parts, which are used in traditional Chinese medicines.

SubQuestion No : 20

Q.20 Select the most appropriate option to fill in blank number 5.

Ans
✔ 1. but
✘ 2. either
✘ 3. nor
✘ 4. or

Question ID : **26433094229**
Status : **Answered**
Chosen Option : **1**

Comprehension:

Read the given passage and answer the questions that follow.
Fine motor skills development allows children to execute vital tasks such as feeding themselves, writing, zipping their garments, and more. Small muscles that govern the hand, fingers, and thumbs are used in fine motor activity. Fine motor abilities assist youngsters in doing crucial tasks such as self-feeding, handling objects, and writing. The capacity to do self-care and everyday chores utilising fine motor skills promotes the development of a child's self-esteem and confidence.
Fine motor skills develop systematically in children. Most new-borns have a reflexive grip at birth and begin to reach for items about three months of age. They will also begin to practise their voluntary grip and two-handed palmar grasps. At 5 months, they should be able to demonstrate a one-handed palmar grip, and at 6 months, they should be able to create a controlled reach. Most new-borns begin to reach and grab for items to put in their mouth between the ages of 6 and 12 months, and they begin to gain the capacity to regulate the release of objects they are gripping. They will also develop a pincer grasp and use it to pick objects up (thumb and one finger).They will also be able to move an object from one hand to the other and drop and pick up their toys.
Most youngsters are interested in stacking building blocks between the ages of 12 and 24 months. They will also practise putting rings on a stick, putting pegs on a pegboard, and turning pages a few at a time. They can also begin to draw, paint with their entire arm movement, moving their hands and producing strokes, and feed themselves with little to no help.
Toddlers at the age of two can begin to string big beads, turn single pages, cut with scissors, and handle crayons with their thumb and fingers (instead of their fist). They will also be able to use only one hand for most tasks and begin to paint with their wrists, forming dots, lines, and circular strokes. Your youngster will also be able to eat consistently and without help.
Most youngsters will be able to cut along the dotted lines on paper by the age of four. They will be able to draw a cross or square shape and write their name and the numbers 1 to 5. They will be able to copy letters and will have mastered their handedness. They will also be able to dress themselves for the first time.

SubQuestion No : 21

Q.21 Select the most appropriate title for the passage.

Ans
✔ 1. Development of Fine Motor Skills in Children
✘ 2. Importance of Fine Motor Skills
✘ 3. Systematic Development of Children
✘ 4. Development of New-borns

Question ID : **26433099661**
Status : **Not Answered**
Chosen Option : **--**

Comprehension:

Read the given passage and answer the questions that follow.
Fine motor skills development allows children to execute vital tasks such as feeding themselves, writing, zipping their garments, and more. Small muscles that govern the hand, fingers, and thumbs are used in fine motor activity. Fine motor abilities assist youngsters in doing crucial tasks such as self-feeding, handling objects, and writing. The capacity to do self-care and everyday chores utilising fine motor skills promotes the development of a child's self-esteem and confidence.
Fine motor skills develop systematically in children. Most new-borns have a reflexive grip at birth and begin to reach for items about three months of age. They will also begin to practise their voluntary grip and two-handed palmar grasps. At 5 months, they should be able to demonstrate a one-handed palmar grip, and at 6 months, they should be able to create a controlled reach. Most new-borns begin to reach and grab for items to put in their mouth between the ages of 6 and 12 months, and they begin to gain the capacity to regulate the release of objects they are gripping. They will also develop a pincer grasp and use it to pick objects up (thumb and one finger).They will also be able to move an object from one hand to the other and drop and pick up their toys.
Most youngsters are interested in stacking building blocks between the ages of 12 and 24 months. They will also practise putting rings on a stick, putting pegs on a pegboard, and turning pages a few at a time. They can also begin to draw, paint with their entire arm movement, moving their hands and producing strokes, and feed themselves with little to no help.
Toddlers at the age of two can begin to string big beads, turn single pages, cut with scissors, and handle crayons with their thumb and fingers (instead of their fist). They will also be able to use only one hand for most tasks and begin to paint with their wrists, forming dots, lines, and circular strokes. Your youngster will also be able to eat consistently and without help.
Most youngsters will be able to cut along the dotted lines on paper by the age of four. They will be able to draw a cross or square shape and write their name and the numbers 1 to 5. They will be able to copy letters and will have mastered their handedness. They will also be able to dress themselves for the first time.

SubQuestion No : 22

Q.22 In light of the above passage, which of the following toys may help in the development of fine motor skills?

Ans
✗ 1. Crayons
✓ 2. All of the given options
✗ 3. String beads
✗ 4. Stacks and building blocks

Question ID : **26433099664**
Status : **Not Answered**
Chosen Option : **--**

Comprehension:

Read the given passage and answer the questions that follow.
Fine motor skills development allows children to execute vital tasks such as feeding themselves, writing, zipping their garments, and more. Small muscles that govern the hand, fingers, and thumbs are used in fine motor activity. Fine motor abilities assist youngsters in doing crucial tasks such as self-feeding, handling objects, and writing. The capacity to do self-care and everyday chores utilising fine motor skills promotes the development of a child's self-esteem and confidence.
Fine motor skills develop systematically in children. Most new-borns have a reflexive grip at birth and begin to reach for items about three months of age. They will also begin to practise their voluntary grip and two-handed palmar grasps. At 5 months, they should be able to demonstrate a one-handed palmar grip, and at 6 months, they should be able to create a controlled reach. Most new-borns begin to reach and grab for items to put in their mouth between the ages of 6 and 12 months, and they begin to gain the capacity to regulate the release of objects they are gripping. They will also develop a pincer grasp and use it to pick objects up (thumb and one finger).They will also be able to move an object from one hand to the other and drop and pick up their toys.
Most youngsters are interested in stacking building blocks between the ages of 12 and 24 months. They will also practise putting rings on a stick, putting pegs on a pegboard, and turning pages a few at a time. They can also begin to draw, paint with their entire arm movement, moving their hands and producing strokes, and feed themselves with little to no help.
Toddlers at the age of two can begin to string big beads, turn single pages, cut with scissors, and handle crayons with their thumb and fingers (instead of their fist). They will also be able to use only one hand for most tasks and begin to paint with their wrists, forming dots, lines, and circular strokes. Your youngster will also be able to eat consistently and without help.
Most youngsters will be able to cut along the dotted lines on paper by the age of four. They will be able to draw a cross or square shape and write their name and the numbers 1 to 5. They will be able to copy letters and will have mastered their handedness. They will also be able to dress themselves for the first time.

SubQuestion No : 23

Q.23 When do children learn to regulate the release of the objects that they are gripping?

Ans

✗ 1. 3-6 months

✗ 2. 2-4 years

✗ 3. 12-24 months

✓ 4. 6-12 months

Question ID : **26433099663**
Status : **Answered**
Chosen Option : **4**

Comprehension:

Read the given passage and answer the questions that follow.
Fine motor skills development allows children to execute vital tasks such as feeding themselves, writing, zipping their garments, and more. Small muscles that govern the hand, fingers, and thumbs are used in fine motor activity. Fine motor abilities assist youngsters in doing crucial tasks such as self-feeding, handling objects, and writing. The capacity to do self-care and everyday chores utilising fine motor skills promotes the development of a child's self-esteem and confidence.
Fine motor skills develop systematically in children. Most new-borns have a reflexive grip at birth and begin to reach for items about three months of age. They will also begin to practise their voluntary grip and two-handed palmar grasps. At 5 months, they should be able to demonstrate a one-handed palmar grip, and at 6 months, they should be able to create a controlled reach. Most new-borns begin to reach and grab for items to put in their mouth between the ages of 6 and 12 months, and they begin to gain the capacity to regulate the release of objects they are gripping. They will also develop a pincer grasp and use it to pick objects up (thumb and one finger).They will also be able to move an object from one hand to the other and drop and pick up their toys.
Most youngsters are interested in stacking building blocks between the ages of 12 and 24 months. They will also practise putting rings on a stick, putting pegs on a pegboard, and turning pages a few at a time. They can also begin to draw, paint with their entire arm movement, moving their hands and producing strokes, and feed themselves with little to no help.
Toddlers at the age of two can begin to string big beads, turn single pages, cut with scissors, and handle crayons with their thumb and fingers (instead of their fist). They will also be able to use only one hand for most tasks and begin to paint with their wrists, forming dots, lines, and circular strokes. Your youngster will also be able to eat consistently and without help.
Most youngsters will be able to cut along the dotted lines on paper by the age of four. They will be able to draw a cross or square shape and write their name and the numbers 1 to 5. They will be able to copy letters and will have mastered their handedness. They will also be able to dress themselves for the first time.

SubQuestion No : 24

Q.24 Select the most appropriate ANTONYM of the given word.
Systematically

Ans
✗ 1. Evenly
✗ 2. Selectively
✗ 3. Oddly
✓ 4. Haphazardly

Question ID : **26433099665**
Status : **Answered**
Chosen Option : **4**

Comprehension:

Read the given passage and answer the questions that follow.
Fine motor skills development allows children to execute vital tasks such as feeding themselves, writing, zipping their garments, and more. Small muscles that govern the hand, fingers, and thumbs are used in fine motor activity. Fine motor abilities assist youngsters in doing crucial tasks such as self-feeding, handling objects, and writing. The capacity to do self-care and everyday chores utilising fine motor skills promotes the development of a child's self-esteem and confidence.
Fine motor skills develop systematically in children. Most new-borns have a reflexive grip at birth and begin to reach for items about three months of age. They will also begin to practise their voluntary grip and two-handed palmar grasps. At 5 months, they should be able to demonstrate a one-handed palmar grip, and at 6 months, they should be able to create a controlled reach. Most new-borns begin to reach and grab for items to put in their mouth between the ages of 6 and 12 months, and they begin to gain the capacity to regulate the release of objects they are gripping. They will also develop a pincer grasp and use it to pick objects up (thumb and one finger).They will also be able to move an object from one hand to the other and drop and pick up their toys.
Most youngsters are interested in stacking building blocks between the ages of 12 and 24 months. They will also practise putting rings on a stick, putting pegs on a pegboard, and turning pages a few at a time. They can also begin to draw, paint with their entire arm movement, moving their hands and producing strokes, and feed themselves with little to no help.
Toddlers at the age of two can begin to string big beads, turn single pages, cut with scissors, and handle crayons with their thumb and fingers (instead of their fist). They will also be able to use only one hand for most tasks and begin to paint with their wrists, forming dots, lines, and circular strokes. Your youngster will also be able to eat consistently and without help.
Most youngsters will be able to cut along the dotted lines on paper by the age of four. They will be able to draw a cross or square shape and write their name and the numbers 1 to 5. They will be able to copy letters and will have mastered their handedness. They will also be able to dress themselves for the first time.

SubQuestion No : 25

Q.25 When do children get interested in playing with building blocks?

Ans

✔ 1. 12-24 months

✘ 2. 2-4 years

✘ 3. 6-12 months

✘ 4. 0-6 months

Question ID : **26433099662**
Status : **Answered**
Chosen Option : **1**